MathsWatch

IGCSE Cambridge Syllabus

Worksheets

Questions

Grades 1 to 9

Grade 1	Grade 6
Grade 2	Grade 7
Grade 3	Grade 8
Grade 4	Grade 9
Grade 5	

Instructions for use

Clicking on something like this Grade 4 will take you to the Grade 4 clip numbers and titles.

Clicking on something like this Compound Units. . . . . 142 will take you to Worksheet 142.

Clicking on something like this ©MathsWatch Clip 142 *Grade 4 questions* will take you back to the contents page.

MathsWatch

Take me to . . .

Grade 1 Grade 2 Grade 3 Grade 4 Grade 5

Grade 6 Grade 7 Grade 8 Grade 9

Grade 1 Core and Extended

Place Value 1
Ordering Integers 2
Ordering Decimals 3
Reading Scales 4
Simple Mathematical Notation 5
Interpreting Real-Life Tables 6

Introduction to Algebraic Conventions 7
Coordinates 8

Simple Geometric Definitions. 9
Polygons 10
Symmetries 11
Congruent Shapes. 12
Names of Angles 13

The Probability Scale 14
Tally Charts and Bar Charts 15
Pictograms 16

MathsWatch

Take me to . . .

Grade 1 Grade 2 Grade 3 Grade 4 Grade 5

Grade 6 Grade 7 Grade 8 Grade 9

Grade 2 Core and Extended

Adding Integers and Decimals 17
Subtracting Integers and Decimals 18
Multiplying Integers 19
Dividing Integers 20
Inverse Operations. 21
Negatives in Real Life 22
Introduction to Fractions. . . . . .23 A/B
Equivalent Fractions. 24
Simplifying Fractions 25
Half-Way Values. 26
Factors, Multiples and Primes 27
Introduction to Powers/Indices 28
Multiply and Divide by Powers of 10 29
Rounding to the Nearest 10, 100 etc 30
Rounding to Decimal Places 31
Ratio - Introduction 32
Percentages - Introduction 33
Direct Proportion - Introduction 34
Value for Money. 35

Algebraic Simplification. . . . . .36 A/B/C/D
Function Machines 37
Generating a Sequence - Term to Term 38

Grade 2 continued

MathsWatch

Take me to . . .

Grade 1 Grade 2 Grade 3 Grade 4 Grade 5

Grade 6 Grade 7 Grade 8 Grade 9

Grade 2 Core and Extended

Properties of Solids 39
Nets 40
Angles on a Line and at a Point 41
Measuring and Drawing Angles 42
Drawing a Triangle Using a Protractor 43
Reflections 44
Rotations 45
Translations 46
Perimeters 47
Area of a Rectangle 48
Area of a Triangle. 49
Area of a Parallelogram 50
Area of a Trapezium. 51

Listing Outcomes 52
Calculating Probabilities. 53
Mutually Exclusive Events 54
Data - Discrete and Continuous 55
Frequency Tables and Diagrams 56

MathsWatch

Take me to . . .

Grade 1 Grade 2 Grade 3 Grade 4 Grade 5

Grade 6 Grade 7 Grade 8 Grade 9

Grade 3 Core and Extended

Multiplying Decimals 57
Dividing Decimals. 58
Four Rules of Negatives. 59
Comparing Fractions 60
Adding and Subtracting Fractions 61
Finding a Fraction of an Amount 62
Multiplying Fractions 63
Dividing Fractions. 64
BODMAS/BIDMAS. 65
Reciprocals 66
Calculator Questions 67
Product of Primes. 68
Squares, Cubes and Roots 69
Working with Indices 70
Decimals and Fractions 71
Fractions, Percentages, Decimals 72
Reciprocals 73
Percentage of an Amount . . . . . 74 A/B
Change to a Percentage . . . . . 75 A/B/C
Rounding to Significant Figures 76
Estimating Answers 77
Exchanging Money 78

Grade 3 continued

MathsWatch

Take me to . . .

Grade 1 Grade 2 Grade 3 Grade 4 Grade 5

Grade 6 Grade 7 Grade 8 Grade 9

Grade 3 Core and Extended

Expanding Brackets 79
Simple Factorisation. 80
Substitution 81
Straight Line Graphs . . . . . .82 A/B/C
The Gradient of a Line 83
Sketching Functions. 84
Solving Equations . . . . . 85 A/B
Subject of a Formula . . . . . .86 A/B
Generate a Sequence from the *n*th Term 87

Metric Conversions. 88
Problems on Coordinate Axes 89
Surface Area of a Prism . . . . . 90 A/B
Volume of a Cuboid 91
Circle Definitions 92
Angles in a Triangle 93
Properties of Special Triangles 94
Angles and Parallel Lines. . . . . .95 A/B/C
Angle Sum of Polygons . . . . . .96 A/B

Two-Way Tables 97
Averages and the Range 98
Experimental Probabilities 99
Possibility Spaces 100

MathsWatch

Take me to . . .

Grade 1 Grade 2 Grade 3 Grade 4 Grade 5

Grade 6 Grade 7 Grade 8 Grade 9

Grade 4 Core and Extended

Index Notation . . . . . 101 A/B
Standard Form 102
Highest Common Factor (HCF) 103
Lowest Common Multiple (LCM) . . . . . 104 A/B
Introduction to Bounds. 105
Sharing Using Ratio 106
Ratios, Fractions and Graphs 107
Increase/Decrease by a Percentage. 108
Simple Interest. 109

Expanding and Simplifying Brackets . . . . . 110 A/B
Solving Equations 111
Rearranging Simple Formulae 112
Forming Formulae and Equations . . . . . 113 A/B/C
Inequalities on a Number Line 114
Drawing Quadratic Graphs. . . . . 115 A/B/C/D
Distance-Time Graphs 116
Finding the *n*th Term. . . . . 117 A/B/C

Drawing a Triangle Using Compasses 118
Enlargements 119
Area of a Circle. 120
Circumference of a Circle . . . . . 121 A/B/C
Volume of a Prism. . . . . 122 A/B

Grade 4 continued

MathsWatch

Take me to . . .

Grade 1 Grade 2 Grade 3 Grade 4 Grade 5

Grade 6 Grade 7 Grade 8 Grade 9

Grade 4 Core and Extended

Tangents, Arcs, Sectors and Segments 123
Compound Units - Speed 124
Pythagoras' Theorem . . . . . 125 A/B/C
Bearings . . . . . 126 A/B

Venn Diagrams - Introduction. 127
Pie Charts 128
Stem and Leaf Diagrams. . . . . 129 A/B/C
Scatter Diagrams 130
Averages from a Table. 131

MathsWatch

Take me to . . .

Grade 1 Grade 2 Grade 3 Grade 4 Grade 5

Grade 6 Grade 7 Grade 8 Grade 9

Grade 5 Core and Extended

Negative Indices. 132
Error Interval 133
Percentage Change 134
Compound Interest and Depreciation. 135
Ratio Questions 136

Equation of a Straight Line - $y = mx + c$ 137
Roots and Turning Points of Quadratics 138
Simultaneous Equations 139
Inequalities on a Graph 140

Compound Units - Density and Pressure. 141
Similar Shapes . . . . . 142 A/B/C
Trigonometry . . . . . .143 A/B/C/D/E
Sectors of a Circle. 144
Spheres. 145
Pyramids. 146
Cones. 147
Circle Theorems - Introduction. 148

Tree Diagrams - Introduction 149
Venn Diagrams - Notation. 150

MathsWatch

Take me to . . .

Grade 1 Grade 2 Grade 3 Grade 4 Grade 5

Grade 6 Grade 7 Grade 8 Grade 9

Grade 6 Extended only

Inverse Proportion - Introduction 151
Recurring Decimals to Fractions 152
Reverse Percentage Problems 153

Factorising and Solving Quadratics 154
Product of Three Binomials 155
Midpoint of a Line on a Graph 156
Equation of a Straight Line - Advanced 157
Cubic and Reciprocal Graphs. 158
Solving Linear Inequalities. 159
Interpreting Graphs - Velocity-Time Graphs 160

Enlargement - Negative Scale Factor 161
Combinations of Transformations . . . . . 162 A/B/C/D/E F/G/H/I/J
Frustums. 163
Exact Trigonometric Values. 164
Circle Theorems. . . . . .165 A/B/C/D/E/F
Introduction to Vectors 166

Estimate for the Mean 167
Tree Diagrams - Advanced. . . . . 168 A/B/C/D/E/F
Probability using Venn Diagrams 169
Interquartile Range 170
Cumulative Frequency . . . . . 171 A/B/C/D/E/F

MathsWatch

Take me to . . .

Grade 1 Grade 2 Grade 3 Grade 4 Grade 5

Grade 6 Grade 7 Grade 8 Grade 9

Grade 7 Extended only

Fractional Indices 172
Recurring Decimals - Proof 173
Direct and Inverse Proportion. . . . . 174 A/B

Rearranging Difficult Formulae 175
Solving Quadratics with the Formula 176
Factorising Hard Quadratics 177
Exponential Functions. 178
Function Notation 179
Trigonometric Graphs. . . . . 180 A/B
Regions 181
Differentiation - Introduction 182

Similarity - Area and Volume . . . . . .183 A/B
Advanced Trigonometry. . . . . .184 A/B/C

And and Or Probability Questions 185
Histograms . . . . . .186 A/B/C/D E/F/G/H

MathsWatch

Take me to . . .

Grade 1 Grade 2 Grade 3 Grade 4 Grade 5

Grade 6 Grade 7 Grade 8 Grade 9

Grade 8 Grade 9 Extended only

Upper and Lower Bounds . . . . . .187 A/B/C
Surds . . . . . .188 A/B/C

Perpendicular Lines 189
Completing the Square 190
Forming and Solving Quadratic Equations. 191
Algebraic Fractions . . . . . .192 A/B
Simultaneous Equations with a Quadratic 193
Finding the *n*th Term of a Quadratic 194
Inverse Functions. 195
Composite Functions 196
Differentiation - Advanced . . . . . .197 A/B

Pythagoras in 3D.. 198
Trigonometry in 3D. 199
Vectors . . . . . 200 A/B/C/D/E

Place Value

1) a) Write the number forty five thousand, two hundred and seventy three in figures.

b) Write the number five thousand, one hundred and three in figures.

c) Write the number three hundred thousand, seven hundred and ninety one in figures.

d) Write the number two and a half million in figures.

e) Write the number one and three quarter million in figures.

2) Write the following numbers in words

a) 1 250

b) 3 502

c) 72 067

d) 192 040

e) 30 000 000

3) a) Write down the value of the 7 in the number 3 752.

b) Write down the value of the 6 in the number 56 025.

c) Write down the value of the 2 in the number 99 723.

d) Write down the value of the 5 in the number 258 610.

e) Write down the value of the 2 in the number 1 253 549.

4) What is the value of the digit 7 in 38.1472?

Choose, and circle, the correct answer from the following:

$\frac{7}{10}$ $\frac{7}{100}$ $\frac{7}{1000}$ $\frac{7}{10000}$

Ordering Integers

Put these numbers in order, starting with the smallest:

1) 74, 57, 38, 8, 61

2) 39, 84, 11, 128, 24

3) 76, 102, 12, 140, 73

4) 3, –2, –7, 10, –1

5) –3, –11, 1, –5, 7

6) –4, 6, 0, –6, –1

7) 205, 2005, 105, 55, 5005

8) 83, –61, –42, 65, –14

Ordering Decimals

1) Put these amounts of money in order, starting with the smallest:

   a) £4.50, £3.82, £4.05, £3.99, £3.54

   b) £1.25, £2.41, £1.24, £2.04, £1.99

   c) £15.83, £24.18, £13.99, £46.01, £46.10

2) Circle the smallest number: 0.1, 0.09, 0.99, 0.15, 0.11

3) Put these numbers in order, starting with the smallest:

   2.01, 2.45, 2.14, 2.006, 2.405

4) Put these numbers in order, starting with the smallest:

   0.76, 0.668, 0.608, 0.099, 0.909

5) Put these numbers in order, starting with the smallest:

   5.004, 4.889, 4.099, 5.002, 4.095

Reading Scales

1)

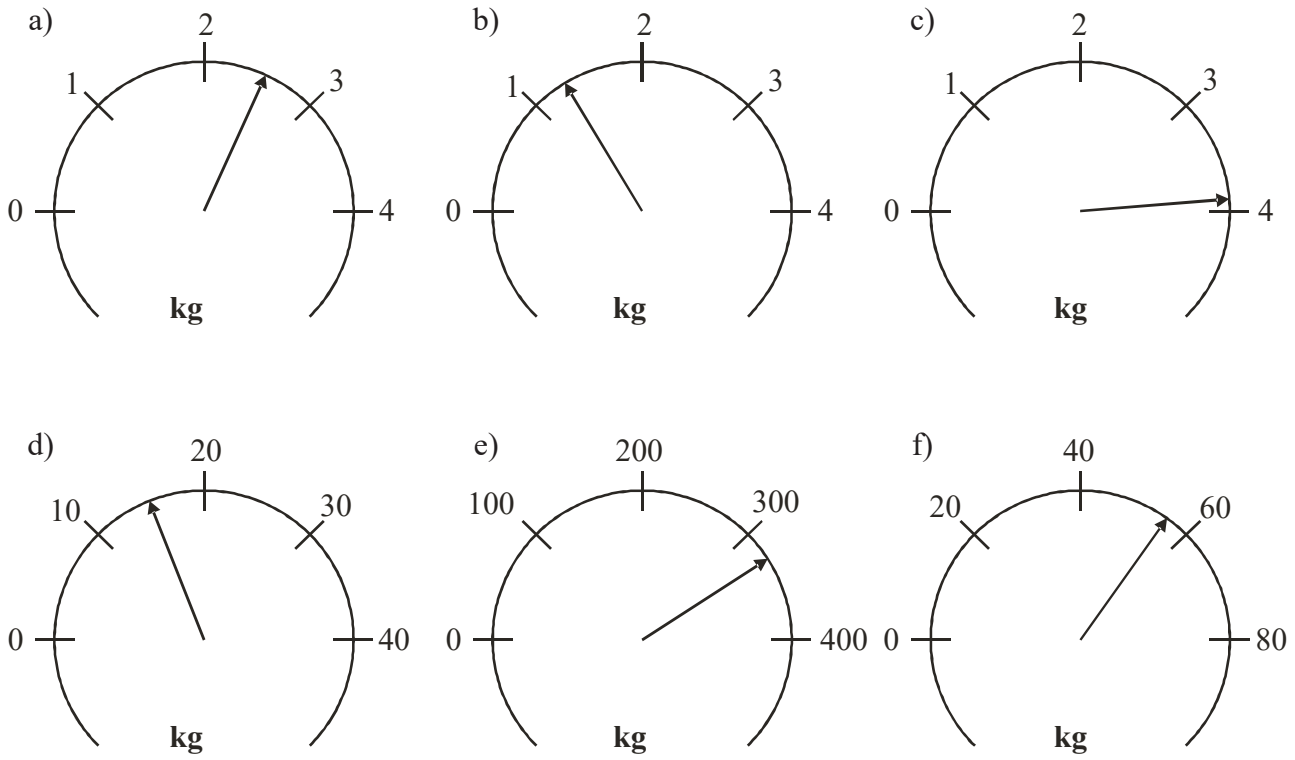

Estimate the reading on each of these scales:

2)

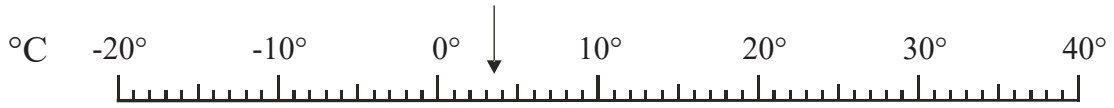

This scale shows degrees Centigrade.

a) What temperature is the arrow pointing to?

b) Draw an arrow which points to -17°C.

3)

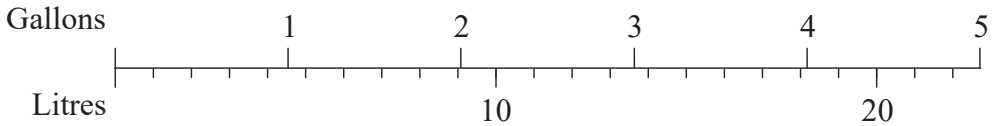

This is a diagram for converting between gallons and litres.

Use the diagram to convert

a) 3 gallons to litres.

b) 4.5 gallons to litres.

c) 6 litres to gallons.

Simple Mathematical Notation

1) For each mathematical sign, below, write a brief description of the sign.
The first one has already been done.

a) < less than

b) ≥ _____

c) > _____

d) ≤ _____

e) ≠ _____

2) Insert one of the two symbols < or > to make the following statements true:

a) 8 5

b) -4 .... -6

c) 2.08 .... 2.8

d) 8 + 3 .... 2 + 7

e) 2 ?7 .... 5 ?8

3) You must be at least 1.6 m tall to ride on a rollercoaster at Romy Park.
Circle the correct description of this out of the following:

Height < 1.6 m

Height ≤ 1.6 m

Height = 1.6 m

Height ≥ 1.6 m

Height > 1.6 m

Interpreting Real-Life Tables

1) Calculate the difference in hours and minutes between 9.30 am and 2.45 pm.

2) Calculate the difference in hours and minutes between 11 35 and 13 25.

3) The table shows the distances in kilometres between some cities in the USA.

	San Francisco	New York	Miami	Los Angeles
New York	4827			
Miami	4990	2132		
Los Angeles	668	4541	4375	
Chicago	3493	1352	2183	3366

a) Write down the distance between San Francisco and Miami.

One of the cities in the table is 4541 km from Los Angeles.

b) Write down the name of this city.

c) Write down the name of the city which is furthest from Chicago.

4) Here is part of a train timetable

Manchester	05 15	06 06	06 45	07 05	07 15	07 46
Stockport	05 26	06 16	06 55	07 15	07 25	07 55
Macclesfield	05 39	06 29	07 08		07 38	08 08
Stoke	05 54	06 45	07 24		07 54	08 24
Stafford	06 12		07 41		08 11	
Euston	08 09	08 26	09 06	09 11	09 50	10 08

a) Tim catches the 06 06 train from Manchester.

At what time should he expect to arrive at Euston?

b) Jenny arrives at the Stockport train station at 07 00

(i) How long should she expect to wait for a train to Stoke?

(ii) How long should her train journey take?

c) Sarah needs to travel to Euston from Macclesfield.

She has to arrive at Euston before 09 30.

What is the departure time of the latest train she can catch to get there on time?

Introduction to Algebraic Conventions

1) Write the following in their simplest forms using algebraic notation:

a) $r \times 5$

b) $c \div 4$

c) $x + x + x + x$

d) $e \times 1$

2) Write the following using algebraic notation:

a) I think of a number
and multiply it by 4.

b) I think of a number,
multiply it by 6
and then add 5.

c) I think of a number,
triple it
and then subtract 7.

3) Write the following using algebraic notation:

a) I think of a number,
add 2
and then multiply the result by 3.

b) I think of a number,
subtract 6
and then divide the result by 2.

4) Write the following using algebraic notation:

a) I think of a number,
add 9,
multiply the result by 4
and then divide everything by 2.

b) I think of a number,
take away 5,
divide the result by 3
and then multiply the result by 2.

Coordinates

1)

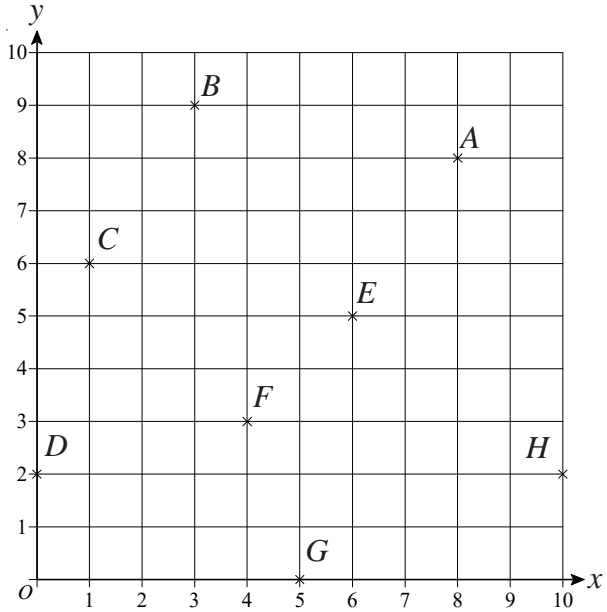

Write down the coordinates of the points *A* to *H*.

2)

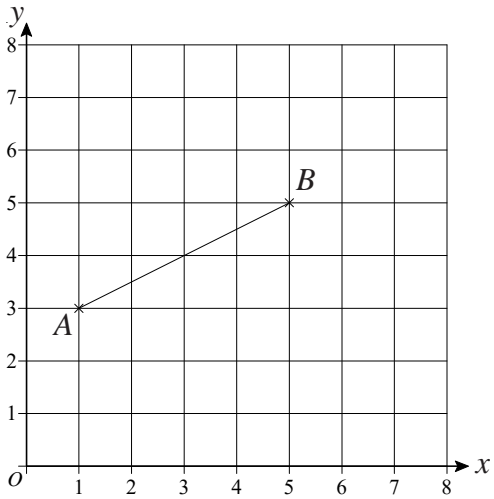

a) Write down the coordinates of: (i) *A* (ii) *B*

b) Write down the coordinates of the midpoint of the line *AB*.

3) Using the pair of axes,

a) Plot the points *A*(2, 0), *B*(4, 0), *C*(5, 2) and *D*(3, 2).

b) Join the points in order, to form a shape and name the shape.

M is the midpoint of the line segment *AC*.

c) Find the coordinates of *M*.

4)

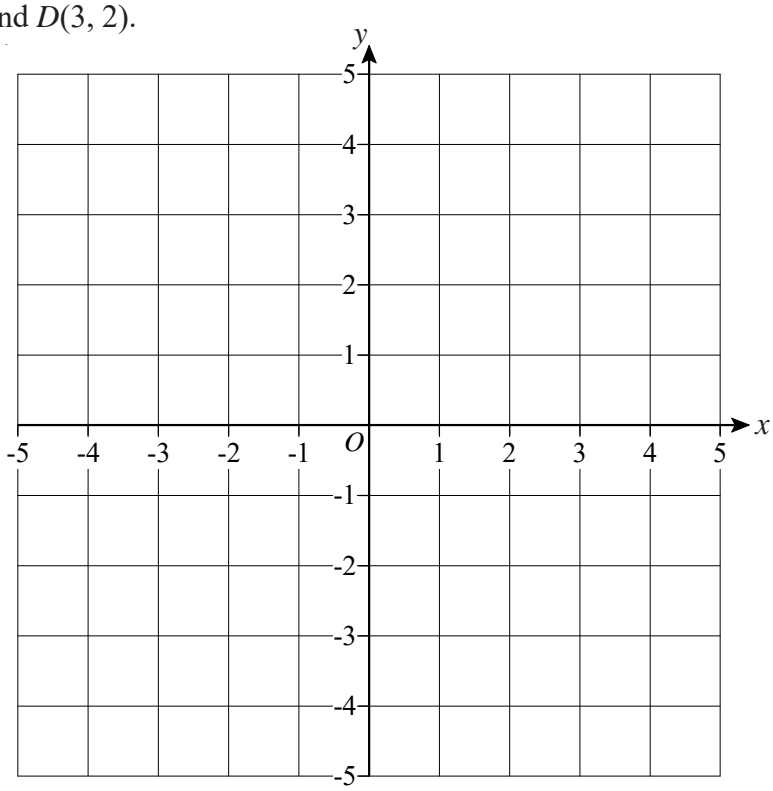

Using the same pair of axes,

a) Plot the points *R*(-1, -2), *S*(1, 1) and *T*(-1, 2).

b) Join *R* to *S* and *S* to *T*.

RSTU is a kite.

c) Write the coordinates of point *U*.

Simple Geometric Definitions

1) Write one or two short sentences which say what the special features are of the triangles listed, below.
The first one has been done for you.

a) An equilateral triangle All the sides are the same length.
All three angles are 60°

b) A right-angled triangle

c) A scalene triangle

d) An isosceles triangle

2) Next to each of the quadrilaterals, write down its special name.

a)

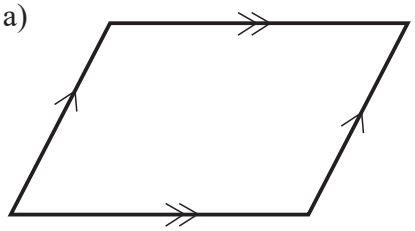

b)

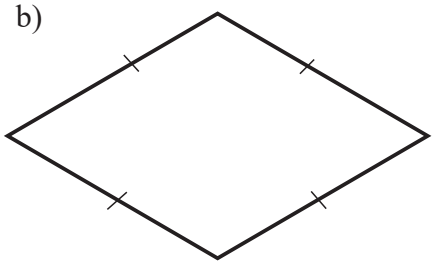

c)

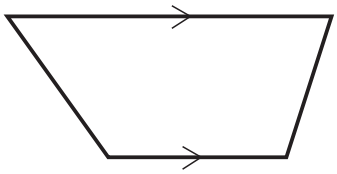

d)

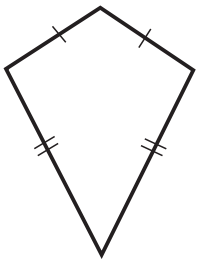

Polygons

1) Next to each of the shapes, write down its name.

a)

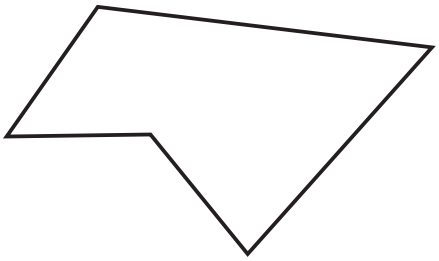

b)

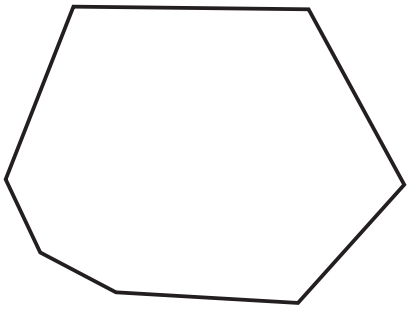

2) a) What is the name given to a 10-sided shape?

b) What is the name given to an 8-sided shape?

3) To be a regular polygon the shape must have equal _____ and equal _____.

Fill in the blanks.

4) What are the names of these regular polygons?

a)

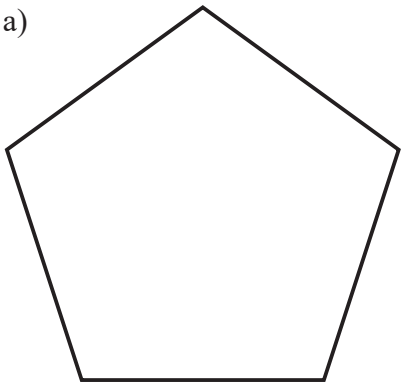

b)

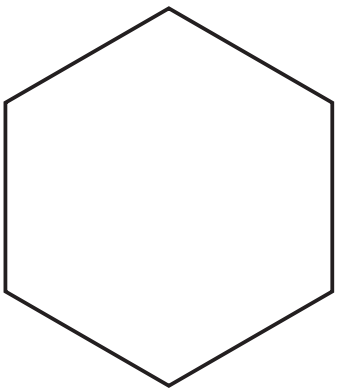

Symmetries

1)

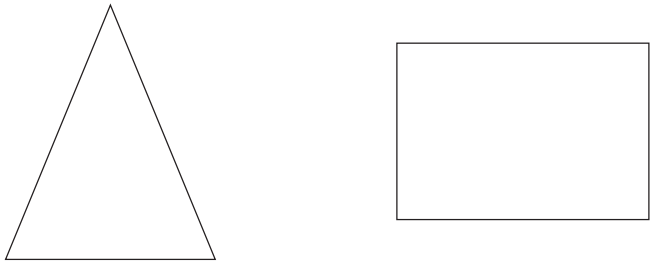

Draw all the lines of symmetry on the triangle and the rectangle.

2)

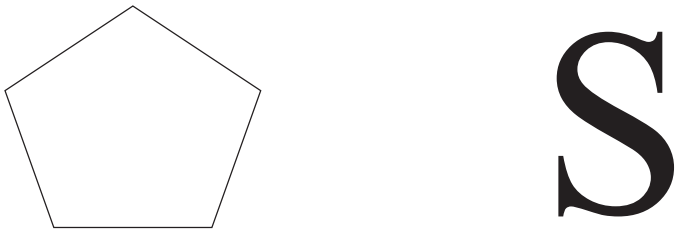

What is the order of rotational symmetry of the two shapes below?

3)

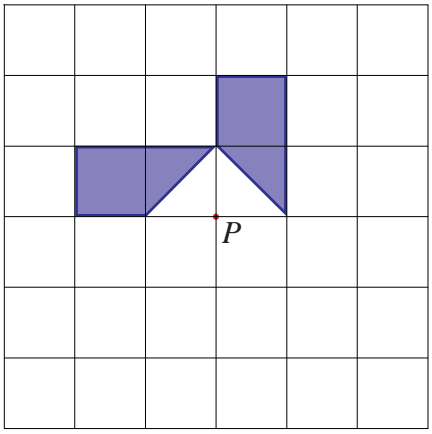

The diagram below, shows part of a shape.

The shape has rotational symmetry of order 4 about point *P*.

Complete the shape.

4)

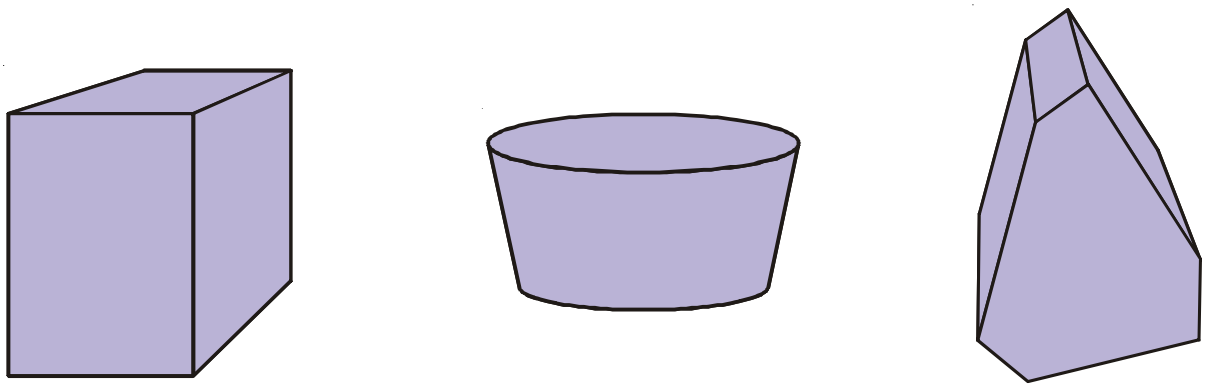

On each of the shapes below, draw one plane of symmetry.

Congruent Shapes

1)

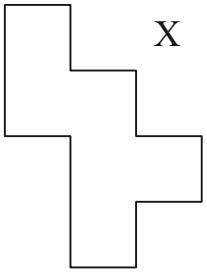

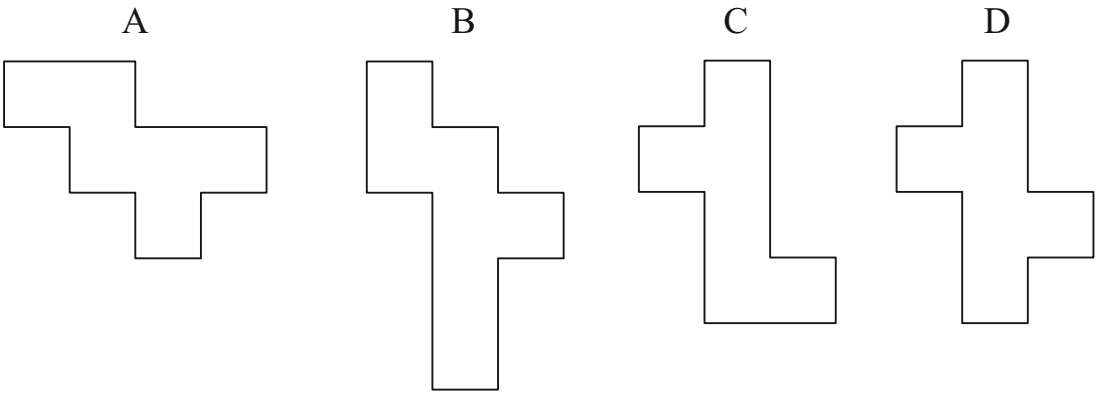

Which shape is congruent to shape X?

Circle your answer.

2) Two of these shapes are congruent.
Which are they?

a)

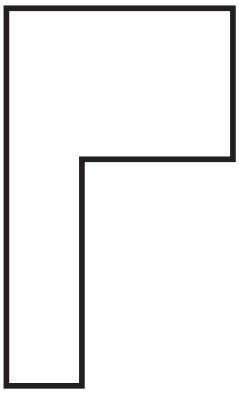

b)

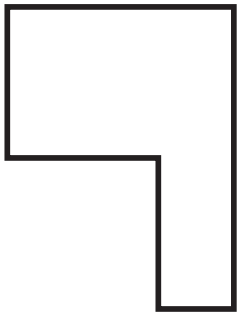

c)

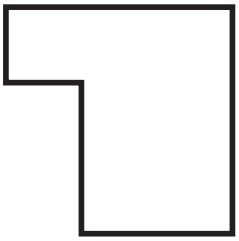

d)

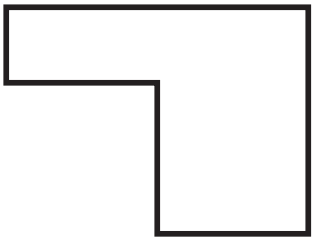

e)

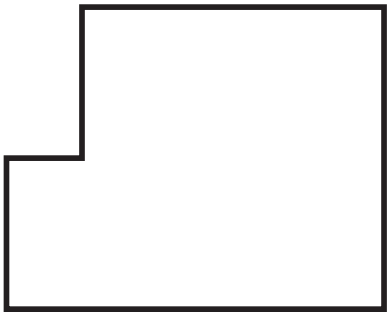

Names of Angles

1) Write the name of each angle, below.

a)

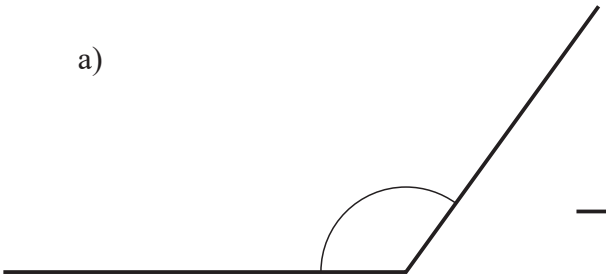

b)

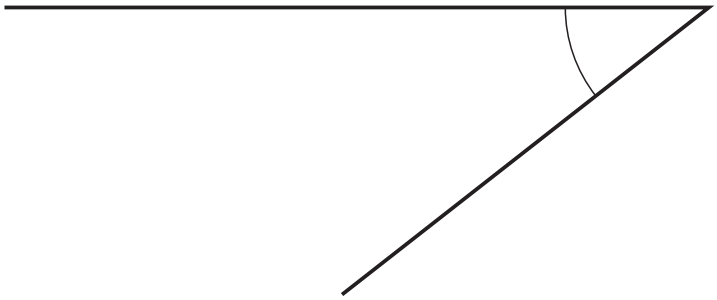

c)

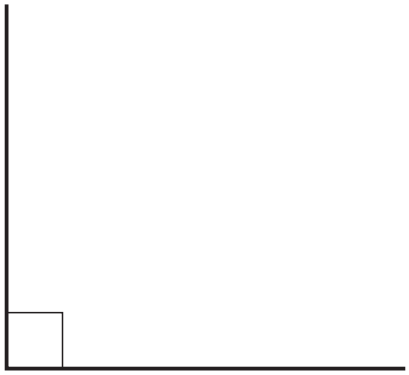

d)

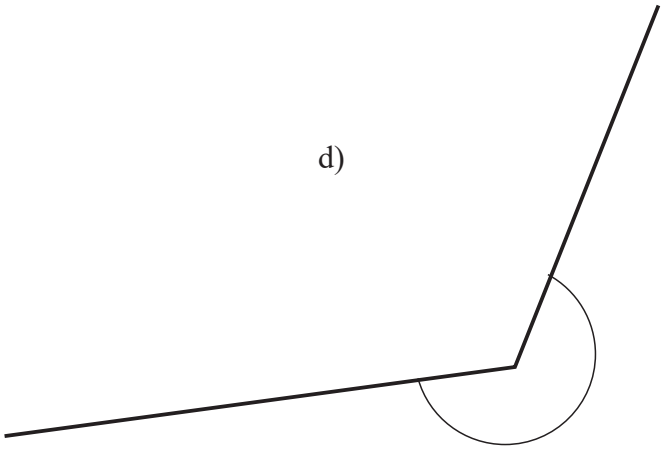

2) Draw a triangle which contains:

a) Three acute angles.

b) One obtuse angle and two acute angles.

c) A right angle.

The Probability Scale

1)

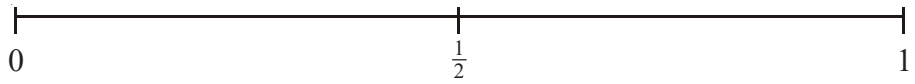

a) On the probability scale below, mark with a cross (×) the probability that it will snow in Birmingham in July.

b)

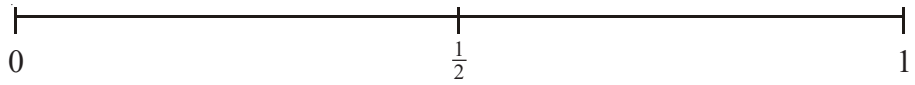

On the probability scale below, mark with a cross (×) the probability that it will rain in Wales next year.

c)

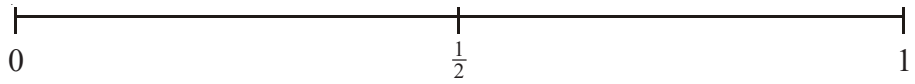

On the probability scale below, mark with a cross (×) the probability that you will get a tail when you flip a fair coin.

d)

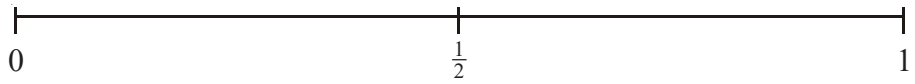

On the probability scale below, mark with a cross (×) the probability that you will get a number bigger than 4 when you roll an ordinary dice.

2) 4 jelly babies are in a bag.
2 are red, 1 is green and 1 is black.

Without looking in the bag, a jelly baby is taken out.

a)

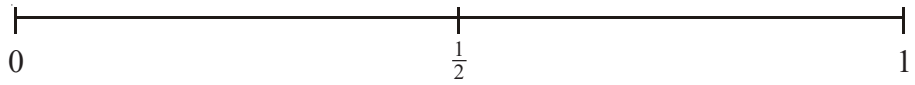

On the probability scale below, mark with a cross (×) the probability that the jelly baby taken from the bag is green.

b)

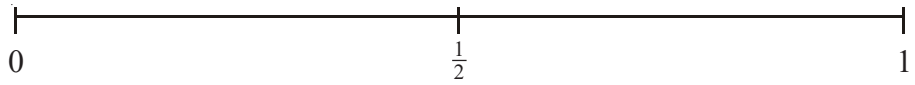

On the probability scale below, mark with a cross (×) the probability that the jelly baby taken from the bag is green or black.

c)

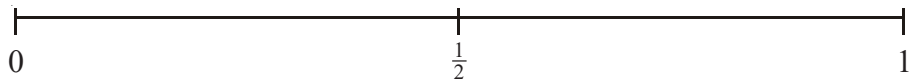

On the probability scale below, mark with a cross (×) the probability that the jelly baby taken from the bag is red or black.

Tally Charts and Bar Charts

1) Here is a list of coins in Yvonne's purse.

5p £1 20p 1p 50p

10p £1 5p 50p 2p

5p 5p £1 1p 5p

£1 2p 5p 5p 2p

Complete the table for this information.

Coin	Tally	Frequency

2) Tim made a note of how many minutes he spent on the internet over the period of a week.
His results are as follows:

Monday	20 mins
Tuesday	30 mins
Wednesday	60 mins
Thursday	40 mins
Friday	20 mins
Saturday	50 mins
Sunday	40 mins

Draw a bar chart to show this information.

Pictograms

1)

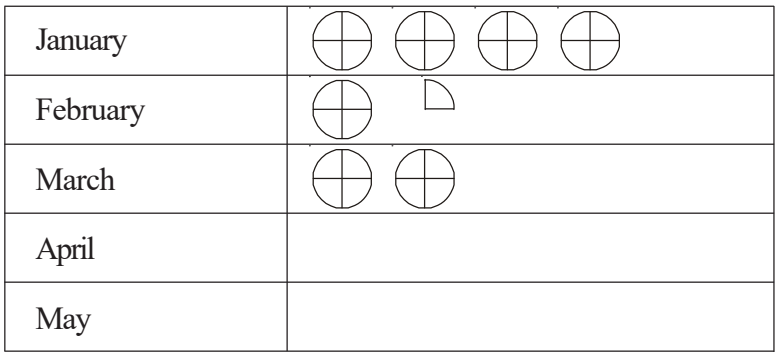

The pictogram shows the number of watches sold by a shop in January, February and March.

Key represents 4 watches.

a) How many watches were sold in January?

b) How many **more** watches were sold in March than in February?

19 watches were sold in April.
14 watches were sold in May.

c) Use this information to complete the pictogram.

2)

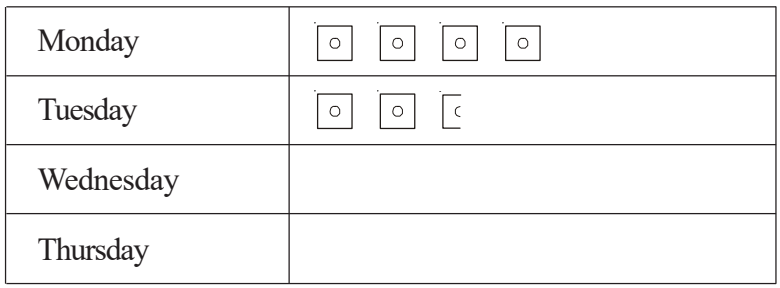

The pictogram shows the number of DVDs borrowed from a shop on Monday and Tuesday.

Key represents 10 DVDs.

a) How many DVDs were borrowed on
   (i) Monday?
   (ii) Tuesday?

On Wednesday, 50 DVDs were borrowed.
On Thursday, 15 DVDs were borrowed.

b) Show this information in the pictogram.

Adding Integers and Decimals

1) a) $\begin{array}{r} 42 \\ +26 \\ \hline \end{array}$ b) $\begin{array}{r} 57 \\ +38 \\ \hline \end{array}$ c) $\begin{array}{r} 96 \\ +75 \\ \hline \end{array}$

2) a) $\begin{array}{r} 637 \\ +961 \\ \hline \end{array}$ b) $\begin{array}{r} 983 \\ +442 \\ \hline \end{array}$ c) $\begin{array}{r} 969 \\ +758 \\ \hline \end{array}$

3) a) 452 + 38 b) 147 + 763 c) 813 + 431 + 38

4) There were two exhibitions at the NEC one Sunday.
3816 people went to one of the exhibitions and 13427 people went to the other exhibition.
How many people went to the NEC, in total, on the Sunday?

5) a) 2.6 + 1.2 b) 2.74 + 6.81 c) 45.36 + 6.81

6) a) 23 + 1.5 b) 13.6 + 38 c) 13.2 + 17.82

Subtracting Integers and Decimals

1) a) $\begin{array}{r} 78 \\ -42 \\ \hline \end{array}$ b) $\begin{array}{r} 74 \\ -26 \\ \hline \end{array}$ c) $\begin{array}{r} 62 \\ -39 \\ \hline \end{array}$

2) a) $\begin{array}{r} 485 \\ -291 \\ \hline \end{array}$ b) $\begin{array}{r} 773 \\ -486 \\ \hline \end{array}$ c) $\begin{array}{r} 100 \\ -\ \ 34 \\ \hline \end{array}$

3) a) 653 – 48 b) 362 – 183 c) 2000 – 461

4) There were two films showing at a cinema one Saturday.
One of the films was shown in a large room and the other was in a smaller room.
The film in the larger room was watched by a total of 3562 people.
The film in the smaller room was watched by 1671 people.
How many more people saw the film in the larger room?

5) a) 782 + 426 – 278 b) 8162 + 1149 – 799

Multiplying Integers

1) Work out

a) 13 × 18

b) 135 × 27

c) 116 × 41

d) 264 × 43

e) 326 × 24

f) 281 × 59

g) 286 × 48

h) 428 × 34

i) 461 × 45

2) "MathsWatch Travel" has 36 coaches.
Each of these coaches can carry 53 passengers.
How many passengers in total can all the coaches carry?

3) "MathsWatch Tours" has a plane that will carry 47 passengers.
To fly from Manchester to Lyon, each passenger pays £65
Work out the total amount that the passengers pay.

4) A Science textbook costs £13.
Mr Jones buys a class set of 34 books.
How much do they cost him?

5) A graphical calculator costs £18.
How much would 43 calculators cost?

Dividing Integers

1) Work out

a) 325 ÷ 5

b) 448 ÷ 8

c) 221 ÷ 13

d) 377 ÷ 29

e) 27 ÷ 6

f) 123 ÷ 15

g) 75 ÷ 4

h) 135 ÷ 20

i) 381 ÷ 12

2) A box can hold 19 books.
Work out how many boxes will be needed to hold 646 books.

3) The distance from Glasgow to Paris is 1290 km.
A flight from Glasgow to Paris lasts 3 hours.
Given that

$$\textit{Average speed} = \frac{\textit{Distance}}{\textit{Time}}$$

Work out the average speed of the aeroplane in km/h.

4) Pencils cost 25p each.
Mr Smith spends £15 on pencils.
Work out the number of pencils he gets.

5) Yesterday, Gino was paid £19.61 for delivering pizzas.
He is paid 53p for each pizza he delivers.
Work out how many pizzas Gino delivered yesterday.

6) Emma sold 38 teddy bears for a total of £513
She sold each teddy bear for the same price.
Work out the price at which Emma sold each teddy bear.

7) Canal boat for hire
£1855.00
for 14 days

Work out the cost per day of hiring the canal boat.

8) A teacher has £539 to spend on books.
Each book costs £26
How many books can the teacher buy?

9) John delivers large wooden crates with his van.
The weight of each crate is 68 kg.
The greatest weight the van can hold is 980 kg.
Work out the greatest number of crates that the van can hold.

Inverse Operations

1) a) Which operation is the inverse of ‘add’?

b) Which operation is the inverse of ‘divide’?

2) Use inverse operations to complete the second equation each time.

a) $12 + 6 = 18 \longrightarrow \square \; ? \; \square = 12$

b) $28 \; ?13 = 15 \longrightarrow \square + \square = 28$

3) Use inverse operations to complete the second equation each time.

a) $14 \times 2 = 28 \longrightarrow \square \div \square = 14$

b) $60 \div 12 = 5 \longrightarrow \square \times \square = 60$

4) Use inverse operations to complete the second equation each time.

a) $19 + 13 = 32 \longrightarrow \square \; \square = 19$

b) $46 \; ?13 = 33 \longrightarrow \square \; \square = 46$

5) Use inverse operations to complete the second equation each time.

a) $28 \div 7 = 4 \longrightarrow \square \; \square = 28$

b) $16 \times 3 = 48 \longrightarrow \square \; \square = 3$

Negatives in Real Life

1) At midnight, the temperature was -7°C.
By 7am the next morning, the temperature had increased by 6°C.
a) Work out the temperature at 7am the next morning.

At midday, the temperature was 3°C.
b) Work out the difference between the temperature at midday and the temperature at midnight.

c) Work out the temperature which is halfway between -7°C and 3°C.

2) The table below gives the temperature recorded on 25th December in 7 cities across the world.

City	Edinburgh	London	New York	Moscow	Paris	Rome	Cairo
Temperature	-6 °C	0 °C	-15 °C	-23 °C	3 °C	5 °C	18 °C

a) Which city recorded the lowest temperature?

b) What is the difference in temperature between New York and Paris?

c) What is the difference in temperature between Cairo and Edinburgh?

d) The temperature in Madrid was 9°C lower than in Rome.
What was the temperature in Madrid?

e) The temperature in Mexico City was 6°C higher than in New York.
What was the temperature in Mexico City?

3) The table shows the temperature on the surface of each of five planets.

Planet	**Temperature**
Venus	210 °C
Jupiter	-150 °C
Saturn	-180 °C
Neptune	-210 °C
Pluto	-230 °C

a) Work out the difference in temperature between Jupiter and Pluto.

b) Work out the difference in temperature between Venus and Saturn.

c) Which planet has a temperature 30°C lower than Saturn?

The temperature on Mars is 90°C higher than the temperature on Jupiter.
d) Work out the temperature on Mars.

Introduction to Fractions

1) What fraction of each of the following shapes is shaded?

a)

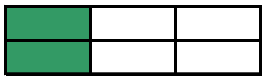

b)

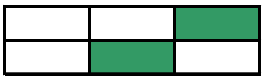

c)

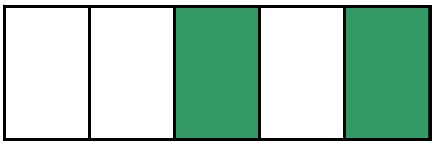

d)

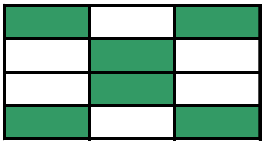

e)

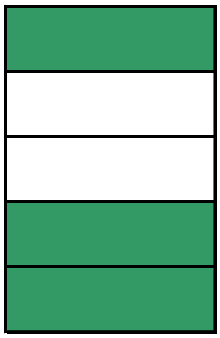

f)

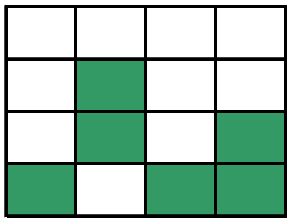

2) Shade the given fraction in the following grids.

$\frac{3}{5}$

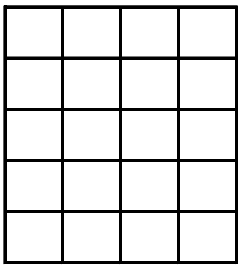

$\frac{1}{4}$

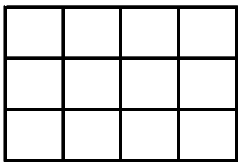

$\frac{4}{6}$

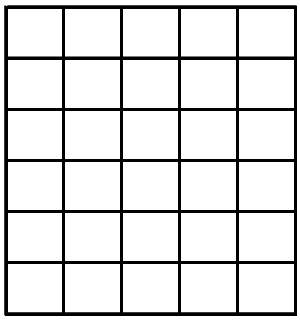

3)

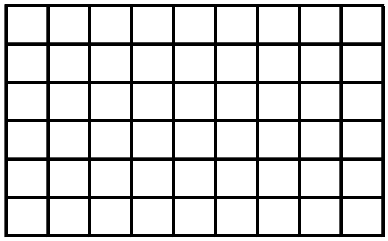

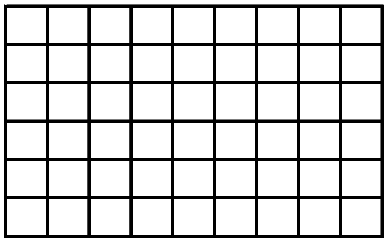

Which of these fractions is the smallest? $\frac{5}{6}$ *or* $\frac{7}{9}$ *(use the grids to help)*

Introduction to Fractions
Mixed Numbers

1) Write the following as improper fractions in their simplest form.

a) $3\frac{1}{4}$

b) $1\frac{2}{5}$

c) $5\frac{2}{3}$

d) $4\frac{5}{8}$

2) Write the following as mixed numbers in their simplest form.

a) $\frac{8}{5}$

b) $\frac{11}{4}$

c) $\frac{16}{5}$

d) $\frac{73}{10}$

3) Write the following as improper fractions in their simplest form.

a) $7\frac{1}{13}$

b) $15\frac{2}{5}$

c) $23\frac{3}{4}$

d) $9\frac{5}{12}$

4) Write the following as mixed numbers in their simplest form.

a) $\frac{66}{5}$

b) $\frac{87}{4}$

c) $\frac{54}{11}$

d) $\frac{98}{13}$

Equivalent Fractions

1) Each of the grids below has a fraction written at the side of it.

a) Shade the grids to show these fractions.

$\frac{8}{12}$ 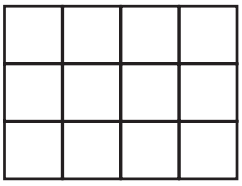 $\frac{4}{6}$ 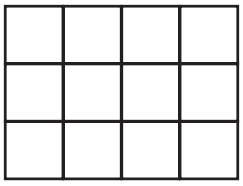 $\frac{2}{3}$ 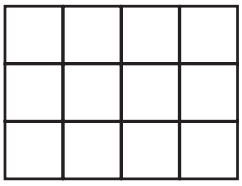

b) What do you notice about how many little squares are shaded in each grid?

2) Each of the grids below has a fraction written at the side of it.

a) Shade the grids to show these fractions.

$\frac{2}{5}$ 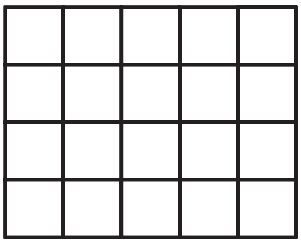 $\frac{4}{10}$ 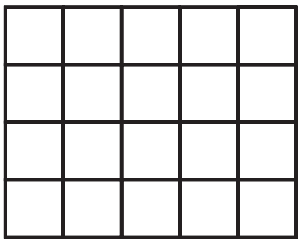 $\frac{8}{20}$ 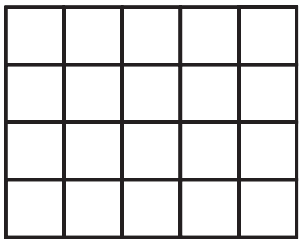

b) What do you notice about how many little squares are shaded in each grid?

3) Find the missing values in these equivalent fractions.

$$\frac{1}{2} = \frac{2}{\square} = \frac{3}{\square} = \frac{4}{\square}$$

4) Find the missing values in these equivalent fractions.

$$\frac{2}{5} = \frac{6}{\square} = \frac{\square}{30} = \frac{14}{\square}$$

5) How do you know that $\frac{3}{7}$ is not equivalent to $\frac{25}{56}$?

Simplification of Fractions

1) Write the following fractions in their simplest forms

a) $\frac{2}{4}$

b) $\frac{5}{10}$

c) $\frac{4}{6}$

d) $\frac{6}{9}$

e) $\frac{12}{15}$

f) $\frac{8}{12}$

g) $\frac{15}{20}$

2) Write the following fractions in their simplest forms

a) $\frac{9}{30}$

b) $\frac{14}{18}$

c) $\frac{7}{49}$

d) $\frac{48}{72}$

e) $\frac{60}{75}$

f) $\frac{15}{27}$

g) $\frac{72}{96}$

Half-Way Values

1) Write down the number which is in the middle of:

a) 3 and 9

b) 12 and 28

c) 11 and 22

d) 17 and 32

e) 72 and 108

f) 1 and 100

g) –6 and 2

2) Write down the number which is in the middle of:

a) 2.4 and 6.8

b) 5.9 and 12.5

c) -5 and 7.8

3) a) 7 is in the middle of 3 and which other number?

b) 16 is in the middle of 9 and which other number?

c) 2.4 is in the middle of 1.1 and which other number?

Factors, Multiples and Primes

1) Write the factors of

a) 6 b) 16 c) 18 d) 30

2) In a pupil's book the factors of 12 are listed as

1 2 3 4 5 12

The above list contains a mistake.

Cross it out from the list and replace it with the correct number.

3) The factors of 30 and 40 are listed

30: 1, 2, 3, 5, 6, 10, 15, 30
40: 1, 2, 4, 5, 8, 10, 20, 40

Write the common factors of 30 and 40 (the numbers that are factors of 30 and 40).

4) Write the first four multiples of

a) 3 b) 5 c) 10 d) 15

5) In a pupil's book the first 7 multiples of 8 are listed as

8 16 22 32 40 48 54

The above list contains 2 mistakes.
Cross them out and replace them with the correct numbers.

6) The first five multiples of 4 and 10 are listed

4: 4, 8, 12, 16, 20
10: 10, 20, 30, 40, 50

From the two lists above, write the common multiple of 4 and 10.

7) List the first five prime numbers

8) Using just this list of numbers:

11 18 1 4 21 24 9 3 12 2 19

find the following:

a) The prime numbers

b) The factors of 18

c) The multiples of 3

Introduction to Powers/Indices

1) Write the following using indices:
eg. $3 \times 3 \times 3 \times 3 = 3^4$

a) $2 \times 2 \times 2 \times 2$

b) $4 \times 4 \times 4$

c) $5 \times 5 \times 5 \times 5 \times 5 \times 5$

d) $12 \times 12 \times 12 \times 12 \times 12$

e) 3.6×3.6

f) $5.2 \times 5.2 \times 5.2$

2) Write each of the following as a single power:
eg. $5^2 \times 5^4 = 5^6$

a) $6^2 \times 6^3$

b) $7^4 \times 7^2$

c) $9^3 \times 9^6$

d) $5^3 \times 5$

e) $2^9 \times 2^3$

f) $7.2^3 \times 7.2^2$

3) Write each of the following as a single power:
eg. $7^5 \div 7^2 = 7^3$

a) $9^5 \div 9^3$

b) $6^9 \div 6^5$

c) $11^7 \div 11^2$

d) $\dfrac{7^8}{7^3}$

e) $\dfrac{3^6}{3}$

f) $\dfrac{8^{15}}{8^4}$

4) Write each of the following as a single power:

eg. $\dfrac{7^3 \times 7^8}{7^6} = \dfrac{7^{11}}{7^6} = 7^5$

a) $\dfrac{4^7 \times 4^3}{4^6}$

b) $\dfrac{9^2 \times 9^6}{9^4}$

5) Match together cards with the same answer

5^7	$5^{10} \div 5^6$	$5^6 \times 5^2$	5^3	5^2
5^8	5×5	$\dfrac{5^2 \times 5^4}{5^3}$	$5^2 \times 5^5$	5^4

Multiply and Divide by Powers of 10

1) Multiply the following numbers by 10, 100 and 1000:

		×10	×100	×1000
e.g.	*21*	*210*	*2100*	*21000*
	9			
	63			
	845			
	3.65			
	0.4			
	1.324			

2) Divide the following numbers by 10, 100 and 1000:

		÷10	÷100	÷1000
e.g.	*21*	*2.1*	*0.21*	*0.021*
	9			
	63			
	845			
	3.65			
	0.4			
	1.324			

3) Work out the following:

$3 \times 100 =$

$65 \times 10 =$

$17 \div 10 =$

$359 \times 10 =$

$0.5 \div 100 =$

$2.3 \times 1000 =$

$42 \div 100 =$

$3582 \div 100 =$

$0.9 \times 10 =$

$3.645 \times 100 =$

$88 \div 1000 =$

$39.62 \times 1000 =$

Rounding to the Nearest 10, 100, etc

1) Round these numbers to the nearest 10:

a) 26

b) 62

c) 75

d) 231

e) 797

f) 5 842

g) 9 875

h) 13 758

2) Round these numbers to the nearest 100:

a) 78

b) 223

c) 549

d) 1 450

e) 1 382

f) 4 537

g) 9 193

h) 17 625

3) Round these numbers to the nearest 1000:

a) 850

b) 1 455

c) 3 230

d) 7 500

e) 8 455

f) 9 690

g) 12 390

h) 28 910

Rounding to Decimal Places

1) Round the following numbers to 1 decimal place

a) 13.681 b) 344.7234 c) 0.76133

2) Round the following numbers to 2 decimal places

a) 58.8136 b) 14.22731 c) 203.86884

3) Round the following numbers to 1 decimal place

a) 48.9732 b) 163.9299 c) 19.952

4) Round the following numbers to 2 decimal places

a) 10.697 b) 8.993 c) 14.9964

5) Work out the answer to 2.6882×14.71728 and give your answer correct to 2 decimal places.

6) Work out the answer to $64.2 \div 5.7$ and give your answer correct to 1 decimal place.

7) Work out the answer to 4.74^2 giving your answer correct to 2 decimal places.

8) Find the answer to $\sqrt{17.3}$ giving your answer correct to 1 decimal place.

Introduction to Ratio

1) Write the following ratios in their simplest form:

a) 6 : 9

b) 10 : 5

c) 7 : 21

d) 4 : 24

e) 12 : 40

f) 4 : 2 : 8

g) 18 : 63 : 9

2) Write the missing value in these equivalent ratios:

a) 3 : 5 = 12 : $\square$

b) 4 : 9 = $\square$: 27

c) $\square$: 7 = 16 : 14

3) The ratio of girls to boys in a class is 4 : 5.

What fraction of the class are girls?

4) A model of a plane is made using a scale of 1 : 5.

a) If the real length of the plane is 20 m, what is the length of the model?

b) If the wings of the model are 1.2 m long, what is the actual length of the wings on the plane?

Using Ratio for Recipe Questions

1) Here are the ingredients needed to make 8 pancakes.
James makes 24 pancakes.

Pancakes
Ingredients to make **8** pancakes

250 ml milk
1 egg
140 g flour
5 g butter

a) Work out how much milk he needs.

Kate makes 12 pancakes.

b) Work out how much flour she needs.

2) Here are the ingredients for making fish pie for 6 people.

Fish pie for 6 people
180 g flour
240 g fish
80 g butter
4 eggs
180 ml milk

Jill makes a fish pie for 3 people.
a) Work out how much flour she needs.

Tim makes a fish pie for 15 people.

b) Work out how much milk he needs.

3) Here are the ingredients for making pineapple sorbet for **6** people.

Pineapple sorbet for 6 people
800 g of pineapple
4 egg whites
½ lemon
100 g caster sugar

Trevor makes pineapple sorbet for 18 people.

a) Work out how much caster sugar he uses.

Sid makes a pineapple sorbet.
He uses 2 lemons.

b) Work out how many people he makes pineapple sorbet for.

Introduction to Percentages

1)

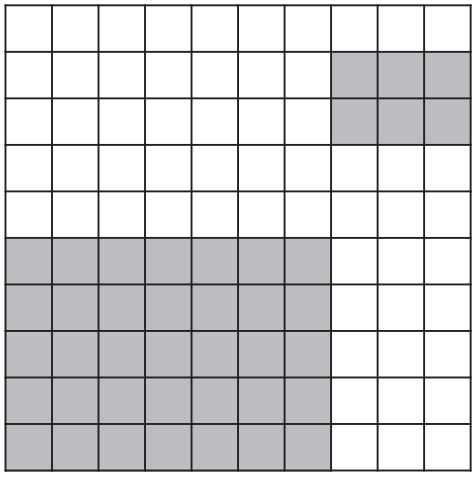

What percentage of this grid is shaded?

2)

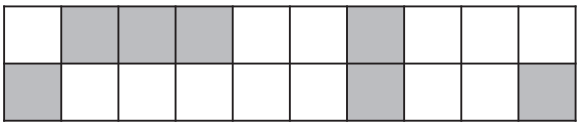

What percentage of this grid is shaded?

3)

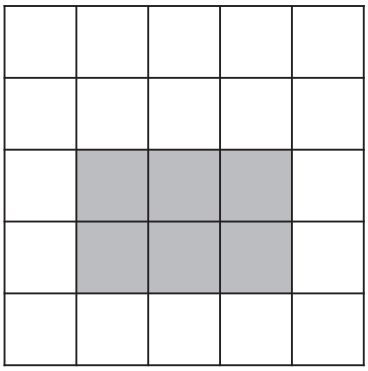

a) What percentage of this grid is shaded?

b) How many more squares should be shaded to make 80% of the grid shaded?

4)

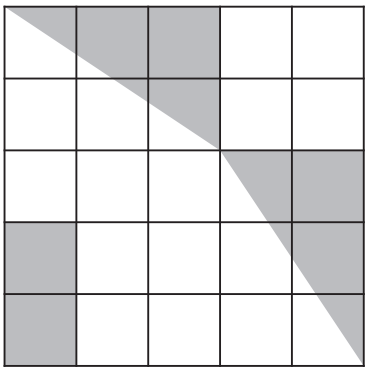

What percentage of this grid is shaded?

Direct Proportion - Introduction

1) 8 bananas cost £4
Work out the cost of 5 bananas.

2) Emily bought 4 identical pairs of socks for £3.60
Work out the cost of 9 pairs of these socks.

3) The price of 36 chocolates is £7.20
Work out the cost of 8 chocolates.

4) Theresa bought 5 theatre tickets for £60
Work out the cost of 9 theatre tickets.

5) Jenny buys 4 folders.
The total cost of these 4 folders is £6.40
Work out the total cost of 7 of these folders.

6) The cost of 15 litres of petrol is £12
Work out the cost of 20 litres of petrol.

7) 3 maths books cost £7.47
Work out the cost of 5 of these.

Value for Money

1) Which of the following offer better value for money?
Working must be shown

a) 200ml of toothpaste for 50p or 400ml of toothpaste for 90p

b) 600g of bananas for 70p or 200g of bananas for 22p

c) 2 litres of paint for £1.60 or 5 litres of paint for £3.50

d) 60 teabags for £1.62 or 40 teabags for £0.96

2) Which of these is the best buy?

20 exercise books for £4.00	35 exercise books for £7.80

3) Hamza needs to buy 2 litres of paint.

At the shop he gets two choices:

500ml for £2.55 or 1 litre for £4.79.

a) Work out which of these would be the best buy for Hamza.

b) How much does he save if he buys the 'best buy' rather than the 'worst buy'?

You must show all your working.

4) Honey pots are sold in two sizes.

A small pot costs 45p and weighs 450g.
A large pot costs 80p and weighs 850g.

Which pot of honey is better value for money?
You must show all your working.

Simplifying - Addition and Subtraction

1) Simplify the following

a) $x + x$

b) $2x + 3x$

c) $5t - 3t$

d) $7y - 6y$

e) $x + 2x + 3x$

f) $3g - g + 6g$

g) $2x - 7x + 8x$

h) $y - 2y - 3y + 6y$

2) Simplify the following

a) $xy + 3xy$

b) $5xy - 2xy$

c) $4x^2y + x^2y$

d) $3xy^2 - 2xy^2$

e) $2x^2y^3 + 4x^2y^3 - 3x^2y^3$

f) $6a^2bc^4 + 5a^2bc^4 - 2a^2bc^4$

3) Simplify the following

a) $x + y + x + y$

b) $2x + 3y + x + 4y$

c) $2a + 4b - a + 2b$

d) $3x + 4y - x - 2y$

e) $6x - 2y + 2x + 5y$

f) $4x - 3y - 2x - 5y$

g) $3t + 4u + 2t - 7u$

h) $2xy + 3t - xy - 4t$

Simplifying - Multiplication

1) Simplify the following
   a) $x \times x$
   b) $x \times x \times x \times x \times x$
   c) $y \times y \times y$

2) Simplify the following
   a) $x^2 \times x^4$
   b) $x^3 \times x^5$
   c) $y \times y^3$
   d) $x^2 \times x \times x^4$
   e) $y^2 \times y^3 \times y^4$

3) Simplify the following
   a) $2x \times x$
   b) $4x \times 3x$
   c) $3t^2 \times 2t$
   d) $4y^2 \times 3y^3$
   e) $x \times 2x^2 \times 3x^3$

4) Simplify the following
   a) $x \times y$
   b) $2x \times 3y$
   c) $5r \times 2s \times 3t$
   d) $6x \times 2y \times z$

5) Simplify the following
   a) $3x \times y$
   b) $4x^2y \times 2x$
   c) $3xy^2 \times 2xy^3$
   d) $6xy \times x^2y^3 \times 2y$
   e) $2x^2y^3 \times 5x^4y^2$
   f) $tu^2 \times t^2u \times 4tu$

Simplifying - Division

1) Simplify the following

a) $x^5 \div x$

b) $y^4 \div y^3$

c) $g^8 \div g^5$

d) $y^4 \div y^2$

e) $x^3 \div x^3$

2) Simplify the following

a) $6x^4 \div x$

b) $12y^5 \div 3y^2$

c) $10g^7 \div 2g^5$

3) Simplify the following

a) $\dfrac{x^6}{x^2}$

b) $\dfrac{x^9}{x^4}$

c) $\dfrac{6x^8}{2x^6}$

4) Simplify the following

a) $\dfrac{x^6 \times x^3}{x^4}$

b) $\dfrac{x^3 \times x^4}{x^2 \times x}$

c) $\dfrac{(x+5)^5}{(x+5)^2}$

5) Simplify the following

a) $20x^6 \div 5x^2$

b) $\dfrac{14x^7}{2x^2}$

c) $\dfrac{8x \times 2x^3}{4x^2}$

Simplifying

1) a) Simplify $4p \times 6q$

b) Simplify $d \times d \times d \times d$

c) Simplify $t^9 \div t^4$

2) a) Simplify $4a + 3c - 2a + c$

b) Simplify $2x - 6c - x + 2c$

3) a) Simplify $5xt + 2xt - 4xt$

b) Simplify $4x + 3y - 2x + 4y$

c) Simplify $m \times m \times m$

d) Simplify $3n \times 2t$

4) Simplify $3x^2 \times 4x^5y^4$

5) Simplify $4x + 3y - 2x + 6y$

6) a) Simplify $t^4 \times t^5$

b) Simplify $a \times a \times a$

7) a) Simplify $x^6 \times x^2$

b) Simplify $10x^2y^4 \div 2xy^2$

8) a) Simplify $3a + 5c - a + 3c$

b) Simplify $x^3 \times x^4$

c) Simplify $4x^2y^4 \times 5xy^2$

9) Simplify $6x + 8y + 2x - 10y$

10) a) Simplify $x \times x \times x \times x$

b) Simplify $2x \times 3y$

11) a) Simplify $pq + 2pq$

b) Simplify $5x + 3y - x - 4y$

12) a) Simplify $6a + 5b - 3b + a$

b) Simplify $x^4 + x^4$

13) a) Simplify $x + y + x + y + x$

b) Simplify $t^2 + t^2 + t^2$

14) a) Simplify $a^3 \times a^3$

b) Simplify $\dfrac{3x^2y \times 4xy^3}{2xy^2}$

15) a) Simplify $3d + e - d + 4e$

b) Simplify $3x^2 - x^2$

c) Simplify $5t + 8d - 2t - 3d$

d) Simplify $\dfrac{(3x + 1)^3}{(3x + 1)}$

Function Machines

1)

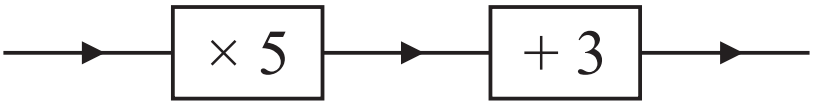

Complete the table for the function machine.

In	Out
4	
7	
	48
	73

2)

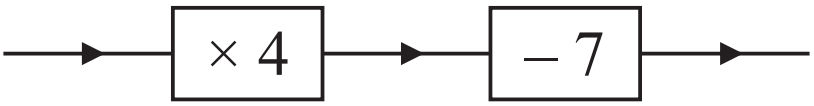

Complete the table for the function machine.

In	Out
-2	
1	
	17
x	

3)

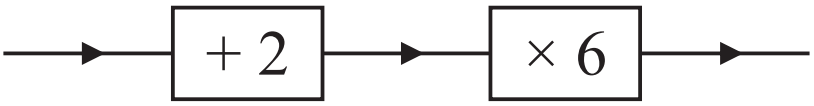

Complete the table for the function machine.

In	Out
-3	
0	
	66
x	

Generating a Sequence - Term to Term

1) Write the first 5 terms of each of these sequences.

a) Start at 2 and add 6.

b) Start at 14 and subtract 3.

c) Start at 4 and subtract 7.

d) Start at 2 and multiply by 3.

e) Start at 64 and divide by 2.

f) Start at 600 and divide by 10.

2) Find the term to term rule for each of these sequences.

a) 4, 7, 10, 13, 16

b) 15, 13, 11, 9, 7

c) 2, -3, -8, -13, -18

d) 7, 14, 28, 56, 112

e) 100, 10, 1, 0.1, 0.01

Properties of Solids

1) Draw a sketch of each of the following solids:

   a) A cube.

   b) A cylinder.

2) Write down the mathematical name of each of these 3-D shapes.

a)

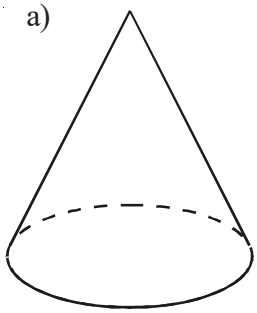

b)

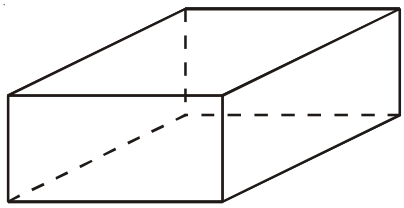

c)

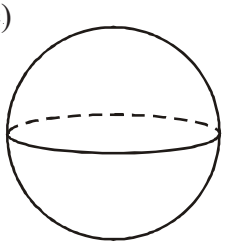

3)

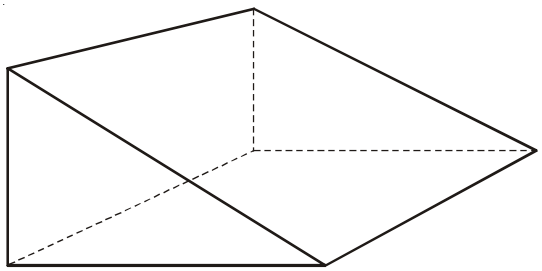

Look at this solid.

   a) What is its name?

   b) How many vertices does it have?

   c) How many edges are there?

   d) How many faces does it have?

4)

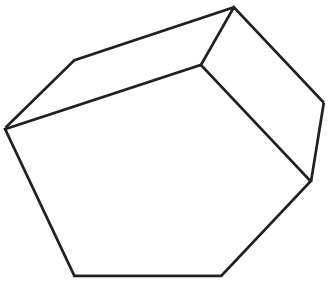

This is a picture of a pentagonal prism.

   a) How many faces does it have?

   b) How many edges does it have?

   c) How many vertices does it have?

Nets

1) Sketch nets of these solids.

a)

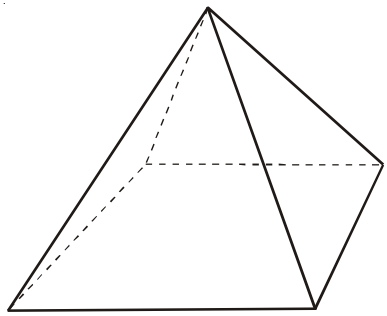

b)

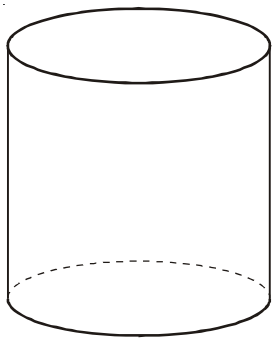

2) On squared paper draw accurate nets of these solids.

a)

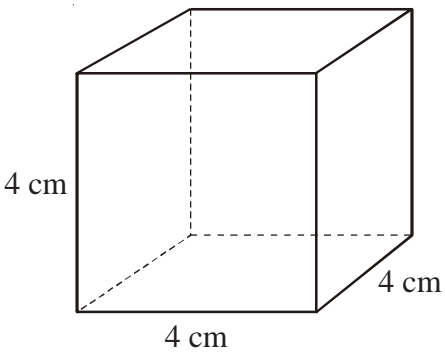

Cube

b)

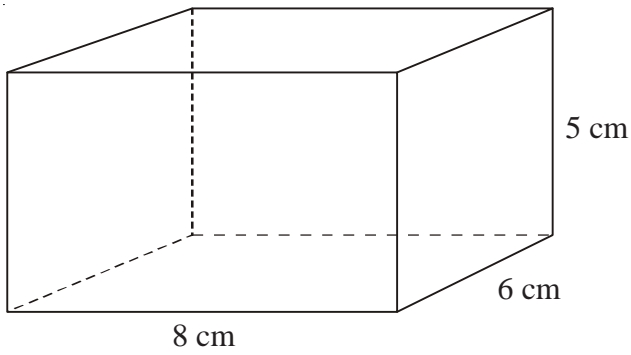

Cuboid

c)

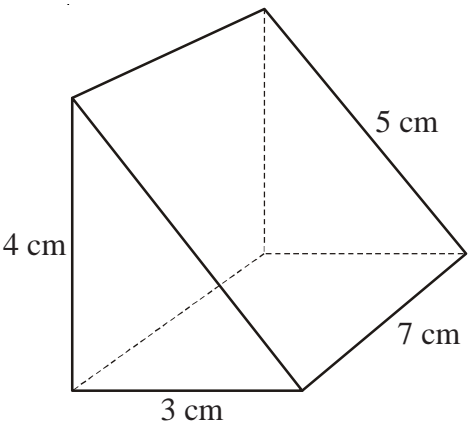

Right-angled triangular prism

d)

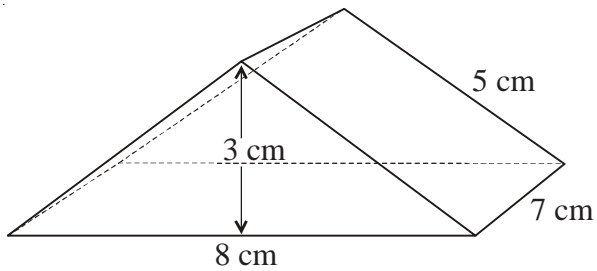

Triangular prism

3) The two nets, below, are folded to make cubes.
Two other vertices will meet at the the dot, A. Mark them with As.
One other vertex will meet at the dot B. Mark it with B.

a)

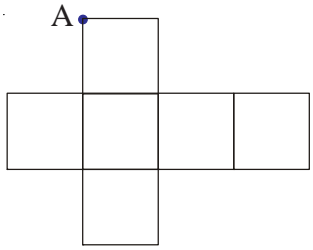

b)

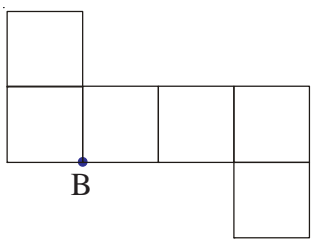

Angles on a Line and at a Point

1)

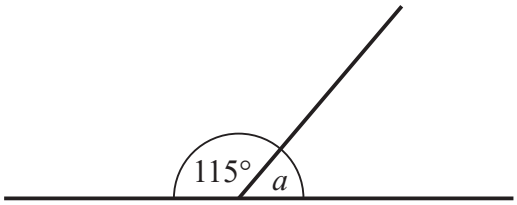

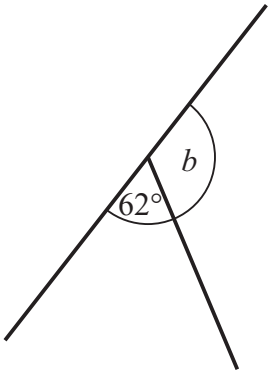

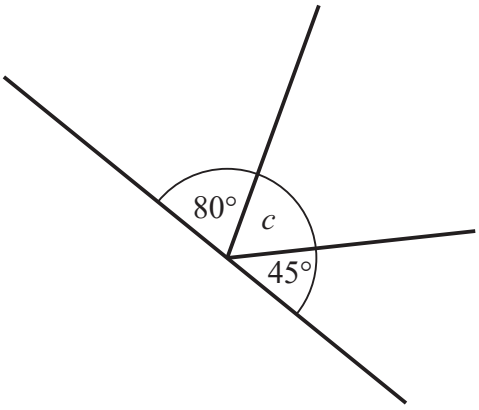

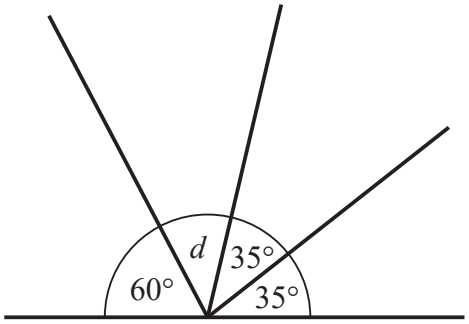

Work out the values of the unknown angles.

2)

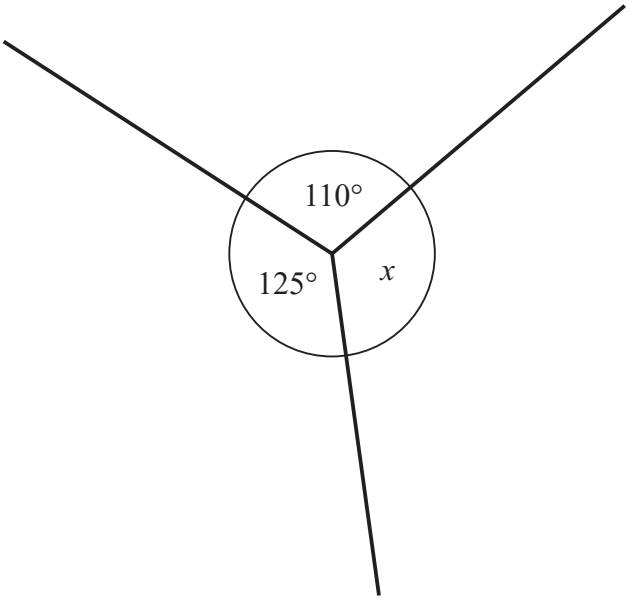

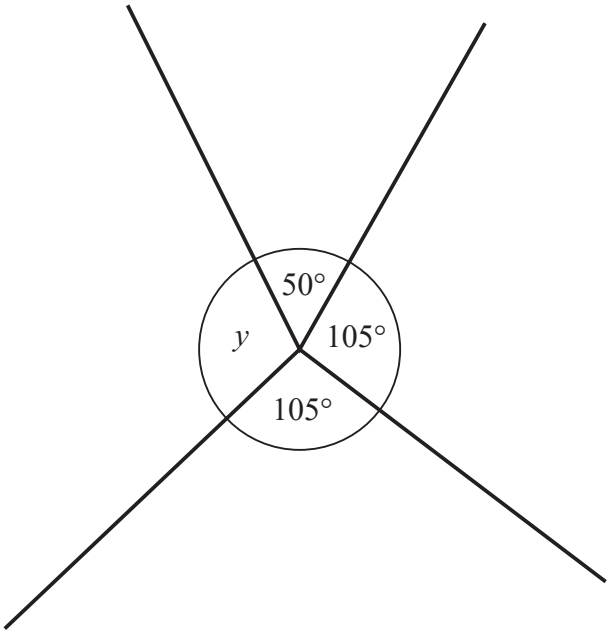

Work out the values of the unknown angles.

Measuring and Drawing Angles

1)

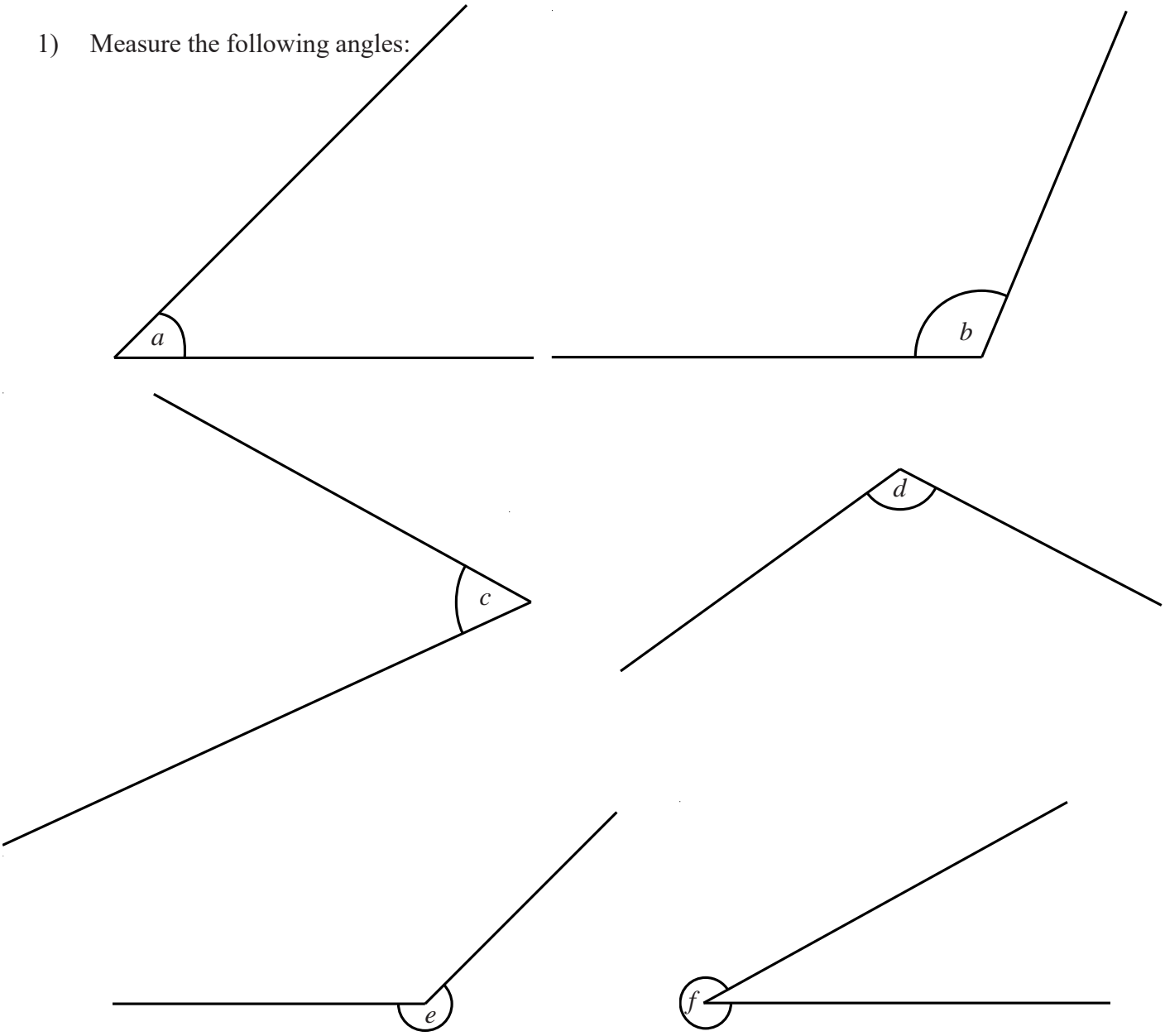

Measure the following angles:

2)

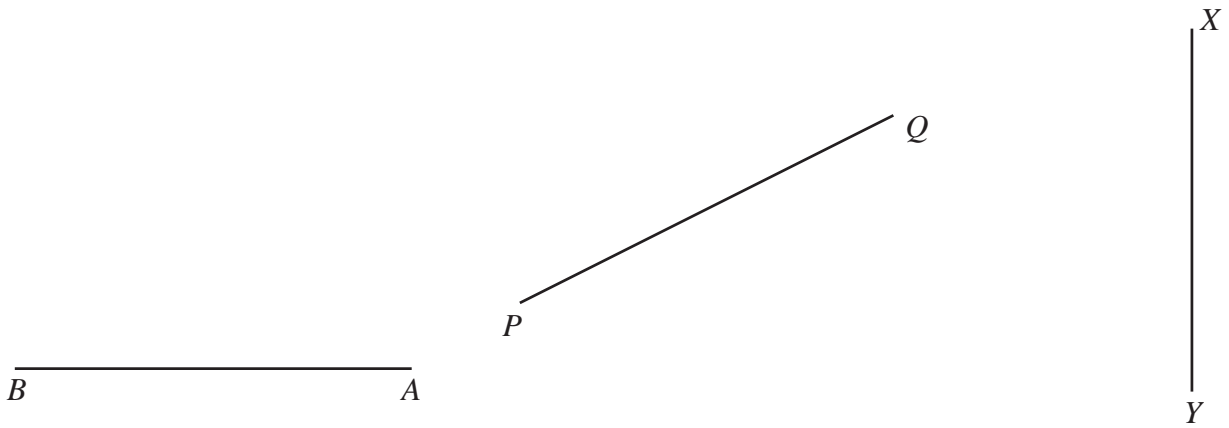

Draw the following angles:

a) Angle $ABC = 60°$

b) Angle $PQR = 127°$

c) Angle $XYZ = 275°$

Drawing a Triangle Using a Protractor

1)

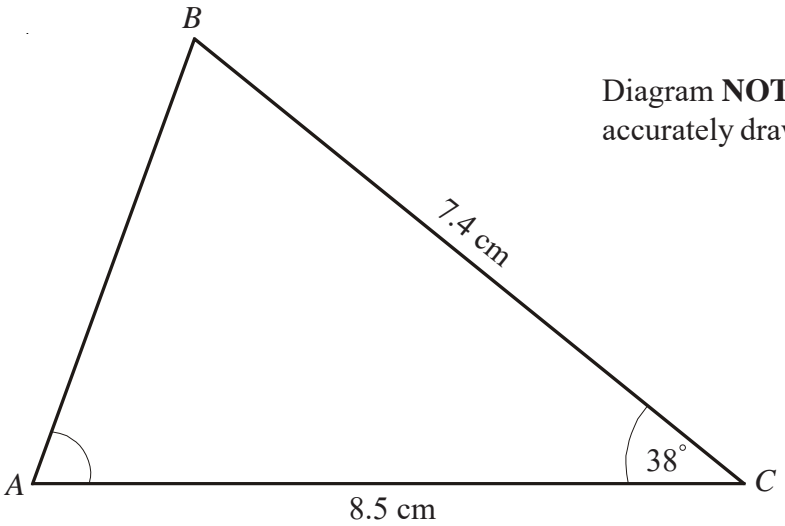

Diagram **NOT** accurately drawn

The diagram shows a sketch of triangle *ABC*.

BC = 7.4 cm
AC = 8.5 cm
Angle *C* = 38°

a) Make an accurate drawing of triangle *ABC*.

b) Measure the size of angle *A* on your diagram.

2)

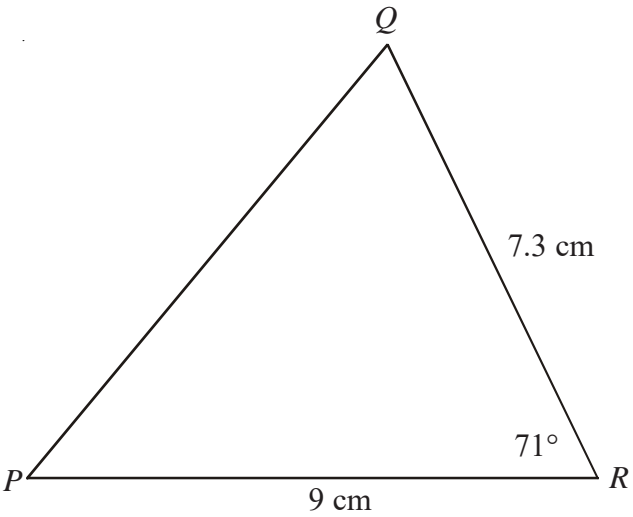

Diagram **NOT** accurately drawn

The diagram shows a sketch of triangle *PQR*.

Make an accurate drawing of triangle *PQR*.

Reflections

1)

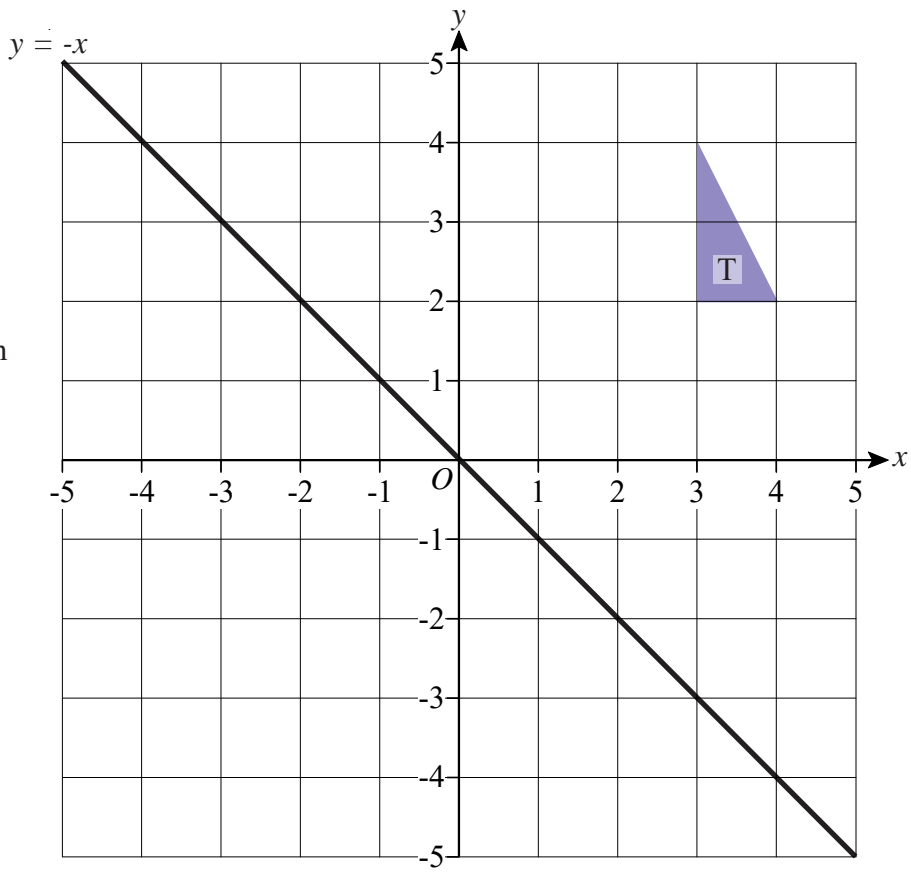

a) Reflect triangle T in the x axis.
Label your new triangle U.

b) Reflect triangle T in the line with equation $y = -x$.
Label your new triangle V.

2)

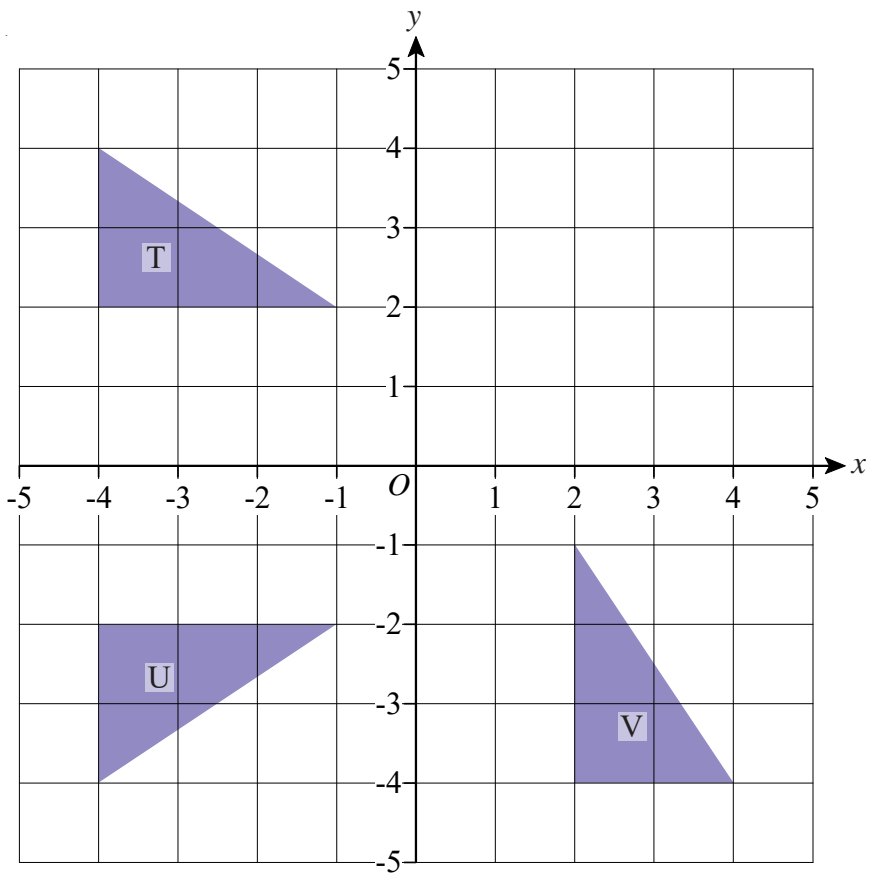

a) Describe fully the single transformation which maps triangle T to triangle U.

b) Describe fully the single transformation which maps triangle T to triangle V.

Rotations

1)

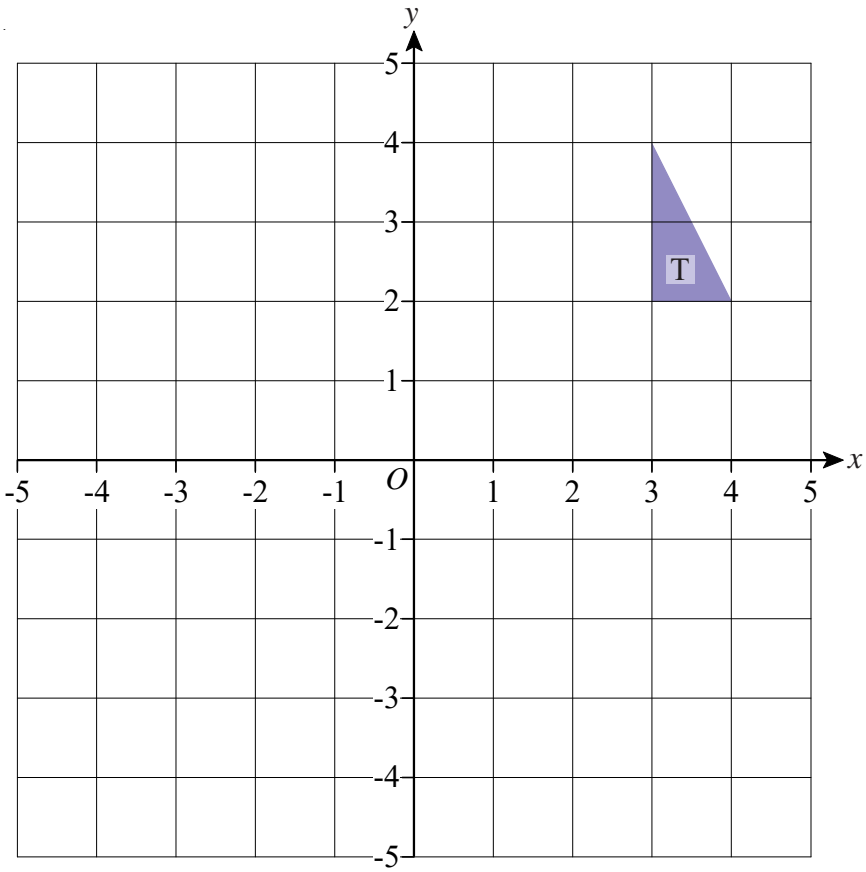

a) Rotate triangle T 90° anti-clockwise about the point (0, 0).
Label your new triangle U.

b) Rotate triangle T 180° about the point (2, 0).
Label your new triangle V.

2)

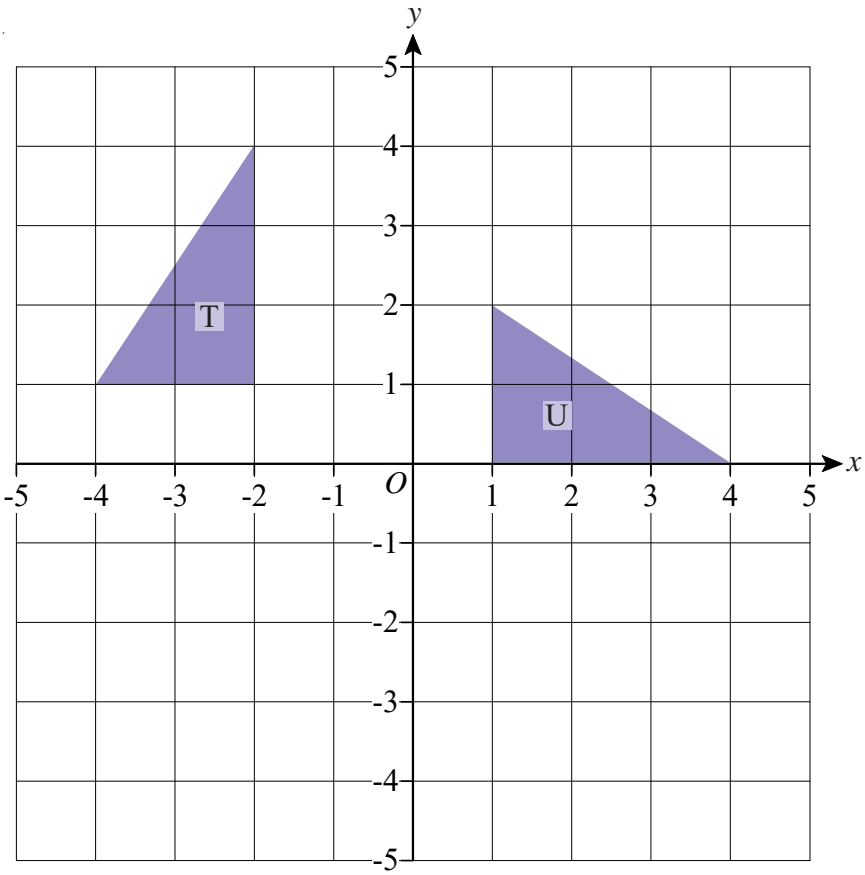

Describe fully the single transformation which maps triangle T to triangle U.

Translations

1)

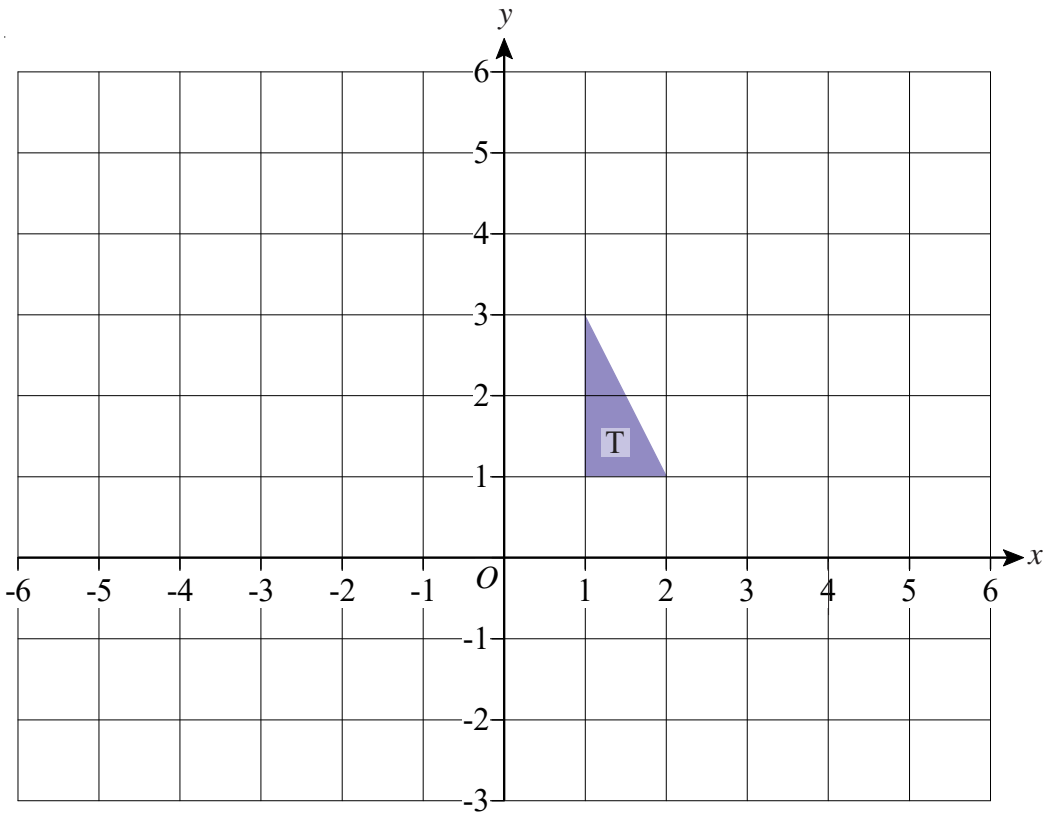

a) Translate triangle T by vector $\begin{bmatrix} -4 \\ 2 \end{bmatrix}$ and label it U.

b) Translate triangle T by vector $\begin{bmatrix} 3 \\ -2 \end{bmatrix}$ and label it V.

2)

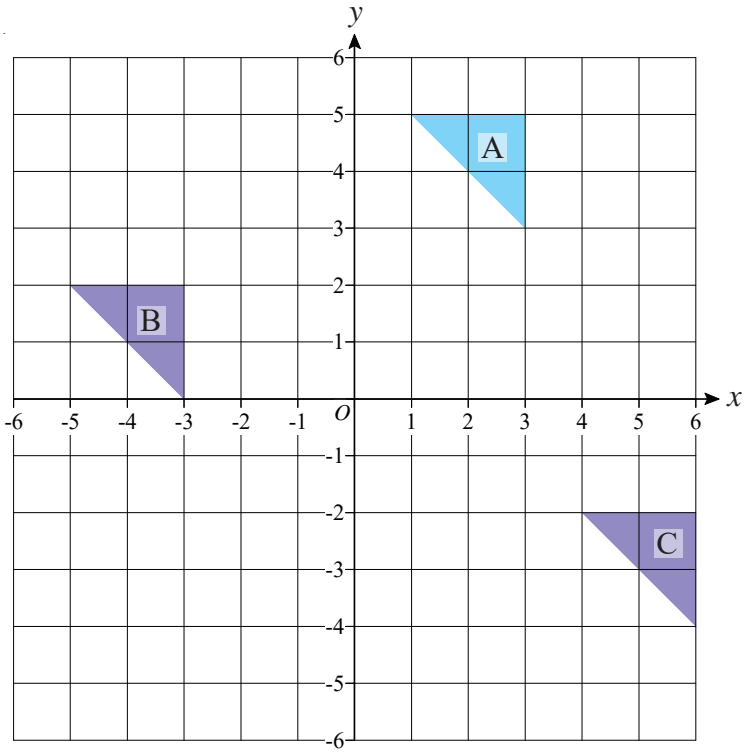

a) Describe fully the single transformation which maps triangle A to triangle B.

b) Describe fully the single transformation which maps triangle A to triangle C.

Perimeters

1) Find the perimeters of the following two shapes.

a)

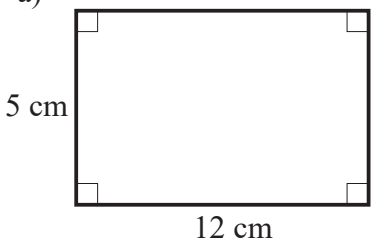

b)

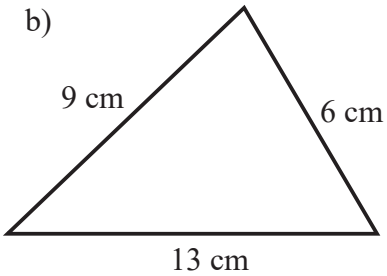

2) The length of a rectangle is 9 cm.
The total perimeter is 30 cm.

Calculate the length of the width of the rectangle.

3)

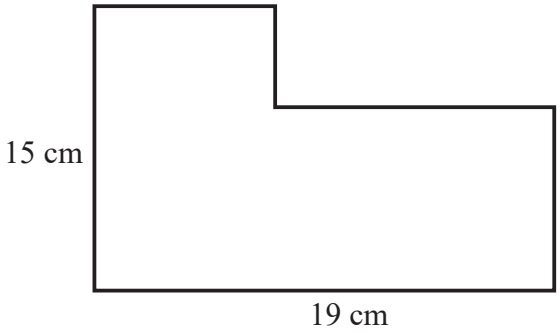

Work out the perimeter of this L shape.

4) This shape is made by cutting out an equilateral triangle from a square.

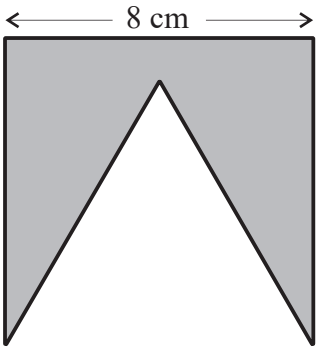

Two of these shapes are then put together to make this shape.

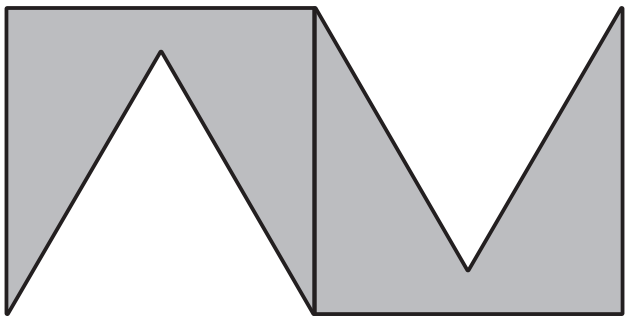

Work out the perimeter of this new shape.

Area of a Rectangle

1) Find the areas of these two rectangles.

a)

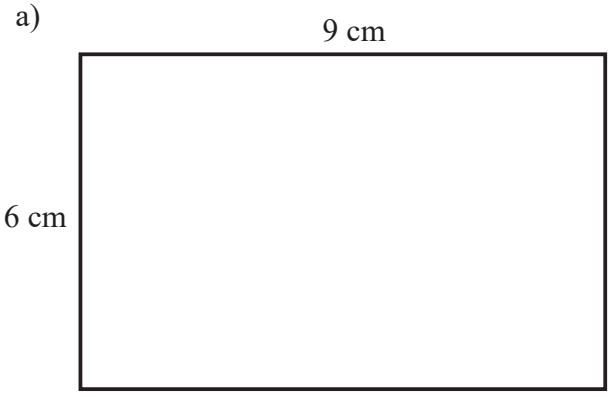

b)

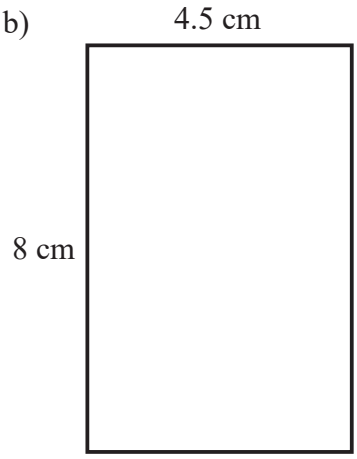

2) Find the size of the missing sides in these two rectangles.

a)

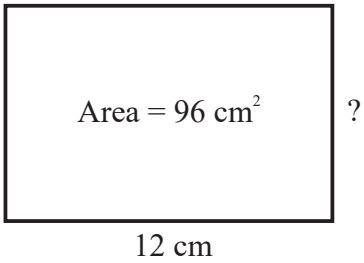

b)

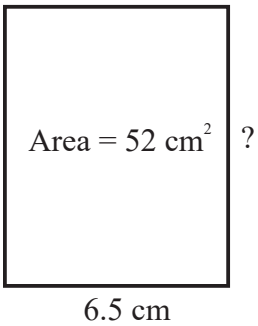

3)

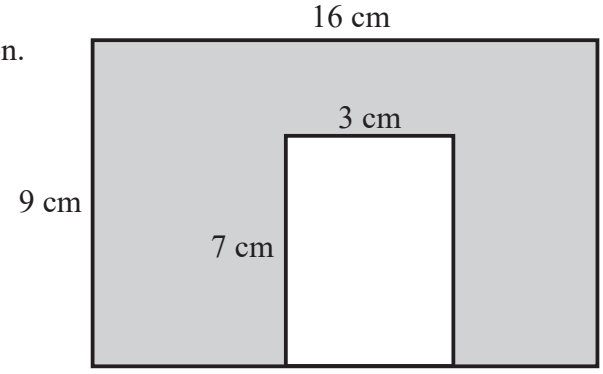

Find the area of the shaded section.

4)

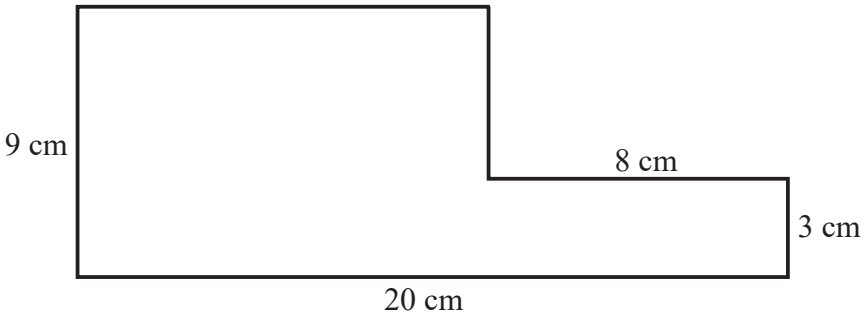

Find the area of the L shape.

Area of a Triangle

1) Find the areas of the following two triangles.

a)

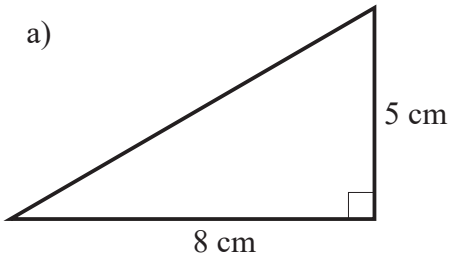

b)

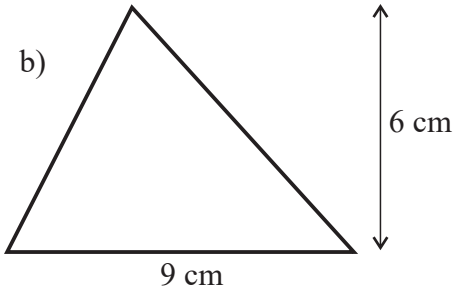

2) Find the missing lengths.

a)

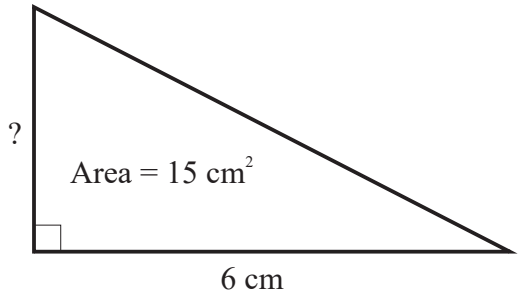

b)

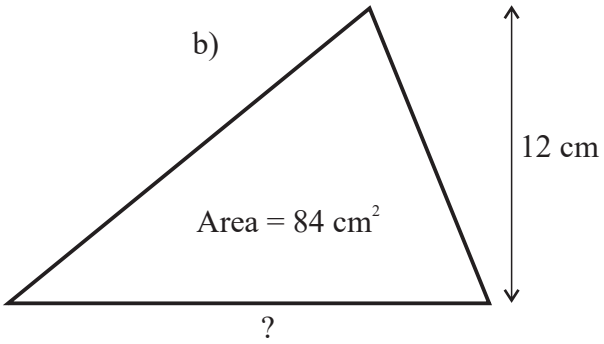

3)

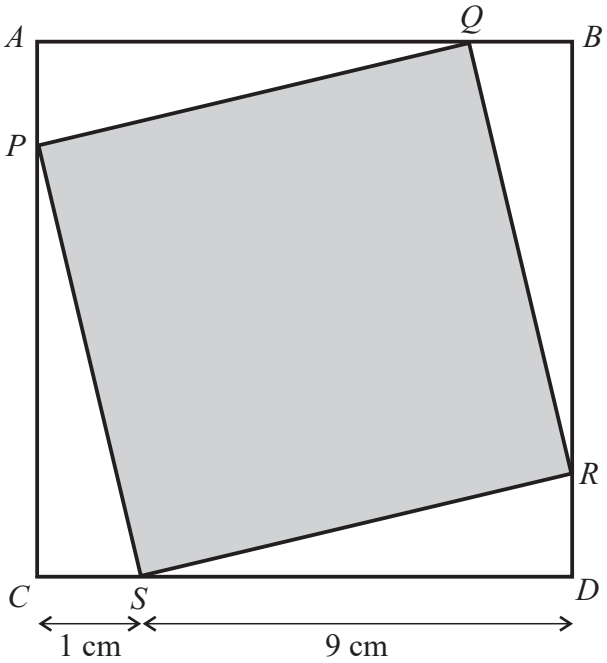

ABCD is a square.

PQRS is a square.

Find the area of the shaded square, *PQRS*.

Area of a Parallelogram

1) Find the area of each of these parallelograms.

a)

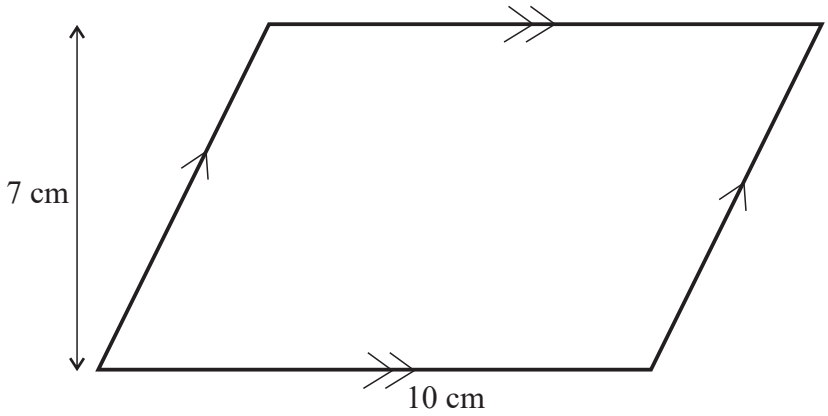

b)

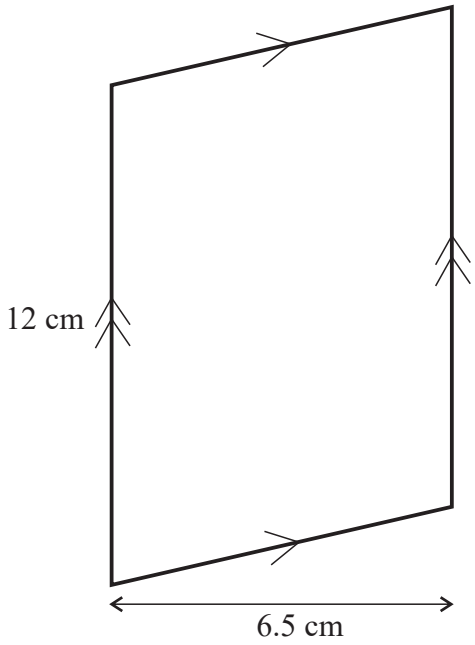

2) Find the missing lengths in these two parallelograms.

a)

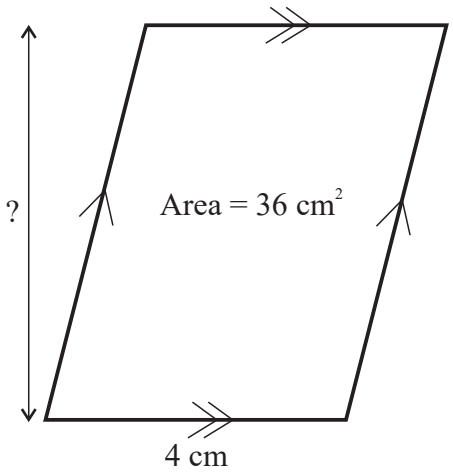

b)

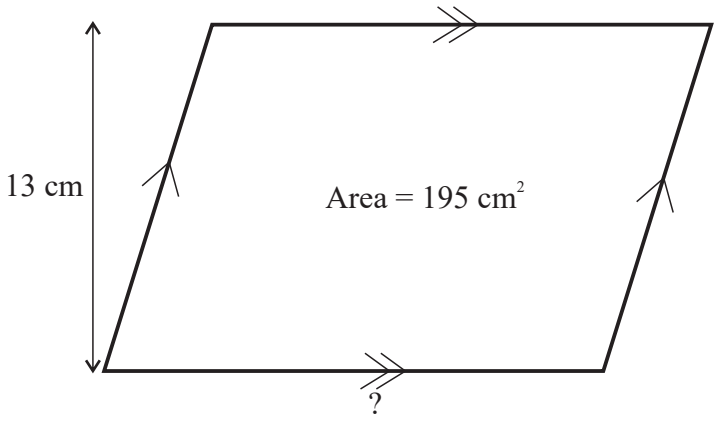

Area of a Trapezium

1)

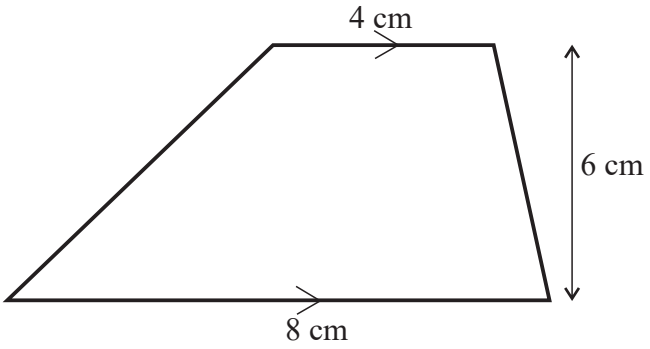

Find the area of this trapezium.

2)

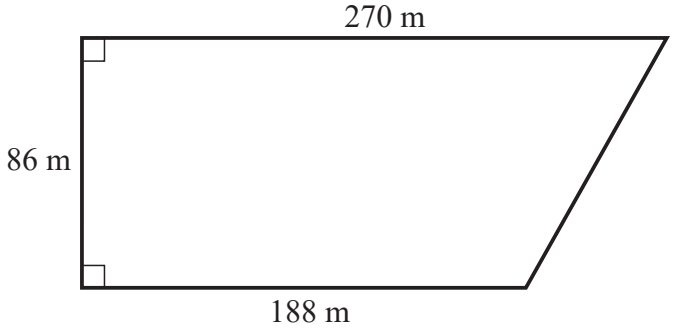

The diagram shows a field.

Work out the area of the field.

3)

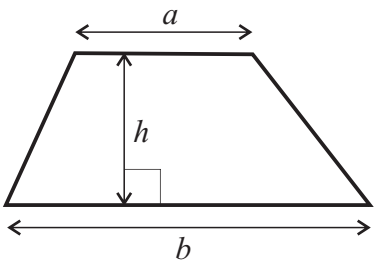

In the trapezium, $a = 6.6$ cm, $b = 8.4$ cm and $h = 3.6$ cm.

Work out the area of the trapezium.

4)

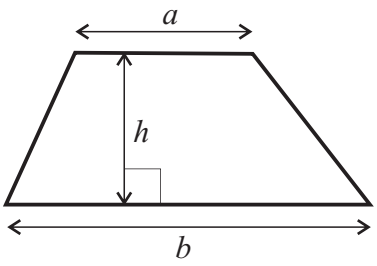

In the trapezium below, the area is 45 cm^2.
$a = 5$ cm and $b = 10$ cm.

Calculate the height, h, of the trapezium.

Listing Outcomes

1) List all the outcomes if two coins are flipped.

2) a) How many possible outcomes are there if three coins are flipped?

   b) List them all - the first one has been done for you: H H H

3) a) How many possible outcomes are there if two six-sided dice are rolled?

   b) List them all.

4) a) How many possible outcomes are there if a coin is flipped and a dice is rolled?

   b) List them all.

5) a) How many possible outcomes are there if two coins are flipped and a dice is rolled?

   b) List them all.

6) How many possible outcomes are there if 6 coins are flipped?

7) If Carly has each fingernail painted at a salon and can choose between red, blue and green for each nail, how many different combinations are there for her to choose from?

Calculating Probabilities

1)

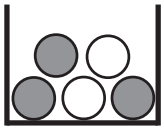

A box contains 3 grey counters and 2 white counters.

A counter is taken from the box at random.

What is the probability of choosing a white counter?

2) There are 3 blue counters, 5 red counters and 7 green counters in a bag.

A counter is taken from the bag at random.

a) What is the probability that a green counter will be chosen?

b) What is the probability that a blue or red counter will be chosen?

3) In a class there are 10 boys and 15 girls.

A teacher chooses a student at random from the class.

Eric says that the probability a boy will be chosen is 0.5 because a student can be either a boy or a girl.

Jenny says that Eric is wrong.

Decide who is correct - Eric or Jenny - giving reasons for your answer.

4) Spinner A has numbers 1 to 4 on it.

Spinner B has numbers 1 to 3 on it.

Both spinners are spun and the numbers on each are added together to give a score.

What is the probability that the score will be

a) 7?

b) 3 or 4?

Mutually Exclusive Events

1) If the probability of passing a driving test is 0.54,
what is the probability of failing it?

2) The probability that a football team will win their next game is $\frac{2}{11}$.
The probability they will lose is $\frac{3}{11}$.
What is the probability the game will be a draw?

3) On the school dinner menu there is only ever one of four options.
Some of the options are more likely to be on the menu than others.
The table shows the options available on any day, together with three of the probabilities.

Food	Curry	Sausages	Fish	Casserole
Probability	0.36	0.41		0.09

a) Work out the probability of the dinner option being Fish.

b) Which option is most likely?

c) Work out the probability that it is a Curry or Sausages on any particular day.

d) Work out the probability that it is **not** Casserole.

4) Julie buys a book every week.
Her favourite types are Novel, Drama, Biography and Romance.
The table shows the probability that Julie chooses a particular type of book.

Type of book	Novel	Drama	Biography	Romance
Probability	0.24	0.16	x	x

a) Work out the probability that she will choose a Novel or a Drama.

b) Work out the probability that she will choose a Biography or a Romance.

The probability that she will choose a Biography is the same as the probability she will choose a Romance.

c) Work out the probability that she will choose a Biography.

Data - Discrete and Continuous

1) Out of the following types of data, decide which is continuous and which is discrete:

The lengths of some roads.

The number of ‘cats eyes’ on a one mile stretch of road.

The time it takes twenty students to complete an English essay.

The number of pages in twenty students English essays.

The weights of sacks of potatoes.

The number of potatoes in some sacks of potatoes.

The depth of water as the tide comes in and goes out.

The number of crackers in some packets of biscuits.

The weight of the crackers in some packs of bicuits.

2) Write a short statement which explains what continuous data is.

3) Write a short statement which explains what discrete data is.

Frequency Tables and Diagrams

A class of pupils is asked to solve a puzzle.
The frequency table below shows the times taken by the pupils to solve the puzzle.

Time (t) in min	Frequency
$0 < t \leqslant 5$	3
$5 < t \leqslant 10$	4
$10 < t \leqslant 15$	5
$15 < t \leqslant 20$	7
$20 < t \leqslant 25$	5

a)

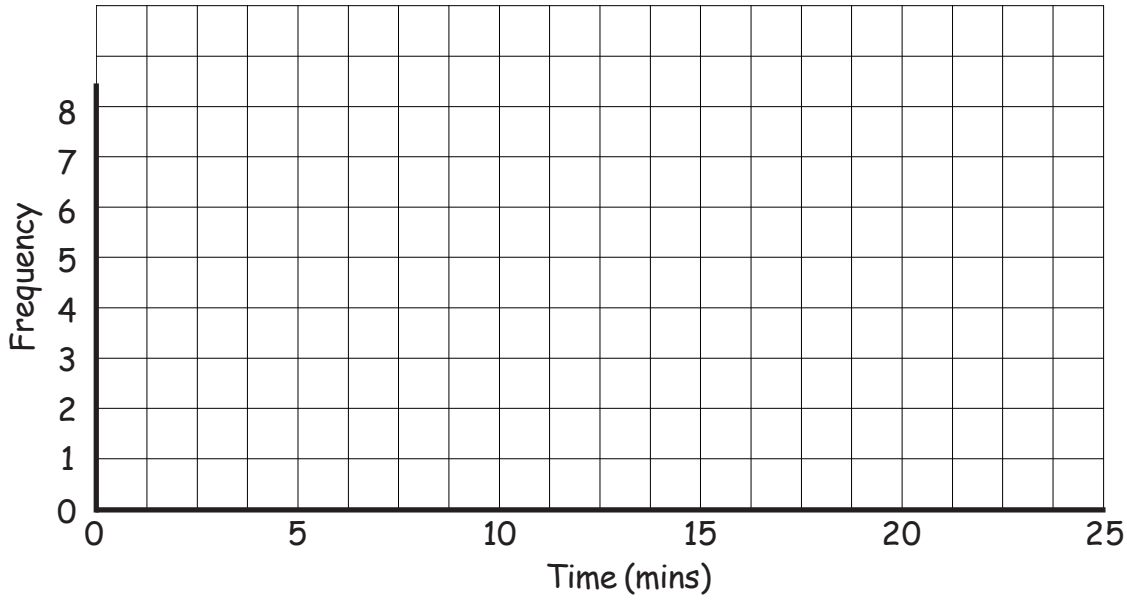

Draw a frequency diagram to show this information.

b)

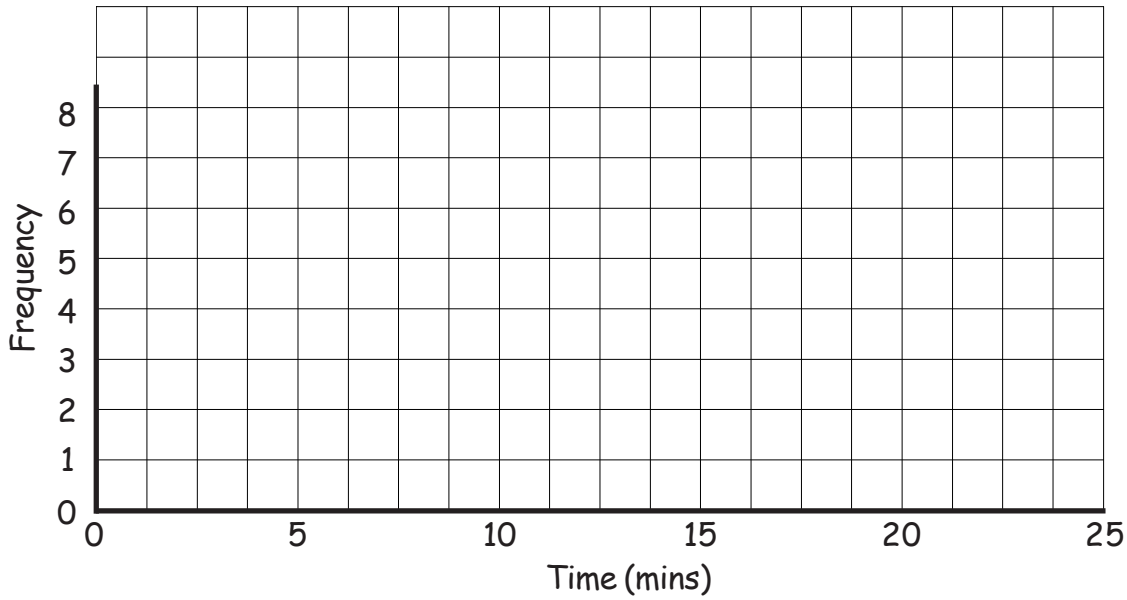

Draw a frequency polygon to show this information.

Frequency Tables and Diagrams

30 students took a test.
The table shows information about how many marks they gained in the test.

Marks (m)	Frequency
$0 < m < 10$	4
$10 < m < 20$	8
$20 < m < 30$	9
$30 < m < 40$	6
$40 < m < 50$	3

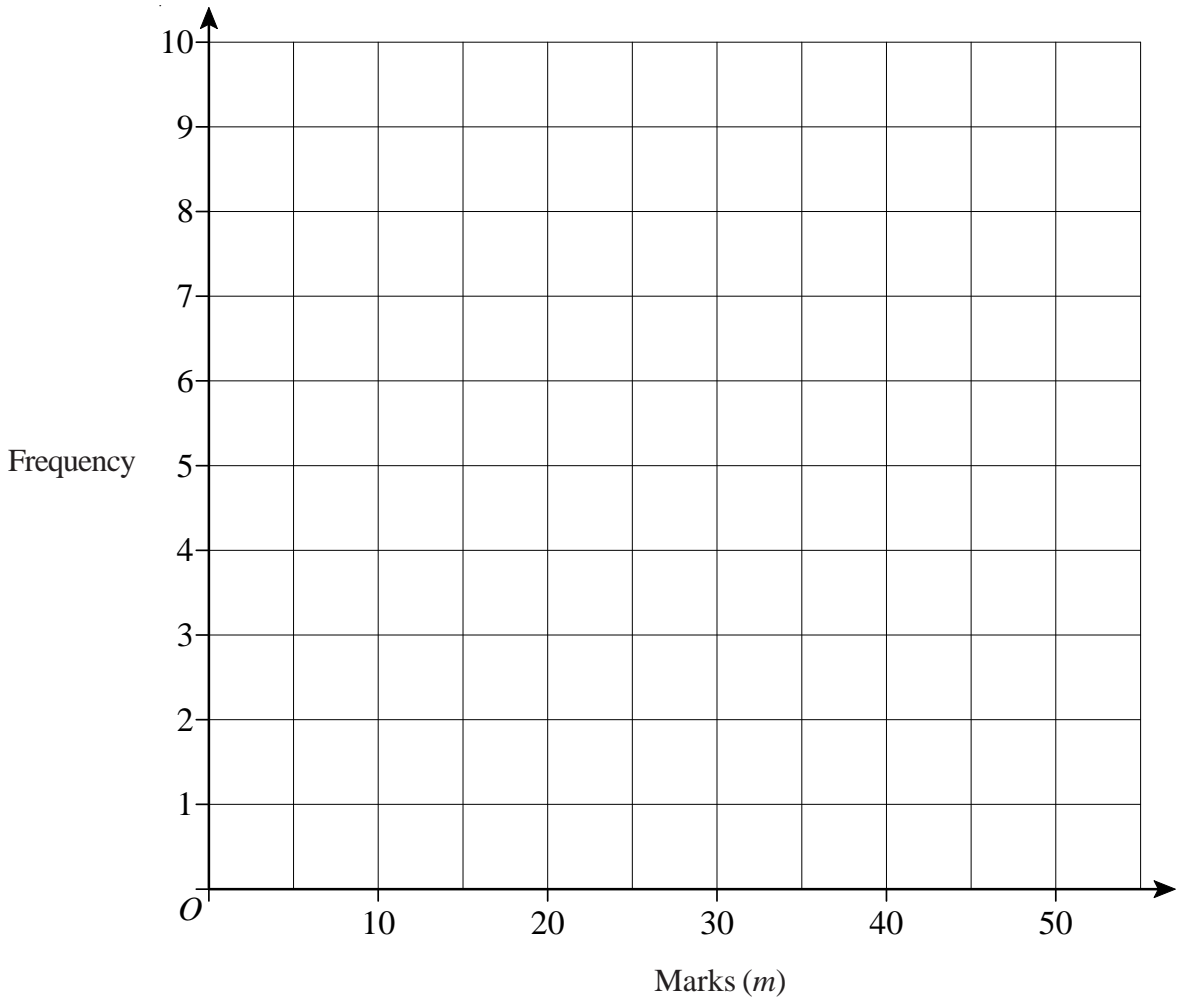

On the grid, draw a frequency polygon for this information.

Frequency Tables and Diagrams

60 students take a Maths test.
The test is marked out of 50.

This table shows information about students' marks.

Maths mark	0 - 10	11 - 20	21 - 30	31 - 40	41 - 50
Frequency	3	13	18	19	7

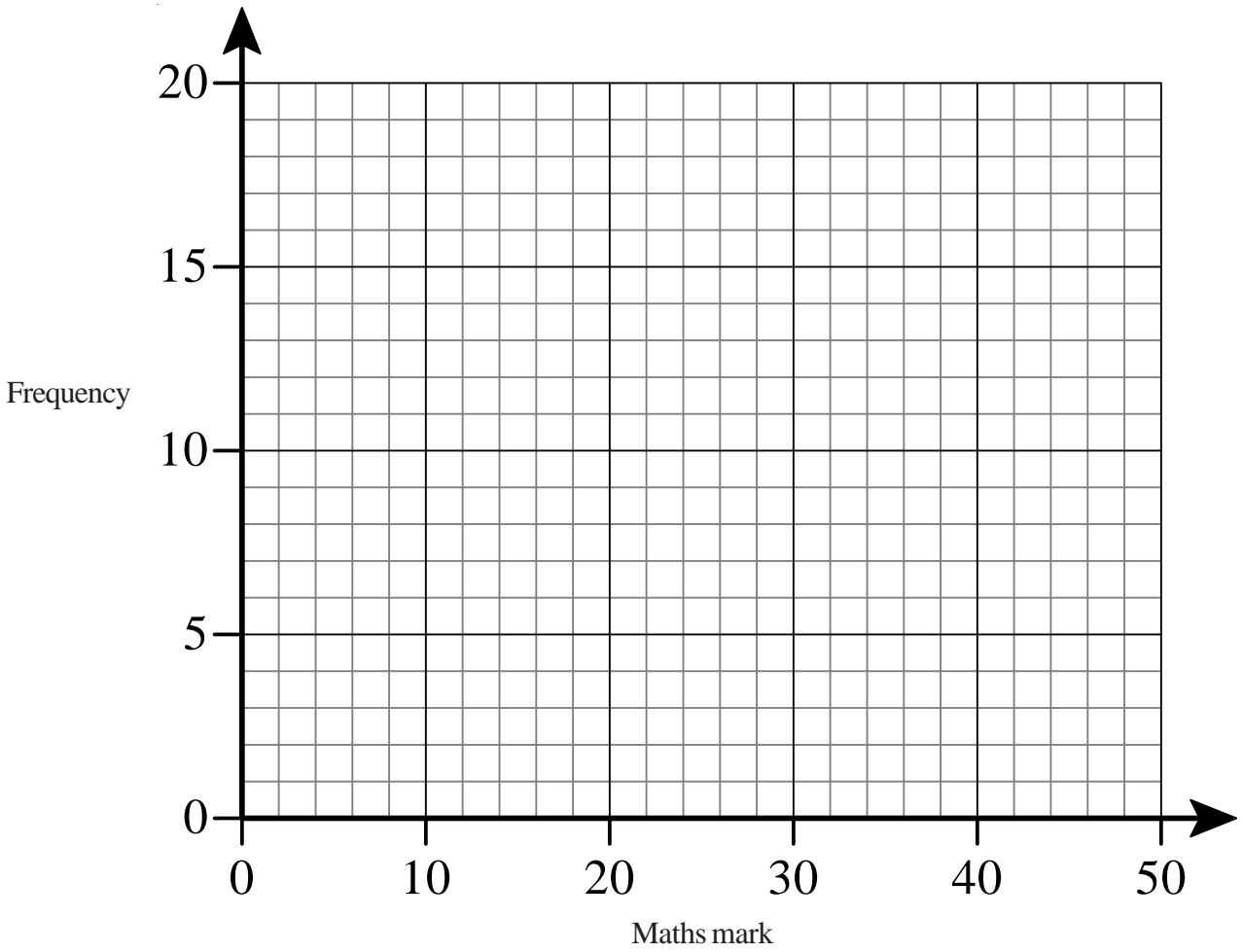

On the grid, draw a frequency polygon to show this information.

Multiplying Decimals

1) Work out

a) 6×0.2

b) 0.2×0.3

c) 0.4×7

d) 0.2×0.8

e) 0.03×0.9

f) 1.5×0.2

2) A box contains 7 books, each weighing 2.5 kg.

Work out the total weight of the box.

3) Jim takes 13 boxes out of his van.

The weight of each box is 25.5 kg.

Work out the total weight of the 13 boxes.

4) Tim has a job which pays £6.85 per hour.

If he works for 34 hours, one week, how much does he earn?

5) Sue has a part-time job and the hourly pay is £7.50 per hour.

How much does she earn if she works for 8.5 hours, one week?

6) Fencing costs £13.25 per metre.

How much does 12.5 m cost?

Dividing Decimals

1) Work out

a) 9 ÷ 0.3

b) 6 ÷ 0.1

c) 12 ÷ 0.4

d) 25 ÷ 0.5

e) 21 ÷ 0.3

f) 15 ÷ 0.2

2) Work out

a) 3.6 ÷ 0.4

b) 0.8 ÷ 0.2

c) 2.4 ÷ 0.4

d) 0.56 ÷ 0.08

e) 5.5 ÷ 0.05

f) 8.1 ÷ 0.09

3) John takes boxes out of his van.
The total weight of the boxes is 4.9 kg
The weight of each box is 0.7 kg
Work out the number of boxes in John's van.

4) Mr Rogers bought a bag of elastic bands for £6
Each elastic band costs 12p.
Work out the number of elastic bands in the bag.

Four Rules of Negatives

1) Work out the following:

a) 2 – 7

b) 4 – 6

c) 1 – 8

d) 0 – 4

2) Work out the following:

a) -3 + 2

b) -7 + 5

c) -3 + 8

d) -9 + 11

3) Work out the following:

a) -1 – 3

b) -4 – 5

c) -7 – 8

d) -2 – 12

4) Work out the following:

a) 6 – -3

b) -3 – -5

c) -9 – -2

d) 1 – -13

5) Work out the following:

a) -3 × 4

b) 5 × -2

c) -4 × -5

d) -6 × -3

6) Work out the following:

a) 12 ÷ -4

b) -20 ÷ -2

c) -15 ÷ 3

d) -100 ÷ -5

Comparing Fractions

1) Put these fractions in order of size, smallest to largest.
Show your working for each question.

a) $\frac{1}{2}$ $\frac{1}{3}$

b) $\frac{3}{5}$ $\frac{2}{3}$

c) $\frac{1}{2}$ $\frac{3}{8}$

2) Put these fractions in order of size, smallest to largest.
Show your working for each question.

a) $\frac{1}{2}$ $\frac{1}{4}$ $\frac{3}{8}$

b) $\frac{3}{5}$ $\frac{1}{2}$ $\frac{3}{4}$

c) $\frac{5}{6}$ $\frac{2}{3}$ $\frac{3}{4}$

3) Put these fractions in order of size, smallest to largest.
Show your working for each question.

a) $\frac{2}{3}$ $\frac{7}{12}$ $\frac{3}{4}$ $\frac{5}{6}$

b) $\frac{5}{8}$ $\frac{2}{3}$ $\frac{3}{24}$ $\frac{7}{12}$

c) $\frac{6}{10}$ $\frac{4}{5}$ $\frac{5}{12}$ $\frac{8}{15}$

4) Ben spent his pocket money this way:

$\frac{7}{20}$ on magazines

$\frac{4}{10}$ on chocolates

$\frac{1}{4}$ on games

Order the items Ben bought by value, largest first.
Show all your working.

Adding and Subtracting Fractions

In all the questions on this page, please give your answers in their simplest form.

1) Work out the following:

a) $\frac{1}{7} + \frac{3}{7}$

b) $\frac{4}{9} + \frac{1}{9}$

2) Work out the following:

a) $\frac{1}{5} + \frac{3}{4}$

b) $\frac{3}{8} + \frac{1}{4}$

c) $\frac{2}{3} + \frac{3}{10}$

d) $\frac{1}{2} + \frac{2}{5}$

3) Work out the following:

a) $\frac{2}{3} + \frac{1}{2}$

b) $\frac{3}{5} + \frac{2}{3}$

c) $\frac{5}{8} + \frac{3}{4}$

d) $\frac{5}{7} + \frac{2}{5}$

4) Work out the following:

a) $2\frac{1}{2} + 1\frac{3}{4}$

b) $1\frac{2}{5} + \frac{2}{3}$

c) $2\frac{1}{6} + 1\frac{1}{2}$

d) $1\frac{3}{7} + \frac{2}{5}$

5) Work out the following:

a) $\frac{3}{4} - \frac{1}{2}$

b) $\frac{5}{7} - \frac{2}{3}$

c) $\frac{5}{8} - \frac{1}{3}$

d) $\frac{8}{9} - \frac{2}{3}$

6) Work out the following:

a) $2\frac{1}{2} - 1\frac{3}{4}$

b) $1\frac{2}{3} - \frac{3}{4}$

c) $3\frac{2}{5} - 1\frac{1}{2}$

d) $2\frac{3}{8} - \frac{3}{5}$

7) Ted received his pocket money on Friday.

He spent $\frac{3}{5}$ of his pocket money on games.

He spent $\frac{1}{10}$ of his pocket money on magazines.

What fraction of his pocket money did he have left?

8) Maisie buys a bag of flour.

She uses $\frac{1}{4}$ to bake a cake and $\frac{2}{5}$ to make a loaf.

a) What fraction of the bag of flour was used?
b) What fraction of the bag of flour is left?

9)

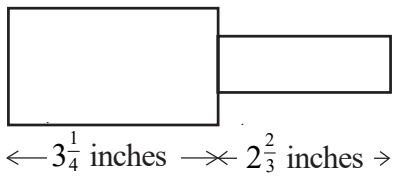

Work out the total length of this shape.
Give your answer as a mixed number.

Finding a Fraction of an Amount

1) Work out these amounts.

a) $\frac{3}{4}$ of £20 b) $\frac{2}{3}$ of 60 kg c) $\frac{3}{8} \times 24$

d) $150 \times \frac{2}{3}$ e) $\frac{2}{9}$ of 180 cm f) $49 \times \frac{4}{7}$

g) $60 \times \frac{1}{4}$ h) $\frac{5}{8}$ of £48 i) $4000 \times \frac{7}{8}$

2) There are 600 apples on a tree and there are maggots in $\frac{3}{5}$ of them.

How many apples have maggots in them?

3) Liz and Lee are travelling in a car from Glasgow to Poole (770 km).

At midday they had already travelled $\frac{5}{7}$ of the total distance.

What distance, in km, had they travelled by midday?

4) A digital camera that cost £49 was sold on eBay for $\frac{3}{7}$ of the original price.

What was the selling price?

5) Yesterday Thomas travelled a total of 175 miles.

He travelled $\frac{2}{5}$ of this distance in the morning.

How many miles did he travel during the rest of the day?

6) Debra received her £15 pocket money on Saturday.

She spent $\frac{1}{3}$ of her pocket money on magazines.

She spent $\frac{2}{5}$ of her pocket money on a necklace.

How much of the £15 did she have left?

Multiplying Fractions

In all the questions on this page, please give your answers in their simplest form.

1) Work out the following:

a) $\frac{1}{2} \times \frac{1}{2}$

b) $\frac{2}{3} \times \frac{1}{3}$

c) $\frac{3}{5} \times \frac{2}{7}$

d) $\frac{4}{7} \times \frac{5}{9}$

2) Work out the following:

a) $\frac{1}{2} \times \frac{2}{3}$

b) $\frac{3}{4} \times \frac{8}{11}$

c) $\frac{2}{9} \times \frac{3}{4}$

d) $\frac{4}{5} \times \frac{1}{12}$

3) Work out the following:

a) $1\frac{1}{2} \times \frac{1}{3}$

b) $\frac{2}{3} \times 2\frac{2}{5}$

c) $3\frac{1}{2} \times 1\frac{1}{2}$

d) $1\frac{2}{7} \times 3\frac{1}{3}$

Dividing Fractions

In all the questions on this page, please give your answers in their simplest form.

1) Work out the following:

a) $\frac{2}{5} \div \frac{3}{4}$

b) $\frac{1}{7} \div \frac{3}{5}$

c) $\frac{4}{9} \div \frac{1}{2}$

d) $\frac{3}{10} \div \frac{5}{9}$

2) Work out the following:

a) $\frac{1}{2} \div \frac{1}{3}$

b) $\frac{3}{7} \div \frac{4}{7}$

c) $\frac{1}{9} \div \frac{2}{3}$

d) $\frac{2}{5} \div \frac{3}{10}$

3) Work out the following:

a) $1\frac{1}{3} \div \frac{1}{4}$

b) $\frac{3}{5} \div 2\frac{2}{3}$

c) $3\frac{2}{3} \div 1\frac{1}{5}$

d) $4\frac{1}{2} \div 1\frac{1}{2}$

BODMAS/BIDMAS

1) $6 \times 5 + 2$

2) $2 + 6 \times 5$

3) $35 - 4 \times 3$

4) $48 \div (14 - 2)$

5) $27 \div (3 + 6)$

6) $27 \div 3 + 6$

7) $(9 + 2) \times 2 + 5$

8) $4 \times (1 + 4) - 6$

9) $6 \times 4 - 3 \times 5$

10) $\dfrac{9+3}{4+2}$

11) $\dfrac{23+9}{7-3}$

12) $\dfrac{7-2^2}{4^2-15}$

13) $\dfrac{5^2+3}{2\times 7}$

14) $\dfrac{5\times 6-4}{13}$

15) $\dfrac{8\times 2-4}{3+1^2}$

16) $\dfrac{12-3\times 2}{14\div 7}$

17) $\dfrac{20-3^2}{10-(5+4)}$

18) $\dfrac{3+9\times 8}{1+6\times 4}$

Calculator Questions

1) Use your calculator to work out

$$\frac{23.7 \times 14.2}{8.4 \times 3.2}$$

Write down all the figures on your calculator display.

2) Use your calculator to work out

$$\frac{\sqrt{21.4}}{5.7 - 2.35}$$

Write down all the figures on your calculator display.

3) Work out $\dfrac{5.8 + 4.65}{3.1^2 + 1.62}$

Write down all the figures on your calculator display.

4) Use your calculator to work out the value of

$$\frac{9.2 \times 16.3}{9.4 - 5.71}$$

Write down all the digits from your calculator.
Give your answer as a decimal.

5) Use your calculator to work out

$$\frac{3}{2.1 + 3.45}$$

Write down all the figures on your calculator display.
You must give your answer as a decimal.

6) Use your calculator to work out

$$\frac{15^2 - 12^2}{\sqrt{9.6 - 3.87}}$$

Write down all the figures on your calculator display.
You must give your answer as a decimal.

7) Use a calculator to work out

$$\sqrt{\frac{22.4 \times 13.9}{3.6}}$$

Write down all the figures on your calculator display.

Money Questions

1) Tony buys

4 kg of potatoes at £1.60 per kilogram

and

2 kg of onions at £1.80 per kilogram.

She pays with a £20 note.

How much change should she receive?

2)

Bags of sweets
£1.50 per bag
Buy 3, get 1 free

How many bags of sweets can you buy for £9?

3)

Cinema Prices

Adult	£2.99
Child	£2.30
Family ticket (2 adults and 2 children	£9.00

a) 1 adult and 7 children went to the cinema.

How much did they pay altogether?

b) 2 adults and 2 children went to the cinema and bought a family ticket.

How much did they save altogether?

Product of Primes

1) List the first seven prime numbers.

2) Express the following numbers as the product of their prime factors:

a) 12

b) 20

c) 30

d) 24

3) Express the following numbers as the product of their prime factors:

a) 64

b) 100

c) 150

4) Express the following numbers as the product of their prime factors:

a) 175

b) 192

c) 315

5) The number 96 can be written as $2^m \times n$, where m and n are prime numbers.
Find the value of m and the value of n.

6) The number 75 can be written as $5^x \times y$, where x and y are prime numbers.
Find the value of x and the value of y.

Squares, Cubes and Roots

1) What is the value of 5^2?

2) What is the value of 8^2?

3) These are the first five square numbers: 1, 4, 9, 16, 25
   a) What is the sixth square number?
   b) What is the 10th square number?

4) Which square number lies between 60 and 70?

5) What is the value of 2^3?

6) What is the value of 4^3?

7) Work out $1^3 + 2^3 + 3^3$

8) Work out $\sqrt{25}$

9) Work out $\sqrt{49}$

10) Work out the value of $\sqrt{121} \times \sqrt{121}$

11) Match together cards with the same answer

9^2	$\sqrt{9}$	81	5^3
2^5	125	32	3

Working with Indices

1) Evaluate the following:

a) 2^3

b) 3^2

c) 10^4

2) Evaluate the following:

a) 2^8

b) 6^4

c) 5^6

3) Find the value of

a) $2^4 + 3^2$

b) $5^2 - 2^3$

c) $1^2 + 2^2 + 3^2$

4) Find the value of

a) $5^4 + 6^3$

b) $3^4 \times 2^5$

c) $9^3 - 6^3$

5) Find the value of

$2^2 + 3^2 + 5^2 + 7^2 + 11^2 + 13^2 + 17^2$

Decimals and Fractions

Write the following fractions as decimals

1) $\frac{3}{10}$

2) $\frac{7}{10}$

3) $\frac{9}{100}$

4) $\frac{1}{2}$

5) $\frac{3}{4}$

6) $\frac{2}{5}$

7) $\frac{7}{20}$

8) $\frac{1}{3}$

9) $\frac{1}{8}$

10) $\frac{5}{8}$

Fractions, Percentages, Decimals

1) Write the following fractions as decimals and percentages:

eg. $\frac{1}{10} \xrightarrow{1 \div 10} 0{\cdot}1 \xrightarrow{0.1 \times 100} 10\%$

a) $\frac{3}{10}$ =

b) $\frac{1}{5}$ =

c) $\frac{2}{5}$ =

d) $\frac{1}{4}$ =

e) $\frac{3}{4}$ =

f) $\frac{1}{2}$ =

g) $\frac{1}{3}$ =

2) Fill in the blanks in the table below:

Fraction	Decimal	Percentage
$\frac{6}{10}$		
	0.2	
	0.9	
		40%
		25%
$\frac{4}{5}$		
$\frac{12}{100}$		
	$0.\dot{3}$	
		70%

Reciprocals

1) Write down the reciprocal of

a) 8

b) 3

c) 1

d) 12

2) Write down the reciprocal of

a) $\frac{1}{2}$

b) $\frac{1}{3}$

c) $\frac{4}{3}$

d) $\frac{5}{8}$

3) Write down the reciprocal of

a) 0.1

b) 0.5

c) 0.2

4) Why can't we have a reciprocal of 0?

Percentage of an Amount with a Calculator

1) Work out:

a) 21% of £340

b) 64% of £1080

c) 36% of £800

d) 98% of £13

2) Work out:

a) 17.5% of £58

b) 20% of £5.40

c) 61.7% of £2000

d) 17.5% of £68.40

3) A computer costs £406 plus VAT at 20%.
Work out the total cost of the computer.

4) A car is usually priced at £9800 but now has a discount of 8%.
What is the new price of the car?

5) 9500 people attend a festival and 22% of them are children.
How many children are at the festival?

6) 65% of a car, by weight, is steel and iron.
If a car weighs 1100 kg, what is the weight of steel and iron in the car?

7) Tony earns £17800 per year and receives a 3.8% pay rise.
How much does he now earn?

Percentage of an Amount without a Calculator

1) Work out:

   a) 10% of £170

   b) 10% of £6800

   c) 10% of £923

   d) 10% of £16

2) Work out:

   a) 20% of £60

   b) 30% of £90

   c) 15% of £800

   d) 15% of £68

3) Work out:

   a) 35% of £80

   b) 90% of £160

   c) 17.5% of £600

   d) 17.5% of £850

4) Work out:

   a) 15% of £4.60

   b) 40% of £2.80

   c) 17.5% of £3.20

   d) 97.5% of £24

5) The normal price of a jacket is £54.
   In a sale, the price is reduced by 30%
   What is the sale price?

6) A football costs £14 plus 20% VAT.
   How much is the football?

Change to a Percentage with a Calculator

1) Write the following as percentages, giving all your answers to 1 decimal place.

a) 12 out of 34

b) 62 out of 85

c) 113 out of 153

d) 2150 out of 3452

2) Sarah sat a Science test and got a score of 64 marks out of 112 possible marks.

What was her mark as a percentage?
Give your answer to 1 decimal place.

3) In a class of 32 students, 18 of them are boys.

What percentage of the class are boys?
Give your answer to 1 decimal place.

4) In a French class there are 13 girls and 6 boys.

What percentage of the class are girls?
Give your answer to 1 decimal place.

5) A new car usually costs £8500.

Henry gets a discount of £1000.

What is the discount as a percentage of the usual cost?
Give your answer to 1 decimal place.

6) Write out £148 as a percentage of £600.
Give your answer to 1 decimal place.

7) In a wood there are 200 oak trees, 650 silver birch trees and 400 wild cherry trees.

What percentage of the trees are oak trees?

8) In England in 2010 there were 68820 deaths caused by cancer.

Of these deaths, 37500 were caused by smoking.

What percentage of deaths due to cancer were caused by smoking?
Give your answer to 1 decimal place.

Change to a Percentage without a Calculator

1) Write the following as percentages.

   a) 12 out of 50

   b) 15 out of 25

   c) 8 out of 10

   d) 11 out of 20

   e) 4 out of 5

   f) 32 out of 40

   g) 12 out of 80

   h) 640 out of 800

   i) 36 out of 60

2) Tim got 17 out of 20 in a French test.
   Write 17 out of 20 as a percentage.

3) Write £19 as a percentage of £25

4) Work out £14 as a percentage of £40

5) A baker burnt 12 loaves out of the 200 loaves he baked.
   What percentage of the 200 loaves did he burn?

6) What is £380 as a percentage of £400?

7) What is £22 as a percentage of £40?

8) If there are 9 girls and 11 boys in a class, what percentage of the class are girls?

Percentages

1) Find the following to the nearest penny:
   a) 23% of £670
   b) 12% of £580
   c) 48% of £64
   d) 13% of £7.50
   e) 87% of £44
   f) 15.7% of £7000
   g) 23.8% of £980
   h) 34% of £16.34
   i) 48.6% of £971.26
   j) 78.24% of £12.82
   k) 42.15% of £7876.42
   l) 0.57% of £60000

2) Find the following:
   a) 10% of £700
   b) 10% of £400
   c) 10% of £350
   d) 10% of £530
   e) 10% of £68
   f) 10% of £46
   g) 10% of £6.50
   h) 10% of £12.20
   i) 20% of £600
   j) 30% of £900
   k) 60% of £800
   l) 20% of £650
   m) 40% of £320
   n) 15% of £300
   o) 15% of £360
   p) 65% of £12000
   q) 45% of £64
   r) 85% of £96
   s) 17.5% of £800
   t) 17.5% of £40
   u) 17.5% of £8.80

3) Change the following to percentages, giving all answers to 1 decimal place:
   a) 6 out of 28
   b) 18 out of 37
   c) 42 out of 83
   d) 24 out of 96
   e) 73 out of 403
   f) 234 out of 659
   g) 871 out of 903
   h) 4.7 out of 23
   i) 6.9 out of 79
   j) 14.8 out of 23.6
   k) 65.8 out of 203.7

4) Change the following to percentages:
   a) 46 out of 100
   b) 18 out of 50
   c) 7 out of 25
   d) 23 out of 25
   e) 9 out of 20
   f) 16 out of 20
   g) 7 out of 10
   h) 9.5 out of 10
   i) 10 out of 40
   j) 16 out of 40
   k) 30 out of 40
   l) 12 out of 40
   m) 28 out of 80
   n) 32 out of 80
   o) 60 out of 80
   p) 3 out of 5
   q) 4 out of 5
   r) 15 out of 75
   s) 24 out of 75
   t) 30 out of 75

5) A shop gives a discount of 20% on a magazine that usually sells for £2.80. Work out the discount in pence.

6) A television costs £596 plus VAT at 17.5%.
   Work out the cost of the television including VAT.

7) Peter has 128 trees in his garden.
   16 of the trees are pear trees.
   What percentage of the trees in his garden are pear trees?

8) Jane scored 27 out of 42 in a Maths test and 39 out of 61 in a Science test.
   What were her percentages in both subjects to 1 decimal place?

9) In class 9A there are 7 girls and 18 boys.
   What percentage of the class are girls?

10) A shop decides to reduce all the prices by 15%.
    The original price of a pair of trainers was £70. How much are they after the reduction?

11) VAT at 17.5% is added to the price of a car. Before the VAT is added it cost £18000.
    How much does it cost with the VAT?

Rounding to Significant Figures

1) Round the following numbers to 1 significant figure:

a) 428

b) 783

c) 5608

d) 3 521

e) 21 999

f) 793 041

2) Round the following numbers to 2 significant figures:

a) 846

b) 2 647

c) 3 552

d) 46 817

e) 89 711

f) 195 084

3) Round the following numbers to 3 significant figures:

a) 91 249

b) 64 182

c) 223 058

d) 389 512

e) 7 761 223

f) 4 997 124

4) Work out the following and give your answer to 3 significant figures:

a) 216 × 348

b) 7721 × 609

c) 8714 × 2198

5) Round the following numbers to 1 significant figure:

a) 0.00618

b) 0.00482

c) 0.00006492

d) 0.004981

6) Round the following numbers to 2 significant figures:

a) 0.035812

b) 0.00082477

c) 0.0038611

d) 0.000037211

7) Round the following numbers to 3 significant figures:

a) 0.00143229

b) 0.000721981

c) 0.0000044251

d) 0.000668821

8) Round the following numbers to 3 significant figures:

a) 47.84122

b) 9.778112

c) 12.35913

9) Work out the following and give your answer to 3 significant figures:

a) 15 ÷ 0.38

b) 0.31 ÷ 0.16

c) 208 × 366

Estimating Answers

1) Work out an estimate for $\dfrac{304 \times 9.96}{0.51}$

2) Work out an estimate for $\dfrac{6.7 \times 192}{0.051}$

3) Work out an estimate for $\dfrac{32 \times 4.92}{0.21}$

4) Work out an estimate for $\dfrac{3880}{236 \times 4.85}$

5) Work out an estimate for $\dfrac{7.18 \times 19.7}{0.47}$

Exchanging Money

1) Lance goes on holiday to France.
The exchange rate is £1 = 1.15 Euros.

He changes £350 into Euros.

a) How many Euros should he get?

In France, Lance buys a digital camera for 115 Euros.

b) Work out the cost of the camera in pounds.

2) Whilst on holiday in Spain, Gemma bought a pair of sunglasses for 77 Euros.
In England, an identical pair of sunglasses costs £59.99.
The exchange rate is £1 = 1.40 Euros.

In which country were the glasses the cheapest, and by how much?
Show all your working.

3) Luke buys a pair of trainers in Switzerland.
He can pay either 86 Swiss Francs or 56 Euros.
The exchange rates are:
£1 = 2.10 Swiss Francs
£1 = 1.40 Euros

Which currency should he choose to get the best price, and how much would he save?
Give your answer in pounds (£).

4) The exchange rate in London is £1 = €1.14
The exchange rate in Paris is €1 = £0.86

Tony wants to change some pounds into euros.

In which of these cities would Tony get the most euros?
All working must be shown.

Expanding Brackets

1) Expand these brackets

a) $2(x + 3)$

b) $3(2x + 4)$

c) $5(3p - 2q)$

d) $4(x^2 + 2y^2)$

e) $6(r - r^2)$

2) Expand these brackets

a) $x(x - 2)$

b) $x(3x + 5)$

c) $p(3p - 7q)$

d) $y(y + 6y^2)$

e) $x(r + r^2)$

3) Expand these brackets

a) $2x(x - 5)$

b) $4x(2x + 3)$

c) $5p(4p - 2q)$

d) $2y(3y + 4x^2)$

e) $x(x + r^2)$

4) Expand these brackets

a) $x(x^2 - 2)$

b) $3x(2x^3 + 1)$

c) $5p^2(4p - 2)$

d) $2y^2(3y^3 + 4y)$

e) $2xy(x + y^2)$

Simple Factorisation

1) Factorise

a) $2x + 4$

b) $2y + 10$

c) $3x + 12$

d) $3x - 6$

e) $5x - 15$

2) Factorise

a) $p^2 + 7p$

b) $x^2 + 4x$

c) $y^2 - 2y$

d) $p^2 - 5p$

e) $x^2 + x$

3) Factorise

a) $2x^2 + 6x$

b) $2y^2 - 8y$

c) $5p^2 + 10p$

d) $7c^2 - 21c$

e) $6x^2 + 9x$

4) Factorise

a) $2x^2 - 4xy$

b) $2t^2 + 10tu$

c) $6x^2 - 8xy$

d) $3x^2y^2 + 9xy$

Substitution

1) $y = 5x$

a) Work out the value of y when $x = 3$

b) Work out the value of y when $x = -2$

2) $y = 2x + 7$

a) Work out the value of y when $x = 4$

b) Work out the value of y when $x = -3$

3) $y = 2x + 4t$

$x = 6$

$t = 1$

Work out the value of y.

4) $y = 2a - 3b$

$a = 4$

$b = -2$

Work out the value of y.

5) $v = 3a + 5b$

$a = 6$

$b = -3$

Work out the value of v.

6) $y = x^2$

a) Work out the value of y when $x = 6$

b) Work out the value of y when $x = -4$

7) $y = 2x^2$

a) Work out the value of y when $x = 5$

b) Work out the value of y when $x = -3$

8) $y = 3x^2 + 2x$

a) Work out the value of y when $x = 2$

b) Work out the value of y when $x = -4$

9) $v = u^2 + 5as$

$u = 6$
$a = 2.5$
$s = 9$

Work out the value of v.

10) $y = p - 2qx^2$

$p = -10$

$q = 2$

$x = -5$

Work out the value of y.

11) $v^2 = u^2 + 2as$

$u = 6$
$a = 2.5$
$s = 9$

Work out the value of v.

12) $v^2 = u^2 + 2as$

$u = 3$
$a = 9.8$
$s = 12$

Work out the value of v.
Give your answer correct to 1 decimal place

13) $s = ut + 0.5at^2$

$a = 9.8$
$t = 5$
$u = 7$

Work out the value of s.

Straight Line Graphs

1)

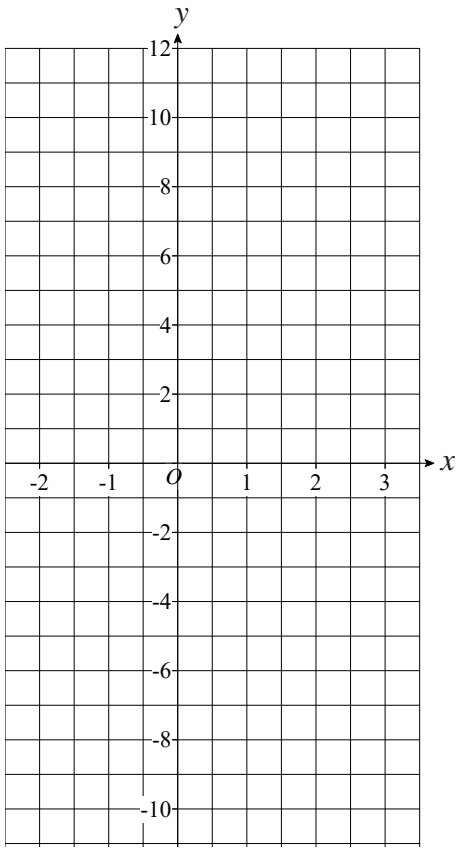

a) Complete the table of values for $y = 4x - 2$

x	-2	-1	0	1	2	3
y	-10		-2			10

b) On the grid, draw the graph of $y = 4x - 2$, for values of x from -2 to 3.

c) Use the graph to find the value of y when $x = 2.5$

d) Use the graph to find the value of x when $y = -8$

2)

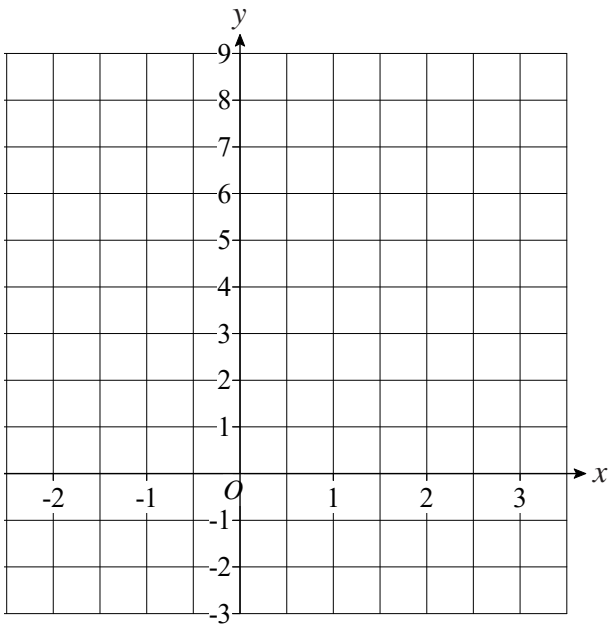

a) Complete the table of values for $y = 2x + 2$

x	-2	-1	0	1	2	3
y		0	2			

b) On the grid, draw the graph of $y = 2x + 2$.

Straight Line Graphs

1)

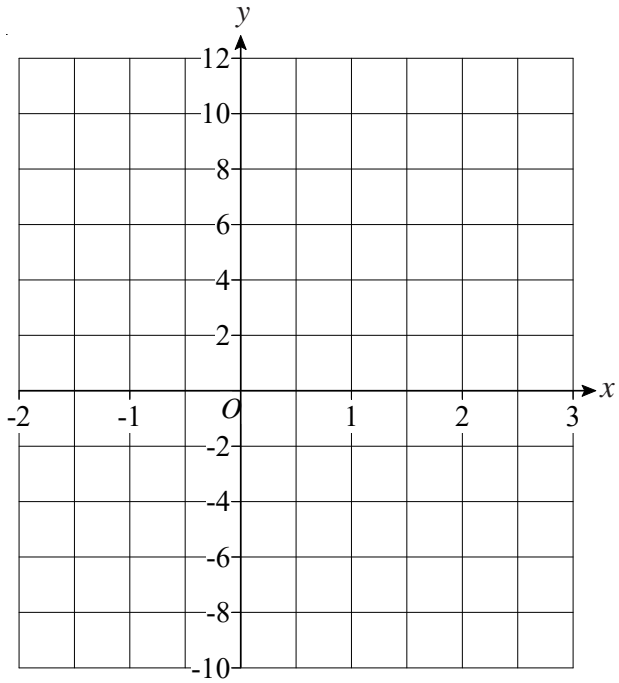

On the grid, draw the graph of $y = 2x - 4$

2)

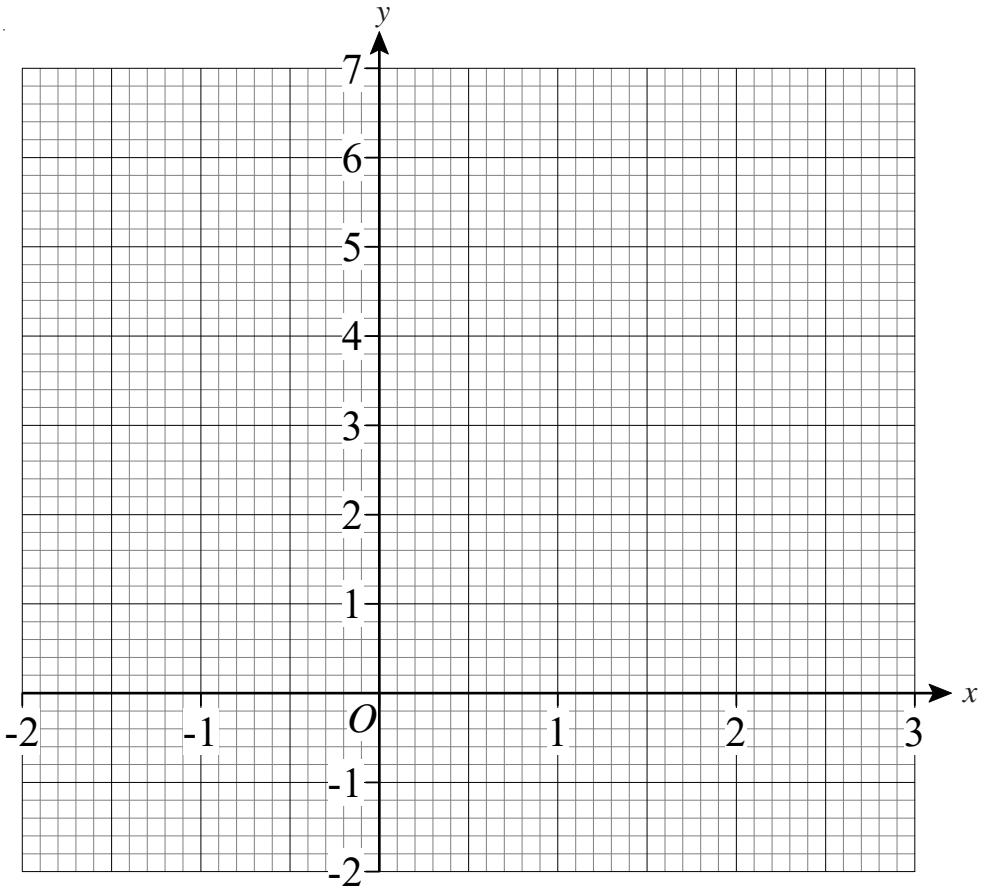

a) Complete the table of values for $3x + 2y = 6$

x	-2	-1	0	1	2	3
y		4.5	3			-1.5

b) On the grid, draw the graph of $3x + 2y = 6$

c) Find the gradient of the graph of $3x + 2y = 6$.

Straight Line Graphs

1)

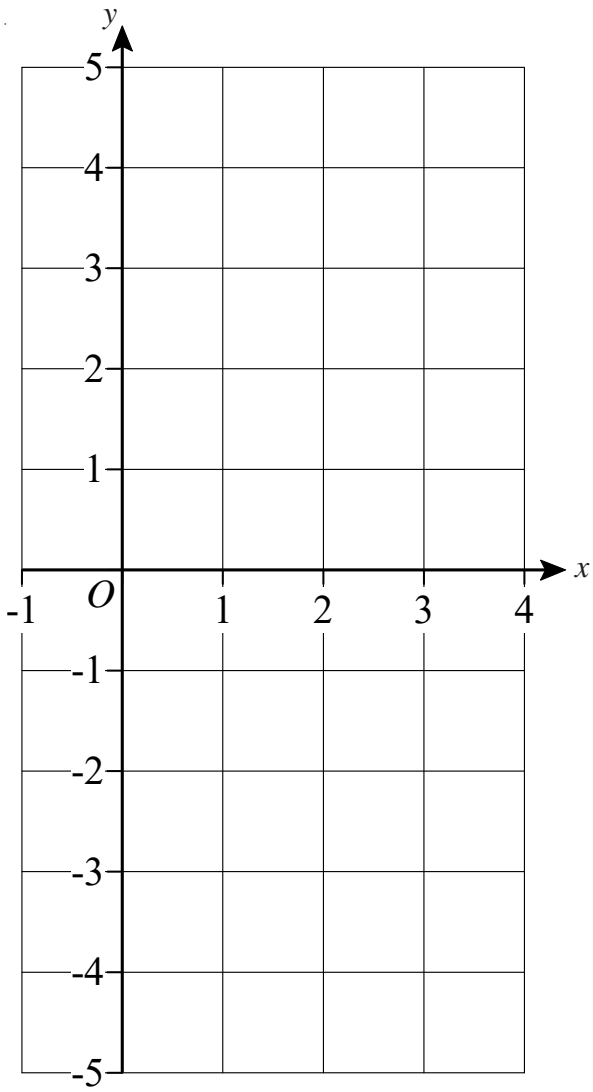

a) Complete the table of values for $y = 2x - 3$

x	-1	0	1	2	3	4
y				1		

b) Using the axes on the right draw the graph of $y = 2x - 3$

c) Use your graph to work out the value of y when $x = 2.5$

d) Use your graph to work out the value of x when $y = 4.5$

2) a) Complete the table of values for $y = 2 - x$

x	-1	0	1	2	3	4
y					-1	

b) Using the axes on the right, again, draw the graph of $y = 2 - x$

3) a) Complete the table of values for $y = \frac{1}{2}x - 1$

x	-1	0	1	2	3	4
y				0		

b)

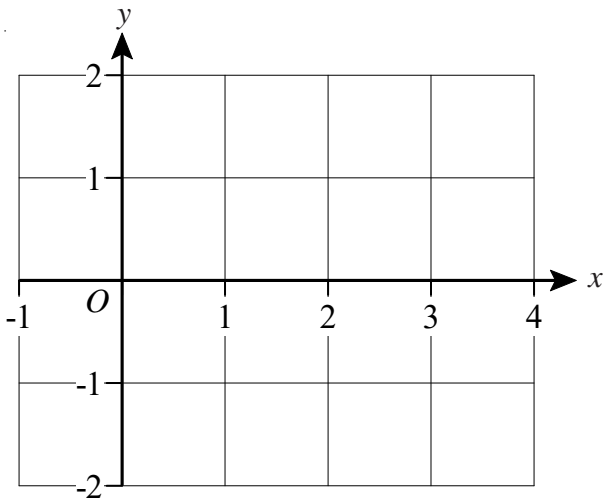

Draw the graph of $y = \frac{1}{2}x - 1$

c) Use your graph to find the value of y when $x = 3.5$

The Gradient of a Line

1)

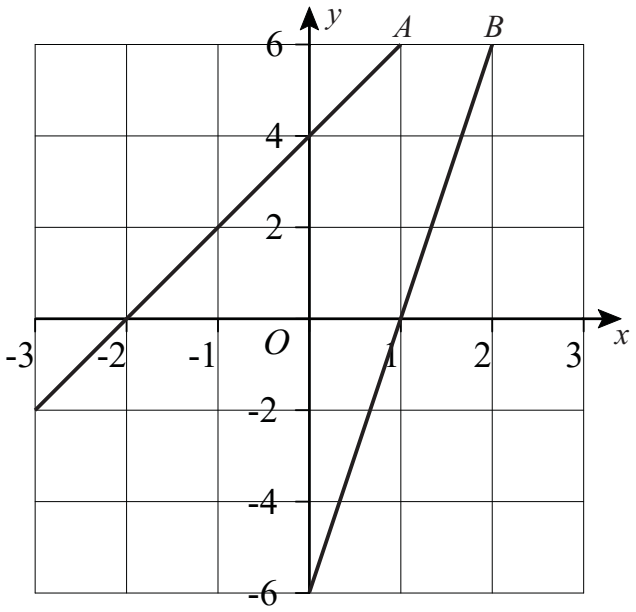

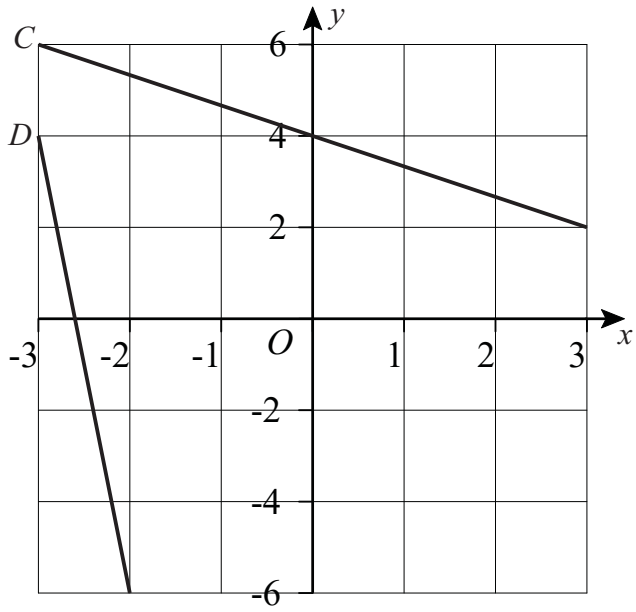

Find the gradient of lines A, B, C and D.

2)

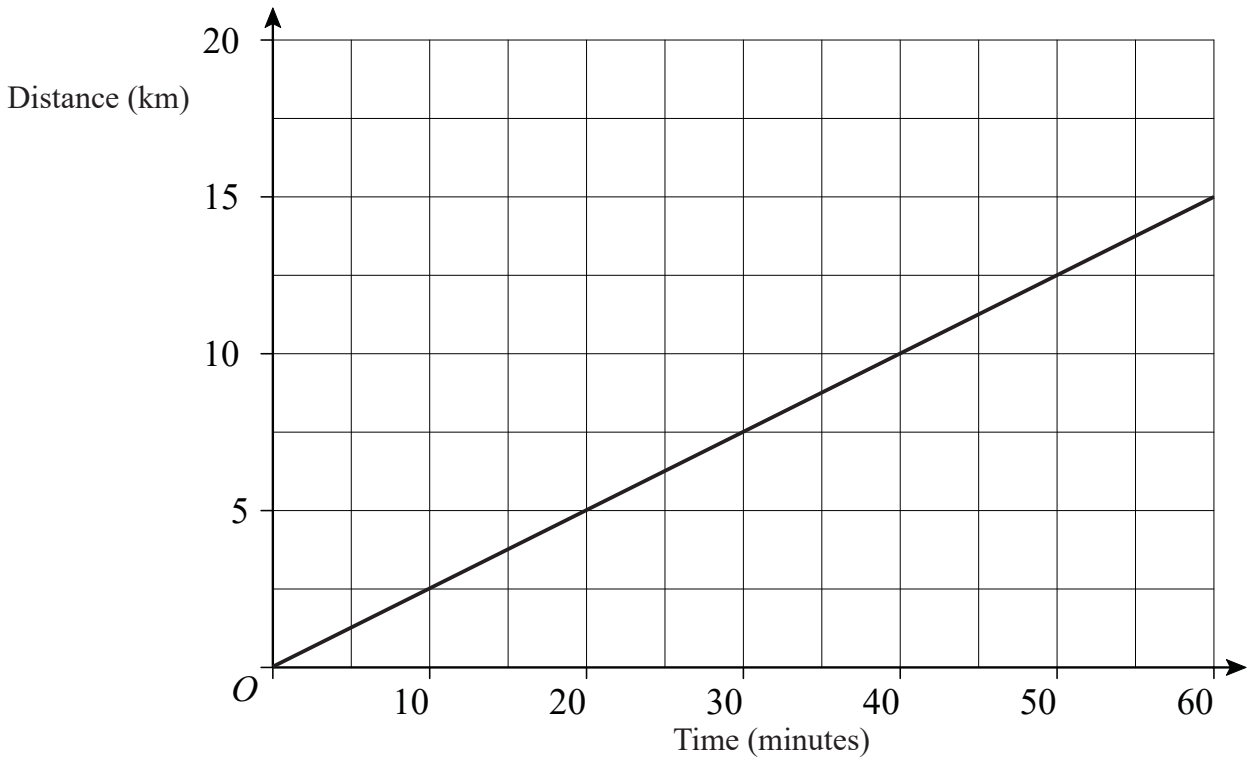

The graph shows how Meg cycles at a constant speed for 60 minutes.

a) Find the gradient of the line.

b) What does the gradient show?

Sketching Functions

1)

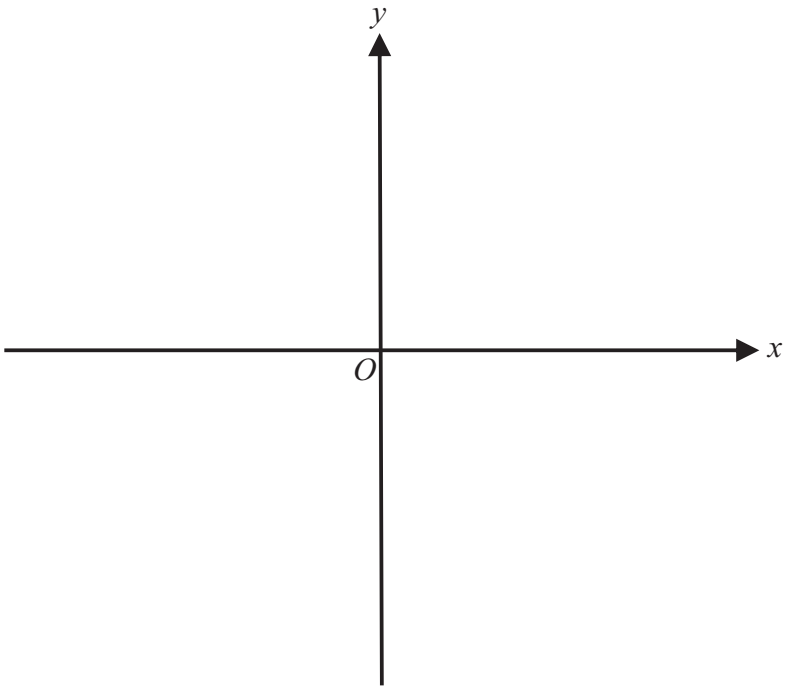

a) Sketch the graph of $y = 3x - 4$ on the axes, showing clearly where it crosses the y-axis.

b) Sketch the graph of $y = -2x + 3$ on the axes, showing clearly where it crosses the y-axis.

2)

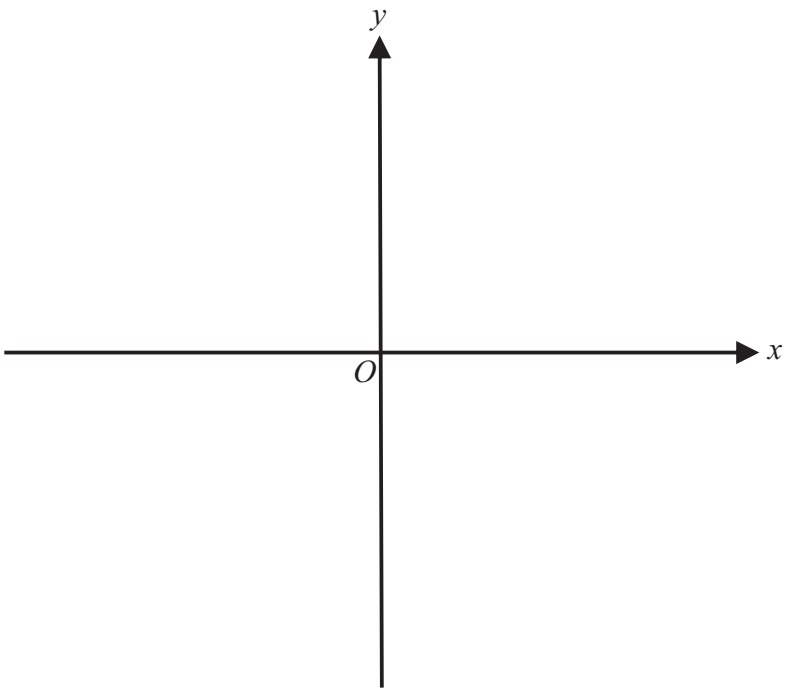

a) Sketch the graph of $y = x^2 + 2$ on the axes, showing clearly where it crosses the y-axis.

b) Sketch the graph of $y = -x^2 - 1$ on the axes, showing clearly where it crosses the y-axis.

Solving Equations - Introduction

1) Solve
a) $x + 3 = 8$
b) $x + 1 = 13$
c) $x - 4 = 10$
d) $x - 8 = 9$
e) $x + 7 = 21$
f) $x - 6 = 33$
g) $16 = x + 2$
h) $11 = x - 7$
i) $14 = 3 + x$
j) $5 = x - 12$

2) Solve
a) $x + 2 = 9$
b) $x + 1 = 16$
c) $x - 3 = 14$
d) $x - 8 = 7$
e) $x + 5 = 29$
f) $x - 8 = 35$
g) $21 = x + 3$
h) $18 = x - 6$
i) $15 = 7 + x$
j) $9 = x - 13$

3) Solve
a) $2x = 8$
b) $5x = 30$
c) $40 = 4x$
d) $24 = 8x$
e) $\frac{x}{4} = 7$
f) $\frac{x}{2} = 9$
g) $3 = \frac{x}{5}$
h) $6 = \frac{x}{6}$
i) $2x = 68$
j) $\frac{x}{8} = 7$

4) Solve
a) $2x = 6$
b) $6x = 30$
c) $50 = 2x$
d) $24 = 6x$
e) $\frac{x}{4} = 8$
f) $\frac{x}{2} = 10$
g) $7 = \frac{x}{5}$
h) $9 = \frac{x}{6}$
i) $2x = 82$
j) $\frac{x}{8} = 11$

5) Solve
a) $y + 12 = 20$
b) $\frac{d}{3} = 9$
c) $m - 10 = 13$
d) $7k = 35$
e) $11 + c = 24$
f) $60 = 10p$
g) $8 = r - 19$
h) $7 = \frac{c}{11}$
i) $72 = 9q$
j) $37 = 26 + x$

6) Solve
a) $y + 14 = 26$
b) $\frac{d}{3} = 12$
c) $m - 10 = 17$
d) $9k = 63$
e) $15 + c = 29$
f) $40 = 10p$
g) $9 = r - 17$
h) $6 = \frac{c}{11}$
i) $54 = 6q$
j) $34 = 27 + x$

Solving Equations Using Flowcharts

1) Solve the following equations.

a) $2x - 7 = 11$

b) $5x + 3 = 43$

2) Solve the following equations.

a) $\frac{x}{5} + 1 = 7$

b) $\frac{x}{2} - 6 = 2.5$

3) Solve the following equations.

a) $2(4x - 1) = 46$

b) $6(2x + 7) = 48$

4) Solve the following equations.

a) $3(\frac{x}{7} + 2) = 6$

b) $2(\frac{5x}{3} - 1) = 8$

Subject of a Formula

1) Make the variable shown in brackets the subject of the formula in each case.

a) $x = y + 7$ (y)

b) $y = x - 2$ (x)

c) $p = q + 12$ (q)

d) $q = p - 25$ (p)

e) $u = 8 + v$ (v)

f) $v = u - 1$ (u)

g) $a + 4 = b$ (a)

h) $b - 6 = a$ (b)

i) $9 + c = d$ (c)

j) $d + 10 = c$ (d)

3) Make the variable shown in brackets the subject of the formula in each case.

a) $5y = x$ (y)

b) $p = 3q$ (q)

c) $11u = v$ (u)

d) $a = 15b$ (b)

e) $\frac{x}{2} = y$ (x)

f) $\frac{p}{10} = q$ (p)

g) $u = \frac{v}{6}$ (v)

h) $b = \frac{a}{7}$ (a)

i) $c = 4d$ (d)

j) $\frac{c}{8} = d$ (c)

5) Make the variable shown in brackets the subject of the formula in each case.

a) $p - 7 = q$ (p)

b) $\frac{v}{9} = u$ (v)

c) $y = 3 + x$ (x)

d) $c = d - 14$ (d)

e) $m = 2n$ (n)

f) $a + 1 = b$ (a)

g) $6q = r$ (q)

h) $x = \frac{y}{3}$ (y)

i) $8 + c = d$ (c)

j) $\frac{b}{10} = a$ (b)

Subject of a Formula Using Flowcharts

1) Make x the subject of the formula $w = 5x + 2$

2) Make x the subject of the formula $y = 2x - 6$

3) Make x the subject of the formula $2w = 3y + \frac{x}{5}$

4) Make t the subject of the formula $a = 2(b + 3t) + 1$

5) Make x the subject of the formula $y = 5 + \sqrt{x}$

6) Make t the subject of the formula $w = x^2 + t$

7) Make n the subject of the formula $m = 3n^2 - p$

8) Make q the subject of the formula $2(5q^2 + 1) = c$

Generate a Sequence from the *n*th Term

1) The *n*th term of a number sequence is $2n + 5$

Write down the first three terms of the sequence.

2) The *n*th term of a number sequence is $3n - 1$

Write down the first four terms of the sequence.

3) The *n*th term of a number sequence is $3n + 2$

Write down the first four terms of the sequence.

4) The *n*th term of a number sequence is $5n - 7$

Write down the first four terms of the sequence.

5) The *n*th term of a number sequence is n^2

Write down the first three terms of the sequence.

6) The *n*th term of a number sequence is $n^2 + 3$

Write down the first three terms of the sequence.

7) The *n*th term of a number sequence is $11 - n^2$

a) Find the third term of this sequence.

b) Find the fifth term of this sequence.

8) The *n*th term of a number sequence is $n^2 + n$

a) Find the third term of this sequence.

b) Find the fifth term of this sequence.

Metric Conversions

1) Change 9 m^2 into cm^2

2) How many square metres are there in 5 square kilometres?

3) Change 4 cm^2 into mm^2

4) Convert 6.5 m^2 into mm^2

5) Change 2 m^3 into cm^3

6) How many cubic millimetres are there in 3 cubic centimetres?

7) Change 7 m^3 into mm^3

8)

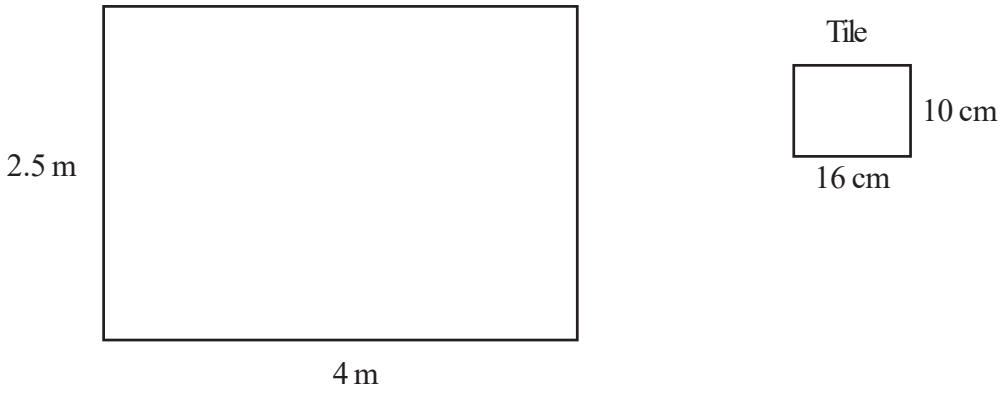

A tiler wants to tile a rectangular wall which measures 4 m by 2.5 m.
Each tile measures 16 cm by 10 cm.
How many tiles will he need for the wall?

9)

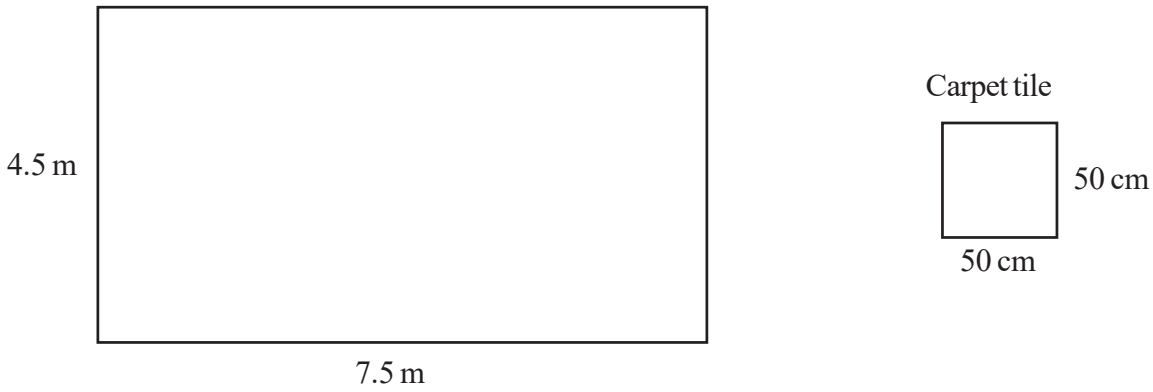

A carpet-fitter is laying carpet tiles on a rectangular floor which measures 7.5 m by 4.5 m.
Each carpet tile measures 50 cm by 50 cm.
How many carpet tiles will he need for the floor?

Problems on Coordinate Axes

1)

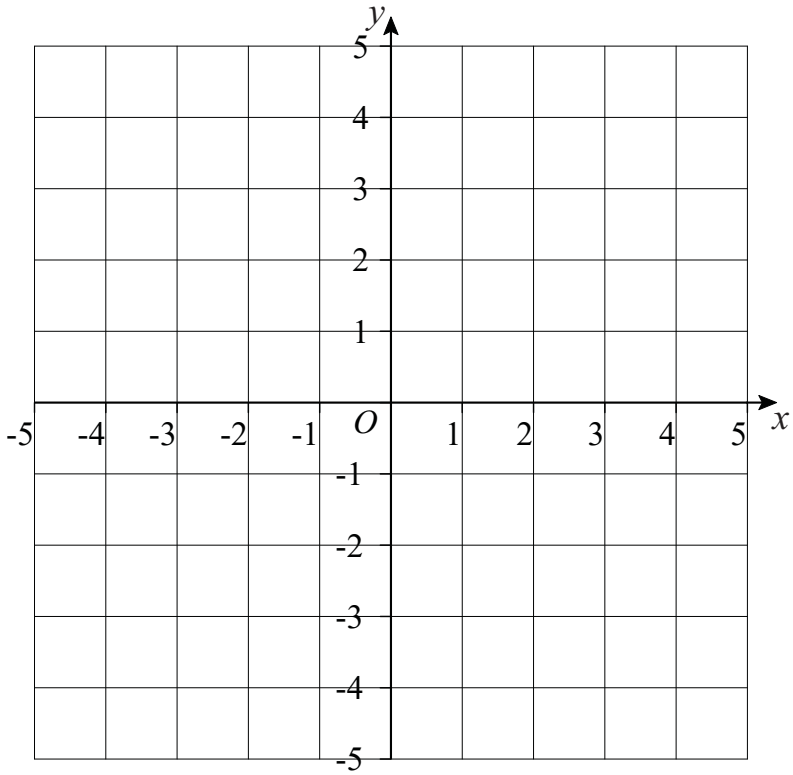

The points A (3, 0), B (2, 4) and C (-3, 1) are three corners of a parallelogram.

What are the coordinates of the 4th corner?

2)

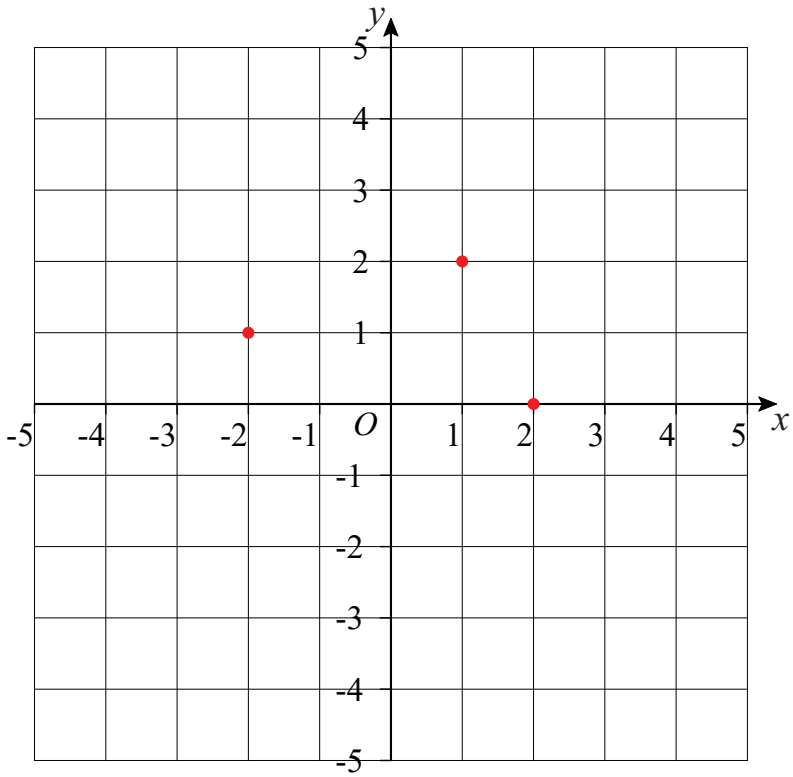

The diagram shows 3 vertices of a parallelogram.

Write down the coordinates of all the possibilities for the 4th vertex.

Surface Area of a Prism - Cuboids

1)

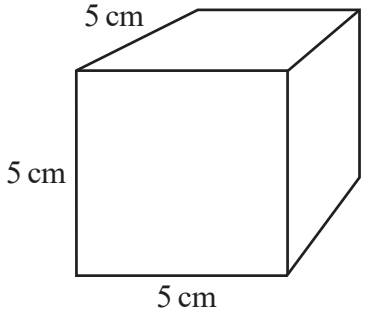

A cube has sides of length 5 cm.

Find the total surface area of the cube.

2)

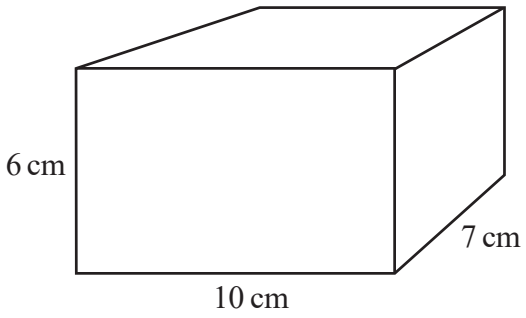

A cuboid has sides of length 10 cm, 6cm and 7 cm.

Find the total surface area of the cuboid.

3)

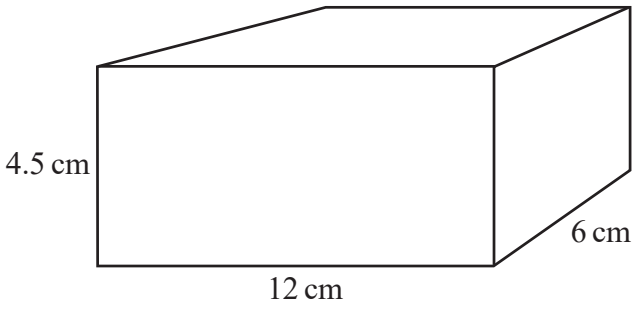

A cuboid has sides of length 12 cm, 4.5cm and 6 cm.

Find the total surface area of the cuboid.

Surface Area of a Prism - Triangular Prisms

1)

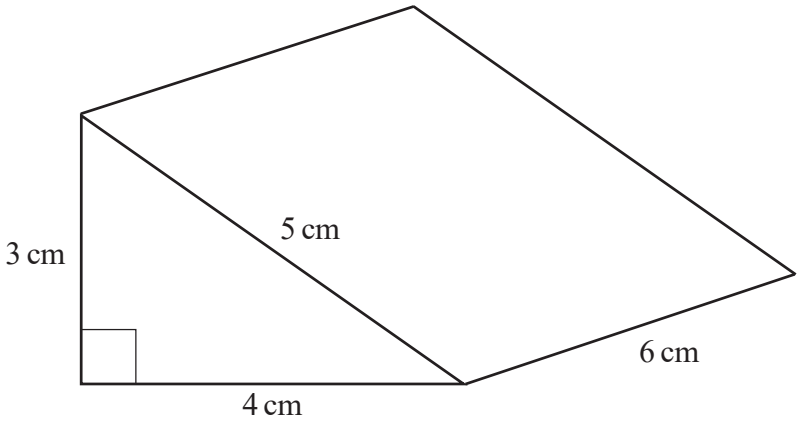

Find the surface area of this triangular prism.

2)

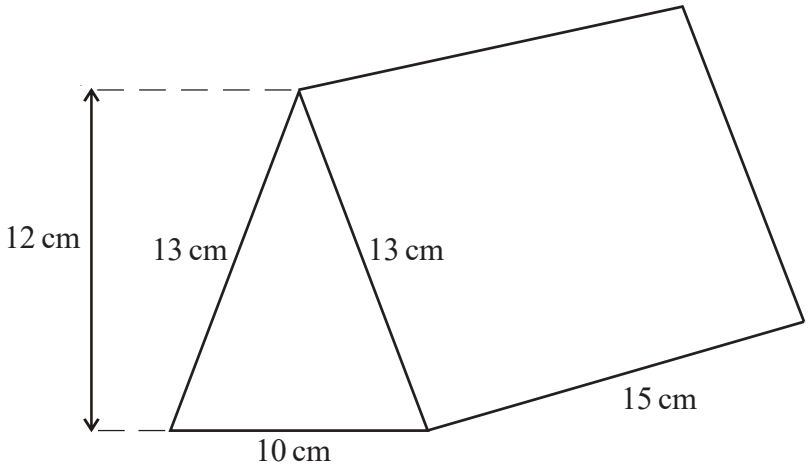

Find the surface area of this triangular prism.

3)

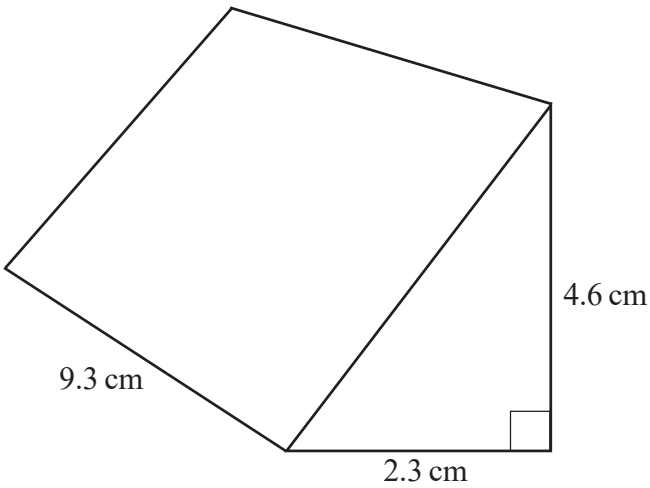

With the aid of Pythagoras' Theorem, find the surface area of this triangular prism.
Give your answer correct to 2 significant figures.

Volume of a Cuboid

1)

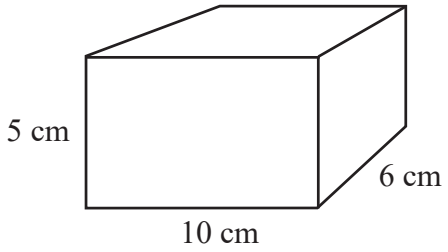

Find the volume of this cuboid.

2)

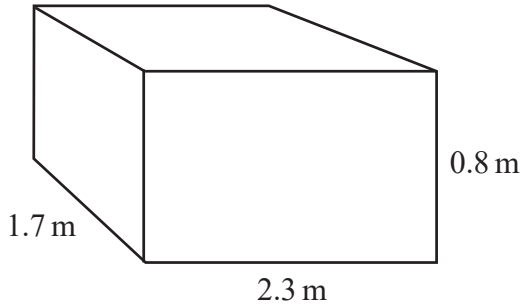

Find the volume of this cuboid.

3)

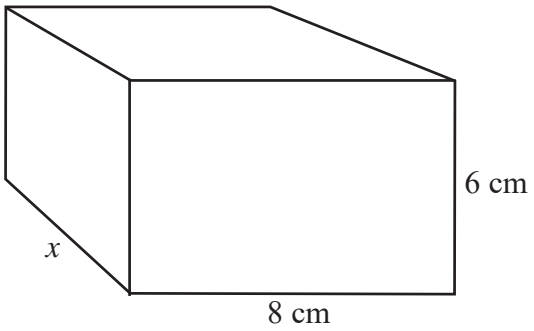

The volume of this cuboid is 480 cm^3.
Find the length of the side marked x.

4)

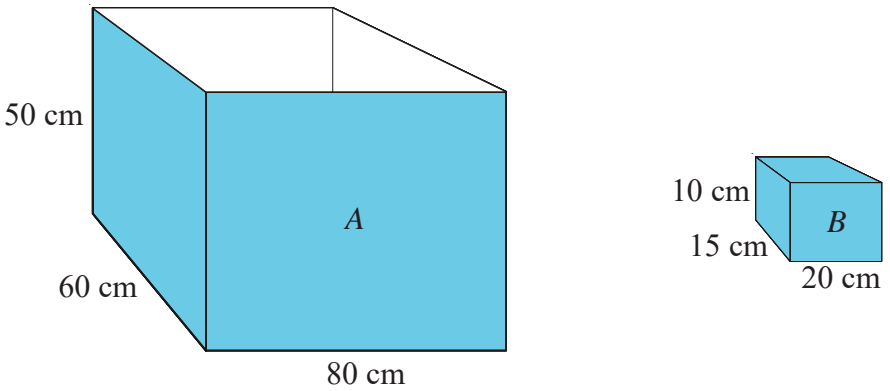

Boxes A and B are both cuboids.
How many of box B could be packed into box A?

Circle Definitions

1)

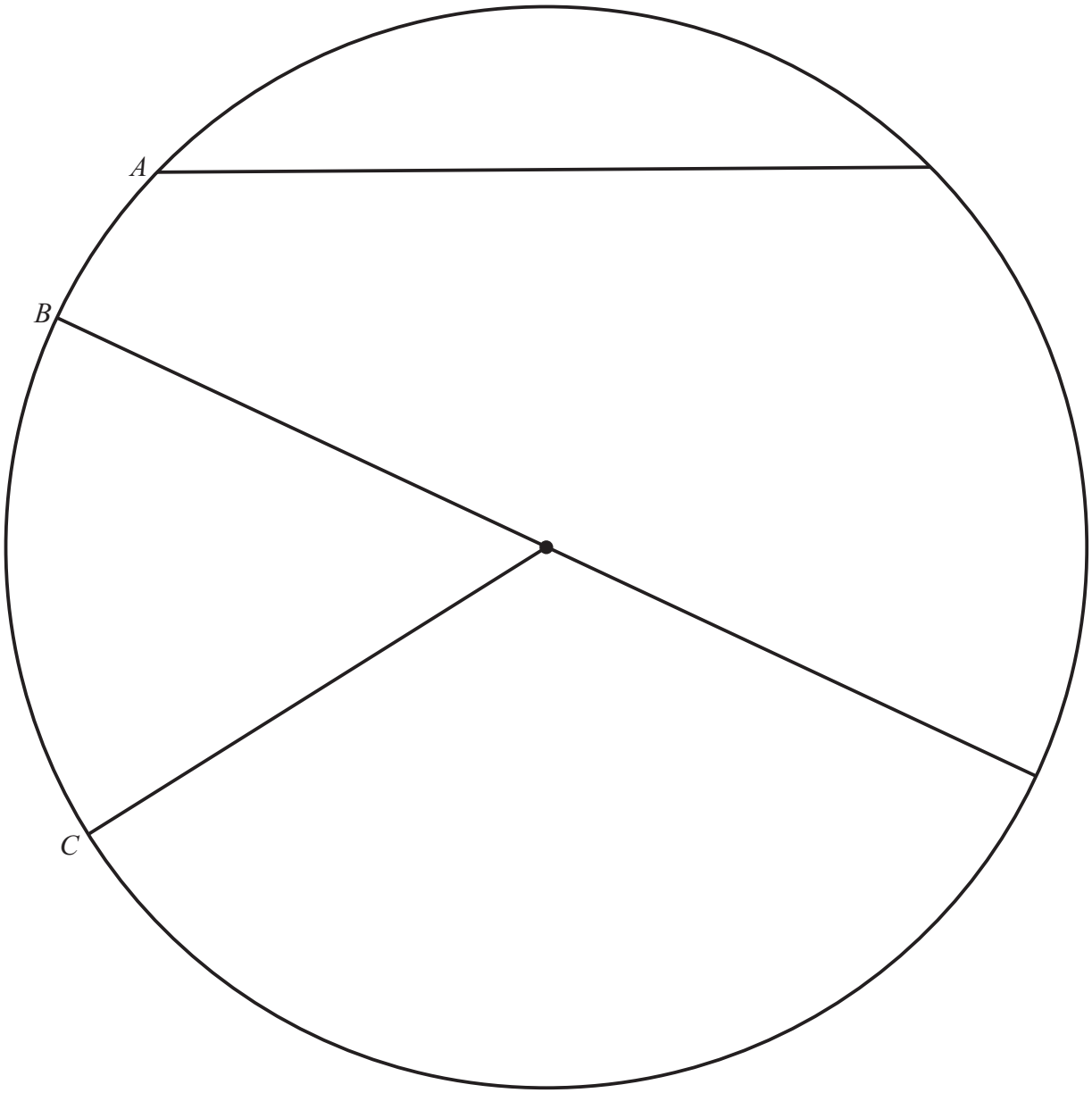

In the circle, write the correct names for line *A*, *B* and *C*.

2) What is the special name given to the perimeter of a circle?

Angles in a Triangle

1)

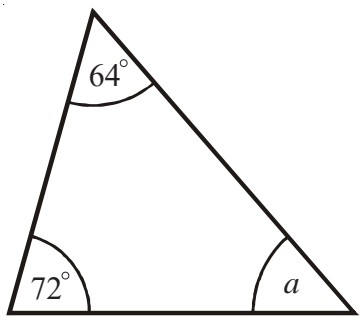

Work out the size of angle *a*.

2)

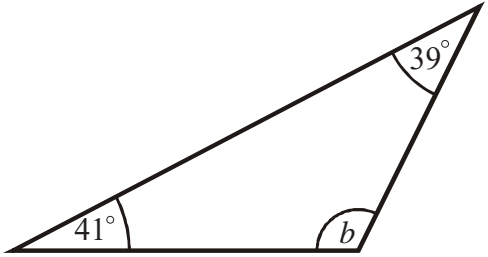

Work out the size of angle *b*.

3)

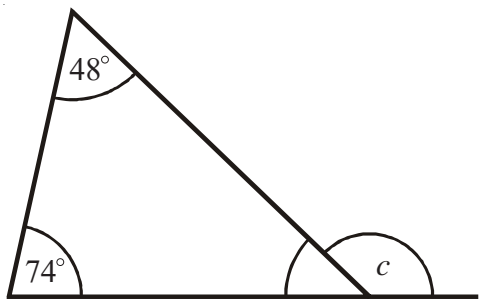

Work out the size of angle *c*.

4)

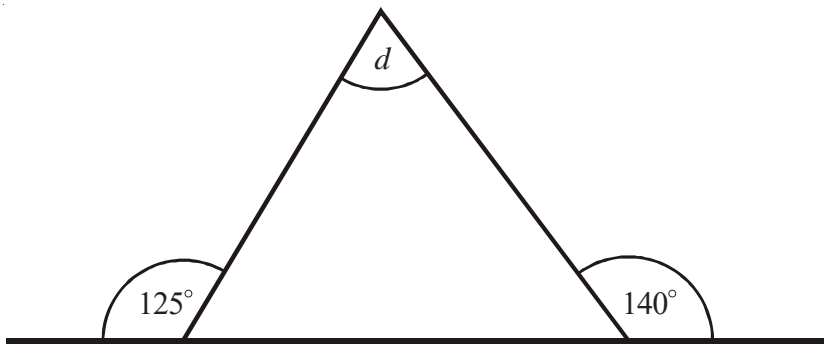

Work out the size of angle *d*.

Properties of Special Triangles

1)

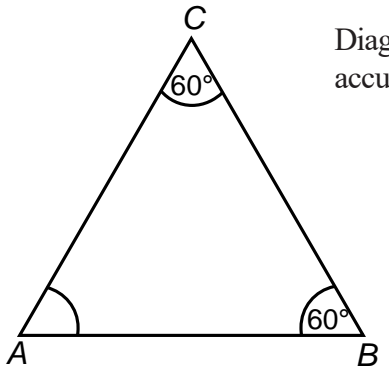

Diagram **NOT** accurately drawn

ABC is a triangle.

a) Find the size of angle *A*.

b) Triangle *ABC* is equilateral.

Explain why.

2)

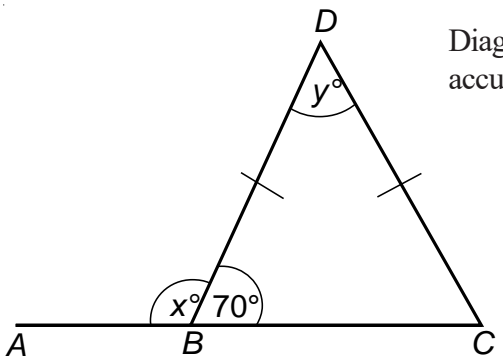

Diagram **NOT** accurately drawn

BCD is a triangle.

ABC is a straight line.

Angle *CBD* = 70°.

BD = *CD*.

a) (i) Work out the value of *x*.

(ii) Give a reason for your answer.

b) (i) Work out the value of *y*.

(ii) Give reasons for your answer.

3)

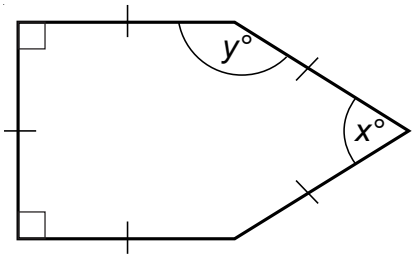

The diagram shows a 5-sided shape.

All the sides of the shape are equal in length.

a) (i) Find the value of *x*.

(ii) Give a reason for your answer.

b) (i) Work out the value of *y*.

(ii) Explain your answer.

Angles and Parallel Lines

1)

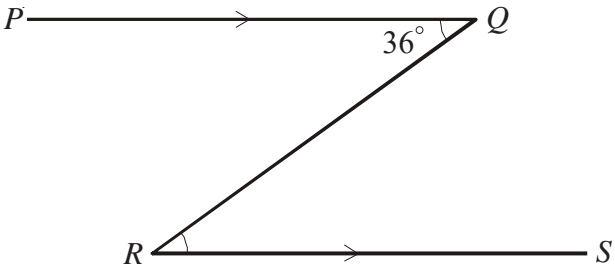

Line PQ is parallel to line RS.

If angle PQR is equal to 36°

a) What is the size of angle QRS?

b) Give a reason for your answer.

2)

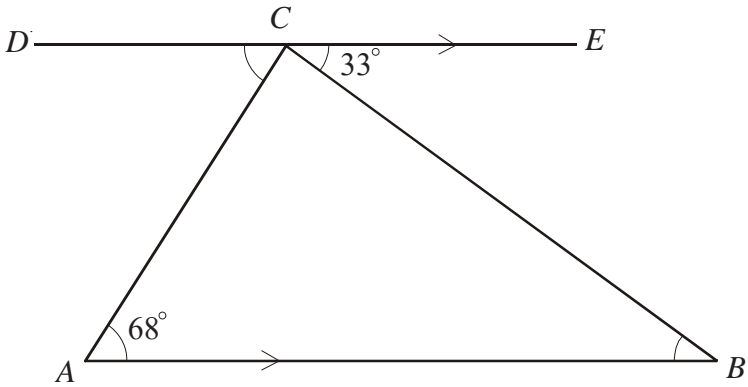

Line DCE is parallel to line AB

a) Find the size of angle ABC

b) Find the size of angle DCA

c) Calculate the size of angle ACB

3)

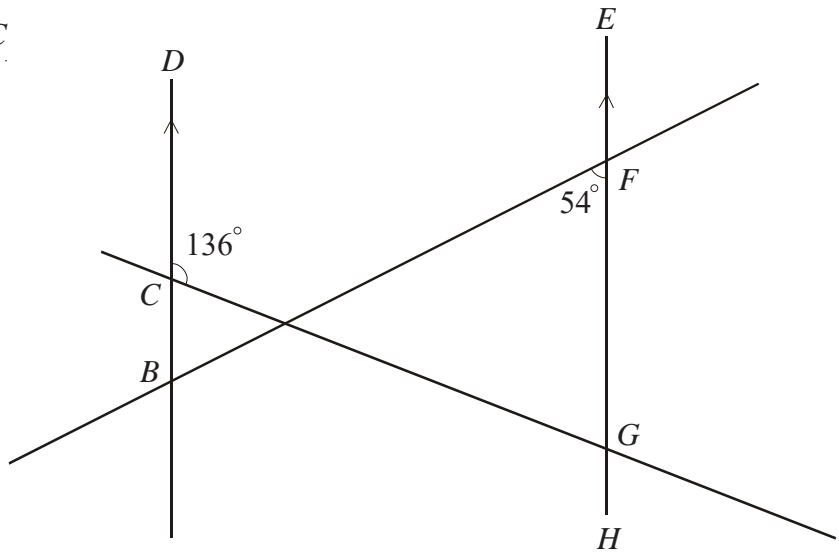

a) Find the size of angle DBF

b) Find the size of angle HGC

Angles and Parallel Lines

1)

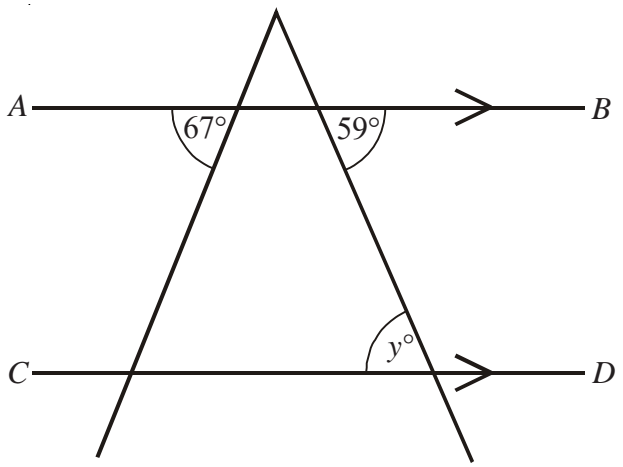

AB is parallel to *CD*.

(i) Write down the value of *y*.

(ii) Give a reason for your answer.

2)

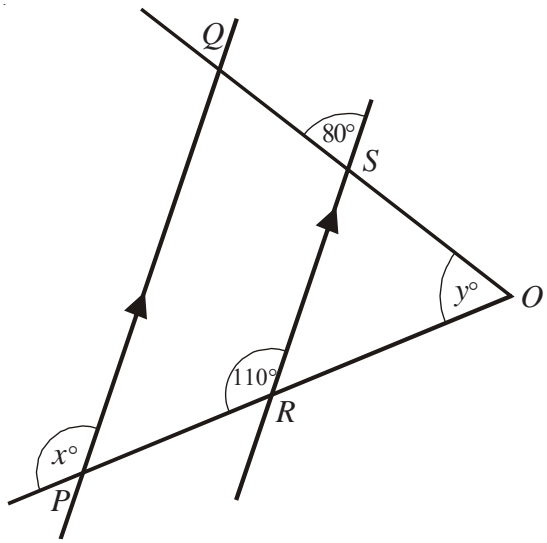

PQ is parallel to *RS*.

OSQ and *ORP* are straight lines.

a) (i) Write down the value of *x*.

(ii) Give a reason for your answer.

b) Work out the value of *y*.

Angles and Parallel Lines

1)

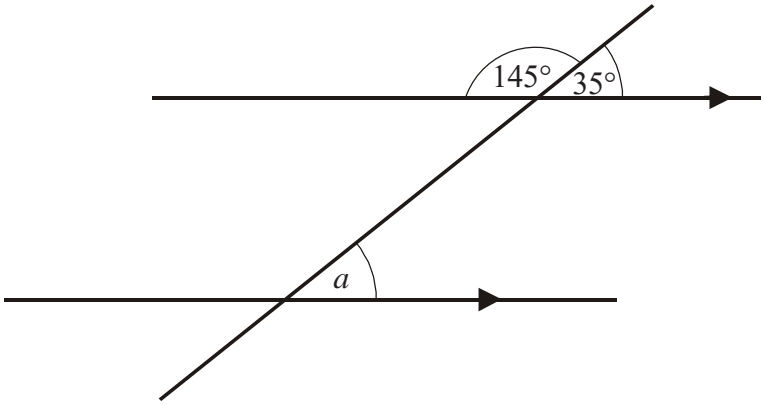

(i) Write down the size of the angle marked *a*.

(ii) Give a reason for your answer.

2)

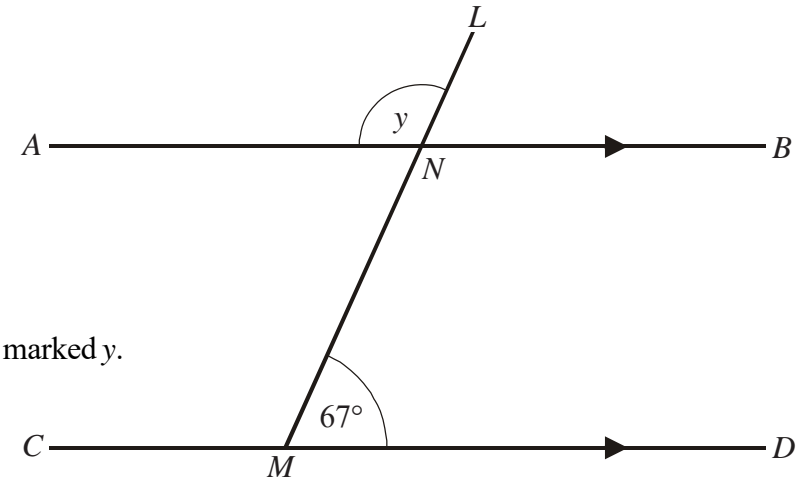

ANB is parallel to *CMD*.
LNM is a straight line.
Angle *LMD* = 67°

(i) Work out the size of the angle marked *y*.

(ii) Give reasons for your answer.

3)

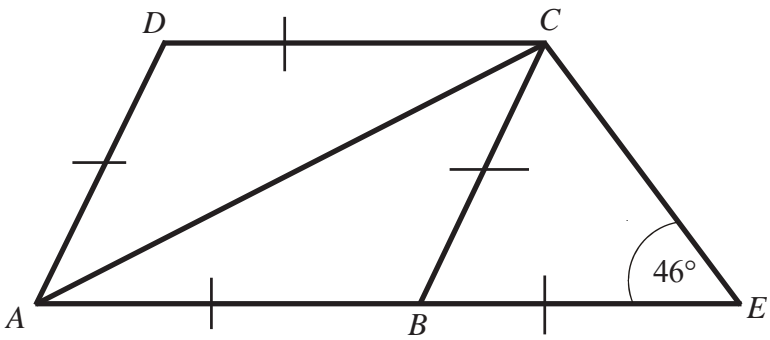

ABCD is a rhombus.
BCE is an isosceles triangle.
ABE is a straight line.

Work out the size of angle *DCA*.

Angle Sum of Polygons

1)

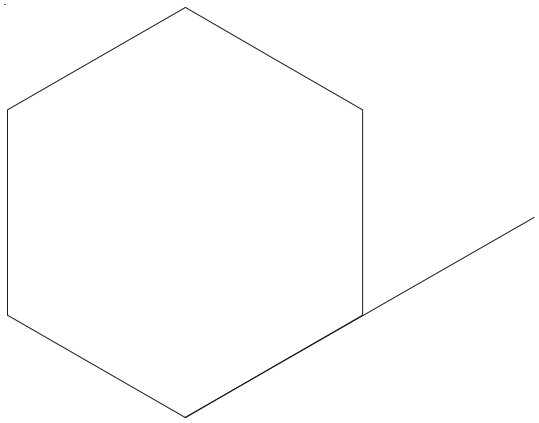

a) Work out the size of an **exterior** angle of a regular hexagon.

b) Work out the size of an **interior** angle of a regular hexagon.

2)

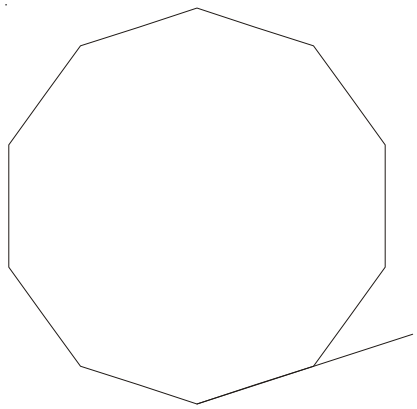

a) Name the regular polygon, above.

b) Work out the size of an **exterior** angle and of an **interior** angle for this polygon.

3) The size of each **exterior** angle of a regular polygon is 40°.
Work out the number of sides of the regular polygon.

4) The size of each **interior** angle of a regular polygon is 120°.
Work out the number of sides of the regular polygon.

Angle Sum of Polygons

1)

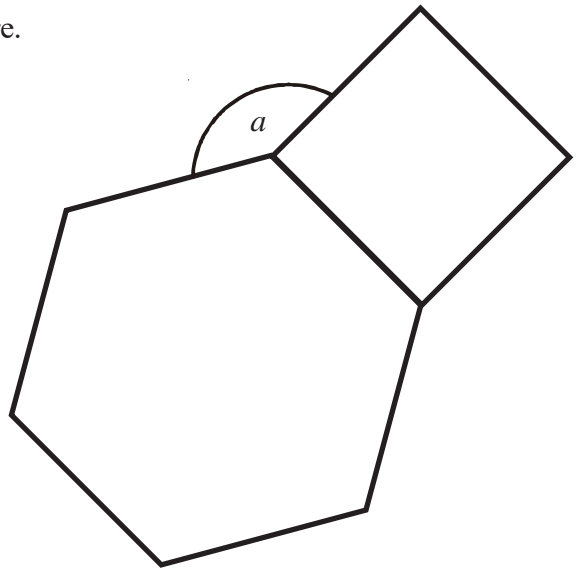

The diagram shows a regular hexagon and a square.

Calculate the size of the angle a.

2)

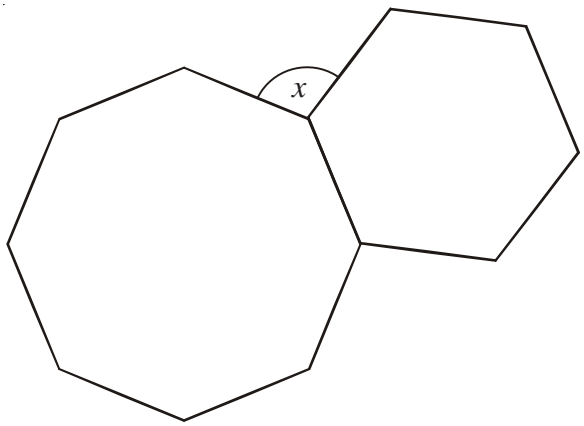

The diagram shows a regular octagon and a regular hexagon.

Work out the size of angle x.

3)

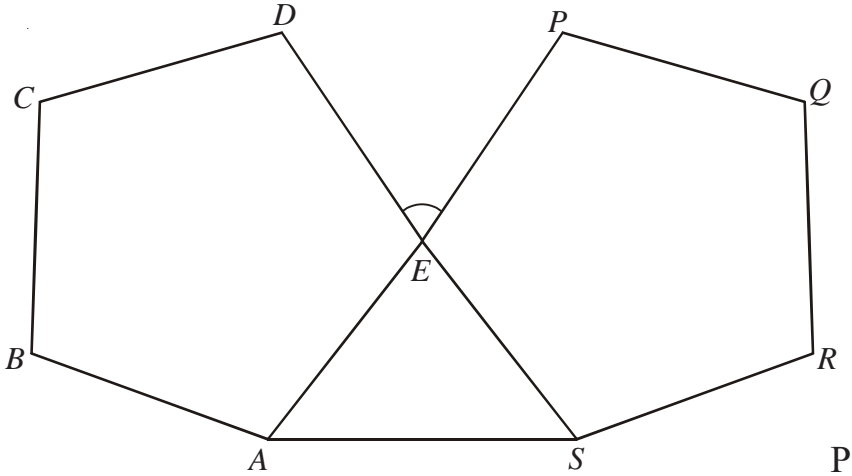

$ABCDE$ and $PQRSE$ are regular pentagons.
AES is an equilateral triangle.

Work out the size of angle DEP.

Two-Way Tables

1) Billy has been carrying out a survey.
He asked 100 people the type of water they like to drink (still, sparkling or both).
Here are part of his results:

	Still	Sparkling	Both	Total
Male	26			53
Female		20	10	
Total			16	100

a) Complete the two-way table.

b) How many males were in the survey?

c) How many females drink only still water?

d) How many people drink only sparkling water?

2) 90 students each study one of three languages.
The two-way table shows some information about these students.

	French	German	Spanish	Total
Female				
Male		7		
Total	20	18		90

50 of the 90 students are male.

29 of the 50 male students study Spanish.

a) Complete the two-way table.

b) How many females study French?

c) How many people study Spanish?

3) Karen asks 100 students if they like milk, plain or white chocolates best.

36 of the students are girls.

19 of these girls like milk chocolates best.

16 boys like white chocolates best.

8 out of the 24 students who like plain chocolates best are girls.

Work out the number of students who like milk chocolates the best.

Averages and the Range

1) Kaya made a list of his homework marks.

3 2 3 4 1 4 5 4

a) Write down the mode of Kaya's marks.

b) Work out his mean homework mark.

2) Lydia rolled an 8-sided dice ten times.
Here are her scores.

5 1 2 5 3 8 6 6 3 2

a) Work out Lydia's median score.

b) Work out the mean of her scores.

3) In a two-week period, a train was this many minutes late each day:

3 0 0 0 7 4 5 2 0 1 14 0 5 1

a) What was the mean average number of minutes late?

b) What was the median average number of minutes late?

4) Two small Year 10 classes, Set A and Set B, sat the same Science test.

Set A had these scores for the test:

63%, 71%, 48%, 95%, 46%, 82%, 77%, 36%, 73%

Set B had these scores:

58%, 63%, 85%, 61%, 59% 38%, 90%, 84%, 75%, 48%

How much bigger was Set B's mean average score than Set A's mean average score?
Give your answer correct to 1 decimal place.

5) A rugby team played six games.
The mean score for the six games is 15
The rugby team played one more game.
The mean score for all seven games is 16
Work out the number of points the team scored in the seventh game.

Experimental Probabilities

1) Ahmad does a statistical experiment.
He throws a dice 600 times.
He scores one, 200 times.
Is the dice fair? Explain your answer

2) Chris has a biased coin.
The probability that the biased coin will land on a tail is 0.3
Chris is going to flip the coin 150 times.
Work out an estimate for the number of times the coin will land on a tail.

3) On a biased dice, the probability of getting a six is $\frac{2}{3}$.
The dice is rolled 300 times.
Work out an estimate for the number of times the dice will land on a six.

4) On a biased dice, the probability of getting a three is 0.5
The dice is rolled 350 times.
Work out an estimate for the number of times the dice will land on a three.

5) Jenny throws a biased dice 100 times.
The table shows her results.

Score	Frequency
1	15
2	17
3	10
4	24
5	18
6	16

a) She throws the dice once more.
Find an estimate for the probability that she will get a four.

b) If the dice is rolled 250 times, how many times would you expect to get a five?

Possibility Spaces

1) Two dice are rolled and their scores are multiplied together.

a) Complete the possibility space to show all the possible results.

First dice

Second dice	1	2	3	4	5	6
1						
2						
3				12		
4						
5						
6			18			

b) What is the probability of getting a result that is an even number?

2) Suppose there are three cards:

A **black card** that is black on both sides,

A **white card** that is white on both sides,

A **mixed card** that is black on one side and white on the other side.

All the cards are placed into a hat and one is taken out at random.

It is placed on a table and the side facing up is black.

What is the probability that the other side of the card is also black?

Index Notation

1) Write as a power of 8

a) $8^4 \times 8^3$ b) $8^{12} \div 8^7$

2) Write as a power of 3

a) $3^2 \times 3^9$ b) $3^{10} \div 3^3$

3) Simplify

a) $k^5 \times k^2$

b) $x^4 \div x^2$

c) $\dfrac{k^{11}}{k^6}$

d) $(k^8)^2$

4) Simplify

eg. $(2xy^3)^4 = 2xy^3 \times 2xy^3 \times 2xy^3 \times 2xy^3 = 16x^4y^{12}$

a) $(2xy^5)^3$

b) $(2x^2y^2)^3$

c) $(4xy^4)^2$

d) $(3xy^2)^4$

5) $2^x \times 2^y = 2^{10}$

and

$2^x \div 2^y = 2^2$

Work out the value of x and the value of y.

6) $5^x \times 5^y = 5^{12}$

and

$5^x \div 5^y = 5^6$

Work out the value of x and the value of y.

7) $a = 2^x$, $b = 2^y$

Express in terms of a and b

a) 2^{x+y}

b) 2^{2x}

c) 2^{3y}

d) 2^{x+2y}

Index Notation

1) a) Simplify $d \times d \times d \times d$
   b) Simplify $t \times t^2$
   c) Simplify $m^5 \div m^3$

2) a) Simplify $(2x^2)^3$
   b) Simplify $3x^2 \times 4x^5y^4$

3) a) Simplify $t^4 \times t^5$
   b) Simplify $x^8 \div x^5$
   c) Simplify $(c^4)^3$

4) a) Simplify $x^6 \times x^2$
   b) Simplify $\frac{x^8}{x^3}$
   c) Simplify $(2t)^3$
   d) Simplify $3x^2y \times 4x^5y^4$

5) a) Simplify $x^3 \times x^4$
   b) Simplify $t^7 \div t^3$
   c) Simplify $4x^2y^4 \times 3xy^2$

6) a) Simplify $x \times x \times x \times x$
   b) Simplify $2x \times 3y$

Standard Form

1) Change the following to normal (or ordinary) numbers.

a) 4.3×10^4 c) 7.03×10^3 e) 1.01×10^4

b) 6.79×10^6 d) 9.2×10^2 f) 4×10^5

2) Change the following to normal (or ordinary) numbers.

a) 4.3×10^{-4} c) 7.03×10^{-3} e) 1.01×10^{-4}

b) 6.79×10^{-6} d) 9.2×10^{-2} f) 4×10^{-5}

3) Change the following to standard form.

a) 360 c) 520 000 e) 1 003

b) 8 900 d) 60000 f) 6 450 000

4) Change the following to standard form.

a) 0.071 c) 0.00076 e) 0.00009

b) 0.0008 d) 0.0928 f) 0.00000173

5) Work out the following, giving your answer in standard form.

a) $3\,000 \times 5\,000$ d) $5 \times 4 \times 10^3$ g) $7 \times 10^2 \times 3 \times 10^{-4}$

b) 240×0.0002 e) $\dfrac{8 \times 10^4}{4 \times 10^2}$ h) $2 \times 3.6 \times 10^{-5}$

c) $9 \times 1.1 \times 10^7$ f) $9 \times 10^2 \times 2 \times 10^{-5}$ i) $6 \times 4.1 \times 10^3$

Highest Common Factor (HCF)

1) Find the Highest Common Factor of 16 and 24.

2) Find the Highest Common Factor of 21 and 28.

3) Find the Highest Common Factor of 60 and 150.

4) Find the Highest Common Factor of 96 and 108.

5) (i) Write 42 and 63 as products of their prime factors.

   (ii) Work out the Highest Common Factor of 42 and 63.

Lowest Common Multiple (LCM)

1) Find the Lowest Common Multiple of 20 and 60.

2) Find the Lowest Common Multiple of 28 and 72.

3) Find the Lowest Common Multiple of 70 and 240.

4) Find the Lowest Common Multiple of 35 and 55.

5) (i) Write 42 and 63 as products of their prime factors.

   (ii) Work out the Lowest Common Multiple of 42 and 63.

Product of Primes/HCF/LCM

1) a) Express 84 as a product of its prime factors.

   b) Find the Highest Common Factor (HCF) of 84 and 35.

2) Express 72 as the product of its prime factors.

3) Express 180 as the product of its prime factors.

4) a) Express 66 as a product of its prime factors.

   b) Express 132^2 as a product of its prime factors.

5) Express 252 as a product of its prime factors.

6) Find the Lowest Common Multiple (LCM) of 24 and 36.

7) a) Write 56 as a product of its prime factors.

   b) Find the Highest Common Factor (HCF) of 56 and 42.

8) a) Express 45 as a product of its prime factors.

   b) Find the Highest Common Factor (HCF) of 45 and 30.

9) a) Find the Highest Common Factor (HCF) of 24 and 30.

   b) Find the Lowest Common Multiple (LCM) of 4, 5 and 6.

Introduction to Bounds

1) A silver necklace has a mass of 123 grams, correct to the nearest gram.

   a) Write down the least possible mass of the necklace.

   b) Write down the greatest possible mass of the necklace.

2) Each of these measurements was made correct to one decimal place.
   Write the maximum and minimum possible measurement in each case.

   a) 4.6 cm b) 0.8 kg c) 12.5 litres d) 25.0 km/h

   e) 10.3 s f) 36.1 m g) 136.7 m/s h) 0.1 g

3) Each side of a regular octagon has a length of 20.6 cm, correct to the nearest millimetre.

   a) Write down the least possible length of each side.

   b) Write down the greatest possible length of each side.

   c) Write down the greatest possible perimeter of the octagon.

4) A girl has a pen that is of length 12 cm, measured to the nearest centimetre.
   Her pencil case has a diagonal of length 12.5 cm, measured to the nearest millimetre.
   Explain why it might not be possible for her to fit the pen in the pencil case.

5) A square has sides of length 7 cm, correct to the nearest centimetre.

   a) Calculate the lower bound for the perimeter of the square.

   b) Calculate the upper bound for the area of the square.

Sharing Using Ratio

1) Tom and Julie share £48 in the ratio 5 : 3
Work out how much more money Tom gets than Julie gets.

2) Ben and Sue share £60 in the ratio 2 : 3
Work out how much each person gets.

3) A box contains milk chocolates and plain chocolates only.
The number of milk chocolates to the number of plain chocolates is in the ratio 2 : 1
There are 24 milk chocolates.
Work out the total number of chocolates.

4) Andy, Ben and Claire share £54
Ben gets three times as much money as Andy.
Claire gets twice as much money as Ben.

How much money does Claire get?

5) There are some marbles in a bag.
18 of the marbles are blue.
12 of the marbles are red.
a) Write down the ratio of the number of blue marbles to the number of red marbles.
Give your ratio in its simplest form.

There are some apples and pears in a box.
The total number of apples and pears is 54.
The ratio of the number of apples to the number of pears is 1 : 5
b) Work out the number of pears in the box.

6) A piece of string is 180 cm long.
Jim cuts it into three pieces in the ratio 2 : 3 : 4
Work out the length of the longest piece.

7) Sally is 13 years old.
Tammy is 12 years old.
Danny is 10 years old.

Sally, Tammy and Danny share £28 in the ratio of their ages.
Tammy gives a third of her share to her mother.
How much should Tammy now have?

Ratios, Fractions and Graphs

1) In a box of chocolates, the ratio of plain chocolates to milk chocolates is 2 : 5.

   a) What fraction of the chocolates are plain ones?

   b) What fraction of the chocolates are milk ones?

2) If the ratio of $x : y$ is 3 : 7, which of the following statements are correct?

   a) x is $\frac{3}{7}$ of $(x + y)$

   b) x is $\frac{3}{10}$ of $(x + y)$

   c) y is $\frac{7}{10}$ of x

   d) y is $\frac{7}{10}$ of $(x + y)$

3) Pounds can be converted to kilograms using the ratio 11 : 5.

   a) Use the squares, below, to draw a conversion graph to illustrate this.

   b) Convert 24 pounds to kilograms.

   c) Convert 14 kilograms to pounds.

Increase/Decrease by a Percentage

1) Increase:
   a) 500 by 10%
   b) 320 by 10%
   c) 80 by 15%
   d) 75 by 20%

2) Decrease:
   a) 400 by 10%
   b) 380 by 10%
   c) 140 by 15%
   d) 35 by 20%

3) The price of a laptop is increased by 15%.
   The old price of the laptop was £300.
   Work out the new price.

4) The price of a £6800 car is reduced by 10%.
   What is the new price?

5) Increase:
   a) 65 by 12%
   b) 120 by 23%
   c) 600 by 17.5%
   d) 370 by 17.5%

6) Decrease:
   a) 42 by 15%
   b) 79 by 12%
   c) 52 by 8.5%
   d) 8900 by 18%

7) The price of a mobile phone is £78.40 plus VAT.
   VAT is charged at a rate of 17.5%.
   What is the total price of the mobile phone?

8) In a sale, normal prices are reduced by 7%.
   The normal price of a camera is £89.
   Work out the sale price of the camera.

9) A car dealer offers a discount of 20% off the normal price of a car, for cash.
   Peter intends to buy a car which usually costs £6800.
   He intends to pay by cash.
   Work out how much he will pay.

10) A month ago, John weighed 97.5 kg.
    He now weighs 4.5% more.
    Work out how much John now weighs.
    Give your answer to 1 decimal place.

Simple Interest

1) Meg has £1200 in her savings account.
The account pays 5% simple interest per year.

How much interest will she earn in 4 years?

2) Dan has £4000 in his savings account.
This account pays 2% interest per year.

How much interest will he earn in 6 years?

3) Chris borrows £6000 at a simple interest rate of 10% per year.
He pays the money back after 4 years.

How much does he pay back in total?

4) Lisa borrows £3000 at a simple interest rate of 2.5% per year.
She pays the money back after 3 years.

How much does she pay back in total?

5) Kate borrows £2000 at a simple interest rate of 16% per year.
She pays the money back after 3 months.

How much does she pay back in total?

6) Neil invested £8000 in a savings account for 2 years.
He earned £640 simple interest over the two years.

What was the interest rate?

Expanding and Simplifying Brackets

1) Expand these brackets

a) $2(x + 3)$

b) $3(2x + 4)$

c) $5(3p - 2q)$

d) $4(x^2 + 2y^2)$

e) $6(r - r^2)$

2) Expand these brackets

a) $x(x - 2)$

b) $x(3x + 5)$

c) $p(3p - 7q)$

d) $y(y + 6y^2)$

e) $x(r + r^2)$

3) Expand these brackets

a) $2x(x - 5)$

b) $4x(2x + 3)$

c) $5p(4p - 2q)$

d) $2y(3y + 4x^2)$

e) $x(x + r^2)$

4) Expand these brackets

a) $x(x^2 - 2)$

b) $3x(2x^3 + 1)$

c) $5p^2(4p - 2)$

d) $2y^2(3y^3 + 4y)$

e) $2xy(x + y^2)$

5) Expand and simplify

a) $2(x + y) + 3(x + y)$

b) $3(2x + y) + 2(5x + 3y)$

c) $5(x + y) + 3(2x + y)$

d) $3(2c + d) + 2(c + d)$

e) $4(2p + q) + 3(2p + q)$

6) Expand and simplify

a) $2(x + y) + 3(x - y)$

b) $5(2x + y) + 2(3x - 2y)$

c) $4(x - y) + 3(2x + y)$

d) $6(2c - d) + 2(c - d)$

e) $2(5p - q) + 3(p - 2q)$

7) Expand and simplify

a) $3(x + 2y) - 3(x - y)$

b) $5(2x - y) - 2(3x - 2y)$

c) $7(x - 2y) - 3(2x + y)$

d) $6(2x - y) - 2(x + 2y)$

e) $2(5p - q) - (p - 3q)$

Expanding and Simplifying Brackets

1) Expand and simplify

a) $(x + 3)(x + 2)$

b) $(x + 5)(x + 3)$

c) $(x + 1)(x + 4)$

d) $(x + 6)(x + 4)$

e) $(x + 5)(x + 7)$

2) Expand and simplify

a) $(x + 5)(x - 2)$

b) $(x - 7)(x + 2)$

c) $(x - 1)(x + 3)$

d) $(x + 4)(x - 3)$

e) $(x - 5)(x + 5)$

3) Expand and simplify

a) $(x - 3)(x - 4)$

b) $(x - 2)(x - 6)$

c) $(x - 1)(x - 1)$

d) $(x - 7)(x - 2)$

e) $(x - 4)(x - 5)$

4) Expand and simplify

a) $(x - 7)(x + 1)$

b) $(p - 6)(p + 4)$

c) $(e - 3)(e - 7)$

d) $(x + 8)(x + 1)$

e) $(x - 5)(x - 5)$

5) Expand and simplify

a) $(2x + 3)(2x + 1)$

b) $(3p - 4)(2p + 5)$

c) $(e - 3)(3e - 4)$

d) $(4x - 6)(2x + 1)$

e) $(2x - 3)(2x + 3)$

6) Expand and simplify

a) $(2x + y)(3x + 2y)$

b) $(3p - 2q)(4p + 5q)$

c) $(4e - 3f)(2e - 2f)$

d) $(6x - y)(6x + y)$

e) $(3x - 2y)(x - 5y)$

Solving Equations

1) Solve $2x - 3 = 17$

2) Solve $3x + 2 = 14$

3) Solve $5x - 7 = 33$

4) Solve $4x + 7 = 19$

5) Solve $x + x + x + x = 20$

6) Solve $x + 3x = 24$

7) Solve $2(x + 3) = 8$

8) Solve $2(3x - 4) = 22$

9) Solve $5(t - 1) = 20$

10) Solve $3(2x + 5) = 36$

11) Solve $2x + 7 = x + 11$

12) Solve $5y - 2 = 3y + 10$

13) Solve $2x + 1 = 5x - 20$

14) Solve $p - 3 = 3p - 11$

15) Solve $2d + 5 = 20 - 3d$

16) Solve $4 - e = 2e - 8$

17) Solve $2(x + 3) = x + 9$

18) Solve $x - 7 = 3(2x - 4)$

19) Solve $5(x + 3) = 2(x + 6)$

20) Solve $4(2y + 1) = 2(12 - y)$

21) Solve $7 - 3x = 2(x + 1)$

22) Solve $\frac{x}{2} = 5$

23) Solve $\frac{x}{5} = 6$

24) Solve $\frac{2x}{3} = 4$

25) Solve $\frac{5x}{2} = 15$

26) Solve $\frac{x - 2}{3} = 1$

27) Solve $\frac{x + 5}{2} = 7$

28) Solve $\frac{2x + 1}{4} = 2$

29) Solve $\frac{5x - 3}{3} = 4$

30) Solve $\frac{x + 2}{3} = x + 4$

31) Solve $\frac{3x - 1}{4} = 2x - 3$

32) Solve $\frac{4x + 3}{5} = \frac{2x - 1}{2}$

Rearranging Simple Formulae

1) Make c the subject of the formula.

$a = b + cd$

2) Make t the subject of the formula.

$u = v + 2t$

3) Make n the subject of the formula.

$M = 3n + 5$

4) Make z the subject of the formula.

$x = 3y + z$

5) $r = 5s + 3t$

a) Make t the subject of the formula.

b) Make s the subject of the formula.

6) Rearrange $y = 3x + 1$ to make x the subject.

7) Rearrange $y = \frac{1}{2}x + 2$ to make x the subject.

8) Rearrange $y = \frac{1}{3}x + 1$ to make x the subject.

Forming Formulae and Equations

1)

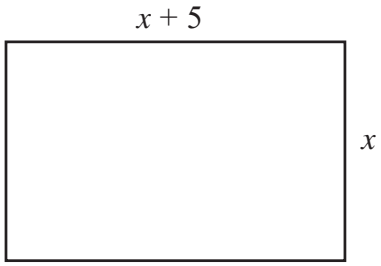

The width of a rectangle is x centimetres.
The length of the rectangle is $(x + 5)$ centimetres.

a) Find an expression, in terms of x, for the perimeter of the rectangle.
Give your answer in its simplest form.

The perimeter of the rectangle is 38 centimetres.

b) Work out the length of the rectangle.

2)

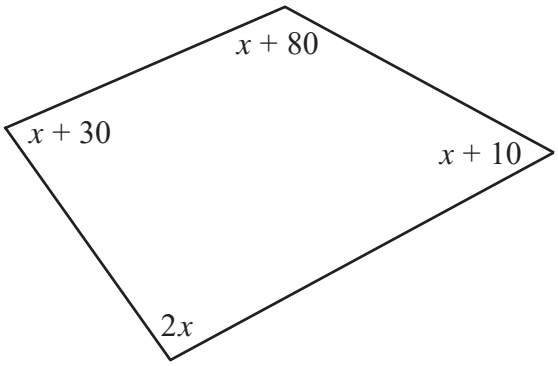

*Diagram **NOT** accurately drawn*

The sizes of the angles, in degrees, of the quadrilateral are

$x + 10$
$2x$
$x + 80$
$x + 30$

a) Use this information to write down an equation in terms of x.

b) Use your answer to part (a) to work out the size of the smallest angle of the quadrilateral.

3) Sarah buys 6 cups and 6 mugs
A cup costs £x
A mug costs £$(x + 3)$

a) Write down an expression, in terms of x, for the total cost, in pounds, of 6 cups and 6 mugs.

b) If the total cost of 6 cups and 6 mugs is £48, write an equation in terms of x.

c) Solve your equation to find the cost of a cup and the cost of a mug.

Forming Formulae and Equations

1)

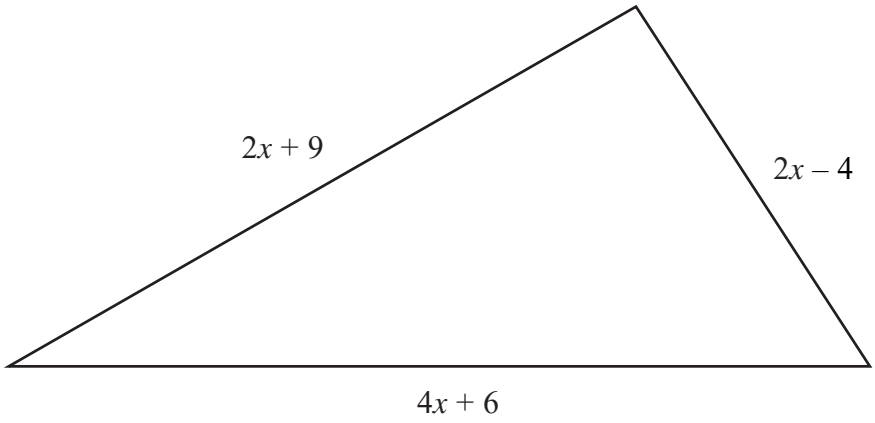

In the diagram, all measurements are in centimetres.

The lengths of the sides are

$2x + 9$
$2x - 4$
$4x + 6$

a) Find an expression, in terms of x, for the perimeter of the triangle.
Give your expression in its simplest form.

The perimeter of the triangle is 39 cm.

b) Find the value of x.

2)

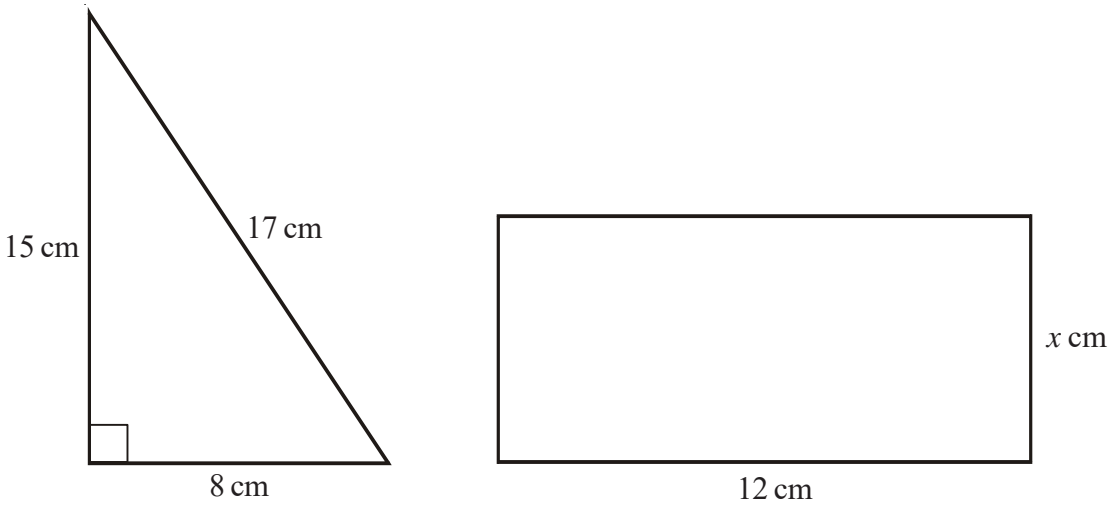

The diagram shows a right-angled triangle and a rectangle.

The area of the right-angled triangle is equal to the area of the rectangle.

Find the value of x.

Forming Formulae and Equations

1) A shop sells small boxes and large boxes for storing CDs.

A small box stores x CDs.
A large box stores y CDs.

Emma buys 8 small boxes and 5 large boxes.

Emma can store a total of T CDs in these boxes.

Write down a formula for T in terms of x and y.

2) Batteries are sold in packets and boxes.

Each packet contains 4 batteries.
Each box contains 20 batteries.

Tony buys p packets of batteries and b boxes of batteries.
Tony buys a total of N batteries.

Write down a formula for N in terms of p and b.

3) Compasses cost c pence each.
Rulers cost r pence each.

Write down an expression for the total cost, in pence, of 2 compasses and 4 rulers.

4)

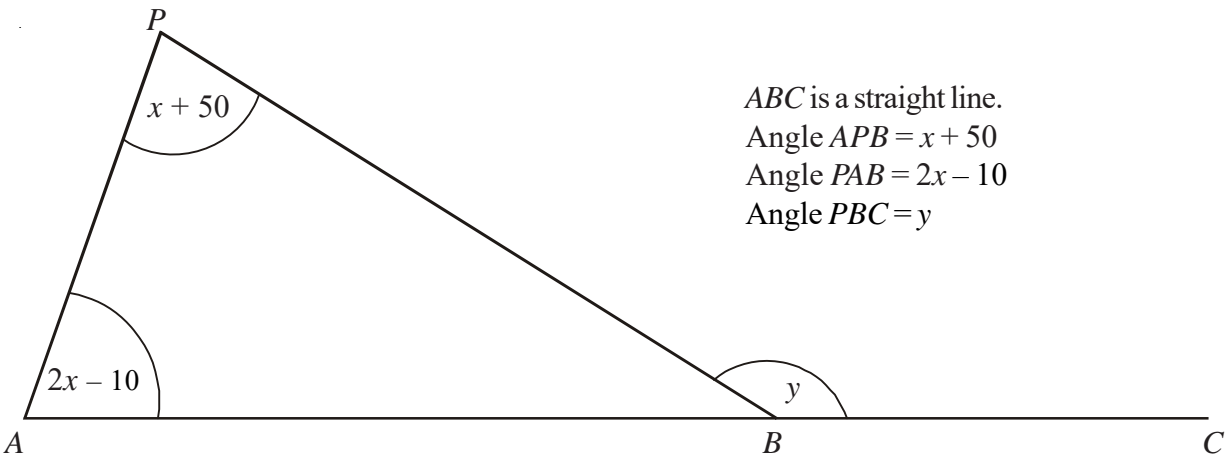

ABC is a straight line.
Angle $APB = x + 50$
Angle $PAB = 2x - 10$
Angle $PBC = y$

a) Show that $y = 3x + 40$
Give reasons for each stage of your working.

b) Given that y equals 145 degrees

(i) Work out the value of x.

(ii) Work out the size of the largest angle in triangle APB.

Inequalities on a Number Line

1)

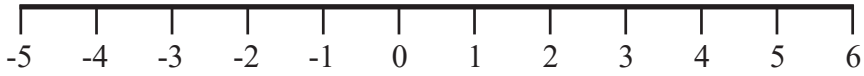

Represent this inequality on the number line

$$-3 < x \leqslant 2$$

2)

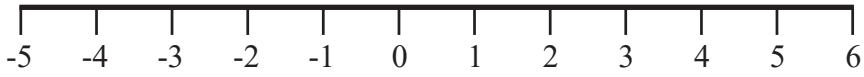

Represent this inequality on the number line

$$-1 \leqslant x < 5$$

3)

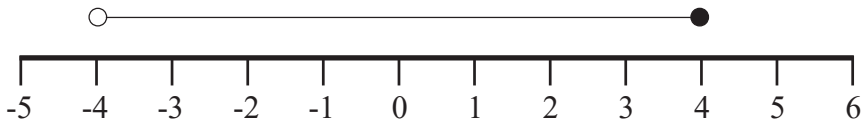

Write down the inequality shown

4)

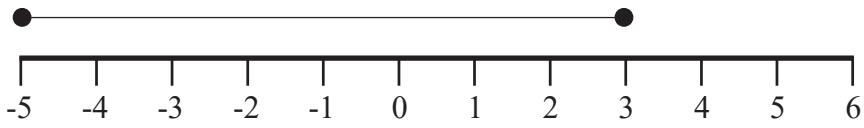

Write down the inequality shown

5) If y is an integer, write down all the possible values of

$$-2 < y \leqslant 5$$

6) If x is an integer, write down all the possible values of

$$-9 < x < -5$$

Drawing Quadratic Graphs

1)

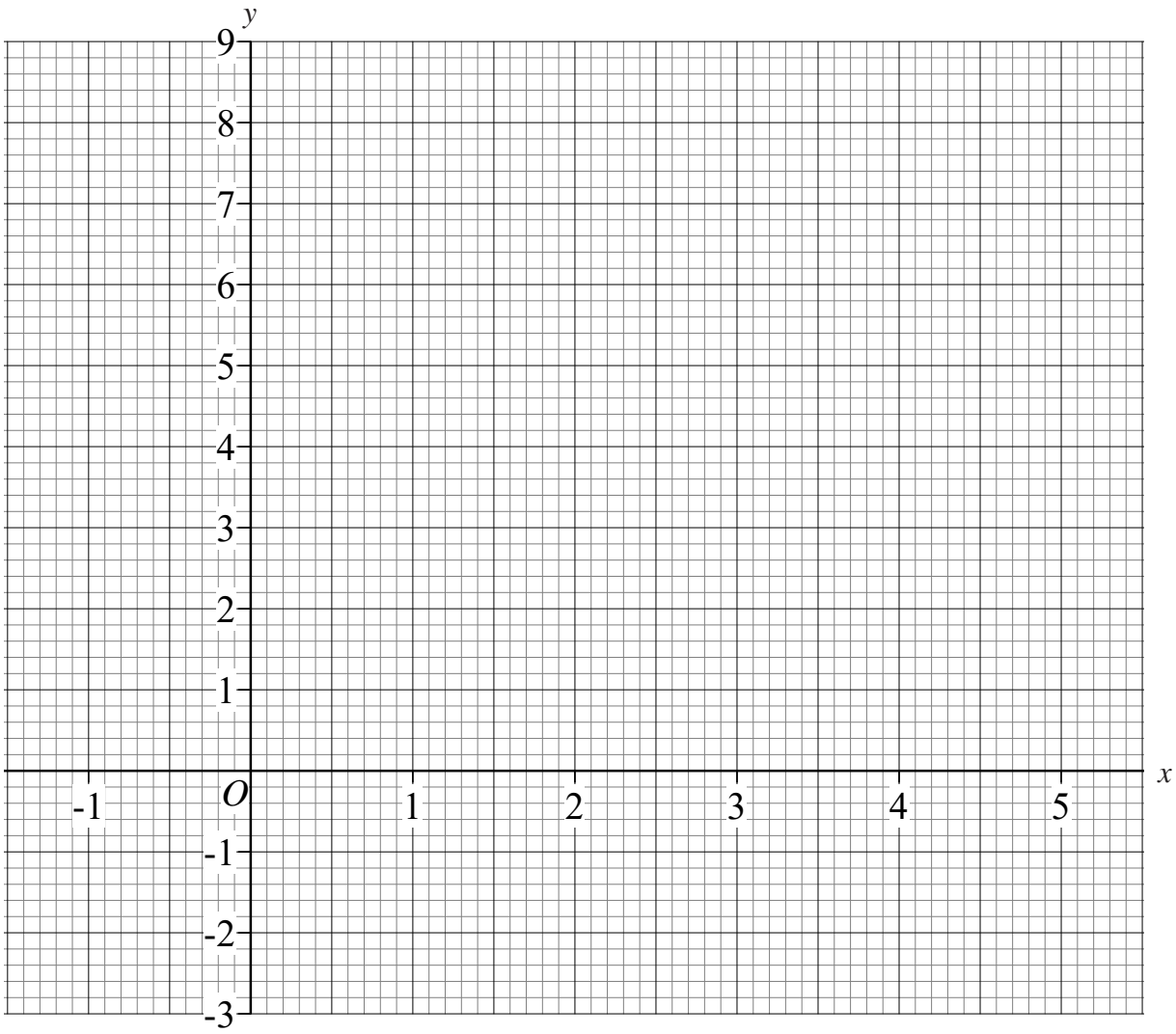

Complete the table of values for $y = x^2 - 4x + 3$

x	-1	0	1	2	3	4	5
y		3	0		0		8

On the grid, draw the graph of $y = x^2 - 4x + 3$

Drawing Quadratic Graphs

1) a) Complete the table of values for $y = x^2 - 3x - 2$

x	-2	-1	0	1	2	3	4
y		2	-2	-4		-2	

b)

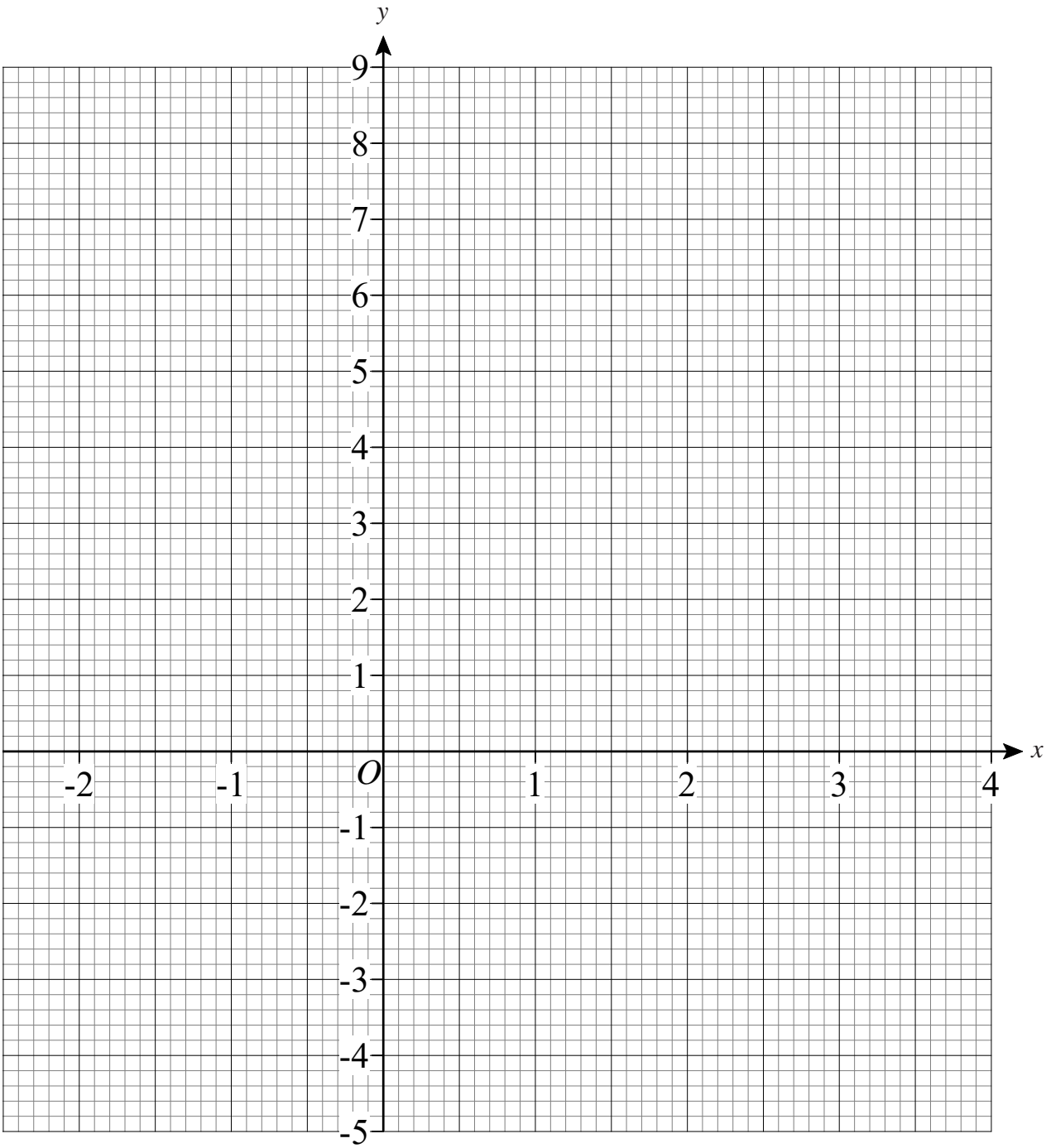

On the grid, draw the graph of $y = x^2 - 3x - 2$

c) Use your graph to estimate the values of x when $y = -1$

Drawing Quadratic Graphs

1) a) Complete the table of values for $y = x^2 + x - 4$

x	-4	-3	-2	-1	0	1	2	3
y	8		-2	-4				8

b)

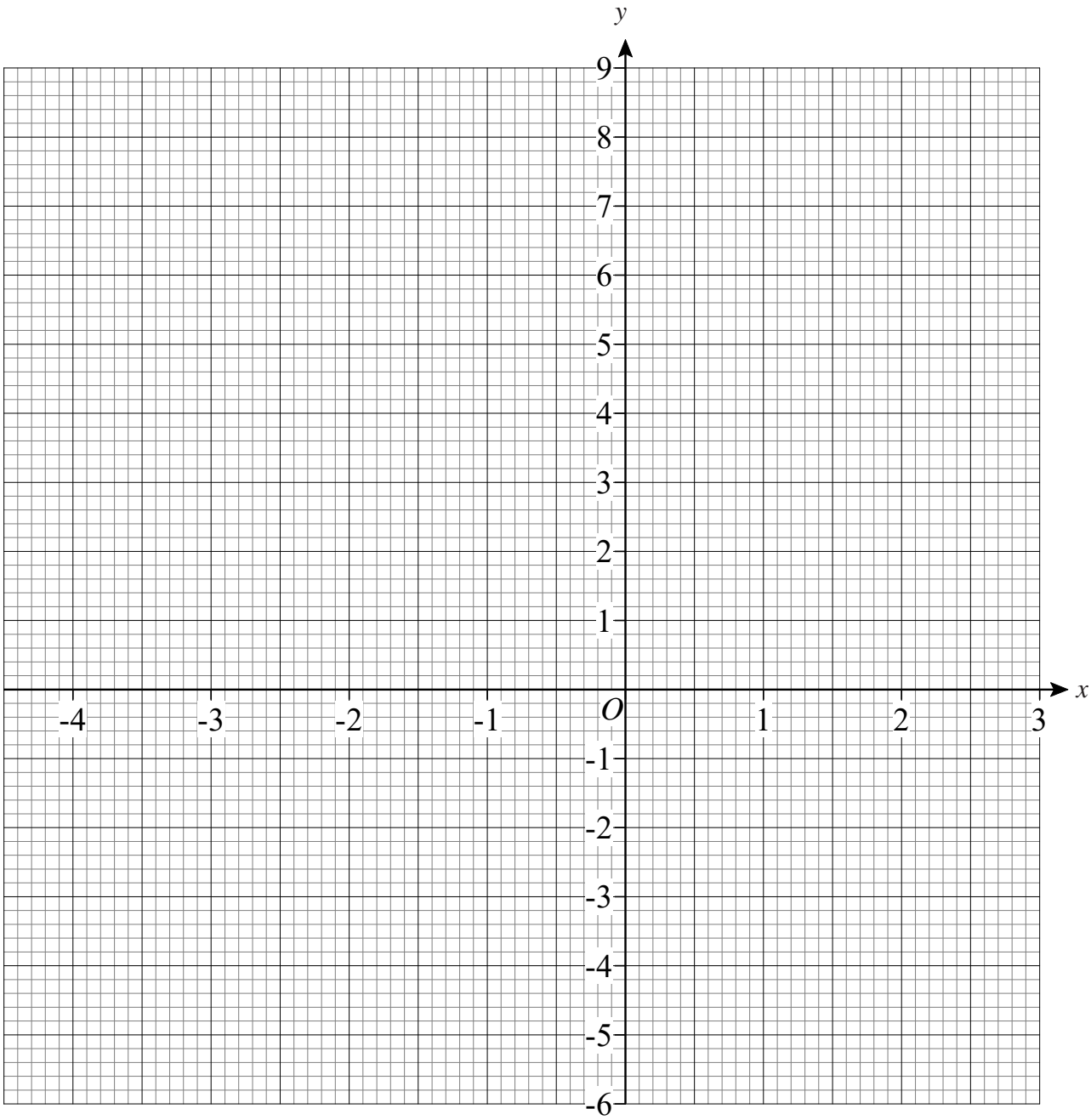

On the grid, draw the graph of $y = x^2 + x - 4$

Drawing Quadratic Graphs

1) a) Complete the table of values for $y = 2x^2 - 3x$

x	-2	-1	0	1	2	3
y	14		0			9

b)

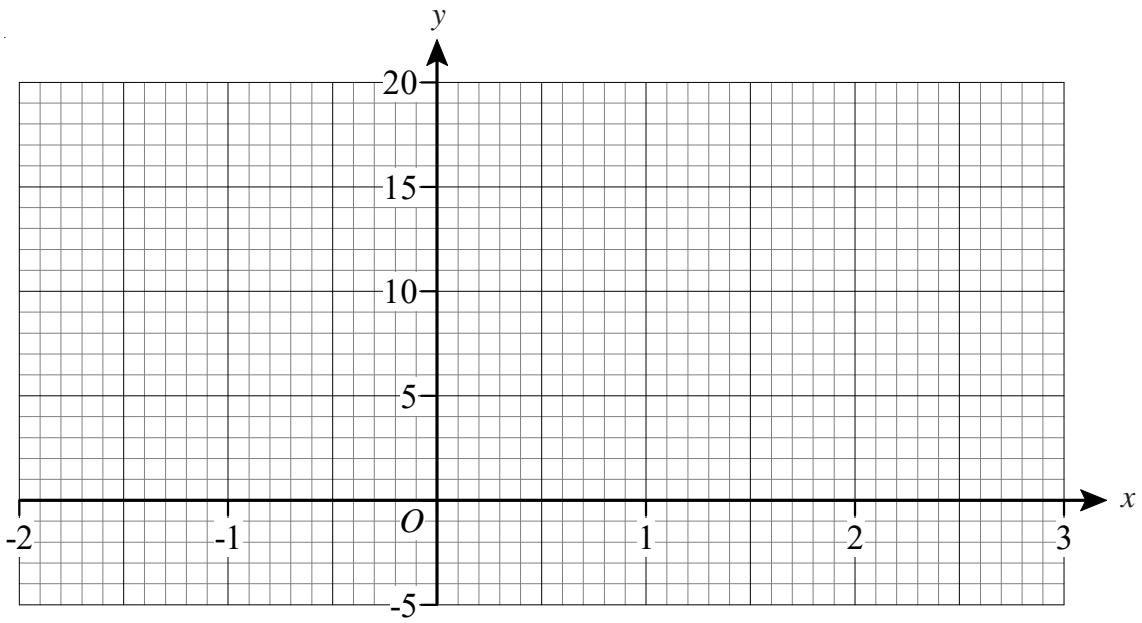

On the grid, draw the graph of $y = 2x^2 - 3x$ for values of x from -2 to 3

c) Use the graph to find the value of y when $x = -1.5$

d) Use the graph to find the values of x when $y = 4$

---

2) a) Complete the table of values for $y = x^2 - 2x$

x	-2	-1	0	1	2	3
y	8		0			

b)

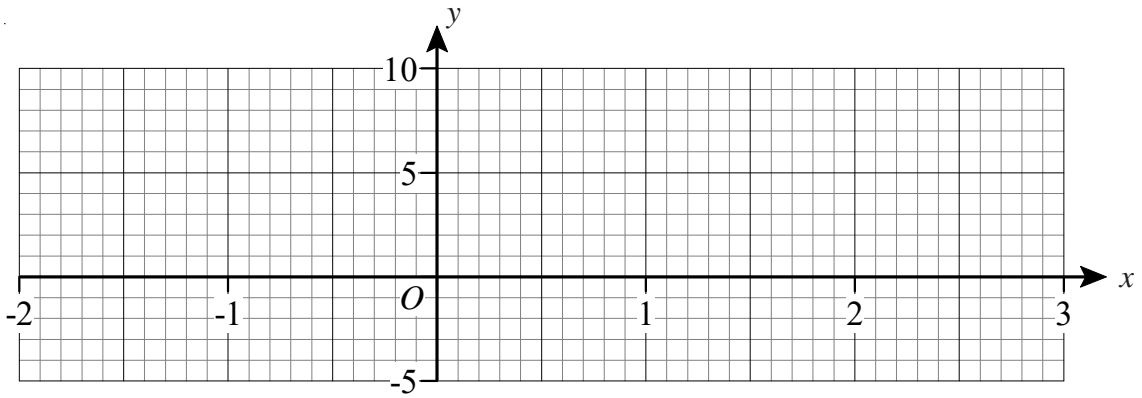

On the grid, draw the graph of $y = x^2 - 2x$ for values of x from -2 to 3

c) (i) On the same axes draw the straight line $y = 2.5$

(ii) Write down the values of x for which $x^2 - 2x = 2.5$

Drawing Quadratic Graphs

1)

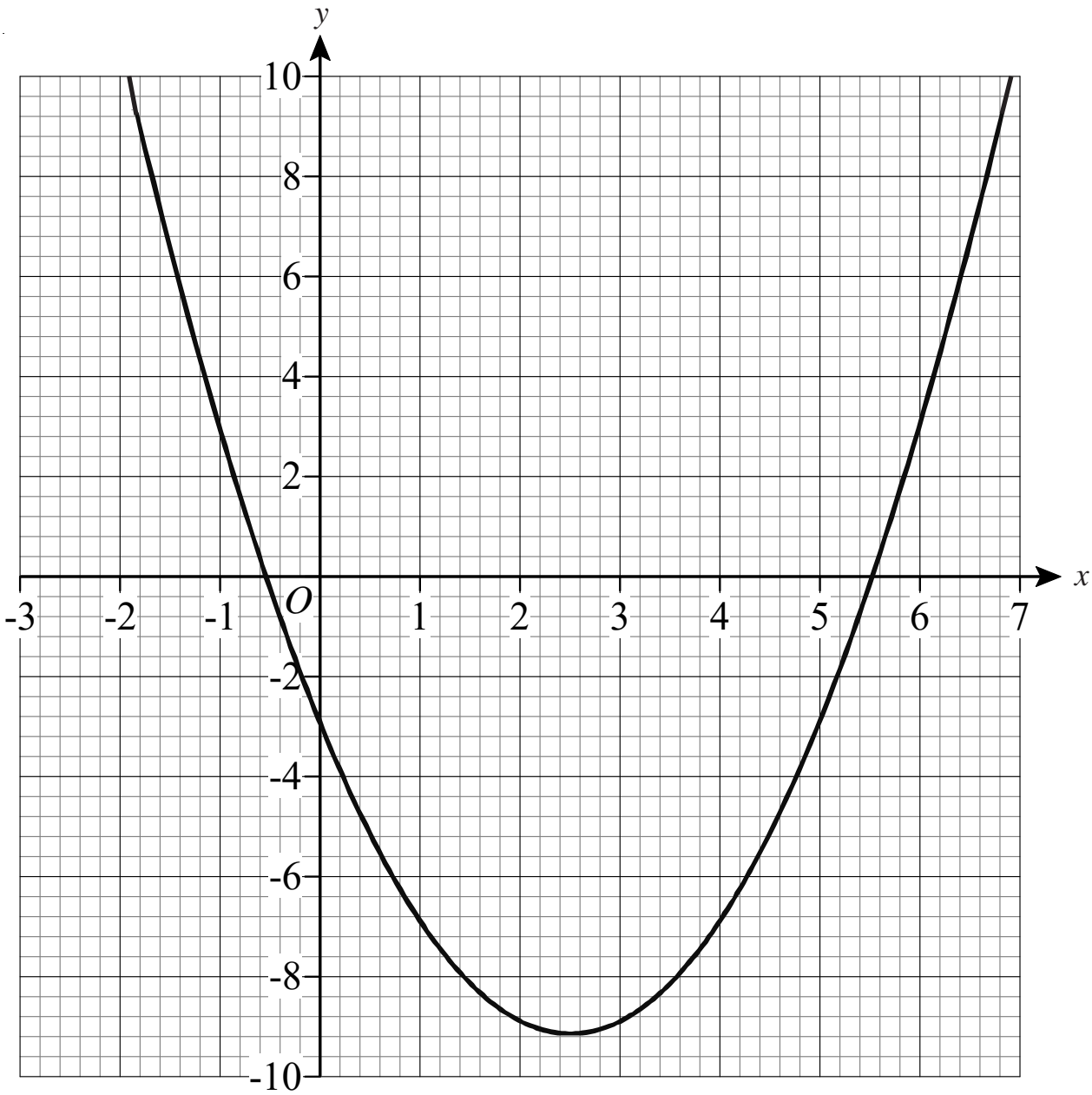

The diagram shows the graph of $y = x^2 - 5x - 3$

a) Use the graph to find estimates for the solutions of

(i) $x^2 - 5x - 3 = 0$

(ii) $x^2 - 5x - 3 = 6$

b) Use the graph to find estimates for the solutions of the simultaneous equations

$y = x^2 - 5x - 3$

$y = x - 4$

Distance-Time Graphs

1)

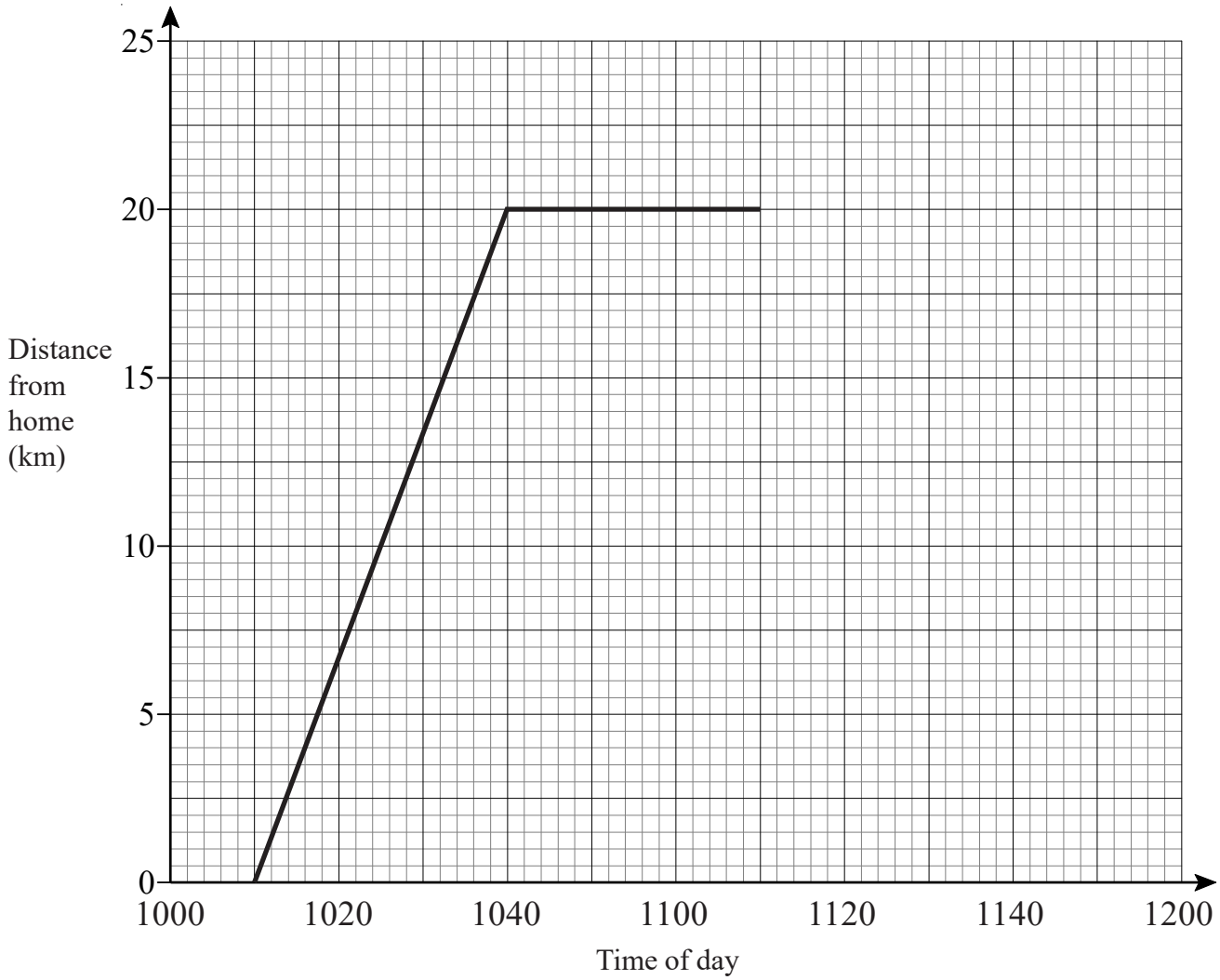

Sarah travelled 20 km from home to her friend's house.
She stayed at her friend's house for some time before returning home.
Here is the travel graph for part of Sarah's journey.

a) At what time did Sarah leave home?

b) How far was Sarah from home at 10 30?

Sarah left her friend's house at 11 10 to return home.

c) Work out the time in minutes Sarah spent at her friend's house.

Sarah returned home at a steady speed.
She arrived home at 11 50

d) Complete the travel graph.

e) Work out Sarah's average speed on her journey from her home to her friend's house.
Give your answer in kilometres per hour.

f) Work out Sarah's average speed on her journey home from her friend's house.
Give your answer in kilometres per hour.

Finding the *n*th Term

1) Here are the first five terms of an arithmetic sequence.

1 3 5 7 9

Find, in terms of n, an expression for the nth term of this sequence.

2) Here are the first five terms of an arithmetic sequence.

6 10 14 18 22

Find, in terms of n, an expression for the nth term of this sequence.

3) Here are the first five terms of an arithmetic sequence.

1 4 7 10 13

Find, in terms of n, an expression for the nth term of this sequence.

4) Here are the first five terms of an arithmetic sequence.

7 12 17 22 27

Find, in terms of n, an expression for the nth term of this sequence.

5) Here are the first five terms of an arithmetic sequence.

8 6 4 2 0

Find, in terms of n, an expression for the nth term of this sequence.

The *n*th Term

1) Here are the first four terms of an arithmetic sequence.

4 7 10 13

Find an expression, in terms of n, for the nth term of the sequence.

2) The nth term of a number sequence is $n^2 + 3$
Write down the first three terms of the sequence.

3) Here are the first five terms of an arithmetic sequence.

2 7 12 17 22

a) Find, in terms of n, an expression for the nth term of this sequence.

b) An expression for the nth term of another sequence is $11 - n^2$

(i) Find the third term of this sequence.

(ii) Find the fifth term of this sequence.

4) The nth term of a sequence is $2n^2$

(i) Find the 4th term of the sequence.

(ii) Is the number 400 a term of the sequence?

Give reasons for your answer.

The *n*th Term

1) The *n*th term of a number sequence is given by $4n + 1$

a) Work out the first **two** terms of the number sequence.

Here are the first four terms of another number sequence.

1 4 7 10

b) Find, in terms of *n*, an expression for the *n*th term of this number sequence.

2) Here is a number pattern.

Line Number			
1	$1^2 + 3^2$	$2 \times 2^2 + 2$	10
2	$2^2 + 4^2$	$2 \times 3^2 + 2$	20
3	$3^2 + 5^2$	$2 \times 4^2 + 2$	34
4			
. . .			
10			

a) Complete Line Number 4 of the pattern.

b) Complete Line Number 10 of the pattern.

c) Use the number pattern to find the answer to $999^2 + 1001^2$

Drawing a Triangle Using Compasses

1)

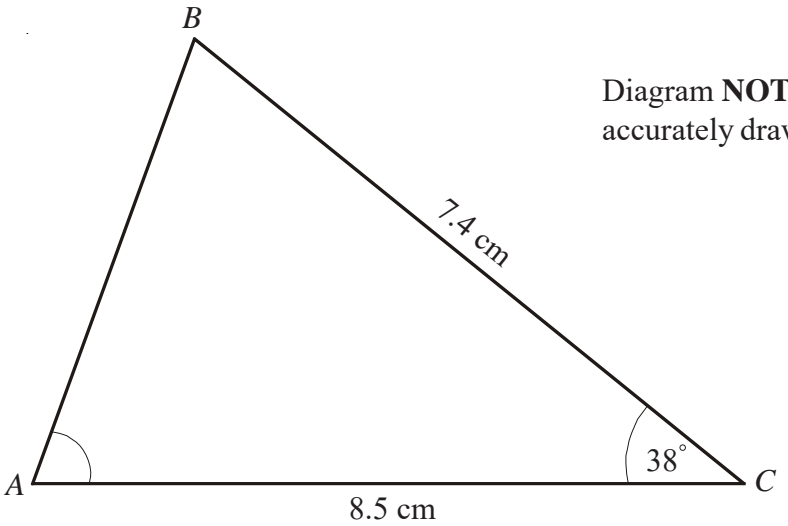

Diagram **NOT** accurately drawn

The diagram shows a sketch of triangle *ABC*.

BC = 7.4 cm
AC = 8.5 cm
Angle *C* = 38°

a) Make an accurate drawing of triangle *ABC*.

b) Measure the size of angle *A* on your diagram.

2) Use ruler and compasses to **construct** an equilateral triangle with sides of length 6 centimetres.
You must show all construction lines.

3)

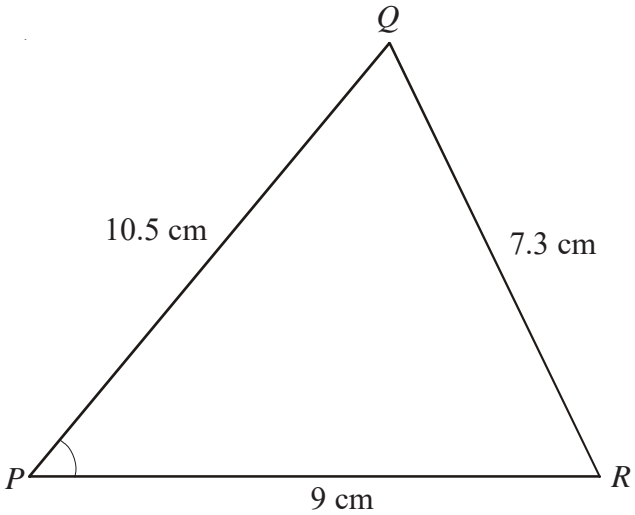

Diagram **NOT** accurately drawn

The diagram shows a sketch of triangle *PQR*.

a) Use ruler and compasses to make an accurate drawing of triangle *PQR*.

b) Measure angle *P*.

Enlargements

1)

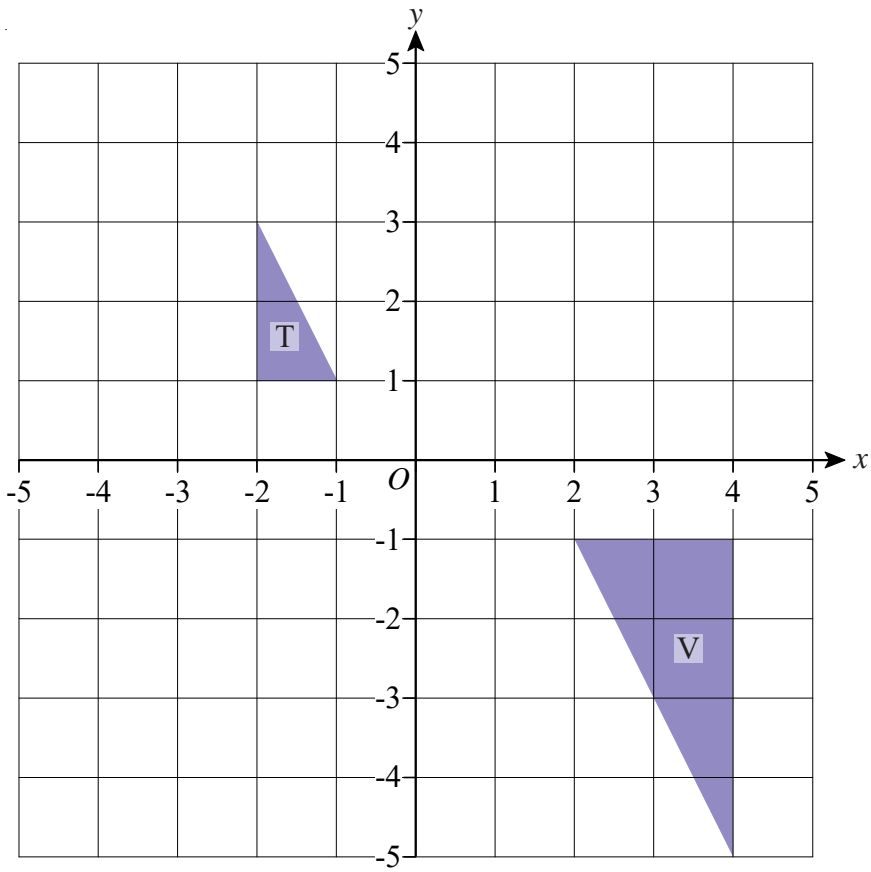

a) Enlarge triangle T by scale factor 2 using point (-5, 2) as the centre of enlargement.
Label your new triangle U.

b) Enlarge triangle V by scale factor a half using the point (-2, -3) as the centre of enlargement.
Label your new triangle W.

2)

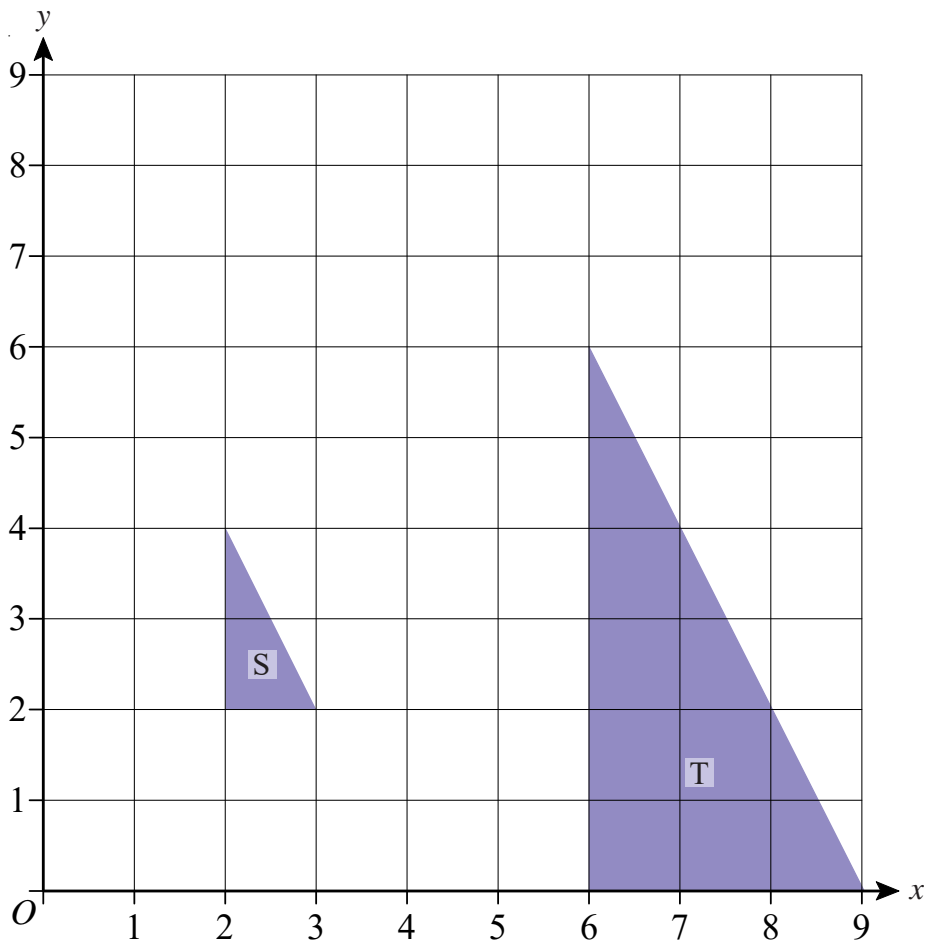

Describe fully the single transformation which maps triangle S to triangle T.

Area of a Circle

1) Find the areas of the following shapes.

a)

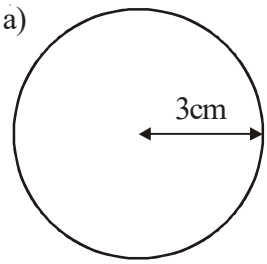

b)

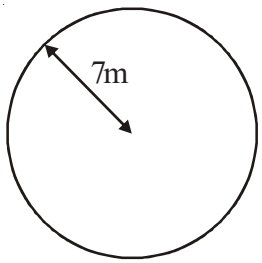

c)

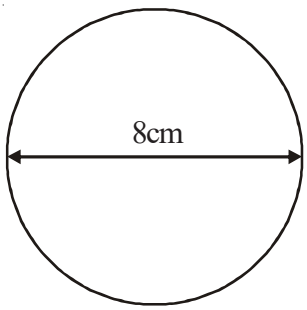

2) Work out the areas of the following shapes.

a)

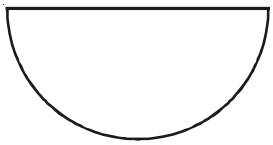

b)

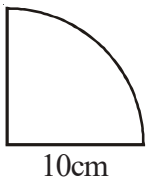

3)

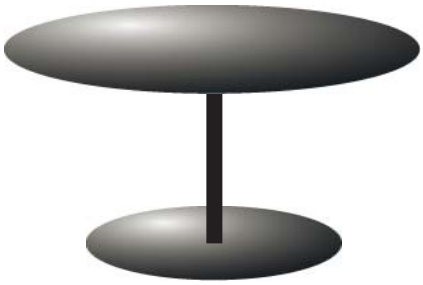

The **radius** of the top of a circular table is 60 cm.
The table also has a circular base with **diameter** 30 cm.

a) Work out the area of the top of the table.

b) Work out the area of the base of the table.

4)

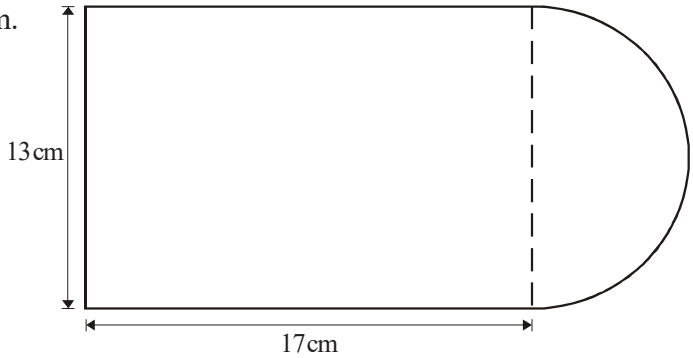

The diagram shows a shape, made from a semi-circle and a rectangle.
The diameter of the semi-circle is 13 cm.
The length of the rectangle is 17 cm.

Calculate the area of the shape.
Give your answer correct to
3 significant figures.

Circumference of a Circle

1) Find the circumference of the following shapes.

a)

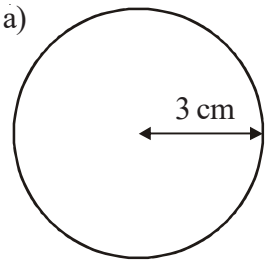

b)

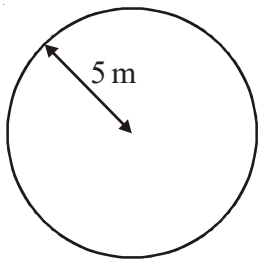

c)

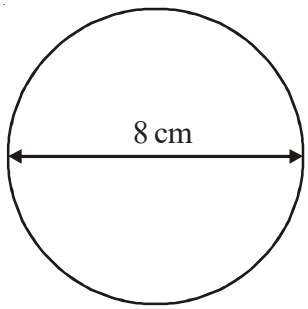

2) Work out the perimeter of the following shapes.

a)

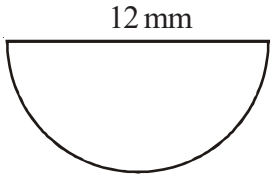

b)

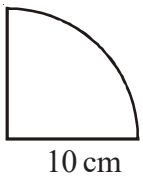

3)

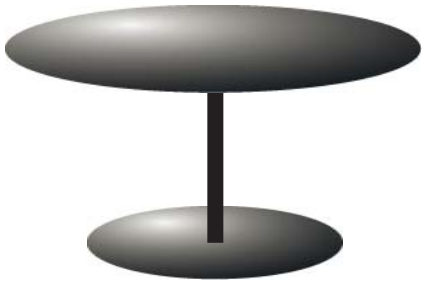

The **radius** of the top of a circular table is 60 cm.
The table also has a circular base with **diameter** 30 cm.

a) Work out the circumference of the top of the table.
Let π be 3.14

b) Work out the circumference of the base of the table.
Let π be 3.14

4)

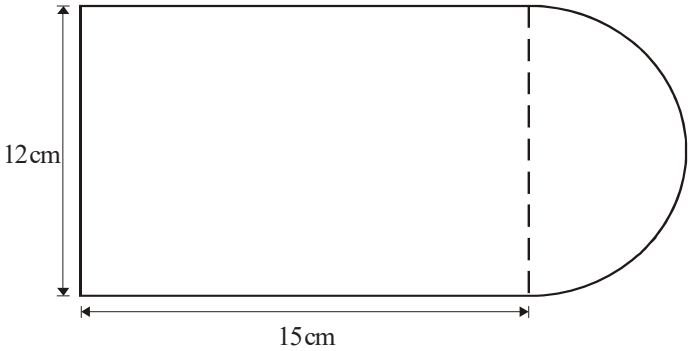

The diagram shows a shape, made from a semi-circle and a rectangle.
The diameter of the semi-circle is 12 cm.
The length of the rectangle is 15 cm.

Calculate the perimeter of the shape.
Give your answer correct to
3 significant figures.

Area and Circumference of a Circle

1)

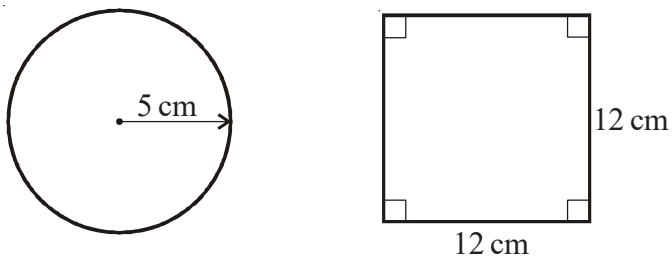

A circle has a radius of 5 cm.
A square has sides of length 12 cm.

Work out the difference between the area of the circle and the area of the square if you take π to be 3.

2)

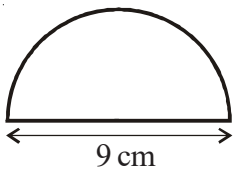

Here is a tile in the shape of a semi-circle.

The diameter of the semi-circle is 9 cm.
Work out the perimeter of the tile.
Give your answer correct to two decimal places.

3)

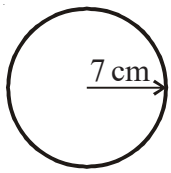

A circle has a radius of 7 cm.

Work out the area of the circle.
Give your answer correct to three significant figures.

4)

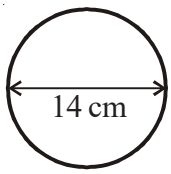

A circle has a diameter of 14 cm.

Work out the circumference of the circle.
Give your answer correct to three significant figures.

Area and Circumference of a Circle

1)

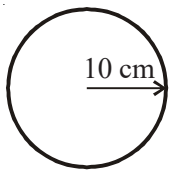

The radius of a circle is 10 cm.

Work out the area of this circle.

2)

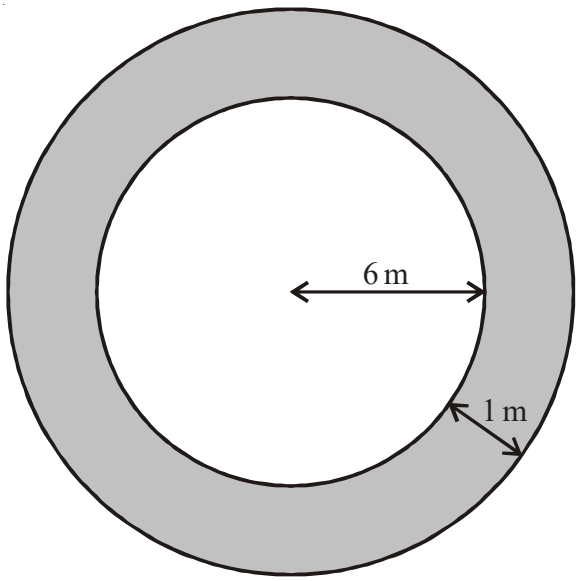

The diagram shows a circular pond with a path around it.

The pond has a radius of 6 m.
The path has a width of 1 m.

Work out the area of the path.
Give your answer correct to 3 significant figures.

3)

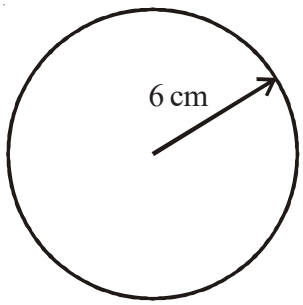

The diagram shows a CD which has a radius of 6 cm.

a) Work out the circumference of the CD.
Give your answer correct to 3 significant figures.

CDs of this size are cut from rectangular sheets of plastic.
Each sheet is 1 metre long and 50 cm wide.

b) Work out the greatest number of CDs which can be cut from one rectangular sheet.

Volume of a Prism

1)

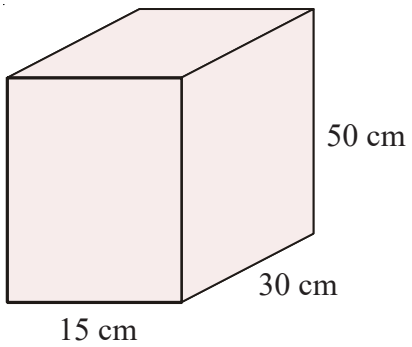

The diagram shows a cuboid.

Work out the volume of the cuboid.

2)

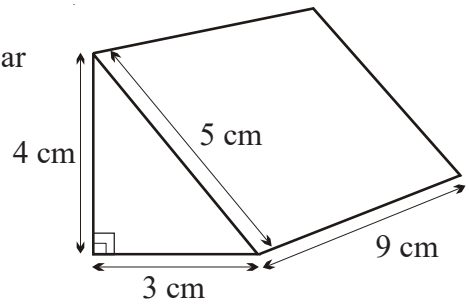

Calculate the volume of this triangular prism.

3)

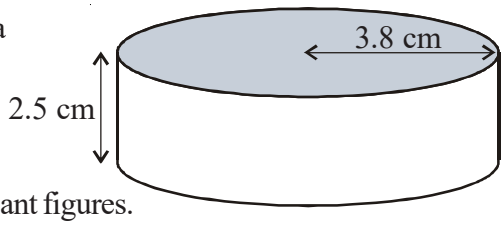

An ice hockey puck is in the shape of a cylinder with a radius of 3.8 cm and a thickness of 2.5 cm.

Work out the volume of the puck.
Give your answer correct to 3 significant figures.

4) A cuboid has: a volume of $80cm^3$
a length of 5 cm
a width of 2 cm

Work out the height of the cuboid.

5)

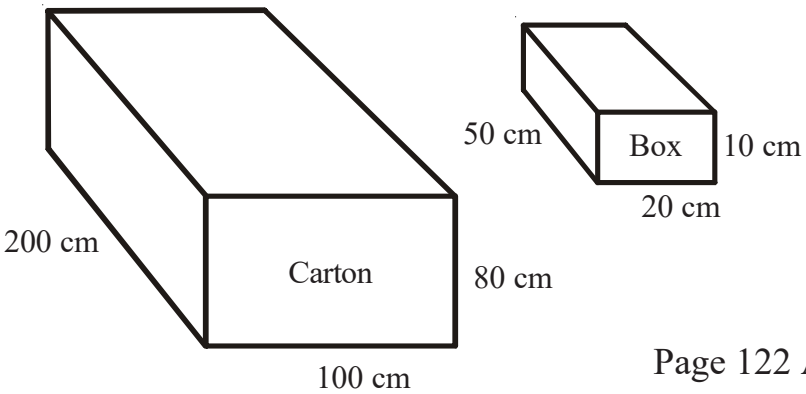

Work out the maximum number of boxes which can fit in the carton.

Volume of a Prism

1)

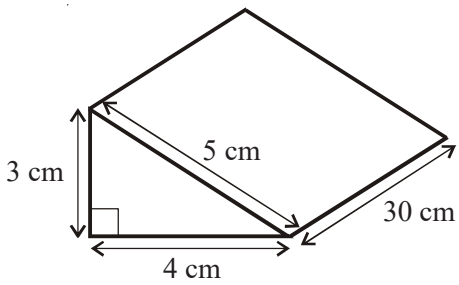

Work out the volume of the prism.

2)

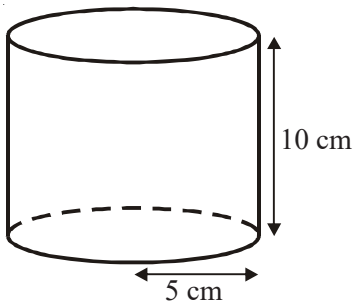

A solid cylinder has a radius of 5 cm and a height of 10 cm.

Work out the volume of the cylinder.

Give your answer correct to 3 significant figures.

3)

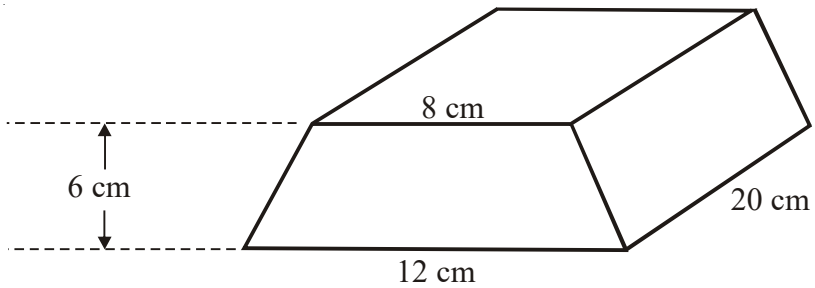

The diagram shows a solid prism made from metal.
The cross-section of the prism is a trapezium.

Find the volume of the prism.
You must state your units.

Tangents, Arcs, Sectors and Segments

Tangent
Radius
Minor sector
Minor segment
Arc
Diameter
Chord
Circumference

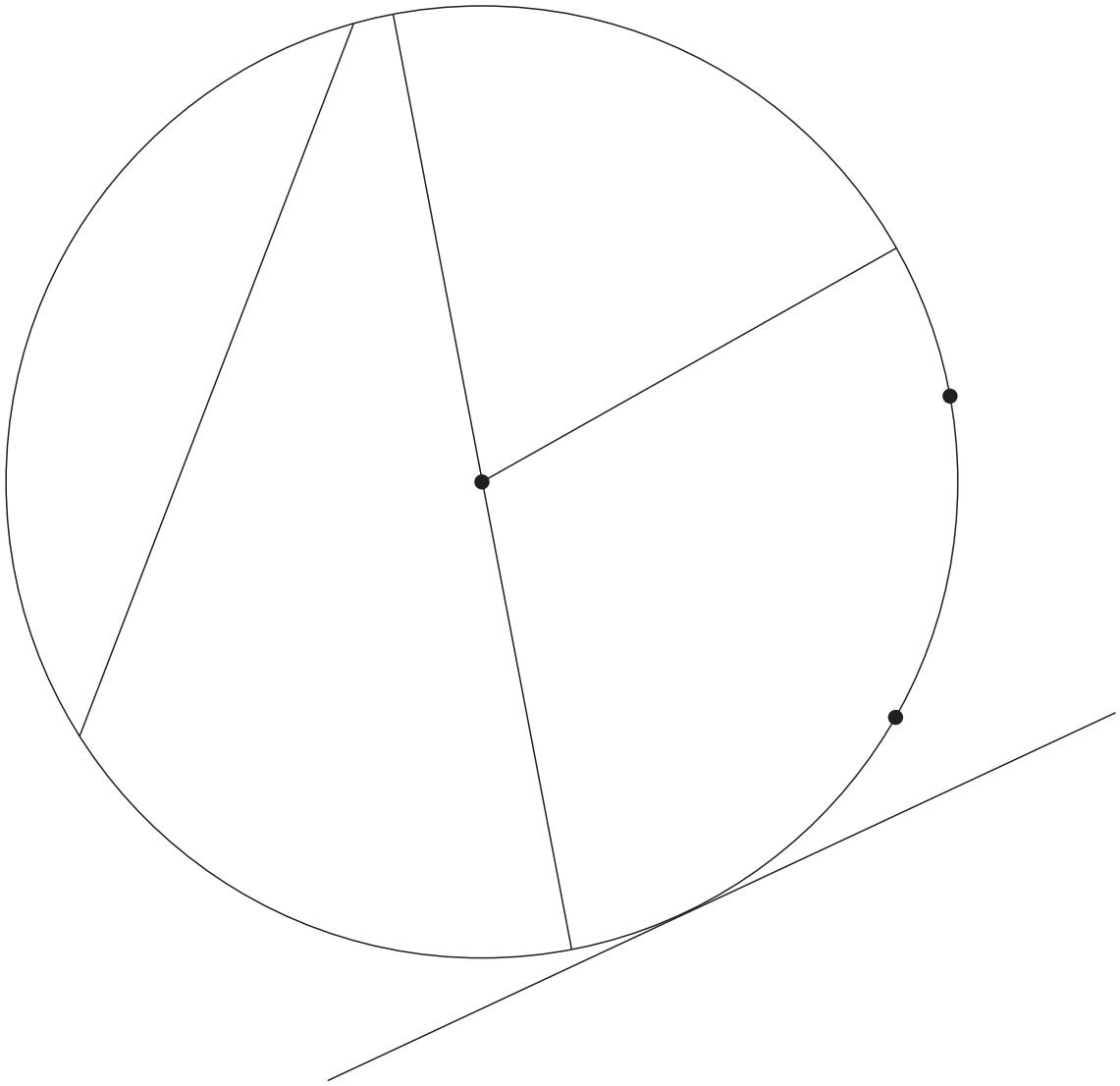

On the diagram, mark on all of the words from the box in an appropriate place.

Compound Units

1) Jane runs 200 metres in 21.4 seconds.

Work out Jane's average speed in metres per second.
Give your answer correct to 1 decimal place.

2) A car travels at a steady speed and takes five hours to travel 310 miles.

Work out the average speed of the car in miles per hour.

3) A plane flies 1440 miles at a speed of 240 mph.

How long does it take?

4) A marathon runner runs at 7.6 mph for three and a half hours.

How many miles has he run?

5) A car takes 15 minutes to travel 24 miles.

Find its speed in **mph**.

6) A cyclist takes 10 minutes to travel 2.4 miles.

Calculate the average speed in mph.

7) Tony went on holiday to Miami.
He travelled from London by plane.

The distance from London to Miami is 7120 km.
The plane journey took 8 hours.

Calculate the average speed of the plane.

Pythagoras' Theorem

1)

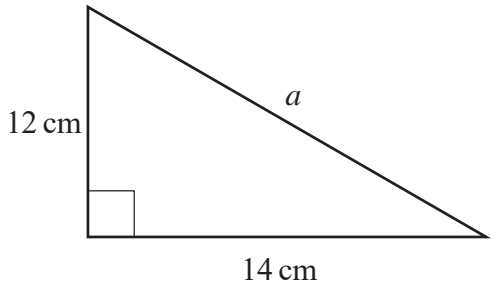

Find the length of side *a*.
Give your answer to 1 decimal place.

2)

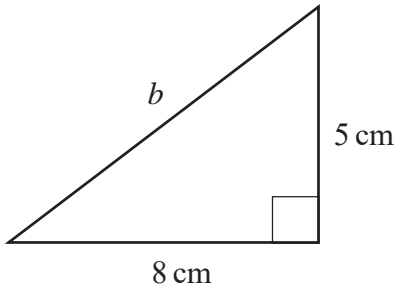

Find the length of side *b*.
Give your answer to 1 decimal place.

3)

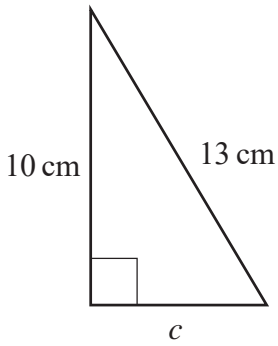

Find the length of side *c*.
Give your answer to 1 decimal place.

4)

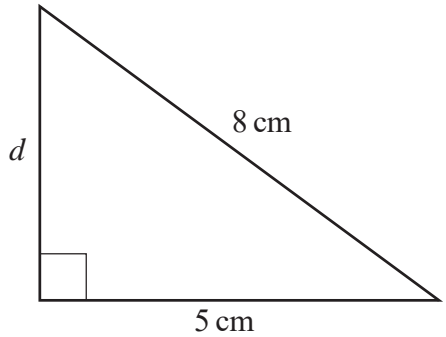

Find the length of side *d*.
Give your answer to 1 decimal place.

5)

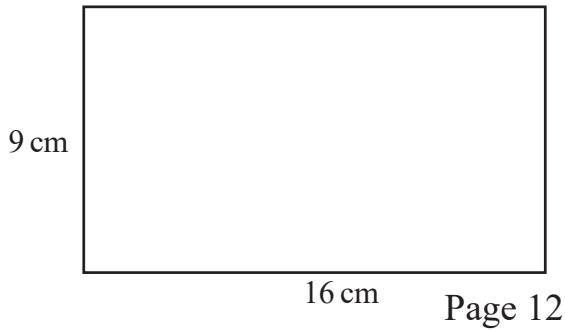

Find the length of the diagonal of this rectangle.
Give your answer to 1 decimal place.

Pythagoras' Theorem

1)

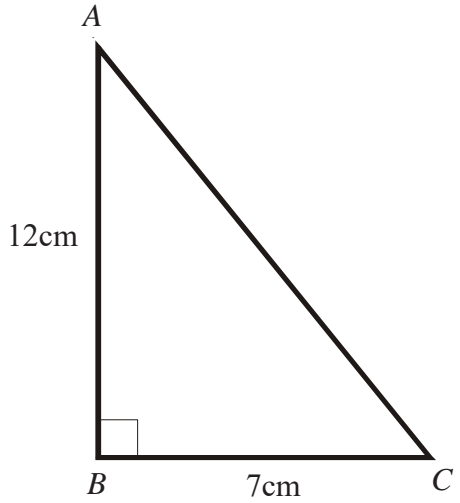

Find the length of side *AC*.
Give your answer to 1 decimal place.

2)

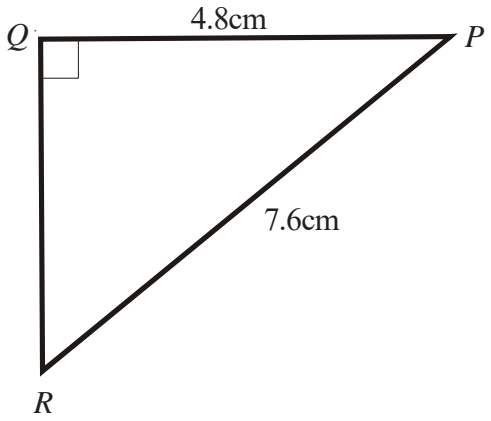

Find the length of side *QR*
Give your answer to 1 decimal place.

3)

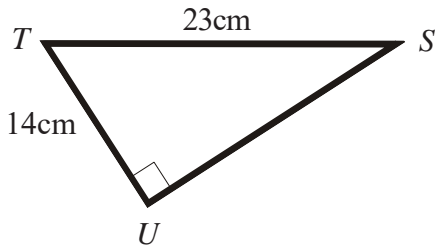

Find the length of side *SU*
Give your answer to 1 decimal place.

4)

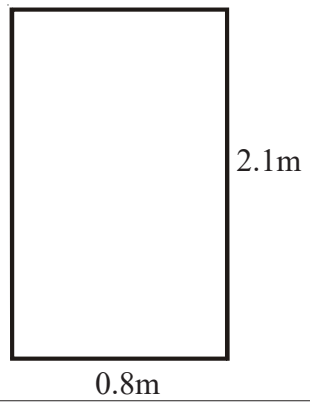

Below is a picture of a doorway.
Find the size of the diagonal of the doorway.
Give your answer to 1 decimal place.

5)

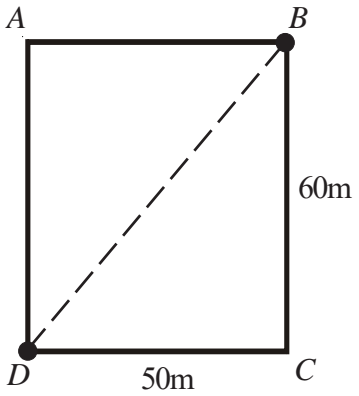

In the sketch of the rectangular field, below, James wants to walk from *B* to *D*.

Which of the following routes is shorter and by how much?
From *B* to *C* to *D* or straight across the field from *B* to *D*.
Give your answer to the nearest metre.

6)

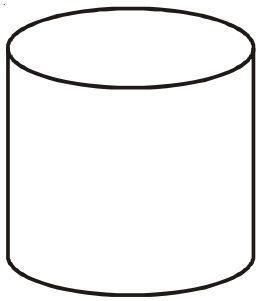

Fiona keeps her pencils in a cylindrical beaker as shown below.
The beaker has a diameter of 8cm and a height of 17cm.
Will a pencil of length 19cm fit in the beaker without poking out of the top?
All workings must be shown.

Pythagoras' Theorem

1)

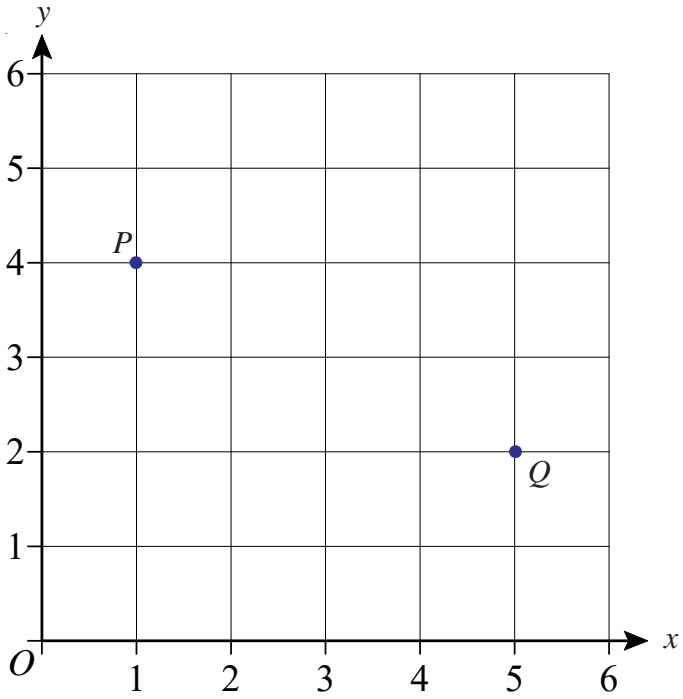

Points P and Q have coordinates (1, 4) and (5, 2).
Calculate the shortest distance between P and Q.
Give your answer correct to 1 decimal place.

2)

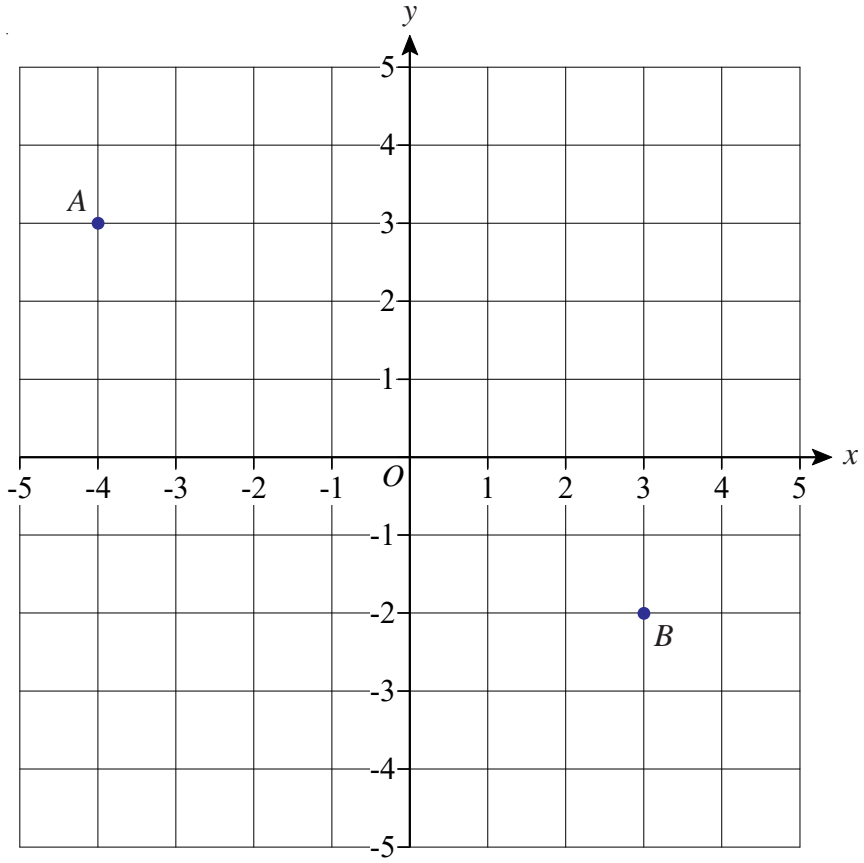

Points A and B have coordinates (-4, 3) and (3, -2).
Calculate the shortest distance between A and B.
Give your answer correct to 1 decimal place.

Bearings

1)

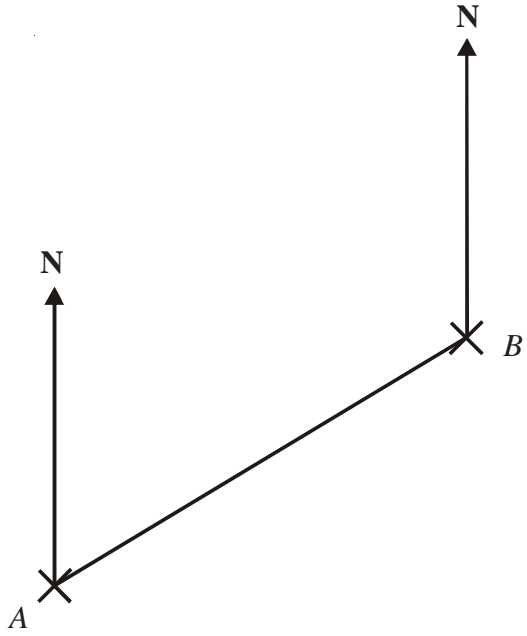

The diagram shows the position of two telephone masts, *A* and *B*, on a map.

a) Measure the bearing of *B* from *A*.

Another mast *C* is on a bearing of 160° from *B*.
On the map, *C* is 4 cm from *B*.

b) Mark the position of *C* with a cross and label it *C*.

2)

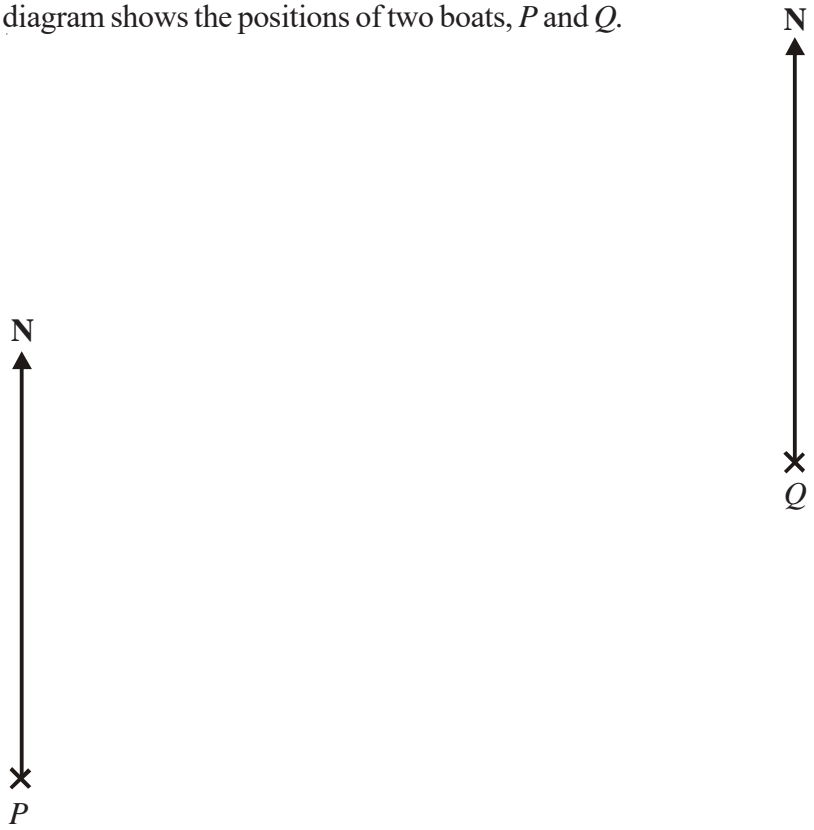

The diagram shows the positions of two boats, *P* and *Q*.

The bearing of a boat *R* from boat *P* is 050°
The bearing of boat *R* from boat *Q* is 320°

In the space above, draw an accurate diagram to show the position of boat *R*.
Mark the position of boat *R* with a cross (×). Label it *R*.

Bearings

1)

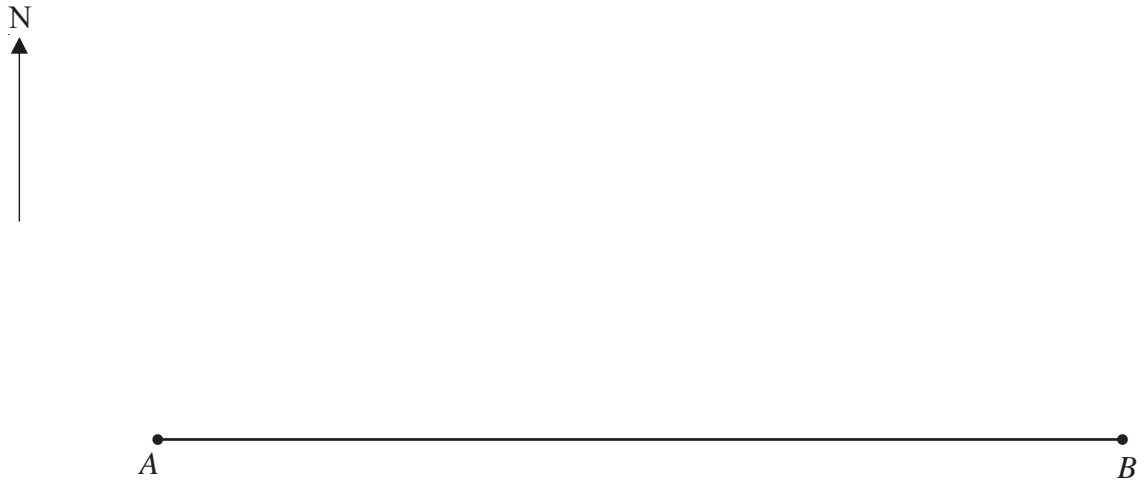

School B is due east of school A.
C is another school.
The bearing of C from A is 065°.
The bearing of C from B is 313°.

Complete the scale drawing below.
Mark with a cross the position of C.

2)

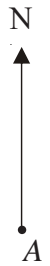

In the diagram, point A marks the position of Middlewitch.
The position of Middlemarch is to be marked on the diagram as point B
On the diagram, mark with a cross the position of B given that:
B is on a bearing of 320° from A and
B is 5 cm from A

3)

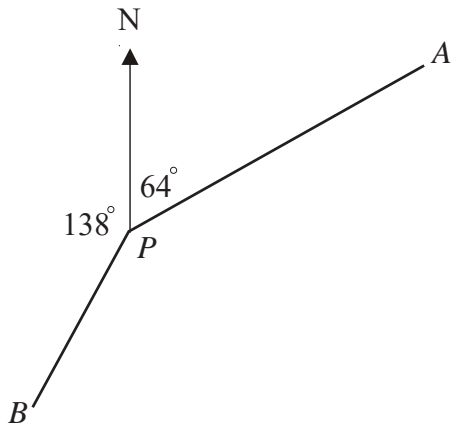

*Diagram **NOT** accurately drawn.*

Work out the bearing of
a) B from P
b) P from A

Venn Diagrams

1)

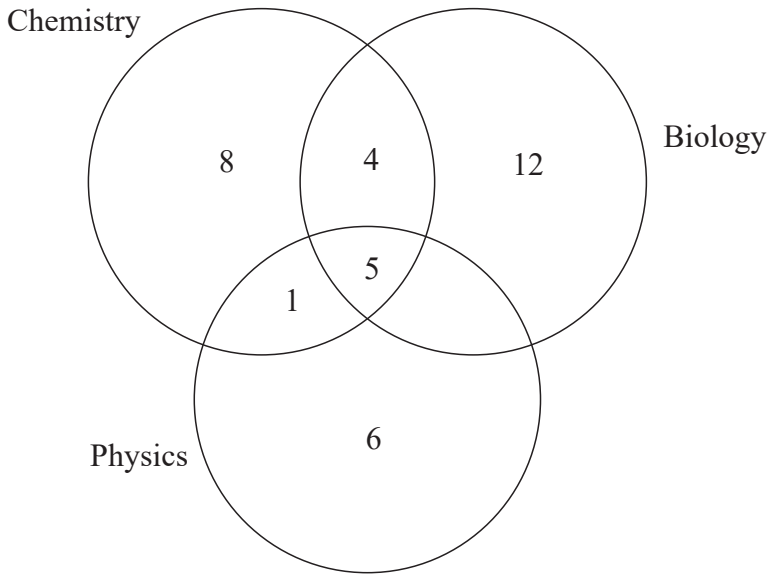

The Venn diagram shows the number of students studying one or more of the sciences Chemistry, Biology and Physics.

a) How many students are represented in this Venn diagram?

b) How many students are studying exactly two sciences?

c) What is the probability that a student chosen at random is not studying Physics?

2)

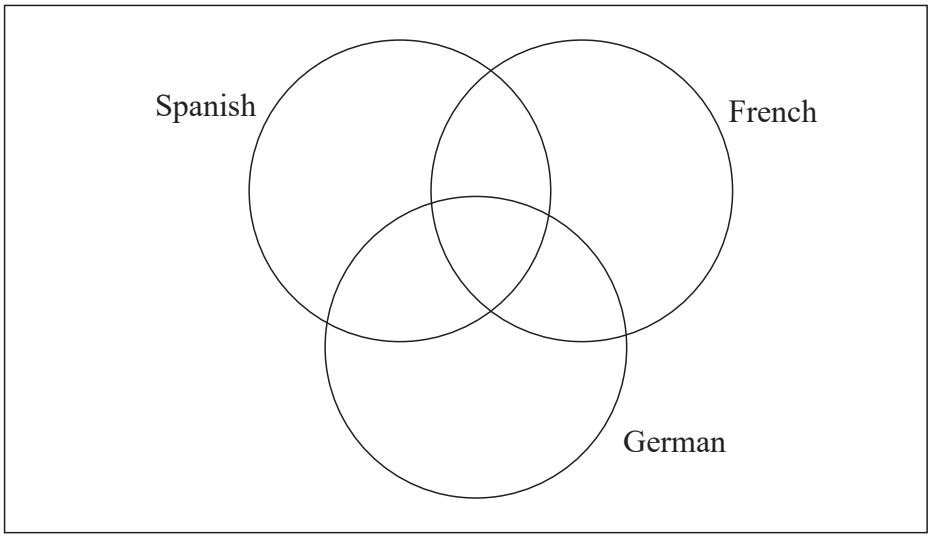

There are 31 student who study languages.
All 31 study at least one of Spanish, French or German.
4 study all three languages.
9 study Spanish and French.
7 study French and German.
6 study Spanish and German.
7 study only French and 5 study only German.
Complete the Venn diagram to show this information.

Pie Charts

1)

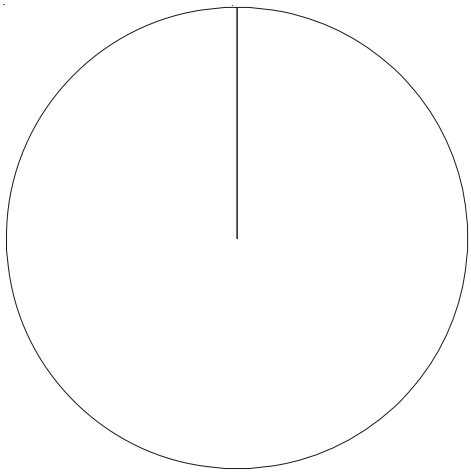

Patrick asked some of his colleagues which was their favourite holiday destination.
The table shows the results.

City	Frequency
Alicante	8
Paris	7
Ibiza	15
St Lucia	1
Biarritz	9

Draw a pie chart to illustrate the information.

2)

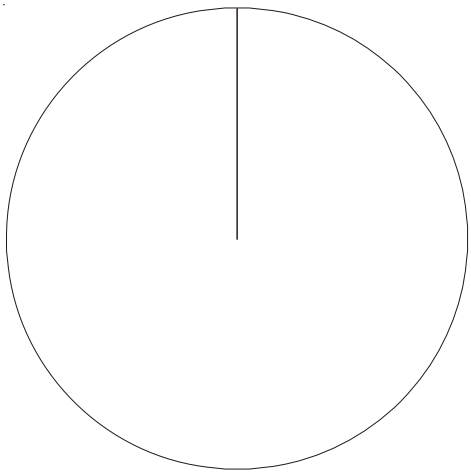

Brian asked 60 people which region their favourite rugby team came from.
The table shows the results.

Region	Frequency
Southern England	9
London	23
Midlands	16
Northern England	12
Total	60

Draw a pie chart to illustrate the information.

3)

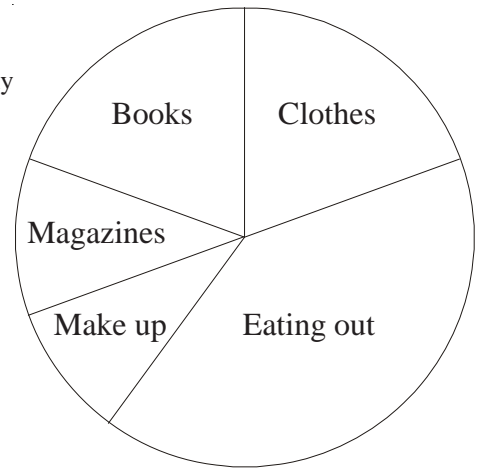

Diagram accurately drawn

Sophie represents her monthly expenses using a pie char

Numbers from her table have been rubbed out by mistake.
Use the pie chart to complete the table.

		Angle
Clothes	£35	
Eating out		
Make up	£17	34°
Magazines		
Books		
Total	£180	

Stem and Leaf Diagrams

1) 16 students sat a Maths test.
Here are their marks:

64	72	39	45	49	67	73	50
73	44	55	77	51	62	64	79

Draw a stem and leaf diagram to show this information.

2) Pat is carrying out a survey on how tall pupils in her class are.
Here are their heights in cm:

173	162	170	169	163	173	156
159	161	168	177	182	170	169

Draw a stem and leaf diagram to show this information.

3) The stem and leaf diagram, below, shows information about the times, in minutes, it takes a group of people to eat their breakfast.

0	5	7	9		
1	0	0	5	8	8
2	0	2	3	5	7
3	2	5			

Key: 1|0 represents 10 minutes.

a) How many people are in the group?

b) How many people spend 15 minutes or more eating their breakfast?

c) Find the median time that it took to eat breakfast.

Stem and Leaf Diagrams

1) Here are the ages, in years, of 15 office workers.

34	54	42	27	36
23	31	41	50	35
44	29	45	45	53

Draw an ordered stem and leaf diagram to show this information.
You must include a key.

Key:

2) Tony collected some information about the heights of 21 plants.
This information is shown in the stem and leaf diagram.

1	1	1	3	5			
2	3	4	5	9	9		
3	0	2	3	3	5	7	8
4	1	2	4	8	9		

Key 3|6 means 36 mm

Find the median.

3) Here are the ages, in years, of 16 people.

36	47	18	22	36	28	45	30
38	27	41	16	36	48	28	21

a) Draw an ordered stem and leaf diagram to show this information.
You must include a key.

Key:

b) Find the median age.

Stem and Leaf Diagrams

1) Here are the weights in grams, to the nearest gram, of 15 eggs.

34	45	42	54	50
37	61	44	56	52
63	57	51	37	64

Draw an ordered stem and leaf diagram to show this information.
You must include a key.

Key:

2) Here are the weights, in grams, of 16 eggs.

46	44	50	52	45	60	54	61
59	55	56	47	53	61	57	58

Draw an ordered stem and leaf diagram to show this information.
You must include a key.

Key:

3) Sue plays golf.
Here are 15 of her scores.

68	75	81	85	79
81	90	76	92	83
72	82	81	77	72

Draw an ordered stem and leaf diagram to show this information.
You must include a key.

Key:

Scatter Diagrams

1)

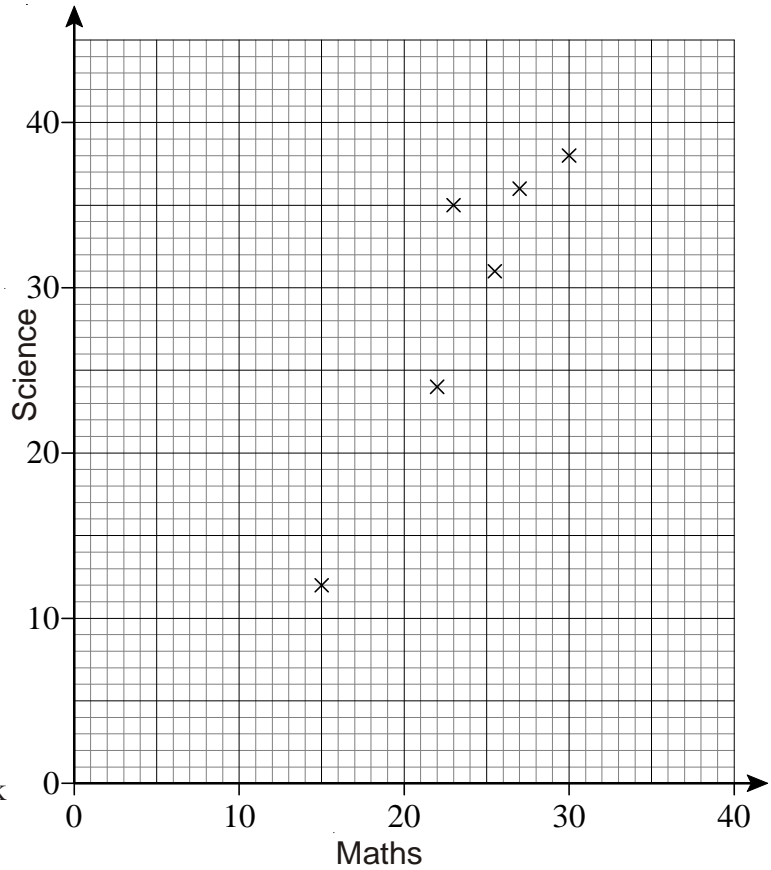

The scatter graph shows some information about the marks of six students.
It shows each student's marks in Maths and Science.

The table below shows the marks for four more students.

Maths	22	8	17	26
Science	30	12	24	24

a) On the scatter graph, plot the information from the table.
b) Draw a line of best fit.
c) Describe the correlation between the marks in Maths and the marks in Science.

Another student has a mark of 18 in Science.
d) Use the line of best fit to estimate the mark in Maths of this student.

---

2)

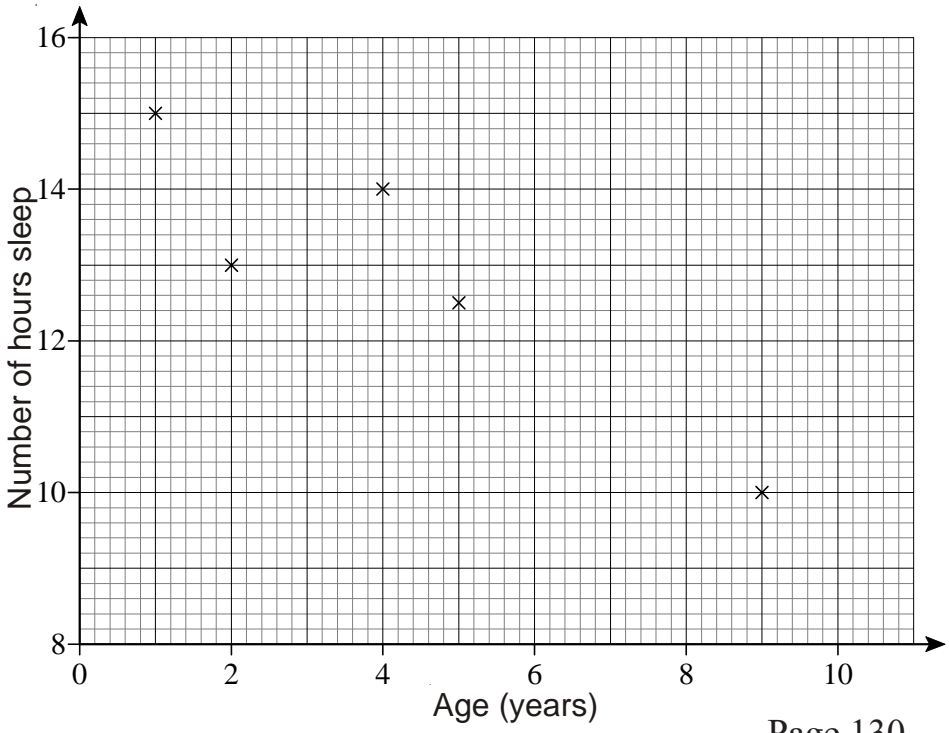

The table below shows the average daily number of hours sleep of 10 children.

Age (years)	4	2	5	1	9	6	8	7	10	1.5
Number of hours sleep	14	13	12.5	15	10	12.5	10.8	12	11	14

The first five results have been plotted on the scatter diagram.

a) Plot the next five points.

b) Draw a line of best fit.

c) Describe the relationship between the age of the children and their number of hours sleep per day.

d) Use your scatter graph to estimate the number of hours sleep for a 3 year old child.

Averages From a Table

1) Tom carried out a survey of the number of school dinners 34 students had in one week.

The table shows this information.

Number of school dinners	**Frequency**	
0	0	
1	7	
2	14	
3	7	
4	4	
5	2	

Calculate the mean number of school dinners.
Give your answer to 1 decimal place.

2) The number of pens in each pupil's pencil case in a classroom has been counted.
The results are displayed in a table.

Number of pens	Number of pupils
0	4
1	6
2	7
3	5
4	3
5	1

a) Work out the total number of pens in the classroom.

b) Write down the modal number of pens in a pencil case.

c) Work out the mean number of pens in a pencil case.

d) Work out the range of the number of pens in a pencil case.

3) Thomas is analysing the local football team.
He records the number of goals scored in each football match in the past twelve months.

Goals scored	Frequency
0	7
1	5
2	3
3	6
4	2
5	1
6	1

Thomas said that the mode is 7
Thomas is wrong.

a) Explain why.

b) Calculate the mean number of goals scored.

Negative Indices

1) Find the value of:

a) 2^{-3}

b) 3^{-2}

c) 5^{-1}

d) 10^{-4}

2) Find the value of:

a) $2^{-3} \times 4^{-1}$

b) $10^{-2} \times 2^{-4}$

c) 5×5^{-3}

d) 8×2^{-3}

3) Write these numbers in order of size.

Start with the smallest.

3^2 3^{-1} 0.3 3^0 3^{-2} -3

4) If $2^x = \frac{1}{64}$, find the value of x.

Error Intervals

1) A number, x, rounded to 1 decimal place is 4.7

Write down the error interval for x.

2) A number, y, rounded to 2 decimal places is 12.36

Write down the error interval for y.

3) A number, x, rounded to 1 significant figure is 400.

Write down the error interval for x.

4) A number, y, rounded to 2 significant figures is 67000.

Write down the error interval for y.

5) A number, x, rounded to 3 significant figures is 24100.

Write down the error interval for x.

Percentage Change

1) A car dealer is comparing his sales over the past two years.
In 2006, he sold 175 cars.
In 2007, he sold 196 cars.

Work out the percentage increase in the number of cars sold.

2) In September 2005, the number of pupils attending MathsWatch College was 1352.
In September 2006, the number of pupils attending MathsWatch College was 1014.

Work out the percentage decrease in the number of pupils attending MathsWatch College.

3) The usual price of a shirt is £32.50
In a sale, the shirt is reduced to £29.25

What is the percentage reduction?

4) Olivia opened an account with £750 at the MathsWatch Bank.
After one year, the bank paid her interest.
She then had £795 in her account.

Work out, as a percentage, MathsWatch Bank's interest rate.

5) Keith buys a house for £270 000 and sells it two years later for £300 000.

What is his percentage profit?
Give your answer to 2 significant figures.

6) Shelley bought some items at a car boot sale and then sold them on ebay.
Work out the percentage profit or loss she made on each of these items.

a) Trainers bought for £15, sold for £20

b) DVD recorder bought for £42, sold for £60.90

c) Gold necklace bought for £90, sold for £78.30

d) A DVD collection bought for £120, sold for £81.60

Compound Interest and Depreciation

1) Henry places £6000 in an account which pays 4.6% compound interest each year.
Calculate the amount in his account after 2 years.

2) Sarah puts £8600 in a bank. The bank pays compound interest of 3.8% per year.
Calculate the amount Sarah has in her account after 4 years.

3) Mary deposits £10000 in an account which pays 5.6% compound interest per year.
How much will Mary have in her account after 5 years?

4) Susan places £7900 in an account which pays 2.4% compound interest per year.
How much interest does she earn in 3 years?

5) Harry puts money into an account which pays 6% compound interest per year.
If he puts £23000 in the account for 5 years how much interest will he earn altogether?

---

6) Laura buys a new car for £14600.
The annual rate of depreciation is 23%.
How much is the car worth after 3 years?

7) The rate of depreciation of a particular brand of computer is 65% per year. If the cost of the computer when new is £650 how much is it worth after 2 years?

8) Sharon pays £3500 for a secondhand car.
The annual rate of depreciation of the car is 24%
How much will it be worth four years after she has bought it?

---

9) Dave places £17000 in an account which pays 4% compound interest per year.
How many years will it take before he has £19122.69 in the bank?

10) A new motorbike costs £8900.
The annual rate of depreciation is 18% per year.
After how many years will it be worth £2705.66?

Ratio Questions

1) A forest has 1260 trees.
The trees are maple, beech or oak.

A fifth of the trees are maple and the number of maple trees is 3 times the number of beech trees.
The rest of the trees are oak.

number of oak : number of beech = n : 1

Work out the value of n.
You must show how you get your answer.

2) $a : b$ is 2 : 5 and $b : c$ is 3 : 8

Work out $a : c$

Give your answer in its simplest form.

3) Given that $\frac{x}{y} = \frac{1}{3}$ and $\frac{y}{z} = \frac{4}{5}$

find $x : z$

4) $p : q = 1 : 5$

Circle the correct equation.

$q = \frac{p}{5}$ $\quad$ $q = p + 4$ $\quad$ $q = p - 4$ $\quad$ $q = 5p$

5) $a : b = 7 : 2$

Form an equation.

6) $x : y = \frac{1}{3} : \frac{2}{5}$

What is x as a fraction of y?

Circle your answer.

$\frac{1}{5}$ $\quad$ $\frac{5}{6}$ $\quad$ $\frac{3}{8}$ $\quad$ $\frac{6}{5}$

Finding the Equation of a Straight Line

1)

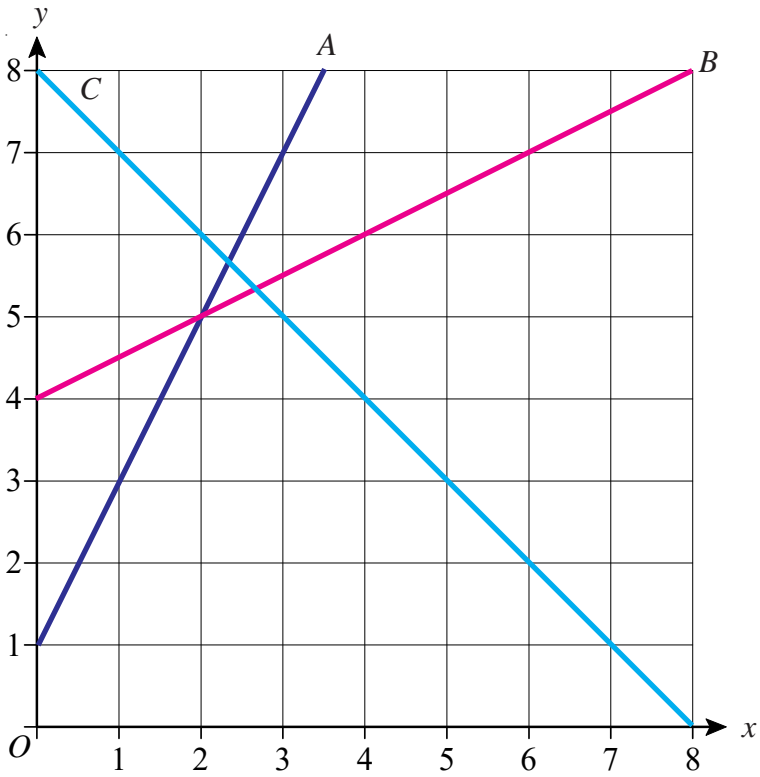

Find the equations of lines A, B and C on the axes below

2)

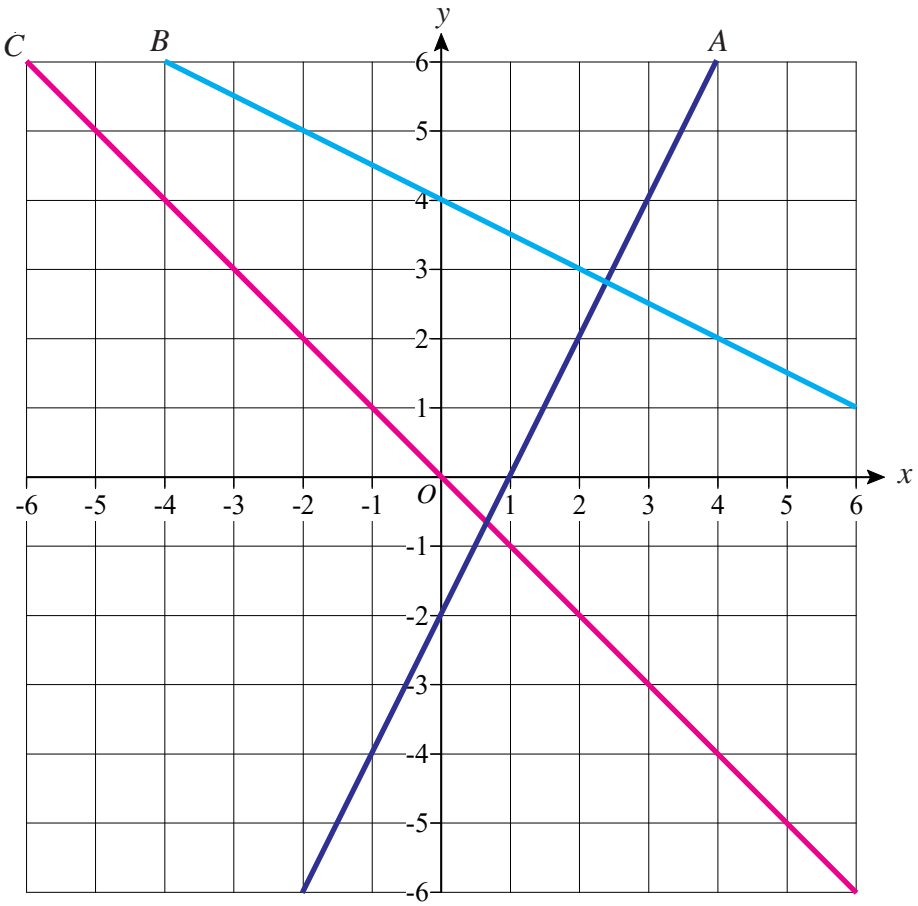

Find the equations of lines A, B and C on the axes below

Finding the Equation of a Straight Line

1)

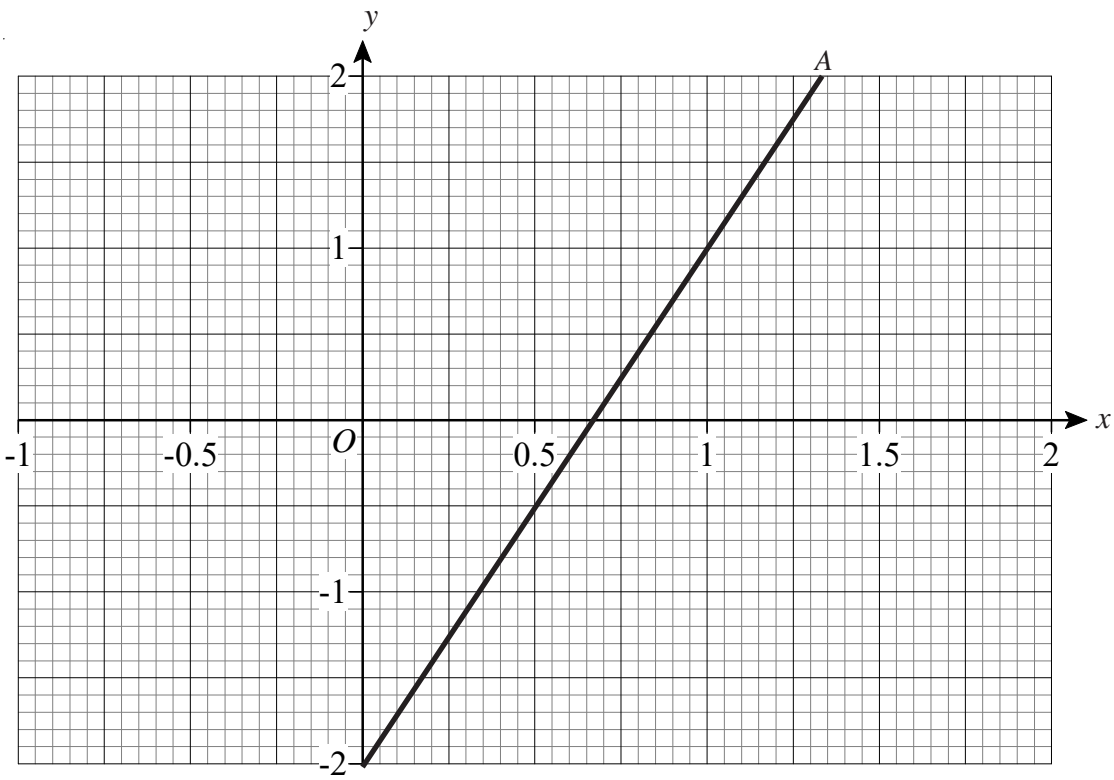

Find the equation of line *A* on the grid below.

2) A straight line passes through points (0, 4) and (3, 13).
What is its equation?

3) A straight line passes through points (0, 7) and (2, -1).
What is its equation?

4) A straight line is parallel to $y = 3x - 2$ and goes through (1, 8).
What is its equation?

5) A straight line is parallel to $y = 2x + 5$ and goes through (5, 6).
What is its equation?

6)

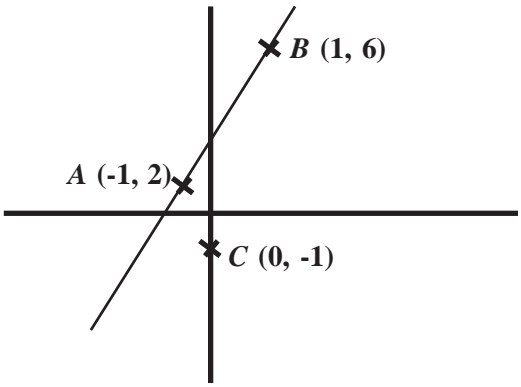

A is the point (-1, 2).
B is the point (1, 6).
C is the point (0, -1).
Find the equation of the line which passes through *C* and is parallel to *AB*.

Roots and Turning Points of Quadratics

1)

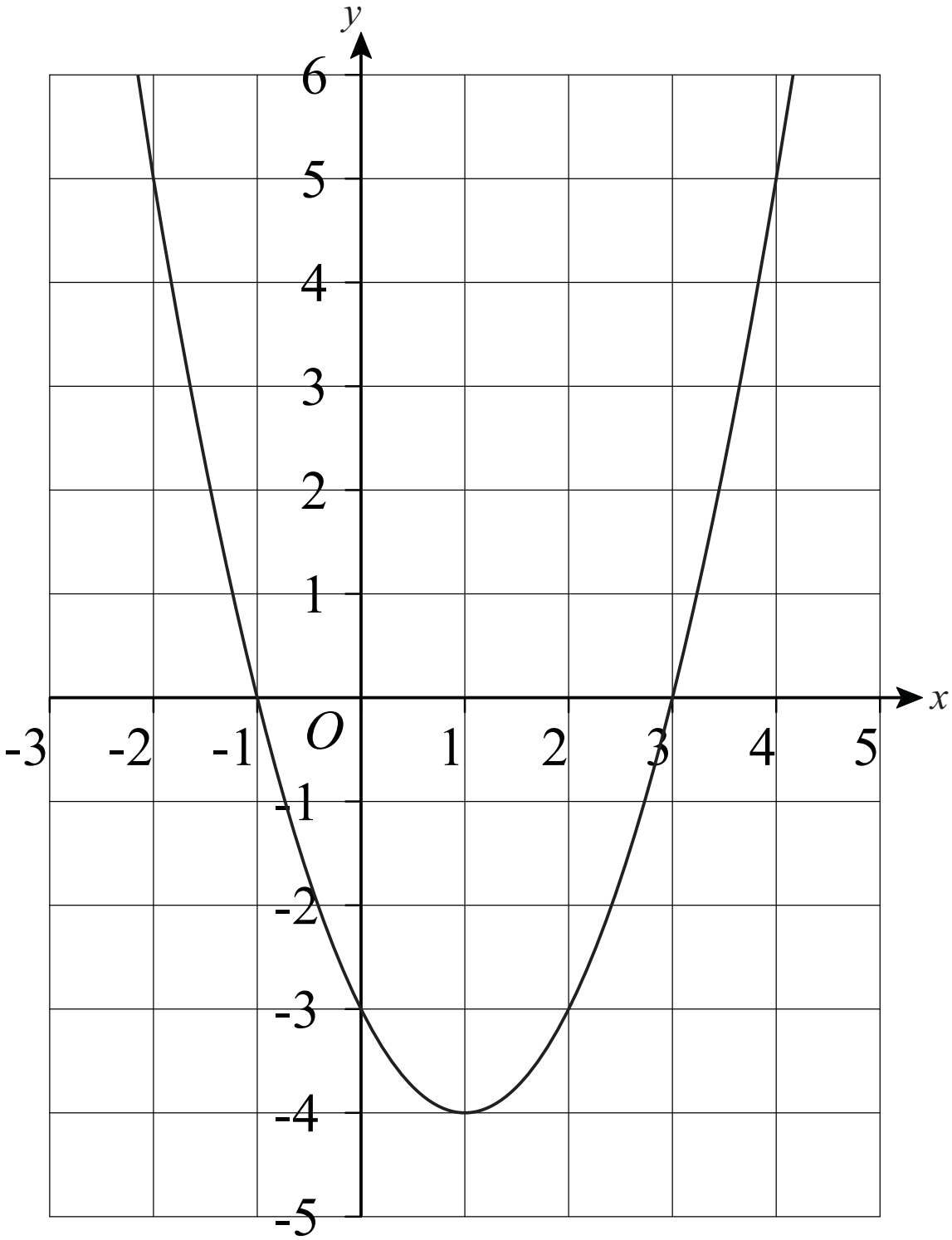

The graph of $y = x^2 - 2x - 3$ is shown.

Write down the coordinates of:

a) The turning point of the curve.

b) The roots of the equation $x^2 - 2x - 3 = 0$

c) The intersection of the curve with the y-axis.

Simultaneous Equations Algebraically

1) Solve

$$4x + 3y = 6$$
$$5x - 3y = 21$$

2) Solve

$$4x + 3y = 19$$
$$3x - 5y = 7$$

3) Solve

$$3x + 5y = 13$$
$$2x + 3y = 8$$

4) Solve

$$x + 4y = 5$$
$$4x - 2y = 11$$

5) Solve

$$2a + b = 3$$
$$4a - 5b = 20$$

6) Solve

$$5x + 3y = 4$$
$$3x + 4y = 9$$

7) Solve

$$6x - 2y = 13$$
$$2x + 3y = -3$$

8) Solve

$$3a - 2b = 14$$
$$4a + 3b = 13$$

9) Solve

$$5x + 4y = 5$$
$$2x + 7y = 29$$

10) Solve

$$6x - 4y = 39$$
$$2x + y = 6$$

Simultaneous Equations Graphically

1)

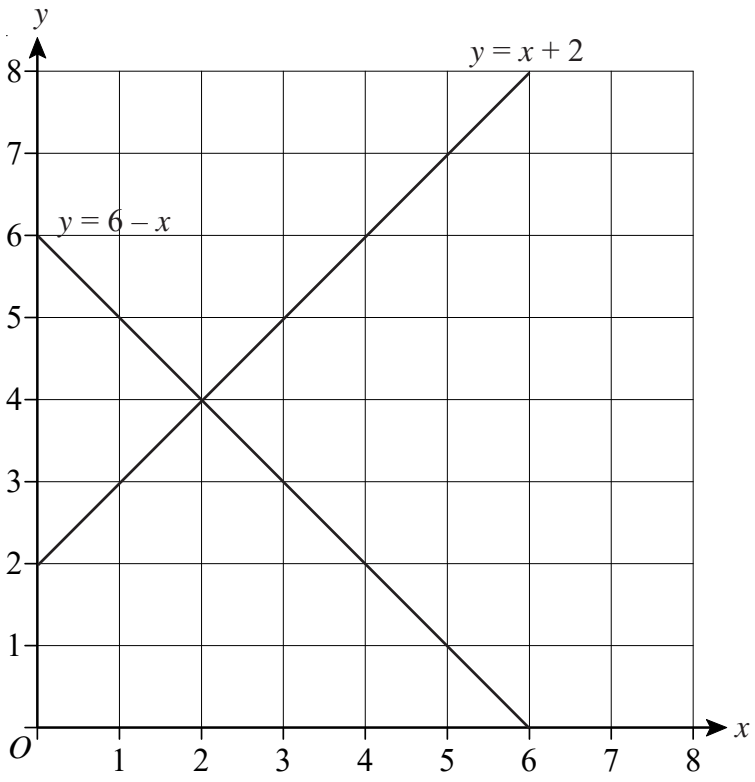

On the axes below, the graphs of $y = x + 2$ and $y = 6 - x$ have been drawn.

Use the graphs to solve the simultaneous equations $y = x + 2$ and $y = 6 - x$

2)

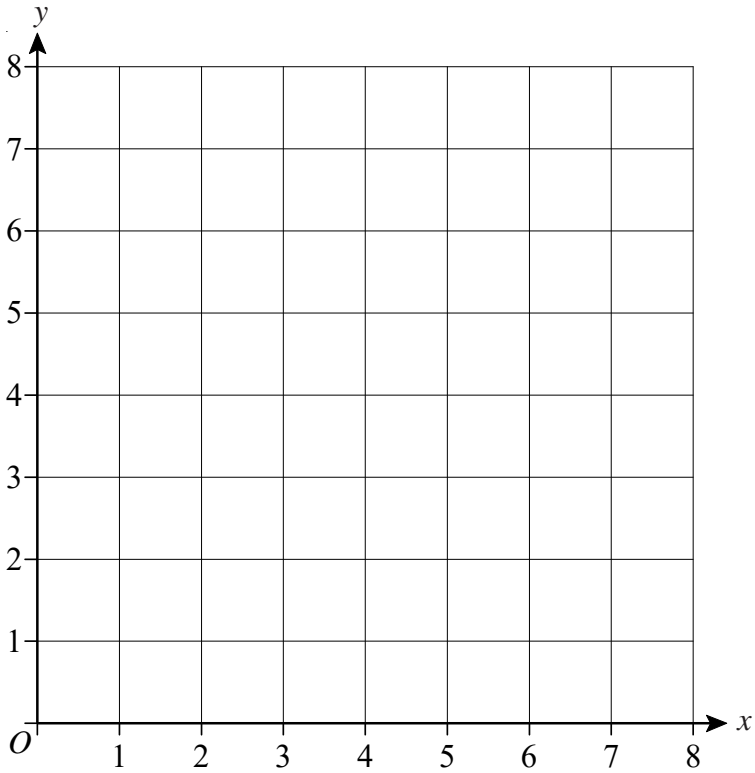

On the axes below draw the graphs of $y = 2x + 1$ and $y = 7 - x$

Use your graphs to solve the simultaneous equations $y = 2x + 1$ and $y = 7 - x$

Inequalities on a Graph

1) For each question below, find the inequality that is represented by the shaded region.

a)

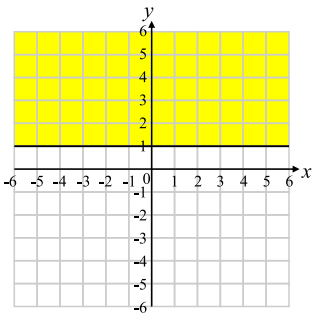

b)

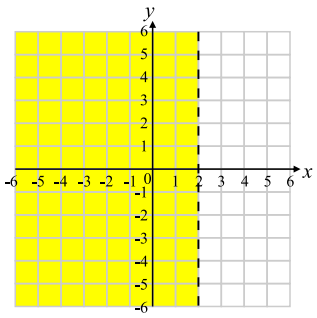

c)

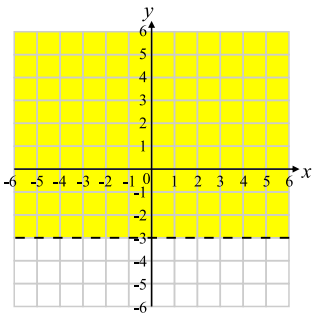

d)

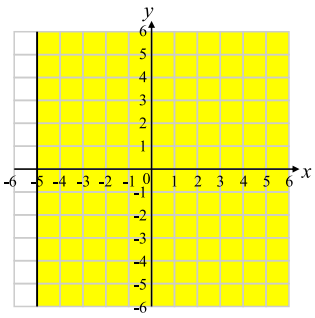

e)

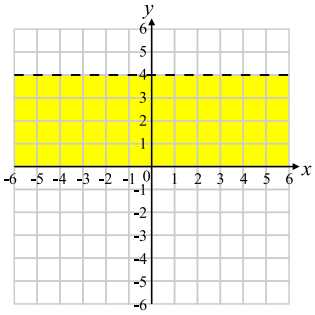

f)

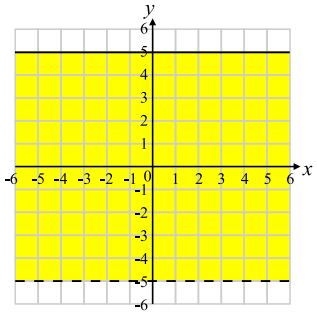

g)

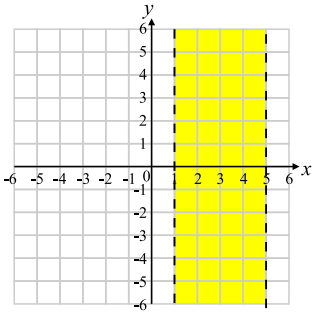

h)

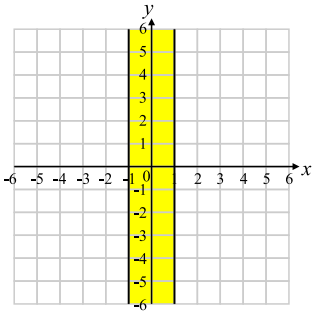

2) For each question below, shade the region represented by the inequality given.

a)

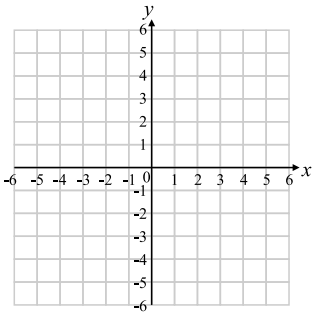

$x \geq 3$

b)

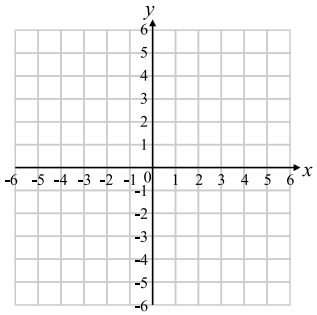

$y < 1$

c)

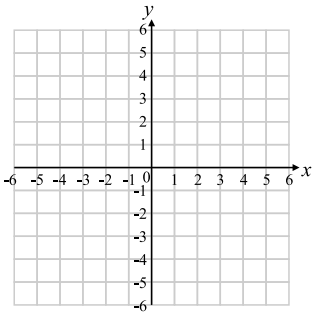

$x < -4$

d)

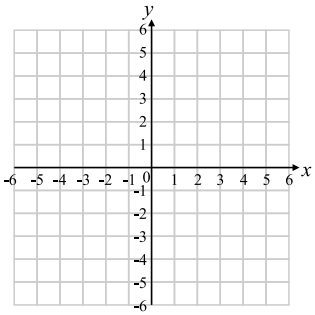

$y \geq 2$

e)

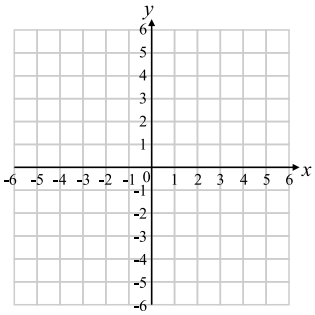

$-1 \leq x \leq 4$

f)

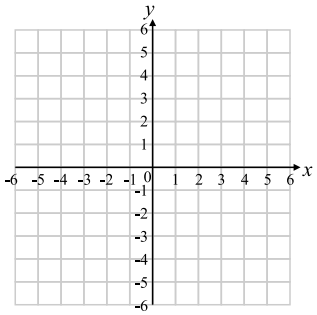

$-3 < y < 4$

g)

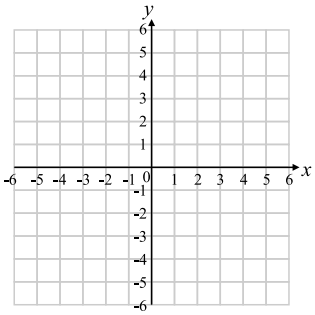

$-2 \leq y < 2$

h)

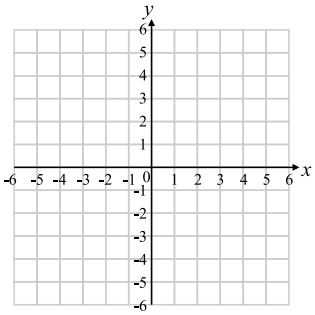

$-5 < x \leq -1$

Compound Units

1) An ice hockey puck has a volume of 113 cm^3.
It is made out of rubber with a density of 1.5 grams per cm^3.
Work out the mass of the ice hockey puck.

2) An apple has a mass of 160 g and a volume of 100 cm^3.
Find its density in g/cm^3.

3) A steel ball has a volume of 1500 cm^3.
The density of the ball is 95 g/cm^3.
Find the mass of the ball **in kg**.

4) The mass of a bar of chocolate is 1800 g.
The density of the chocolate is 9 g/cm^3.
What is the volume of the bar of chocolate?

5)

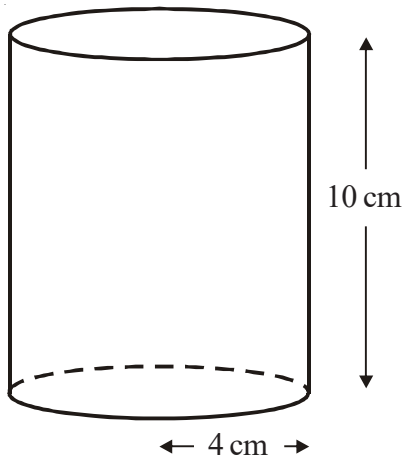

A solid cylinder has a radius of 4 cm and a height of 10 cm.

a) Work out the volume of the cylinder.
Give your answer correct to 3 significant figures.

The cylinder is made of wood.
The density of the wood is 0.7 grams per cm^3

b) Work out the mass of the cylinder.
Give your answer correct to 3 significant figures.

Compound Units

$$\text{Pressure} = \frac{\text{Force}}{\text{Area}}$$

1) Work out the **pressure** when the force is 150 newtons and the area is 30cm^2.
Circle your answer.

A. 120N/cm^2 B. 180N/cm^2 C. 50N/cm^2 D. 5N/cm^2

2) Work out the **force** when the pressure is 30N/m^2 and the area is 5m^2.
Circle your answer.

A. 150N B. 35N C. 25N D. 6N

3) A solid block exerts a force of 220 newtons on a surface area of 100cm^2.

Work out the pressure, giving the units of your answer.

4) A box exerts a force of 100 newtons on a table.
The pressure on the table as a result of the force applied by the box is 5N/cm^2.

Work out the surface area of the box that is in contact with the table.

5) A tank exerts a force of 600 newtons on the ground.
The base of the tank in contact with the ground is a 2.5m by 1.2m rectangle.

Work out the pressure applied to the ground by the tank.

6)

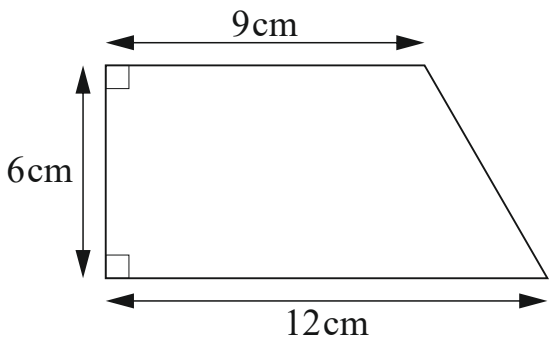

A force is applied to the surface of this trapezium.
The resulting pressure on the trapezium is 5N/cm^2.

Work out the force applied in newtons.

Similar Shapes

1)

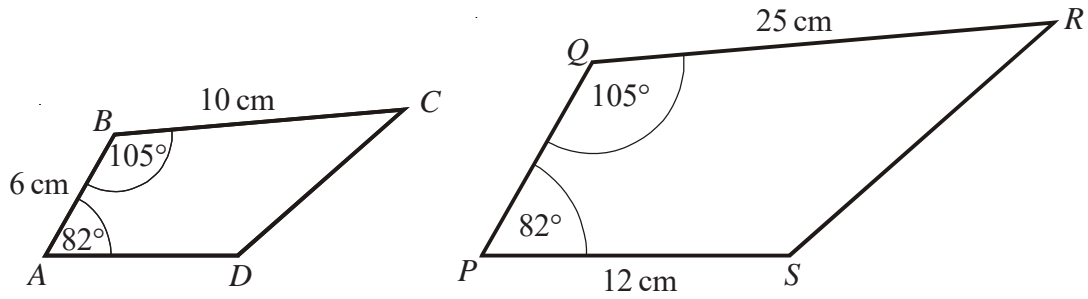

ABCD and *PQRS* are mathematically similar.

a) Find the length of *PQ*.

b) Find the length of *AD*.

2)

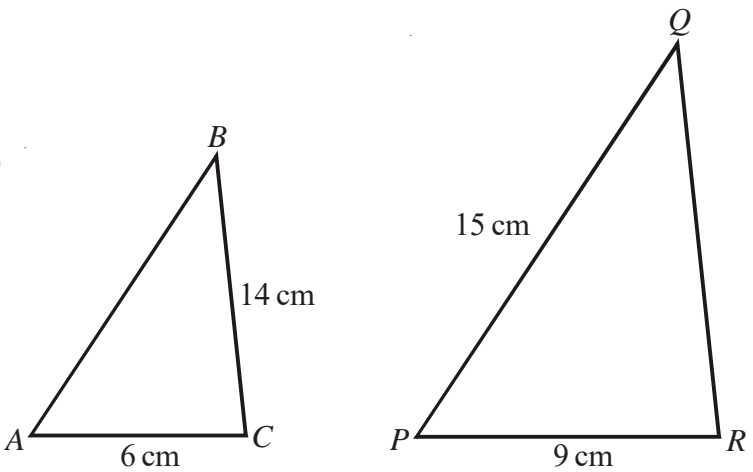

Triangles *ABC* and *PQR* are mathematically similar.

Angle *A* = angle *P*.

Angle *B* = angle *Q*.

Angle *C* = angle *R*.

AC = 6 cm.

BC = 14 cm.

PR = 9 cm.

PQ = 15 cm

a) Work out the length of *QR*.

b) Work out the length of *AB*.

Similar Shapes

1)

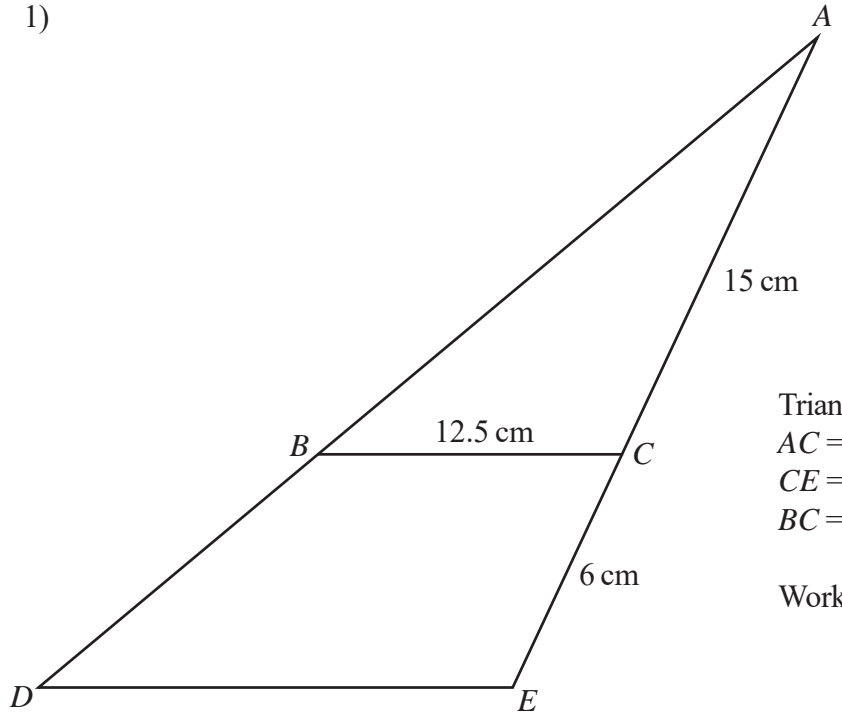

Triangle *ABC* is similar to triangle *ADE*.
AC = 15 cm.
CE = 6 cm.
BC = 12.5 cm.

Work out the length of *DE*.

2)

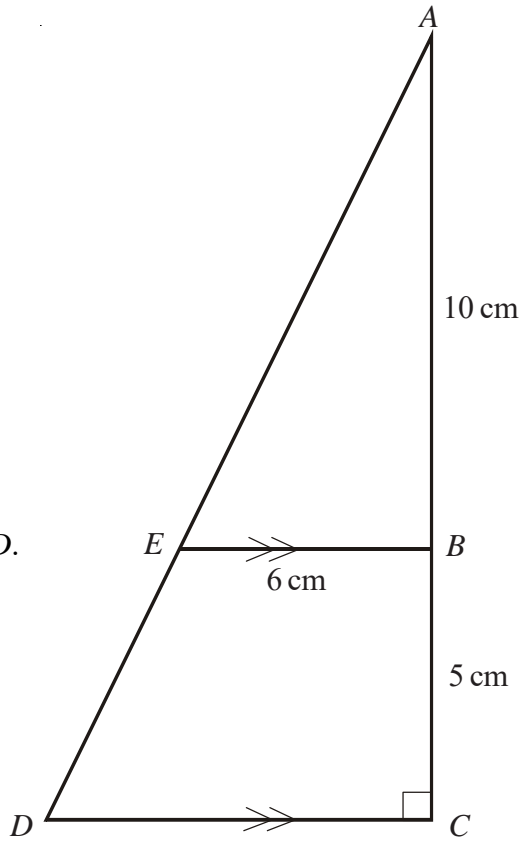

ABC and *AED* are straight lines.

EB is parallel to *DC*.

Angle *ACD* = 90°

AB = 10 cm
BC = 5 cm
EB = 6 cm

a) Work out the length of *DC*.

b) Work out the area of the trapezium *EBCD*.

Similar Shapes

1)

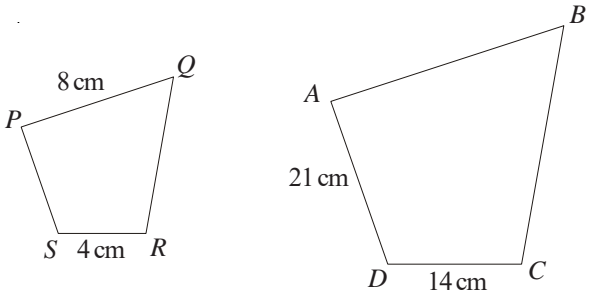

The diagram shows two quadrilaterals that are mathematically **similar**.

a) Calculate the length of *AB*

b) Calculate the length of *PS*

2)

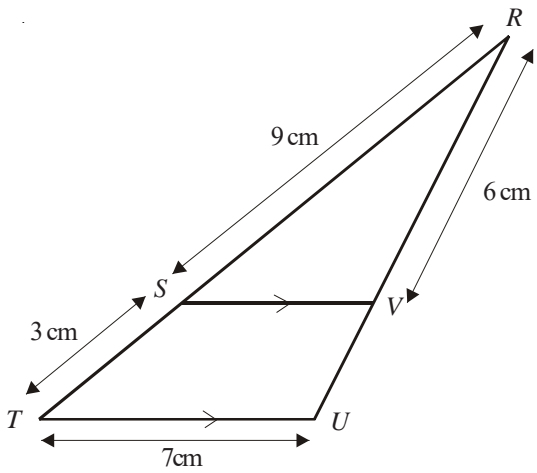

SV is parallel to *TU*.
RST and *RVU* are straight lines.
RS = 9 cm, *ST* = 3 cm, *TU* = 7 cm, *RV* = 6 cm

Calculate the length of *VU*.

3)

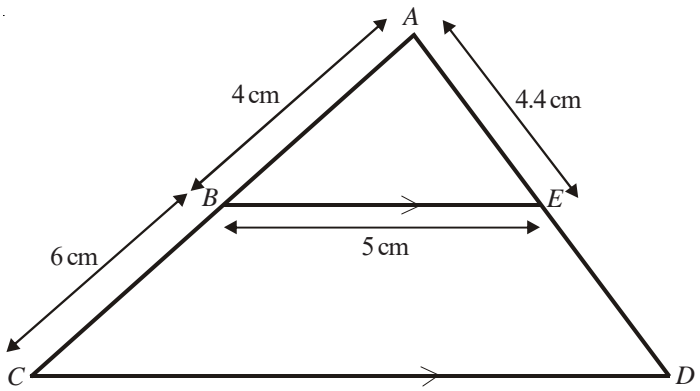

BE is parallel to *CD*.
ABC and *AED* are straight lines.
AB = 4 cm, *BC* = 6 cm, *BE* = 5 cm, *AE* = 4.4 cm

a) Calculate the length of *CD*.

b) Calculate the length of *ED*.

Trigonometry

1)

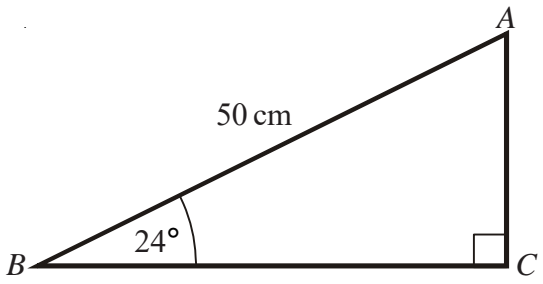

ABC is a right-angled triangle.
AB = 50 cm.
Angle *ABC* = 24°

Work out the length of *BC*.
Give your answer correct to 1 decimal place.

2)

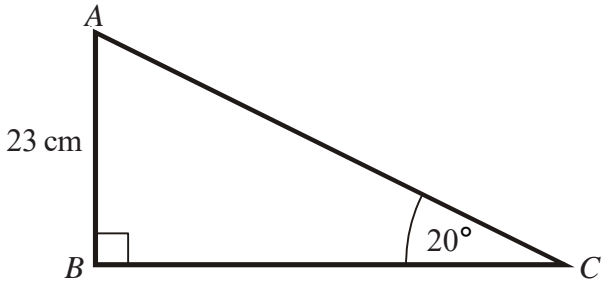

ABC is a right-angled triangle.
AB = 23 cm.
Angle *BCA* = 20°

Work out the length of *AC*.
Give your answer correct to 1 decimal place.

3)

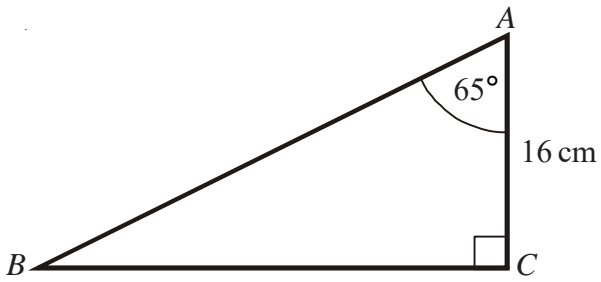

ABC is a right-angled triangle.
AC = 16 cm.
Angle *CAB* = 65°

Work out the length of *BC*.
Give your answer correct to 1 decimal place.

4)

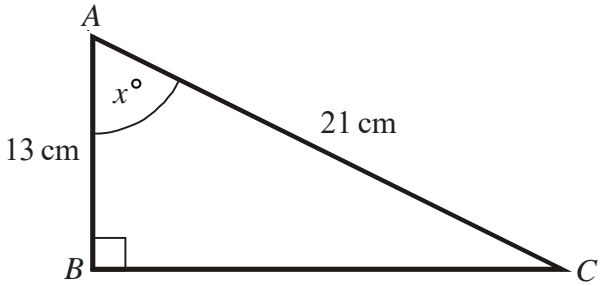

ABC is a right-angled triangle.
AB = 13 cm.
AC = 21 cm.

Work out the size of angle *x*.
Give your answer correct to 1 decimal place.

5)

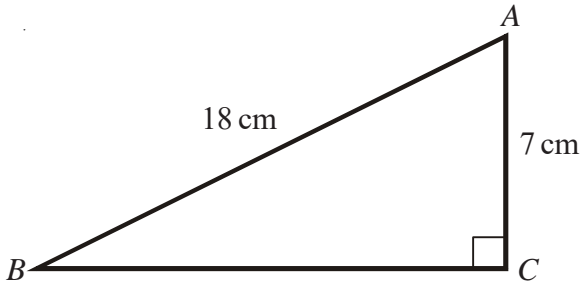

ABC is a right-angled triangle.
AB = 18 cm.
AC = 7 cm.

Work out the size of angle *ABC*.
Give your answer correct to 1 decimal place.

Trigonometry

1)

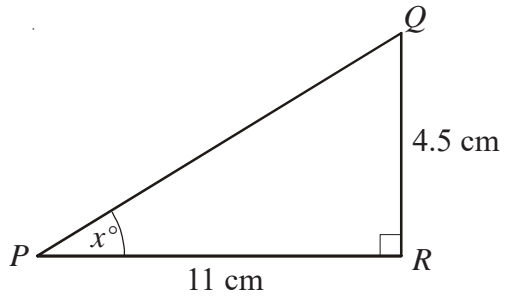

PQR is a right-angled triangle.
$PR = 11$ cm.
$QR = 4.5$ cm
Angle $PRQ = 90^\circ$

Work out the value of x.
Give your answer correct to 1 decimal place.

2)

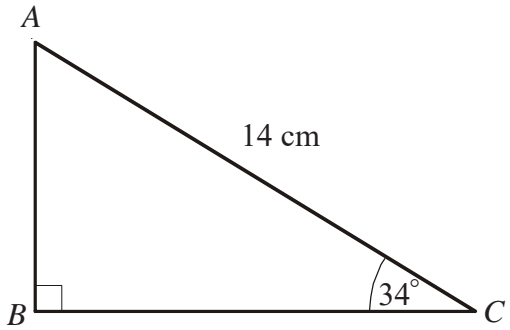

$AC = 14$ cm.
Angle $ABC = 90^\circ$
Angle $ACB = 34^\circ$

Calculate the length of BC.
Give your answer correct to
3 significant figures.

3)

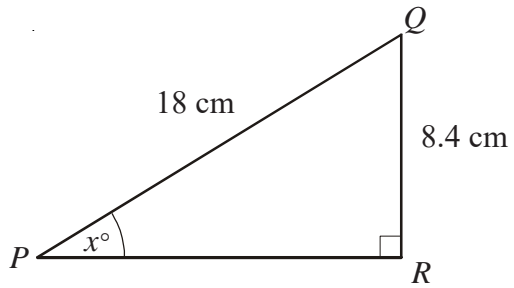

PQR is a right-angled triangle.
$PQ = 18$ cm.
$QR = 8.4$ cm
Angle $PRQ = 90^\circ$

Work out the value of x.
Give your answer correct to 1 decimal place.

4)

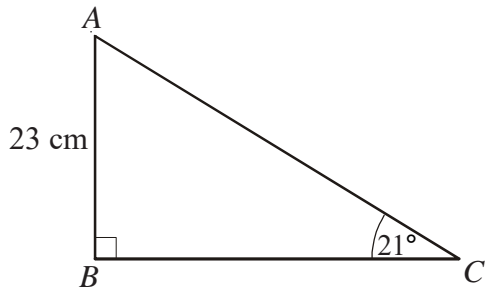

$AB = 23$ cm.
Angle $ABC = 90^\circ$
Angle $ACB = 21^\circ$

Calculate the length of AC.
Give your answer correct to
3 significant figures.

5)

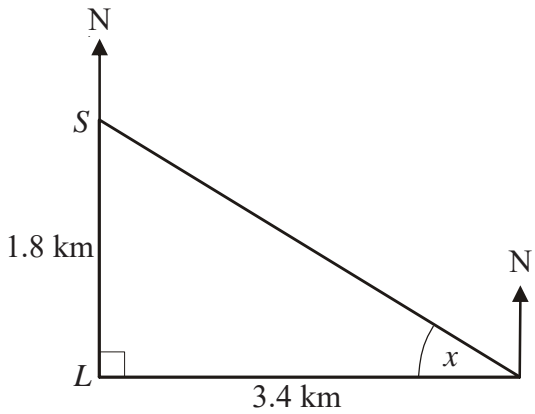

A lighthouse, L, is 3.4 km due West of a port, P.
A ship, S, is 1.8 km due North of the lighthouse, L.

Calculate the size of the angle marked x.
Give your answer correct to 3 significant figures.

Trigonometry

1)

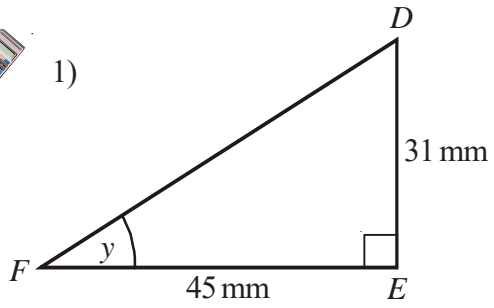

DEF is a right-angled triangle.
DE = 31 mm
FE = 45 mm

Calculate the size of angle *y*.
Give your answer correct to one decimal place.

2)

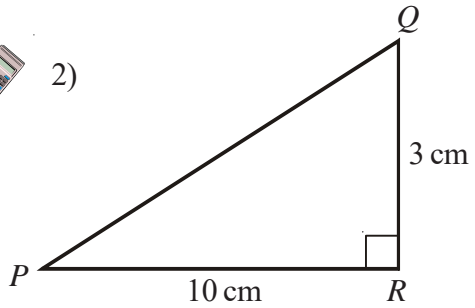

PQR is a right-angled triangle.
QR = 3 cm
PR = 10 cm

Work out the size of angle *RPQ*.
Give your answer correct to three significant figures.

3) a)

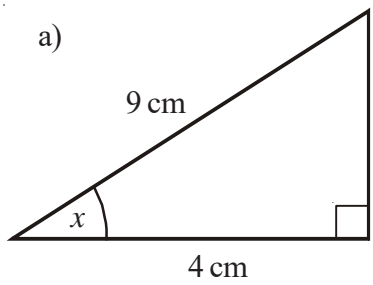

Calculate the size of the angle marked *x*.
Give your answer correct to one decimal place.

b)

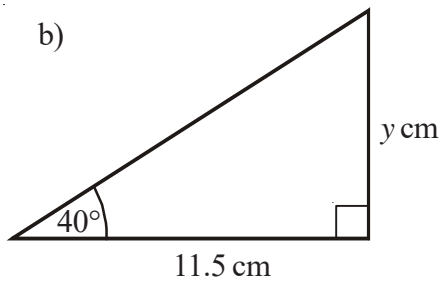

Calculate the value of *y*.
Give your answer correct to one decimal place.

Trigonometry

1)

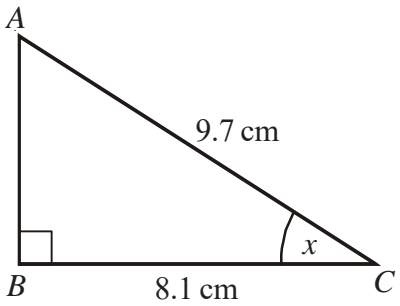

ABC is a right-angled triangle.
AC = 9.7 cm
BC = 8.1 cm

Calculate the size of the angle marked *x*.
Give your answer correct to three significant figures.

2)

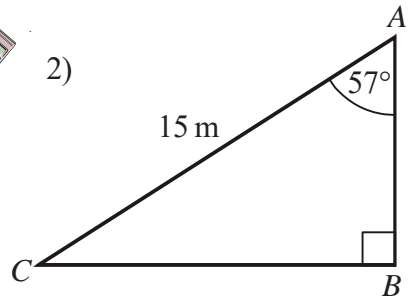

ABC is a right-angled triangle.
AC = 15 m
Angle *CAB* = 57°

Calculate the length of *AB*.
Give your answer correct to three significant figures.

3)

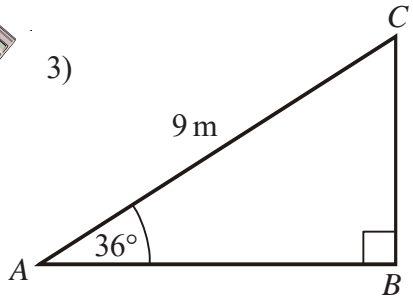

ABC is a right-angled triangle.
AC = 9 m
Angle *CAB* = 36°

Calculate the length of *AB*.
Give your answer correct to three significant figures.

Trigonometry

1)

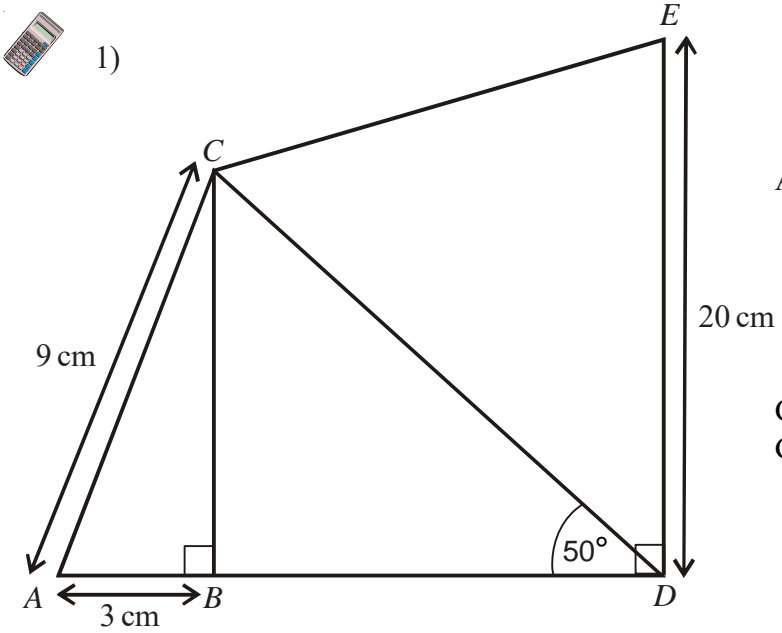

$AC = 9$ cm
$AB = 3$ cm
$DE = 20$ cm
Angle ABC = angle CBD = angle $BDE = 90°$

Calculate the length of CD.
Give your answer to 3 significant figures.

2)

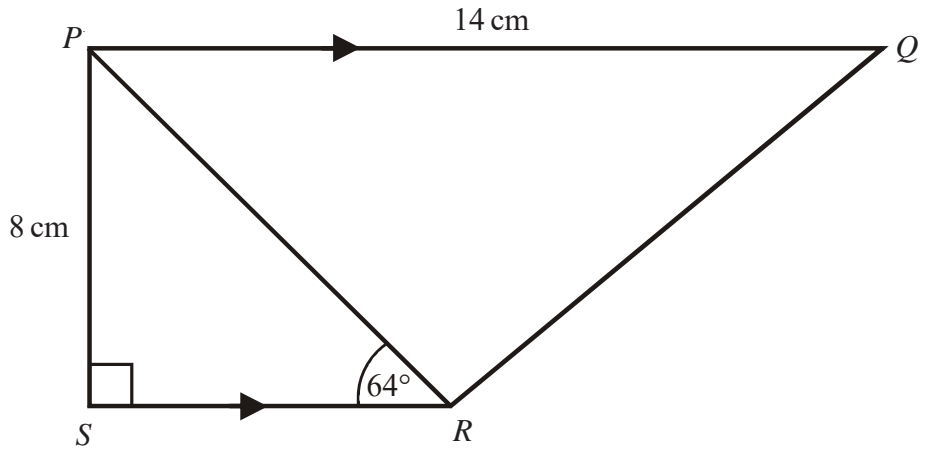

$PQRS$ is a trapezium.
PQ is parallel to SR.
Angle $PSR = 90°$
Angle $PRS = 64°$
$PQ = 14$ cm.
$PS = 8$ cm.

Work out the length of PR.
Give your answer correct to 3 significant figures.

Sectors of a Circle

1)

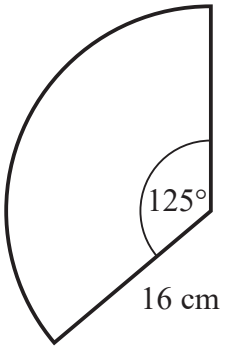

This sector of a circle has radius 16 cm.

a) Find the area of the sector.

b) Find the perimeter of the sector.

2)

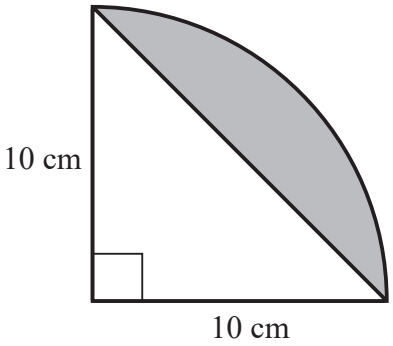

A quadrant of a circle is shown.

Work out the area of the shaded section.

3)

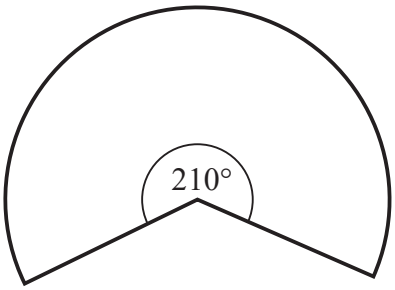

The diagram shows a sector of a circle.

The arc length is 47.6 cm.

Work out the radius.

Spheres

Volume of a sphere = $\frac{4}{3}\pi r^3$

Surface area of a sphere = $4\pi r^2$

1)

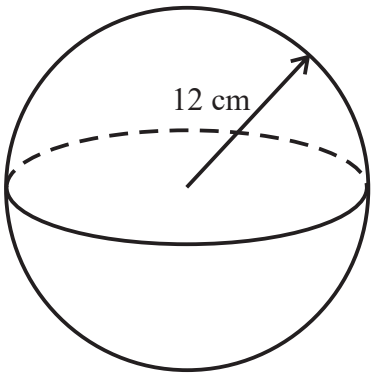

a) Work out the volume of the sphere.

b) Work out the surface area of the sphere.

2)

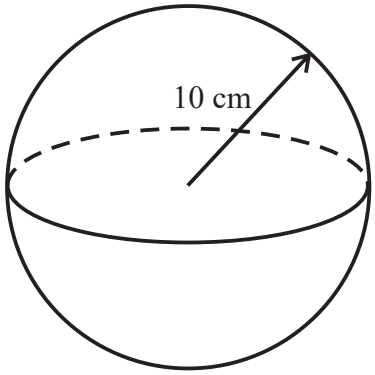

a) Work out the volume of the sphere, leaving your answer in terms of π.

b) Work out the surface area of the sphere, leaving your answer in terms of π.

3)

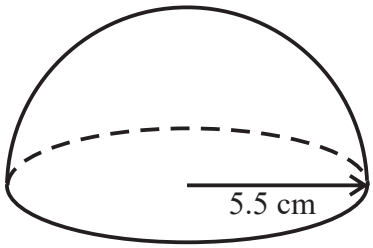

a) Work out the volume of the solid hemisphere.

b) Work out the surface area of the solid hemisphere.

Pyramids

Volume of a pyramid = $\frac{1}{3}$ × base area × height

1)

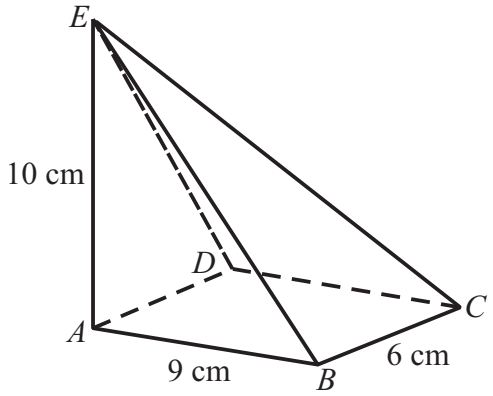

The pyramid has a rectangular base and E is vertically above A.

Find the volume of the pyramid.

2)

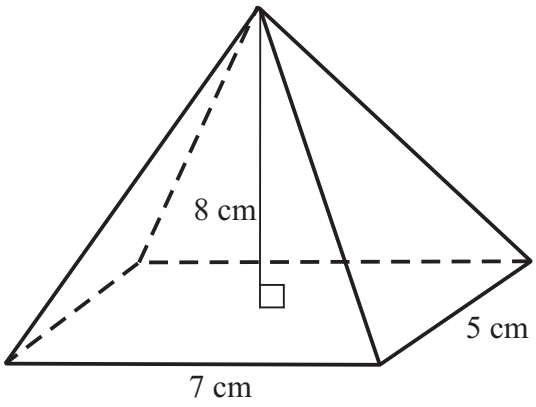

Find the volume of this pyramid.

3)

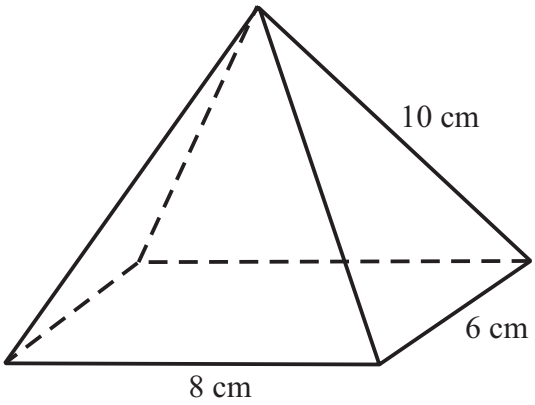

Find the volume of this pyramid.

Cones

Volume of a cone = $\frac{1}{3}\pi r^2 h$

Curved surface area = $\pi r l$

1)

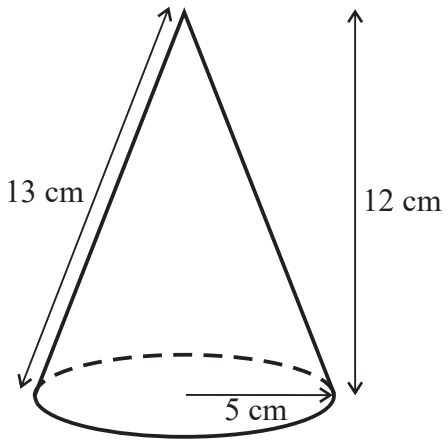

a) Work out the volume of the cone.

b) Work out the curved surface area of the cone.

c) The total surface area of the cone.

2)

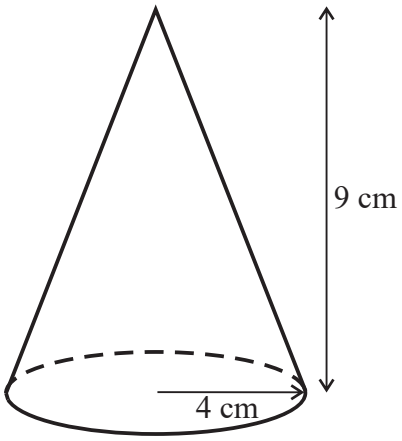

Work out the volume of the cone, leaving your answer in terms of π.

Spheres and Cones

1)

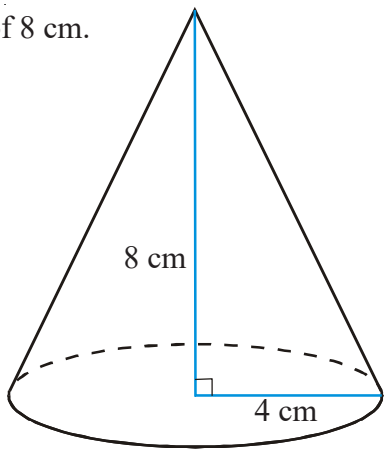

A cone has a base radius of 4 cm and a vertical height of 8 cm.

a) Calculate the volume of the cone.
Take π to be 3.142.
Give your answer correct to 3 significant figures.

b) Use Pythagoras' Theorem to find the slant height of the cone.
Give your answer correct to 1 decimal place.

c) Find the curved surface area of the cone.
Take π to be 3.142.
Give your answer correct to 3 significant figures.

2)

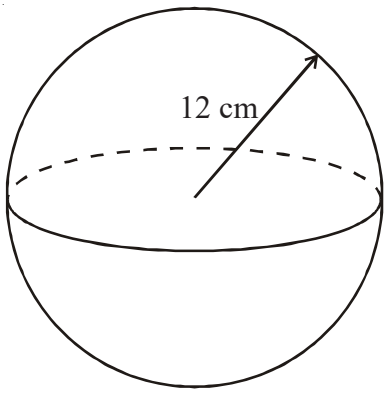

A sphere has a radius of 12cm.

a) Calculate the volume of the sphere.
Take π to be 3.142.
Give your answer correct to 3 significant figures.

b) Find the curved surface area of the sphere.
Take π to be 3.142.
Give your answer correct to 3 significant figures.

3)

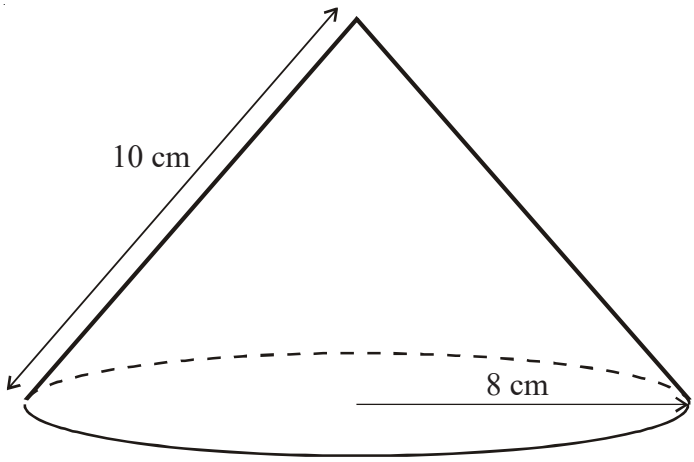

A cone has a base radius of 8 cm and a slant height of 10 cm.

Calculate the volume of the cone.
Leave your answer in terms of π.

Spheres and Cones

1)

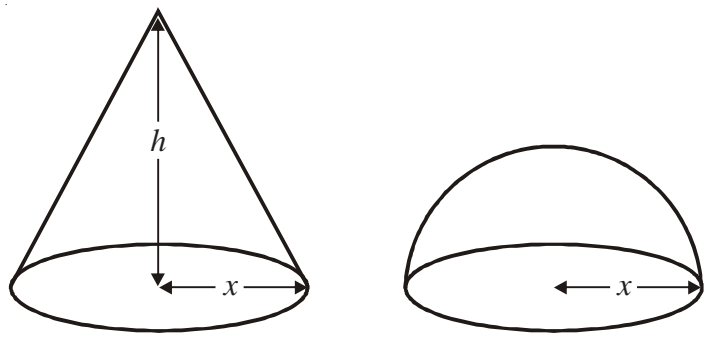

The diagram shows a solid cone and a solid hemisphere.

The cone has a base of radius x cm and a height of h cm.
The hemisphere has a base of radius x cm.
The surface area of the cone is equal to the surface area of the hemisphere.

Find an expression for h in terms of x.

2)

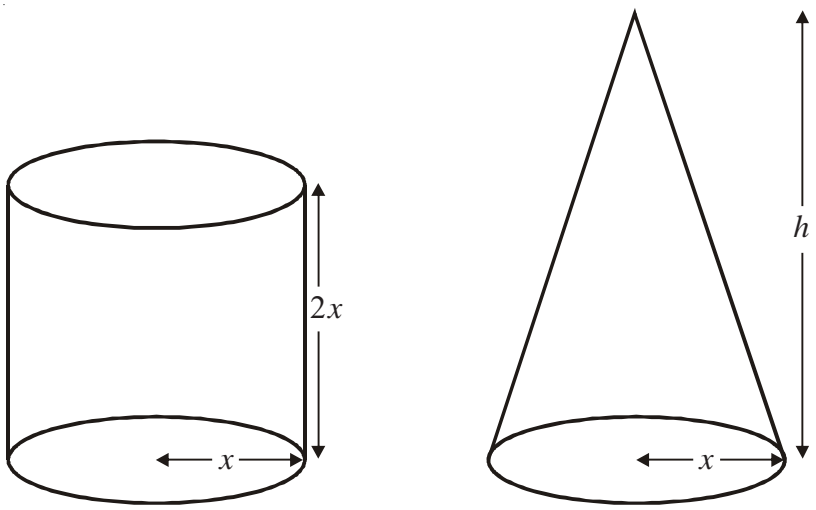

A cylinder has base radius x cm and height $2x$ cm.

A cone has base radius x cm and height h cm.

The volume of the cylinder and the volume of the cone are equal.

Find h in terms of x.
Give your answer in its simplest form.

Circle Theorems - Introduction

None of the diagrams have been drawn accurately.

1)

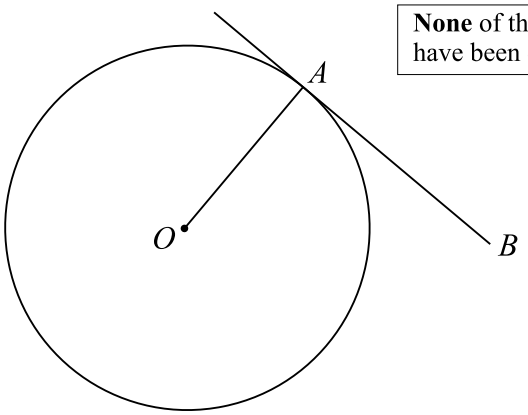

O is the centre of the circle.
AB is a tangent to the circle.

a) Write down the size of angle *OAB*.

b) Give a geometrical reason for your answer.

2)

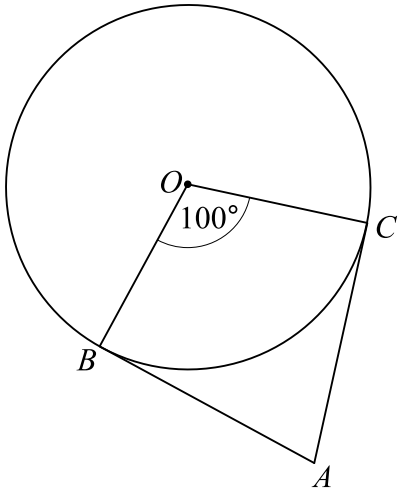

O is the centre of the circle.
AB and *AC* are tangents to the circle.
Angle *BOC* = 100°

a) Work out angle *BAC*.

b) Give geometrical reasons for your answer.

3)

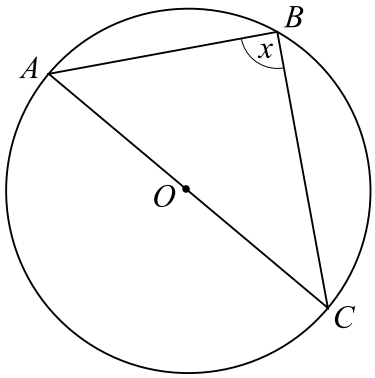

O is the centre of the circle.
AC is a diameter of the circle.

a) Write down the value of angle *x*.

b) Give a geometrical reason for your answer.

4)

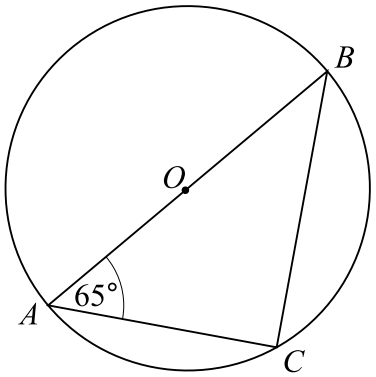

The diagram shows a circle, centre *O*, with diameter *AB*.

a) Give a geometrical reason why angle *ACB* is 90°.

b) Calculate the value of angle *ABC*.

Circle Theorems - Introduction

None of the diagrams have been drawn accurately.

1)

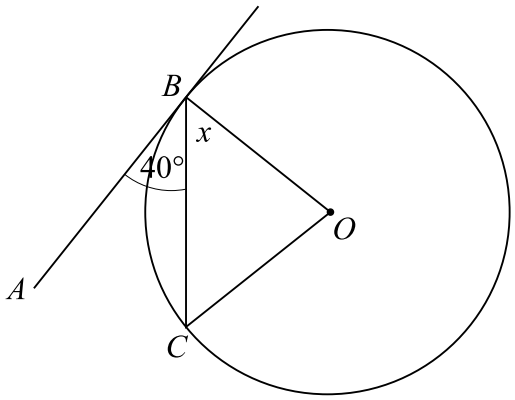

O is the centre of the circle.
AB is a tangent to the circle.
Angle $ABC = 40°$

Work out the size of angle x.

2)

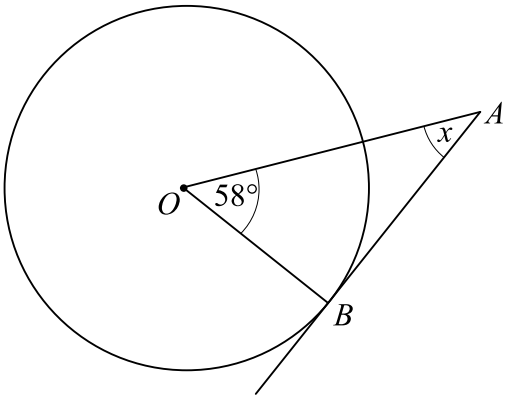

O is the centre of the circle.
AB is a tangent to the circle.
Angle $BOA = 58°$

Work out the size of angle x.

3)

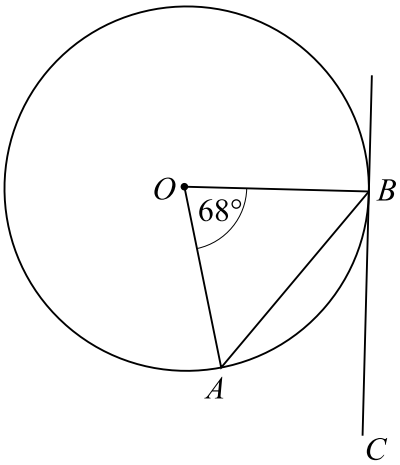

O is the centre of the circle.
CB is a tangent to the circle.
Angle $AOB = 68°$

Work out the size of angle ABC.

Give a reason for each step of your working.

4)

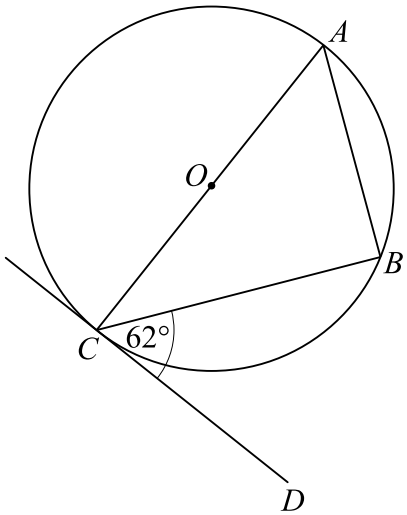

The diagram shows a circle, centre O, with diameter AC.
CD is a tangent to the circle.
Angle $BCD = 62°$

Work out the size of angle BAC.

Give a geometrical reason for each step of your working.

Simple Tree Diagrams

1) Jim and Sue each take a driving test.
The probability that Jim will pass the driving test is 0.7
The probability that Sue will pass the driving test is 0.6

a)

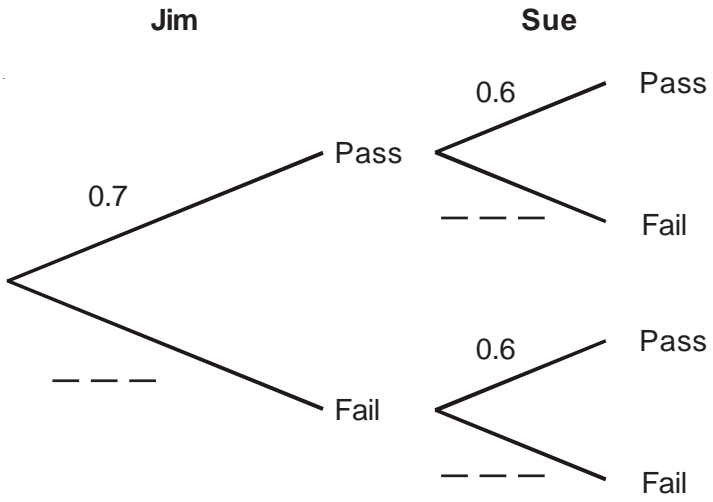

Complete the probability tree diagram.

b) Work out the probability that both Jim and Sue will pass the driving test.

c) Work out the probability that only one of them will pass the driving test.

2) Terri has 7 pens in a box.
2 of the pens are blue.
5 of the pens are red.

Terri takes at random a pen from the box and writes down its colour.
Terri puts the pen back in the box.

Then Terri takes at random a second pen from the box and writes down its colour.

a)

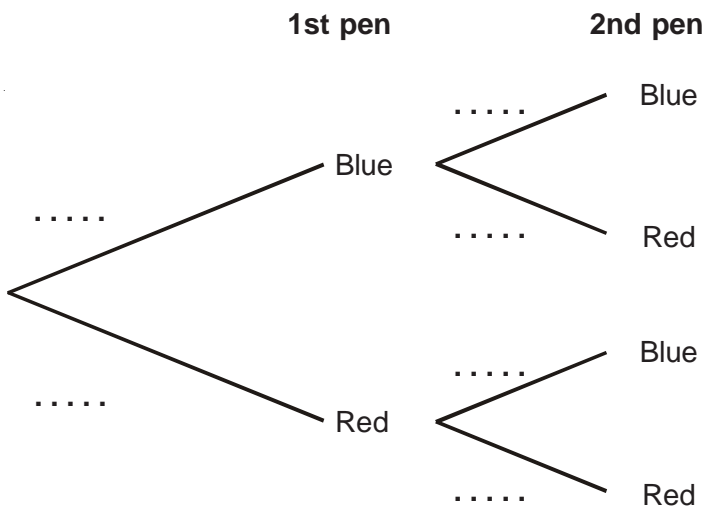

Complete the probability tree diagram.

b) Work out the probability that Terri takes exactly one pen of each colour from the box.

Simple Tree Diagrams

1) Tim puts 3 red counters and 4 blue counters in a bag.
He takes at random a counter from the bag.
He writes down the colour of the counter.
He puts the counter in the bag again.
He then takes at random a second counter from the bag.

a)

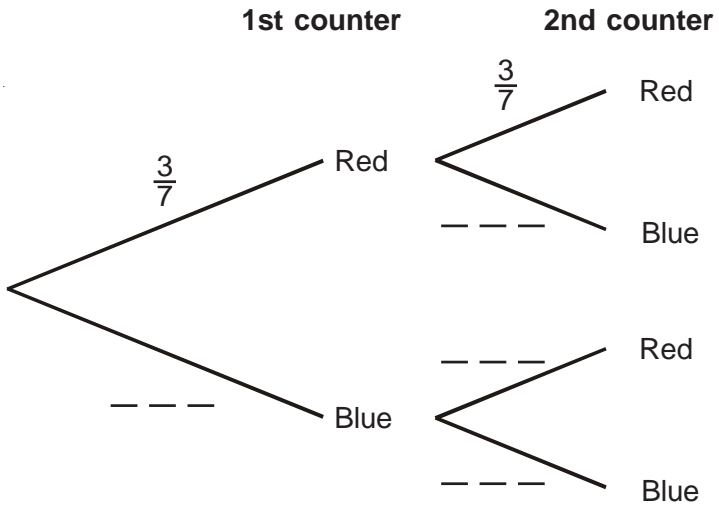

Complete the probability tree diagram.

b) Work out the probability that Tim takes two red counters.

2) In a game of chess, a player can either win, lose or draw.
The probability that Jane wins any game of chess is 0.2
The probability that Jane draws any game of chess is 0.3
Jane plays 2 games of chess.

a)

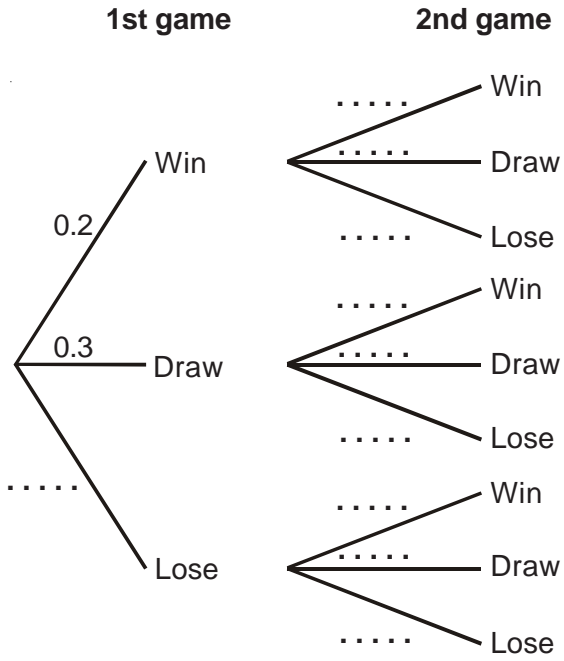

Complete the probability tree diagram.

b) Work out the probability that Jane will win both games.

Simple Tree Diagrams

1)

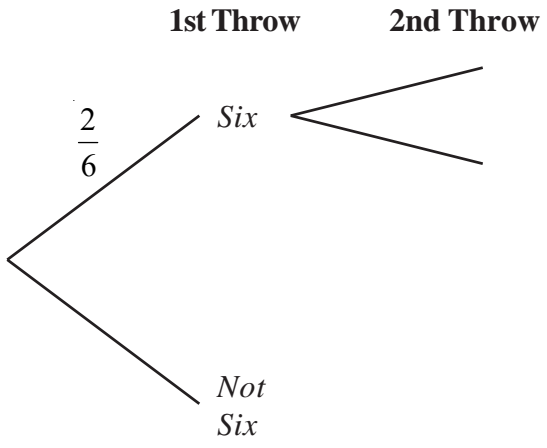

Lucy throws a biased dice twice.
Complete the probability tree diagram to show the outcomes.
Label clearly the branches of the tree diagram.

2) A bag contains 10 coloured balls.
7 of the balls are blue and 3 of the balls are green.
Nathan is going to take a ball, replace it, and then take a second ball.

a)

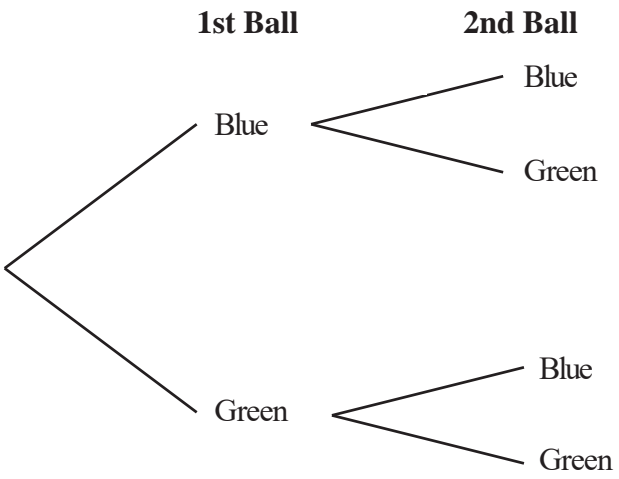

Complete the tree diagram.

b) Work out the probability that Nathan will take two blue balls.

c) Work out the probability that Nathan will take one of each coloured balls.

d) Work out the probability that Nathan will take two balls of the same colour.

Venn Diagrams - Notation

1) Shade the region represented by each set notation.

a)

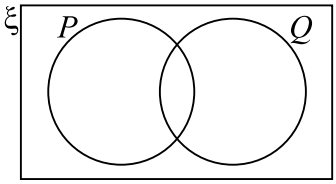

$P \cup Q$

b)

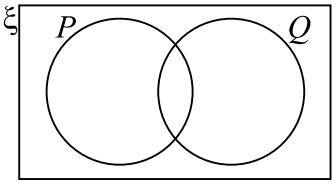

Q'

c)

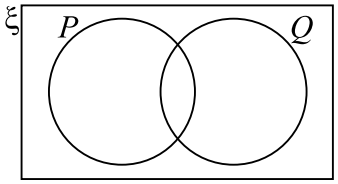

$P \cap Q$

2)

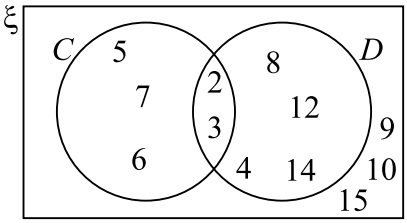

Here is a Venn diagram.

a) List the elements of $C \cap D$.

b) List the elements of $(C \cup D)'$.

3) For each diagram below, circle the option that represents the shaded region.

a)

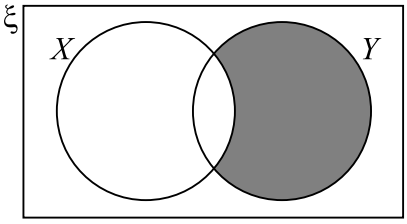

A	B	C	D
X'	$X \cup Y'$	$X' \cap Y$	$X' \cap Y'$

b)

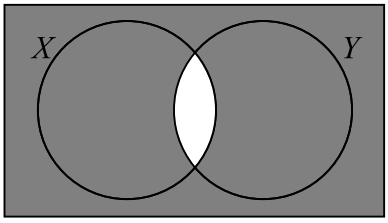

A	B	C	D
$X \cap Y$	$(X \cap Y)'$	$X' \cap Y'$	$(X \cup Y)'$

4) ξ = {odd numbers between 0 and 22}
A = {5, 15}
B = {3, 5, 7, 11, 13, 17, 19}

a)

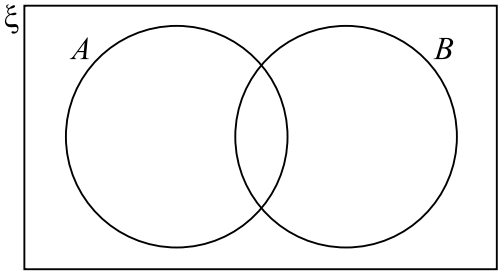

Complete the Venn diagram to represent this information.

b) List the elements that belong to B'.

Inverse Proportion - Introduction

1) 1 person can cut a large area of grass in 5 hours.

a) At the same rate, how long would it take 2 people to cut the grass?

b) At the same rate, how long would it take 5 people to cut the grass?

2) 2 people can assemble a shed in 1 hour.

a) Work out how long it would take 4 people (working at the same rate).

b) Work out how long it would take just 1 person (working at the same rate).

3) A local lottery draw is won by 5 people and they each receive £125 300

Work out how much they would each have got if only 4 people had won.

4) It takes 5 people 12 hours to build a wall.

a) Work out how long it would take 3 people to build the wall (working at the same rate).

b) Work out how long it would take 6 people to build the wall (working at the same rate).

5) It takes 3 people 8 hours to complete a job.

a) At the same rate, how long would it take 4 people to complete the same job?

b) At the same rate, how long would it take 2 people to complete the same job?

6) 6 people can paint a bridge in 18 days.

a) At the same rate, how long would it take 9 people?

b) At the same rate, how long would it take 36 people?

7) It takes 24 minutes for a person riding at 30 km/h to get to work from home.

How long would it take that person if they travelled at 36 km/h instead?

Recurring Decimals to Fractions

Write each recurring decimal as an exact fraction,
in its lowest terms.

a) $0.\dot{5}$

b) $0.\dot{7}$

c) $0.\dot{4}$

d) $0.\dot{2}\dot{4}$

e) $0.\dot{7}\dot{5}$

f) $0.\dot{8}\dot{2}$

g) $0.\dot{6}1\dot{7}$

h) $0.\dot{2}1\dot{6}$

i) $0.\dot{7}1\dot{4}$

j) $0.\dot{3}2\dot{4}$

k) $0.\dot{7}2357\dot{7}$

l) $0.\dot{6}521\dot{4}$

Reverse Percentage Problems

1) In a sale, normal prices are reduced by 20%.
The sale price of a shirt is £26

Calculate the normal price of the shirt.

2) A car dealer offers a discount of 15% off the normal price of a car for cash.
Emma pays £6120 cash for a car.

Calculate the normal price of the car.

3) In a sale, normal prices are reduced by 13%.
The sale price of a DVD recorder is £108.75

Calculate the normal price of the DVD recorder.

4) A salesman gets a basic wage of £160 per week plus a commision of 30% of the sales he makes that week.
In one week his total wage was £640

Work out the value of the sales he made that week.

5) Jason opened an account at MathsWatch Bank.
MathsWatch Bank's interest rate was 4%.
After one year, the bank paid him interest.
The total amount in his account was then £1976

Work out the amount with which Jason opened his account.

6) Jonathan's weekly pay this year is £960.
This is 20% more than his weekly pay last year.

Tess says "This means Jonathan's weekly pay last year was £768".
Tess is wrong.

a) Explain why

b) Work out Jonathan's weekly pay last year.

7) The price of all rail season tickets to London increased by 4%.

a) The price of a rail season ticket from Oxford to London increased by £122.40
Work out the price before this increase.

b) After the increase, the price of a rail season ticket from Newport to London was £2932.80
Work out the price before this increase.

Factorising and Solving Quadratics

1) Factorise and solve the following equations:

a) $x^2 + 5x + 6 = 0$

b) $x^2 + 9x + 20 = 0$

c) $x^2 + x - 6 = 0$

d) $x^2 + 5x - 24 = 0$

e) $x^2 - 6x + 8 = 0$

f) $x^2 - 3x - 28 = 0$

g) $2x^2 + 7x + 3 = 0$

h) $6x^2 + 11x + 3 = 0$

i) $3x^2 + 13x - 10 = 0$

j) $3x^2 - 34x + 63 = 0$

2) Lucy said that -1 is the only solution of x that satisfies the equation
$x^2 + 2x + 1 = 0$

Was Lucy correct?
Show working to justify your answer

3) Ben said that -5 is the only solution of x that satisfies the equation
$x^2 + 10x + 25 = 0$

Was Ben correct?
Show working to justify your answer

The Difference of Two Squares

1) Factorise

a) $x^2 - 16$

b) $a^2 - b^2$

c) $y^2 - 9$

d) $x^2 - 1$

e) $x^2 - \frac{1}{4}$

f) $x^2 - \frac{1}{9}$

2) Factorise

a) $x^2 - 4y^2$

b) $9a^2 - b^2$

c) $9x^2 - 16y^2$

d) $\frac{1}{4}x^2 - y^2$

e) $4x^2 - 25y^2$

f) $x^2 - \frac{1}{9}y^2$

3) Simplify

a) $\frac{y^2 - 4}{y + 2} \times \frac{5}{y + 5}$

b) $\frac{3}{2x + 1} \times \frac{4x^2 - 1}{x - 2}$

c) $\frac{12x^2 + 8x}{9x^2 - 4}$

d) $\frac{25a^2 - 16b^2}{10ab - 8b^2}$

4) Solve

a) $4x^2 - 16 = 0$

b) $25x^2 = 1$

c) $49x^2 = 121$

d) $9x^2 - 9 = 7$

Product of Three Binomials

1) Expand and simplify:

a) $x(x + 2)(x + 3)$

b) $x(x + 4)(x + 7)$

c) $x(x + 1)(x + 9)$

2) Expand and simplify:

a) $x(x + 5)(x – 2)$

b) $x(x – 4)(x + 3)$

c) $x(x + 8)(x – 3)$

3) Expand and simplify:

a) $(x + 1)(x + 5)(x + 2)$

b) $(x – 3)(x – 2)(x – 1)$

c) $(x – 2)(x + 5)(x – 1)$

4) Expand and simplify:

a) $(x – 4)(x + 4)(x – 2)$

b) $(x – 3)(x – 1)(x + 3)$

c) $(x + 6)(x + 2)(x – 6)$

5) Expand and simplify:

a) $(2x – 1)(x + 3)(x + 1)$

b) $(x + 5)(2x – 3)(3x + 1)$

c) $(2x – 1)(3x – 2)(4x – 3)$

Midpoint of a Line on a Graph

1)

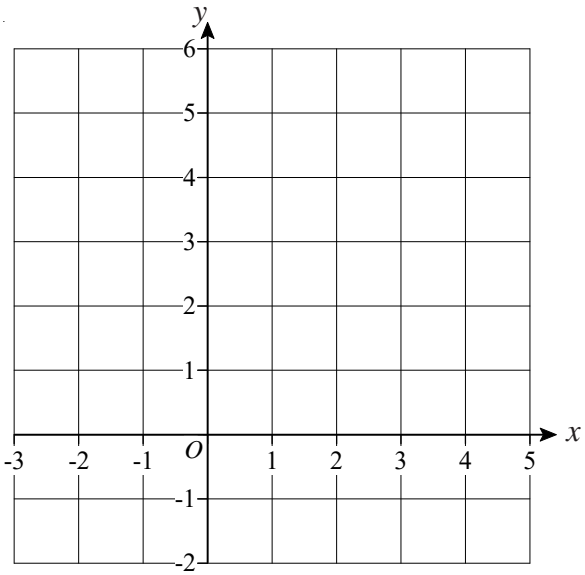

Find the midpoint of *A* and *B* where *A* has coordinates (-2, 5) and *B* has coordinates (4, -1).

2) Find the midpoint of *A* and *B* where *A* has coordinates (2, 0) and *B* has coordinates (8, 6).

3) Find the midpoint of *A* and *B* where *A* has coordinates (-4, -2) and *B* has coordinates (2, 4).

4) Find the midpoint of *A* and *B* where *A* has coordinates (-3, -2) and *B* has coordinates (7, 5).

5) Find the midpoint of *A* and *B* where *A* has coordinates (2, -5) and *B* has coordinates (7, 4).

6) Find the midpoint of *A* and *B* where *A* has coordinates (-7, -4) and *B* has coordinates (-2, -1).

7) The midpoint of *A* and *B* is at (1, 3).
The coordinates of *A* are (-2, 4).
Work out the coordinates of *B*.

8) The midpoint of *A* and *B* is at (3.5, 2.5).
The coordinates of *A* are (2, 5).
Work out the coordinates of *B*.

Equation of a Straight Line - Advanced

1) Find the gradient of the line joining points (1, 3) and (0, 1).

2) Find the gradient of the line joining points (1, 2) and (2, 6).

3) Find the gradient of the line joining points (2, 3) and (5, 12).

4) Find the gradient of the line joining points (6, –3) and (4, –1).

5) Find the equation of the line which passes through points (–2, 1) and (0, 4).

6) Find the equation of the line which passes through points (–6, –1) and (0, –3).

7) Find the equation of the line which passes through points (2, 1) and (6, 9).

8) Find the equation of the line which passes through points (7, –5) and (1, 13).

9) A line with gradient 4 passes through points $A(-3, -2)$ and $B(3, k)$.
Find the value of k.

10) A line with gradient –3 passes through points $P(-1, 3)$ and $Q(k, -6)$.
Find the value of k.

Cubic and Reciprocal Graphs

1)

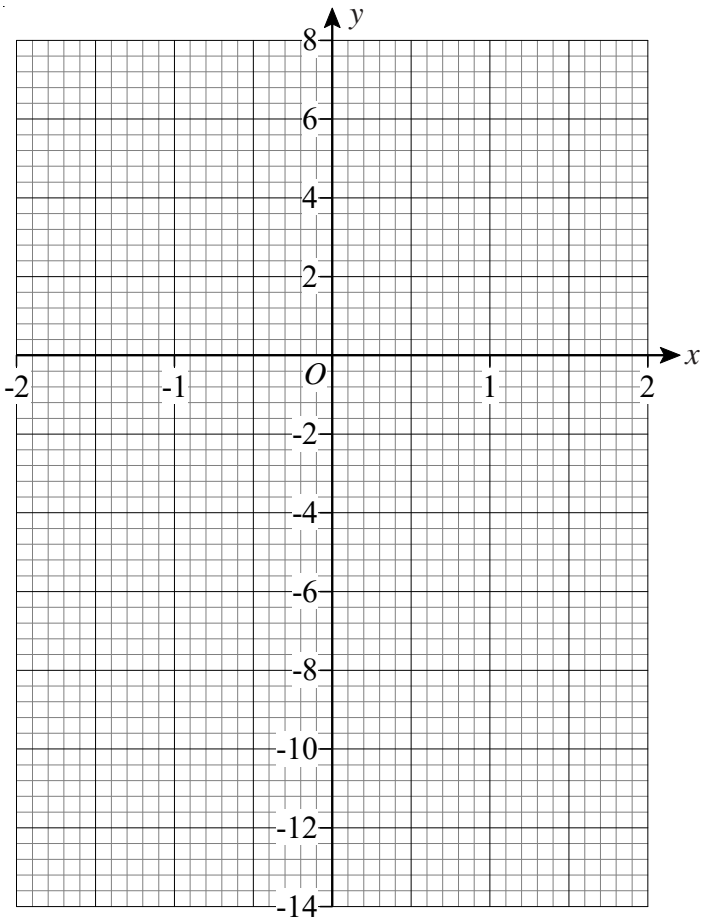

a) Complete this table of values for

$y = x^3 + x - 4$

x	–2	–1	0	1	2
y	–14			–2	

b) On the grid, draw the graph of

$y = x^3 + x - 4$

c) Use the graph to find the value of x when $y = 2$

2)

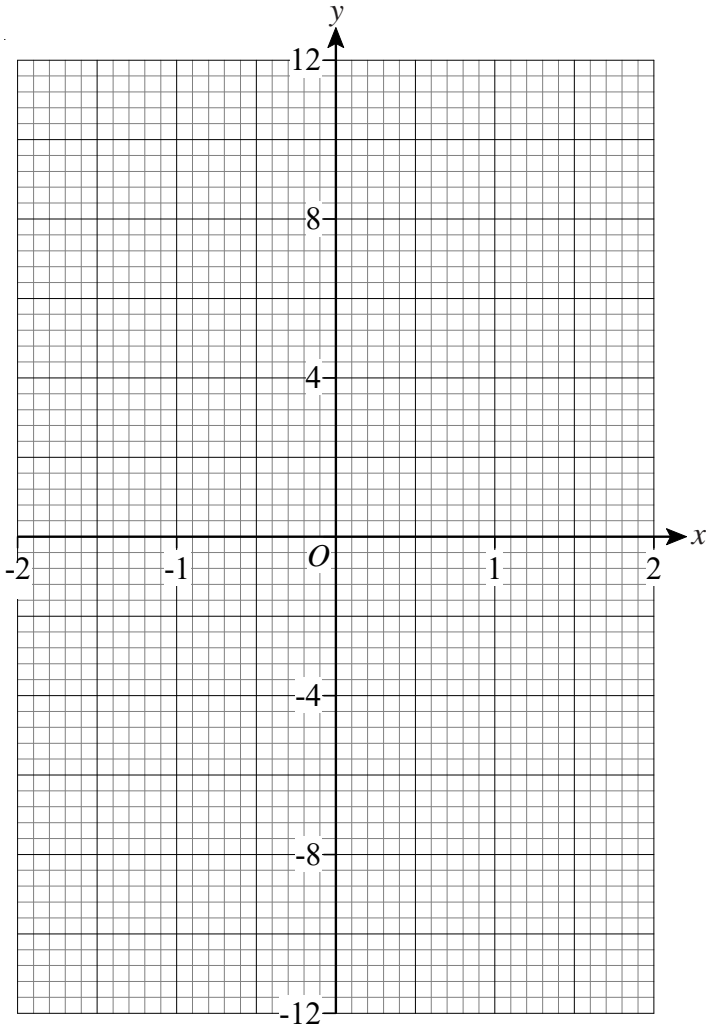

a) Complete this table of values for

$y = x^3 + 2x$

x	–2	–1	0	1	2
y	–12		0		

b) On the grid, draw the graph of

$y = x^3 + 2x$

c) Use the graph to find the value of x when $y = -6$

3) Sketch the graph of $y = 1 + \frac{1}{x}$

Solving Linear Inequalities

1) Solve

a) $3x - 1 > 5$

b) $7y + 2 \leq 30$

c) $\frac{x}{2} - 3 \geq 2$

d) $5 + 2x > 7$

e) $8 < 5p - 2$

f) $\frac{y}{3} + 5 \geq 3$

g) $\frac{2x}{3} - 5 \geq -3$

h) $6x - 5 > 2x + 3$

i) $3p - 9 < 6 - 2p$

j) $5 - 3y < 2y - 10$

2) a) Solve the inequality

$2z + 2 \geq 7$

b) Write down the smallest **integer** value of z which satisfies the inequality

$2z + 2 \geq 7$

3) $5x + 2y < 10$

x and y are both integers.

Write down two possible pairs of values that satisfy this inequality.

x = ..., y = ...

and

x = ..., y = ...

Solving Equations and Linear Inequalities

1) Solve the inequality $6x - 3 < 9$

2) Solve $4x + 1 = 2x + 12$

3) a) Solve the inequality $3t + 1 < t + 13$

b) If $2t^2 = 72$ find a value of t

4) Solve $3(x + 2) = 8$

5) Solve the inequality $6y \geqslant y + 10$

6) Solve $4(2x - 3) = 5x + 7$

7) $h = 5t^2 + 3$
Work out the value of t when $h = 48$

8) Solve $3(2p - 4) = 2p + 12$

9) Solve the equation $4x + 1 = 19$

10) Solve $\dfrac{29 - x}{3} = x + 5$

11) Solve $3x - 10 = x + 30$

12) Solve the inequality $3x - 2 > x + 7$

13) Solve the inequality $\dfrac{2x}{3} < 10$

Velocity-Time Graphs

1)

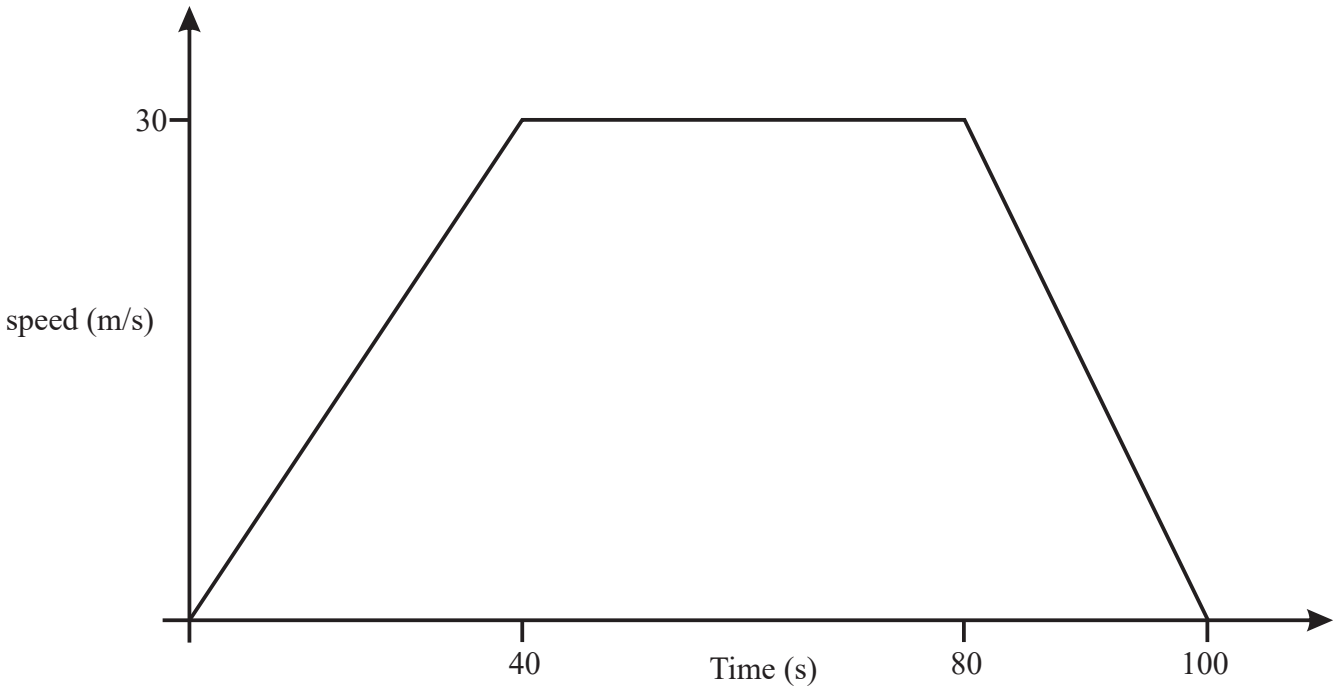

The graph shows the speed of a coach between two bus stations.

a) What was the acceleration of the coach in m/s^2 for the first 40 seconds?

b) What is the distance, in metres, between the two stations?

2)

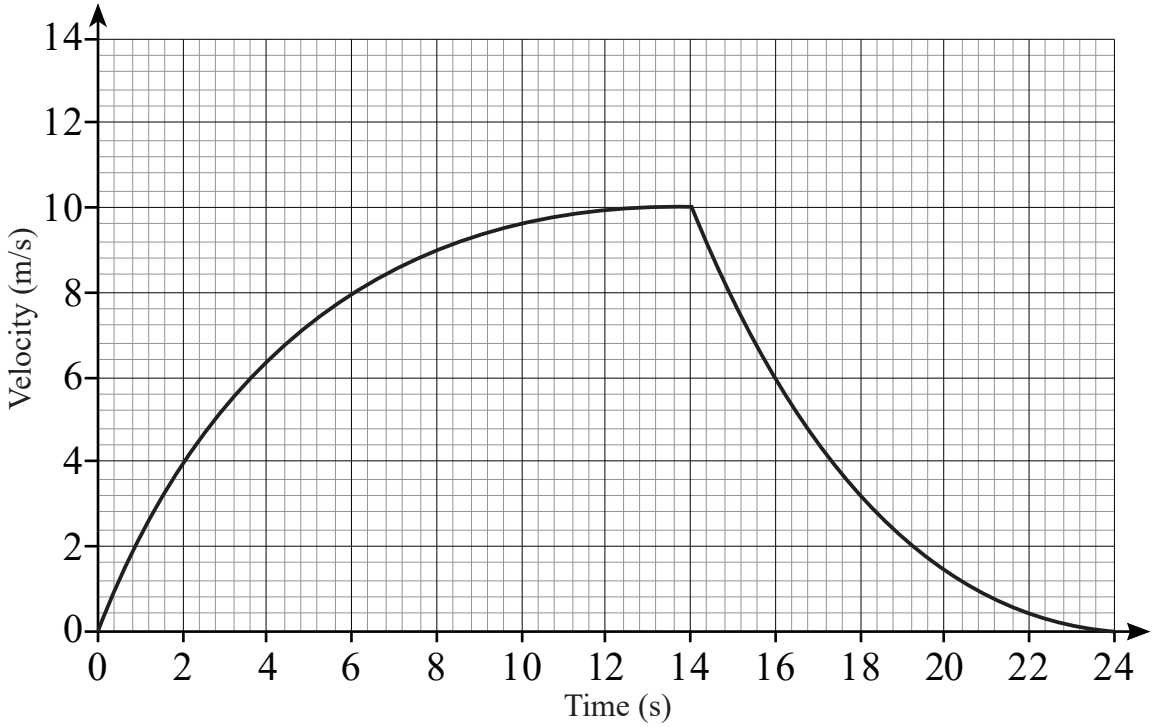

The velocity-time graph for a car is shown.

a) Estimate the acceleration of the car at 6 seconds.

b) Find an estimate for how far the car has travelled in the first 14 seconds.
Show all your working.

Enlargement - Negative Scale Factor

1)

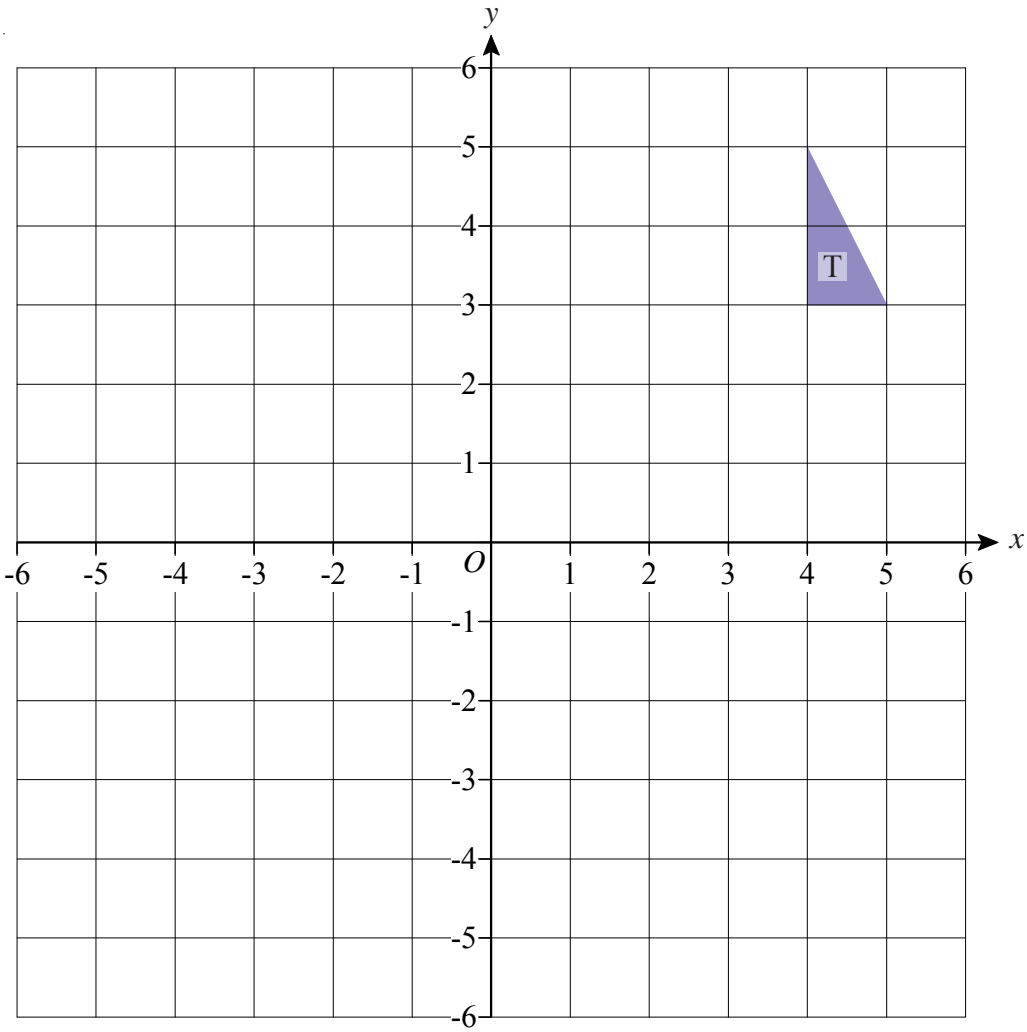

Enlarge triangle T by scale factor -2 using coordinates (2, 2) as the centre of enlargement.

2)

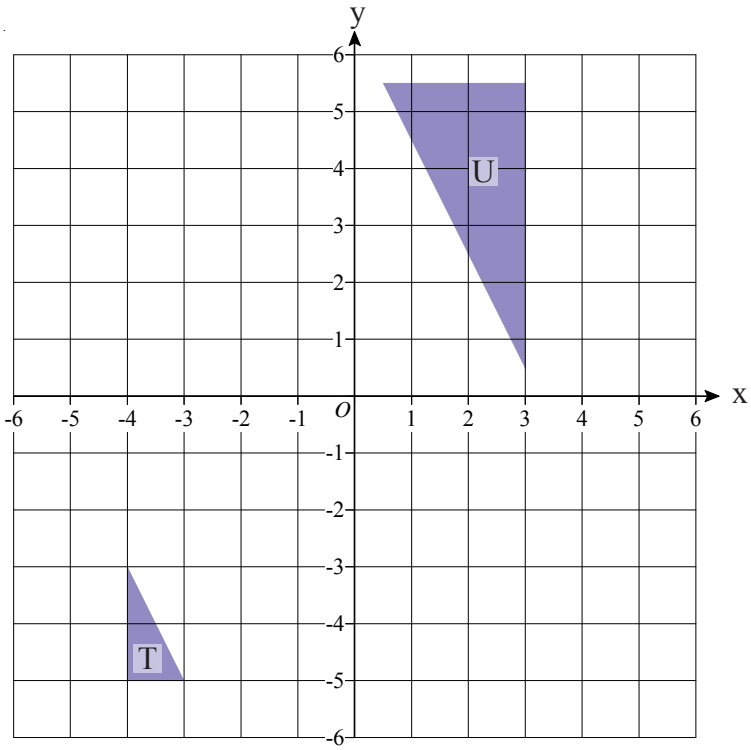

Describe fully the single transformation which maps triangle T to triangle U.

Combinations of Transformations

1)

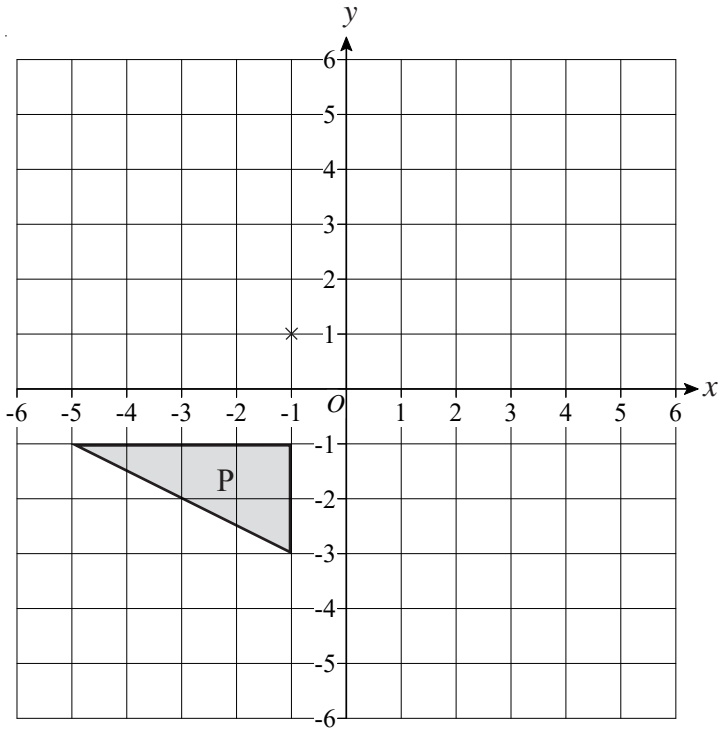

a) Rotate triangle P 180° about the point (-1, 1).
Label the new triangle A.

b) Translate triangle P by the vector $\begin{pmatrix} 6 \\ -1 \end{pmatrix}$
Label the new triangle B.

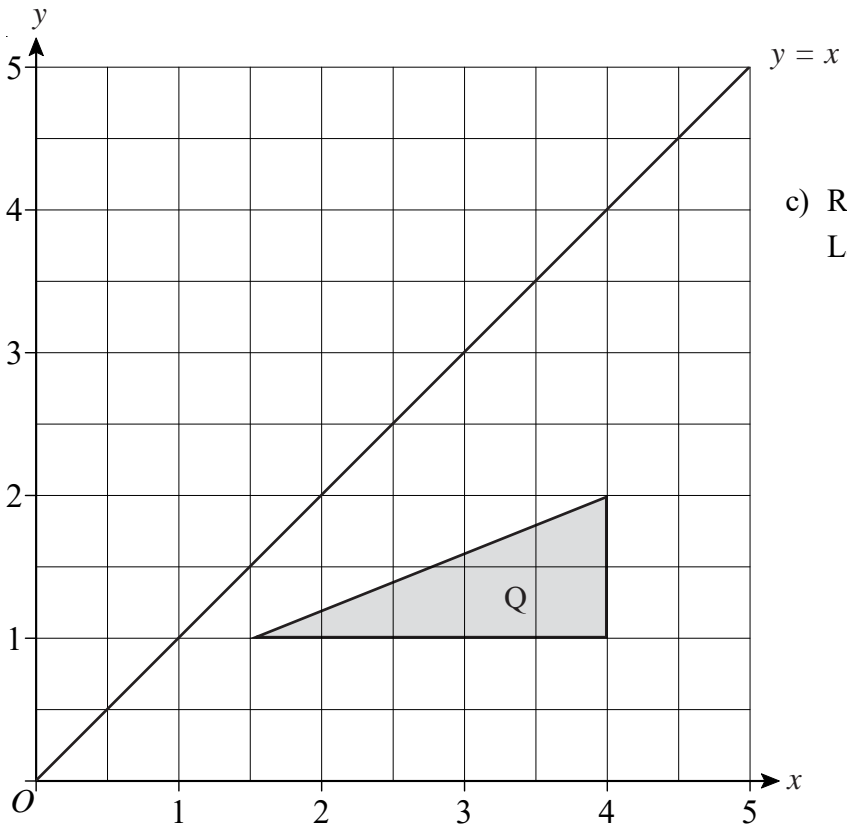

c) Reflect triangle Q in the line $y = x$.
Label the new triangle C.

Combinations of Transformations

1)

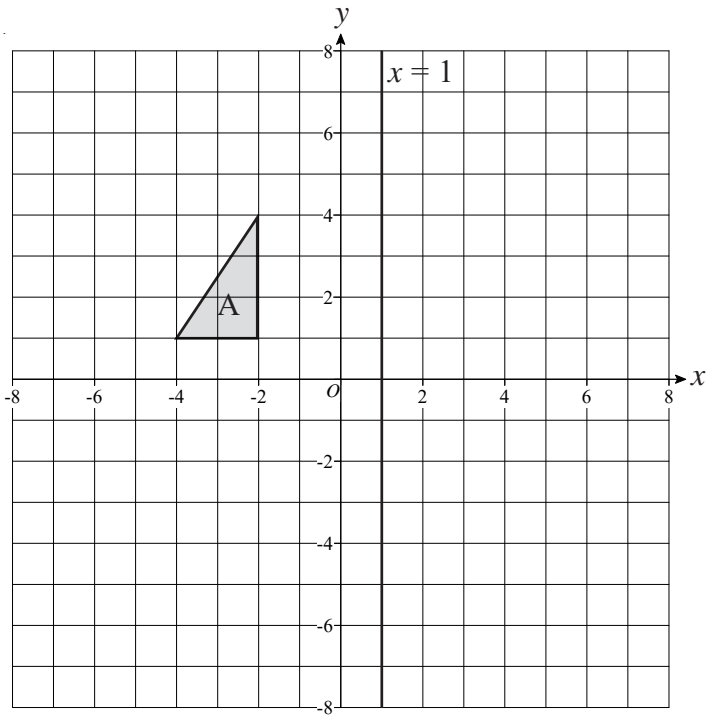

Triangle A is reflected in the x-axis to give triangle B.
Triangle B is reflected in the line $x = 1$ to give triangle C.

Describe fully the **single** transformation that takes triangle A to triangle C.

2)

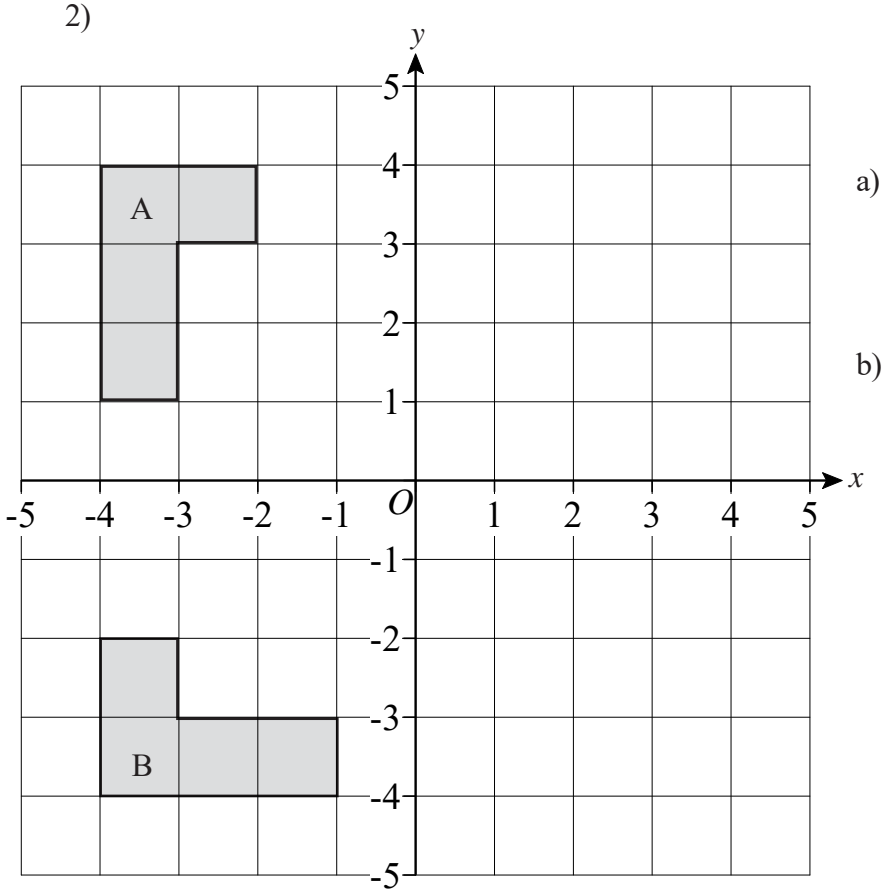

a) Reflect shape A in the y-axis.

b) Describe fully the **single** transformation which takes shape A to shape B.

Combinations of Transformations

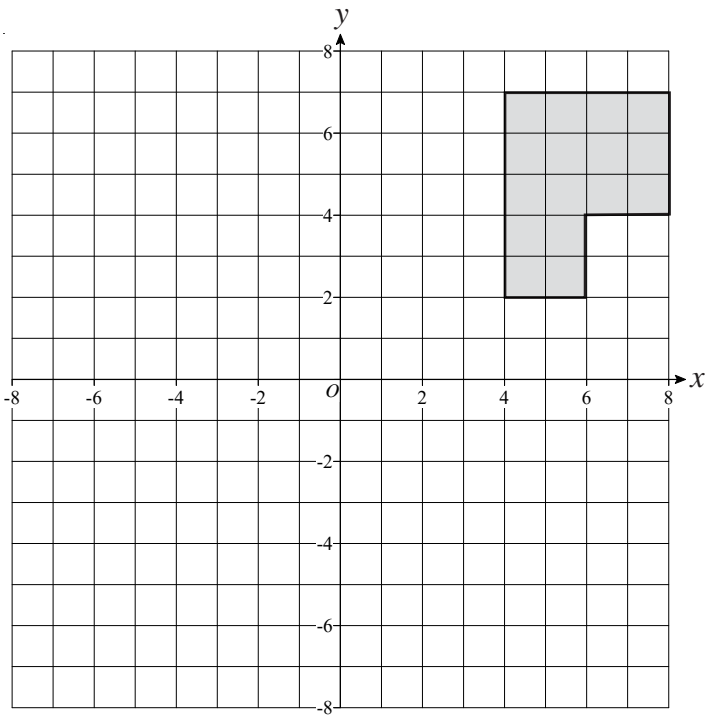

a) Rotate the shaded shape 90° clockwise about the point *0*.

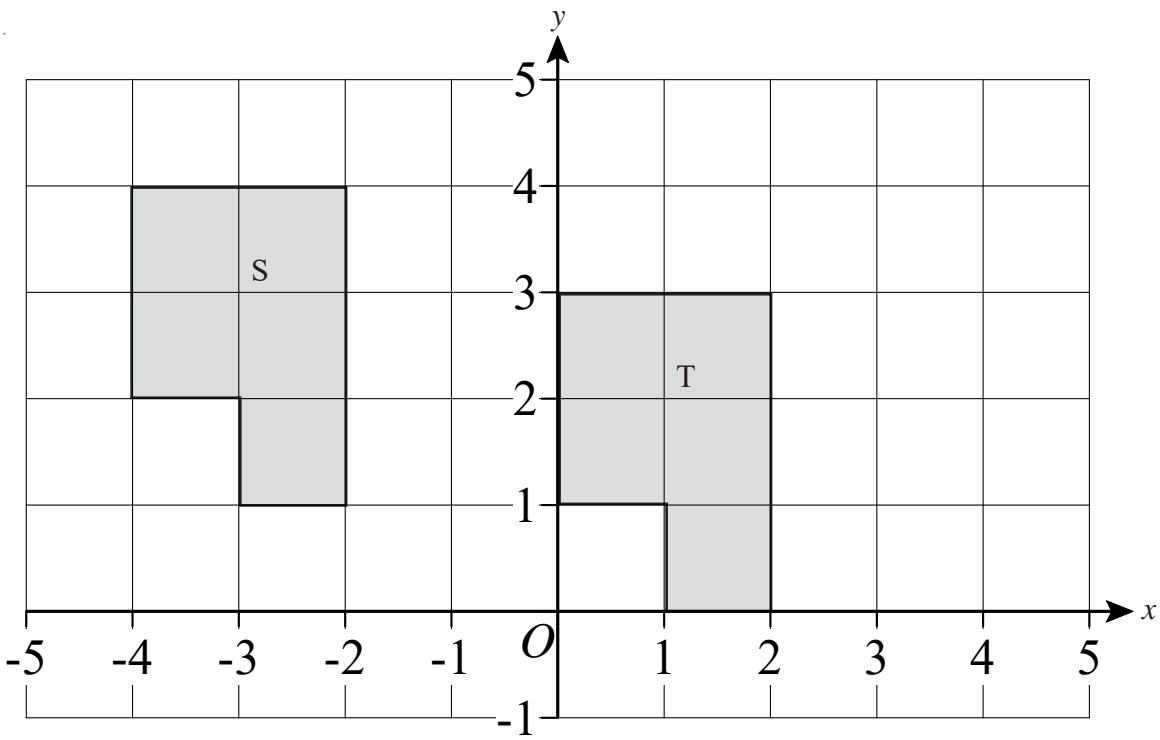

b) Describe fully the single transformation that will map shape S onto shape T.

Combinations of Transformations

1)

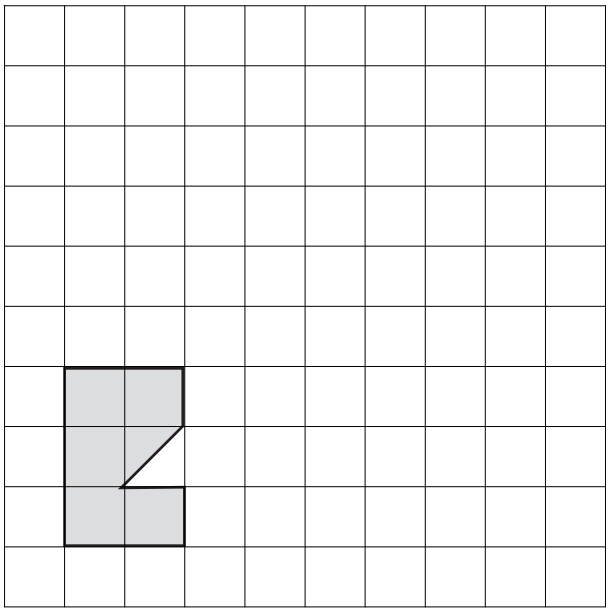

a) On the grid, draw an enlargement, scale factor 2, of the shaded shape.

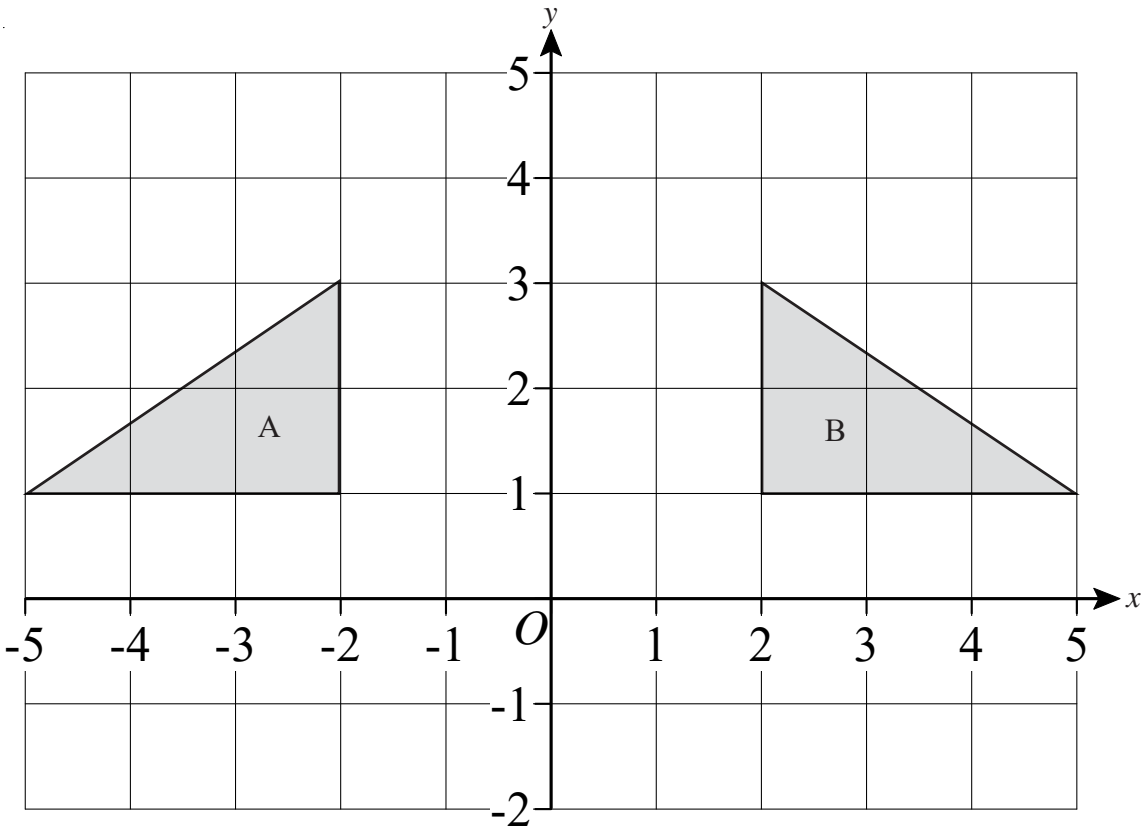

b) Describe fully the single transformation that maps triangle A onto triangle B.

Combinations of Transformations

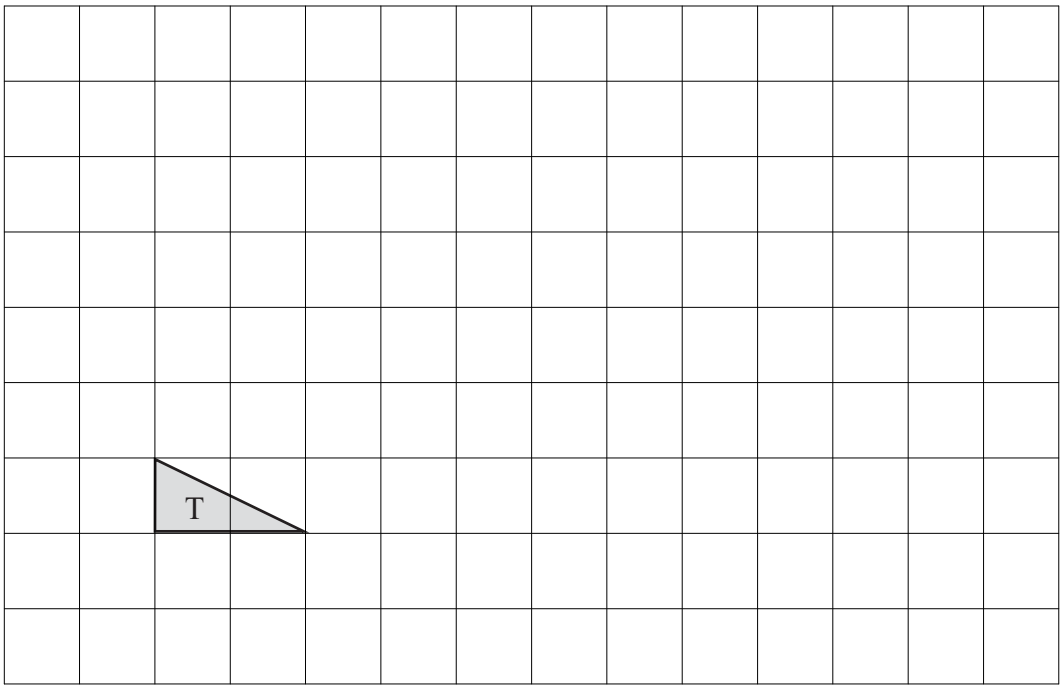

Triangle T has been drawn on a grid.

a) On the grid, draw an enlargement of the triangle T with scale factor 3.

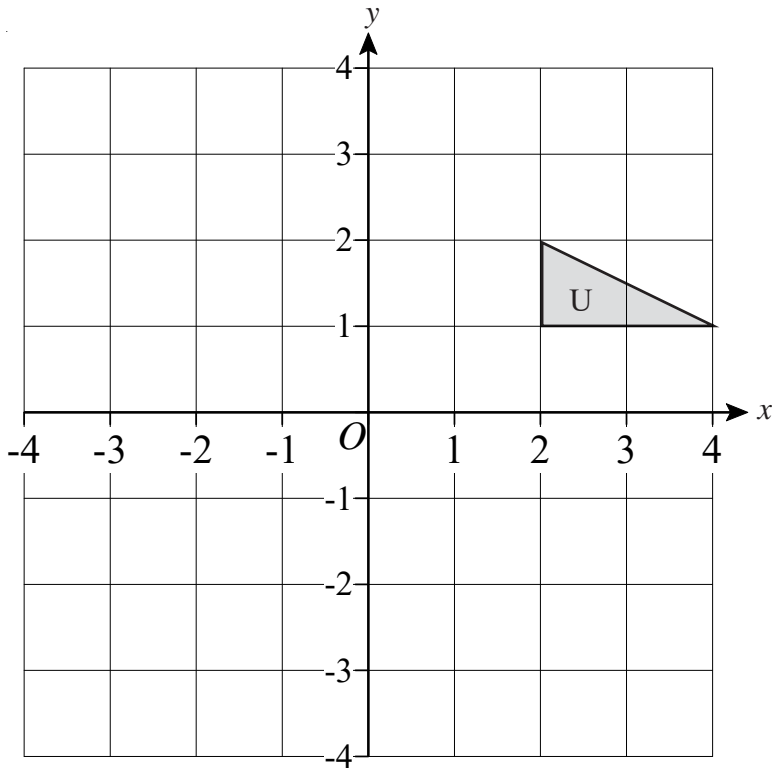

Triangle U has been drawn on a grid.

b) On the grid, rotate triangle U 90° clockwise about the centre *O*.

Combinations of Transformations

1)

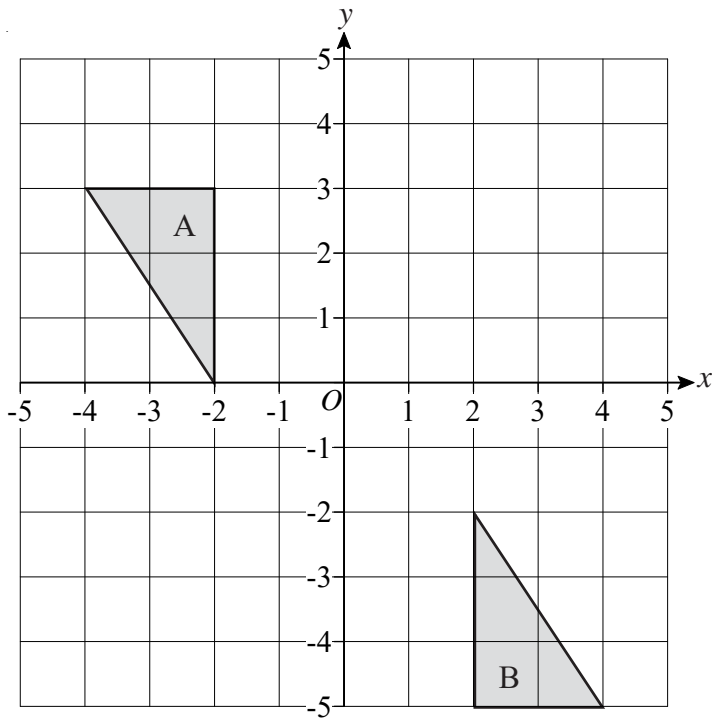

Describe fully the single transformation that maps triangle A onto triangle B.

2)

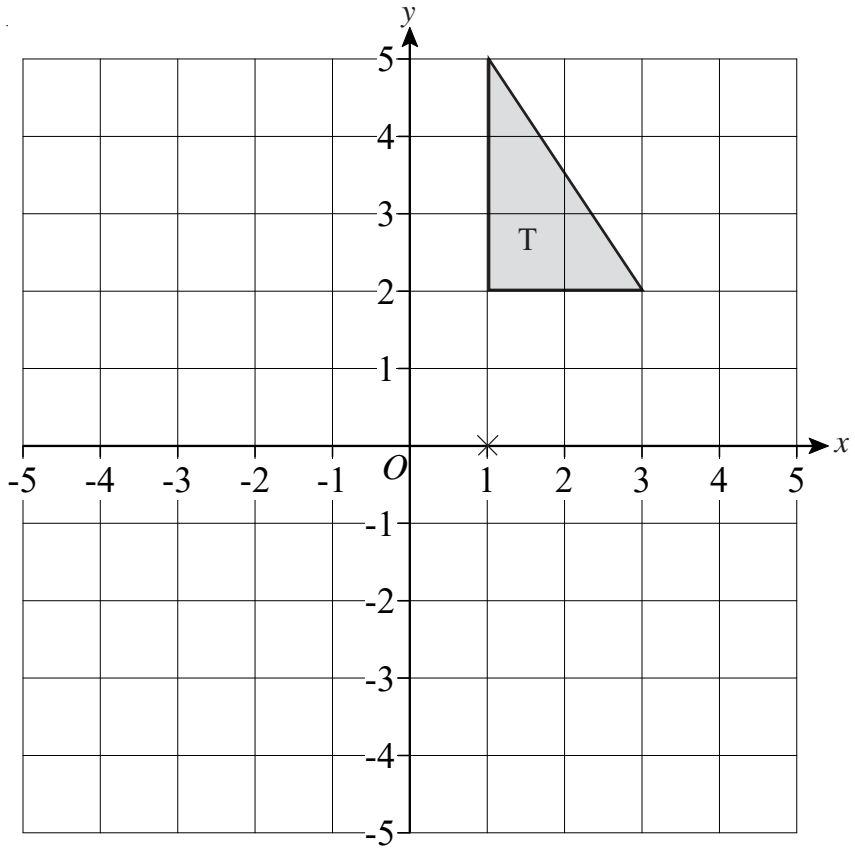

Triangle T has been drawn on the grid.
Rotate triangle T 180° about the point (1, 0)
Label the new triangle A.

Combinations of Transformations

1)

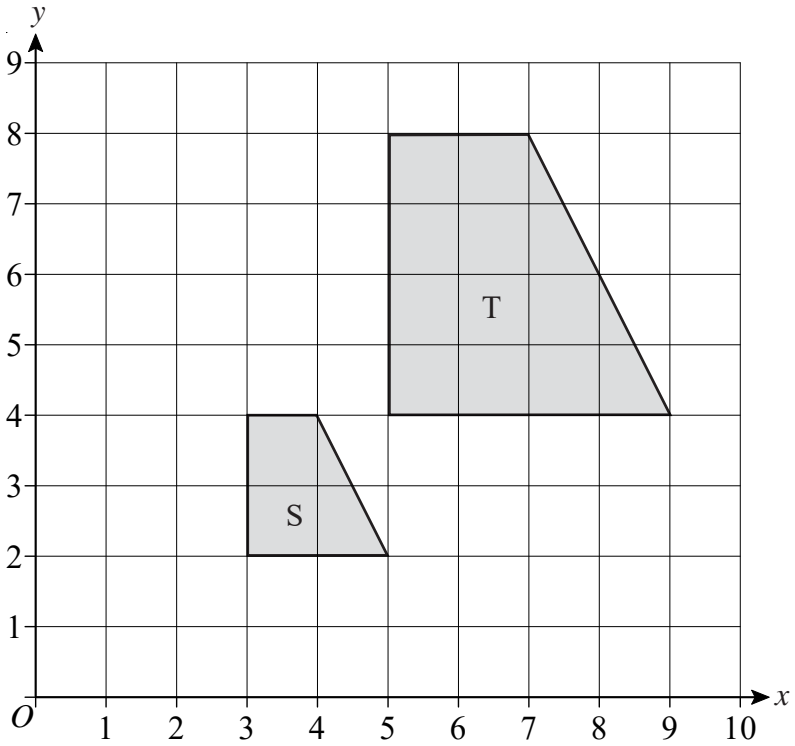

Describe fully the single transformation which maps shape S onto shape T.

2)

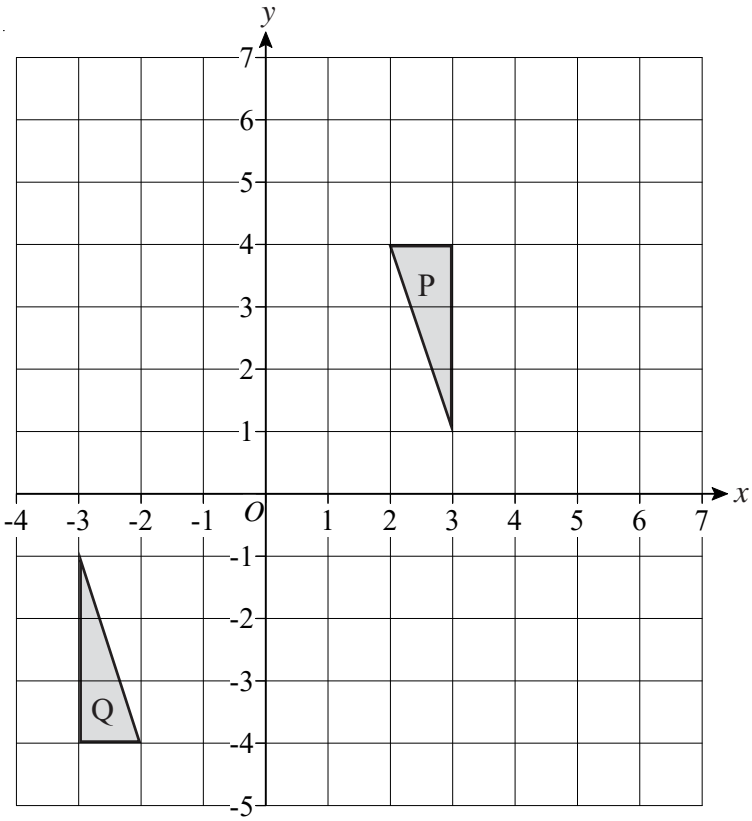

Triangle P and triangle Q are drawn on the grid.

a) Describe fully the single transformation which maps triangle P onto triangle Q.

b) Translate triangle P by the vector $\begin{pmatrix} 3 \\ -1 \end{pmatrix}$
Label the new triangle R.

Combinations of Transformations

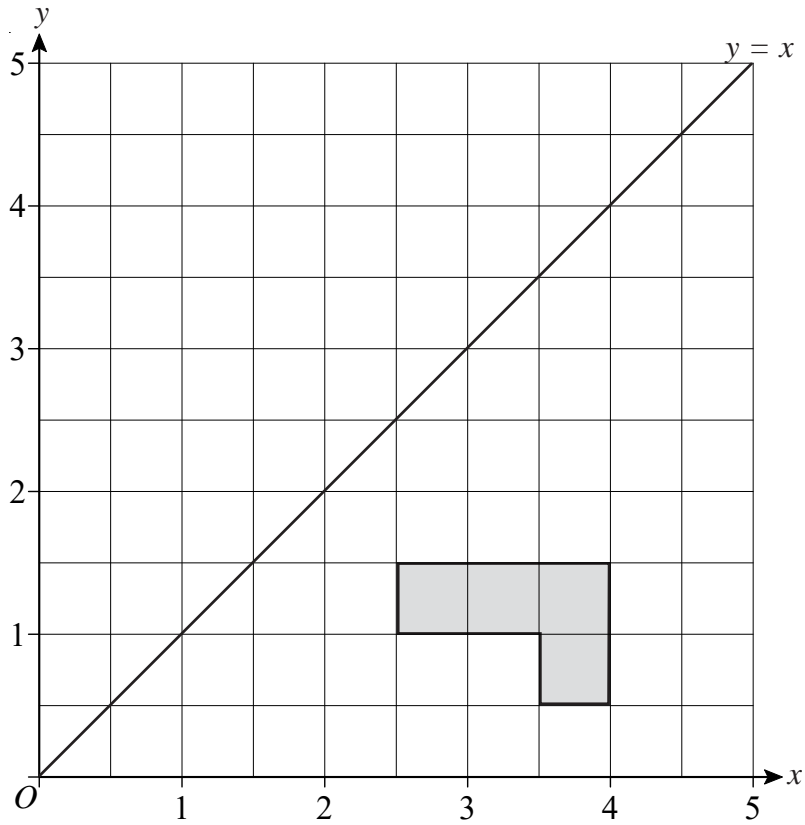

a)

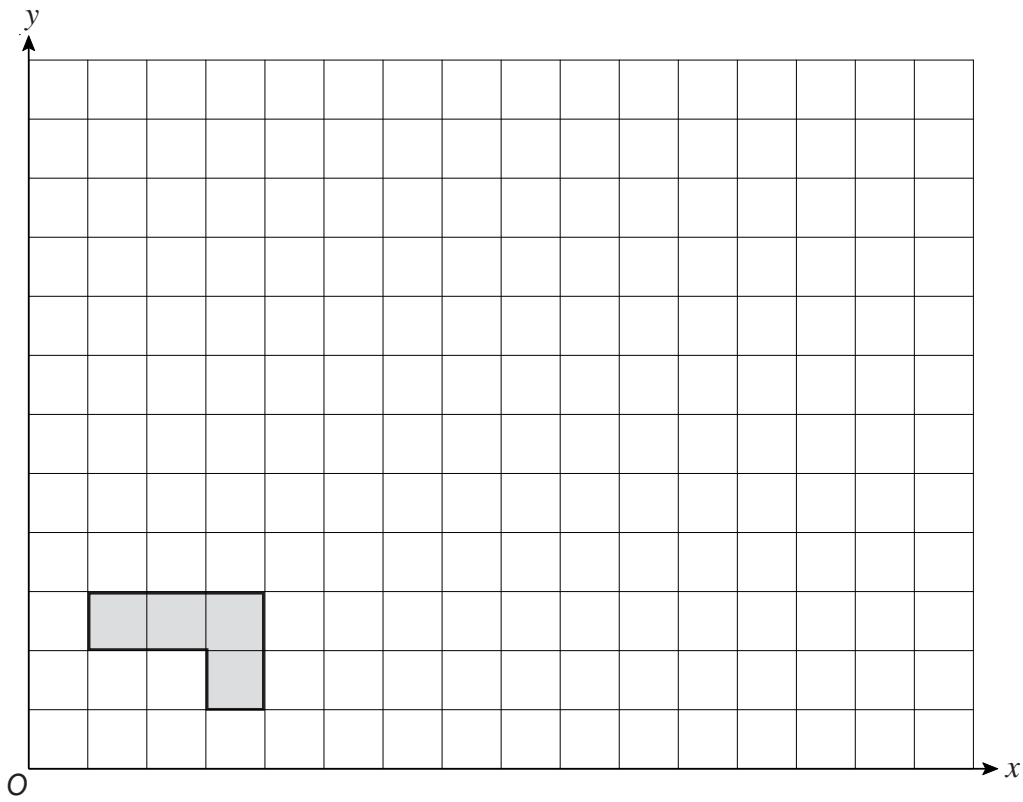

Reflect the shaded shape in the line $y = x$.

b) On the grid, enlarge the shaded shape by a scale factor of 3, centre O.

Combinations of Transformations

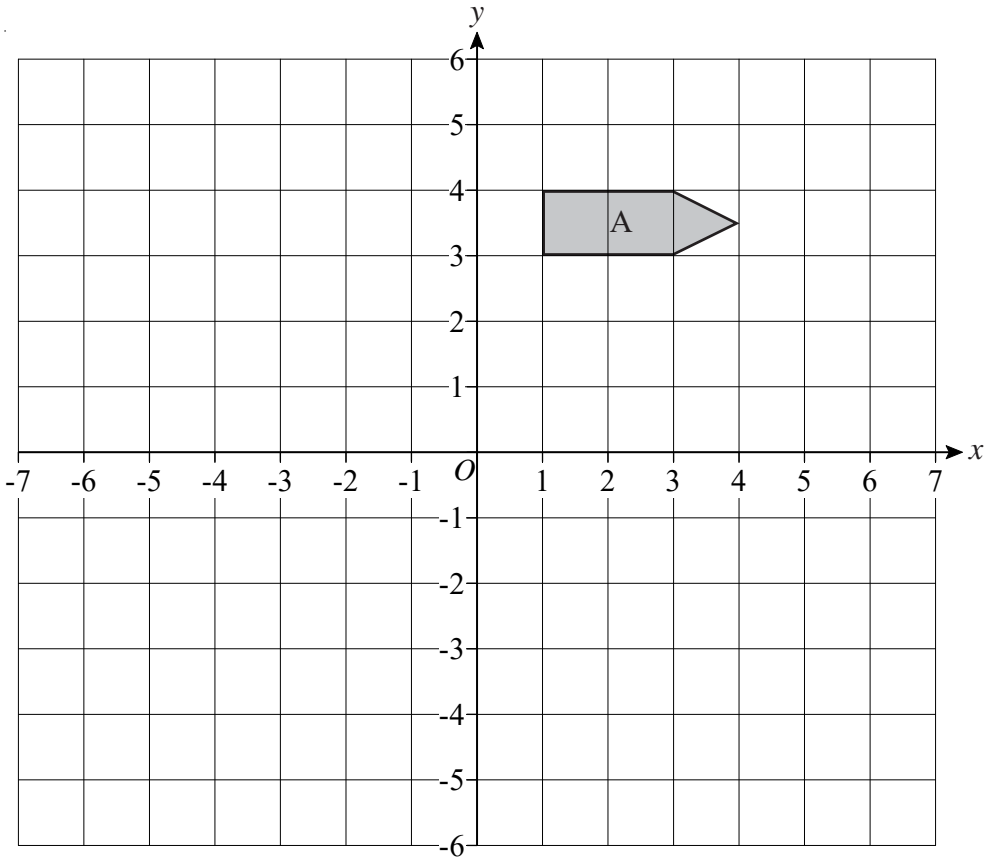

a)

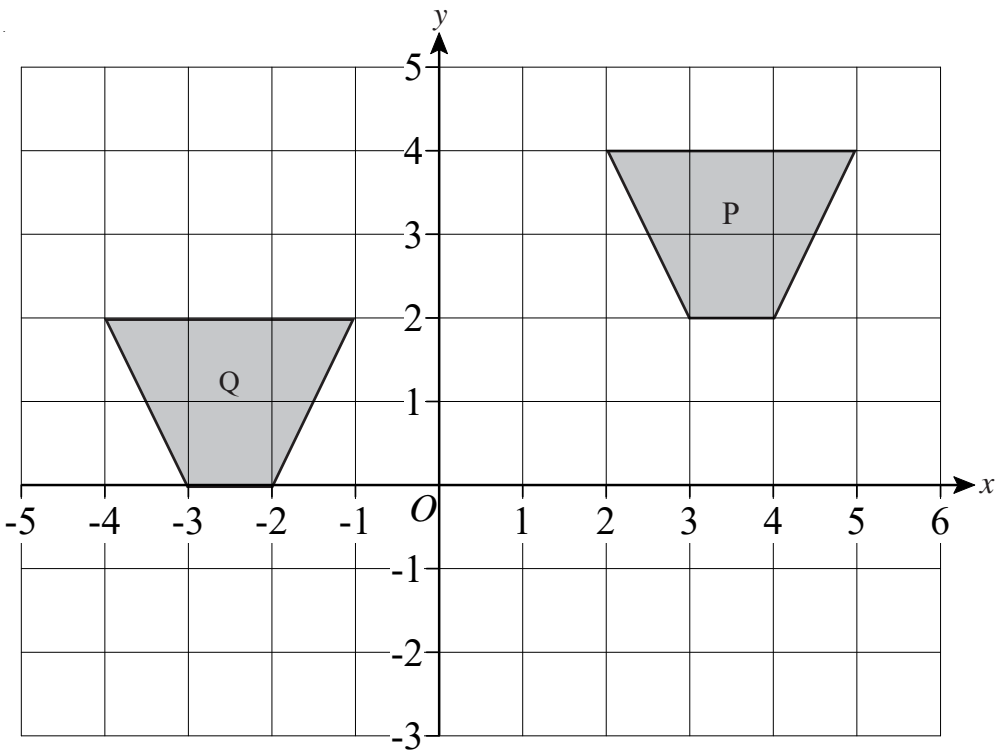

On the grid above, reflect shape A in the line $x = -1$

b) Describe fully the single transformation that will map shape P onto shape Q.

Combinations of Transformations

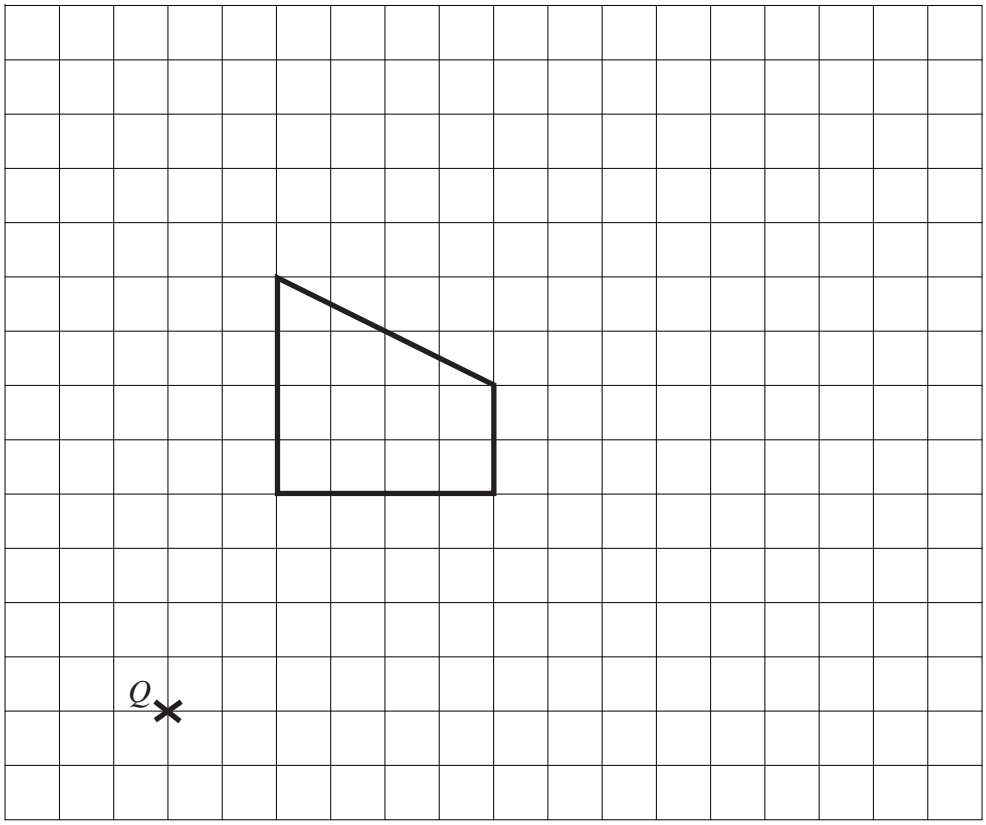

a)

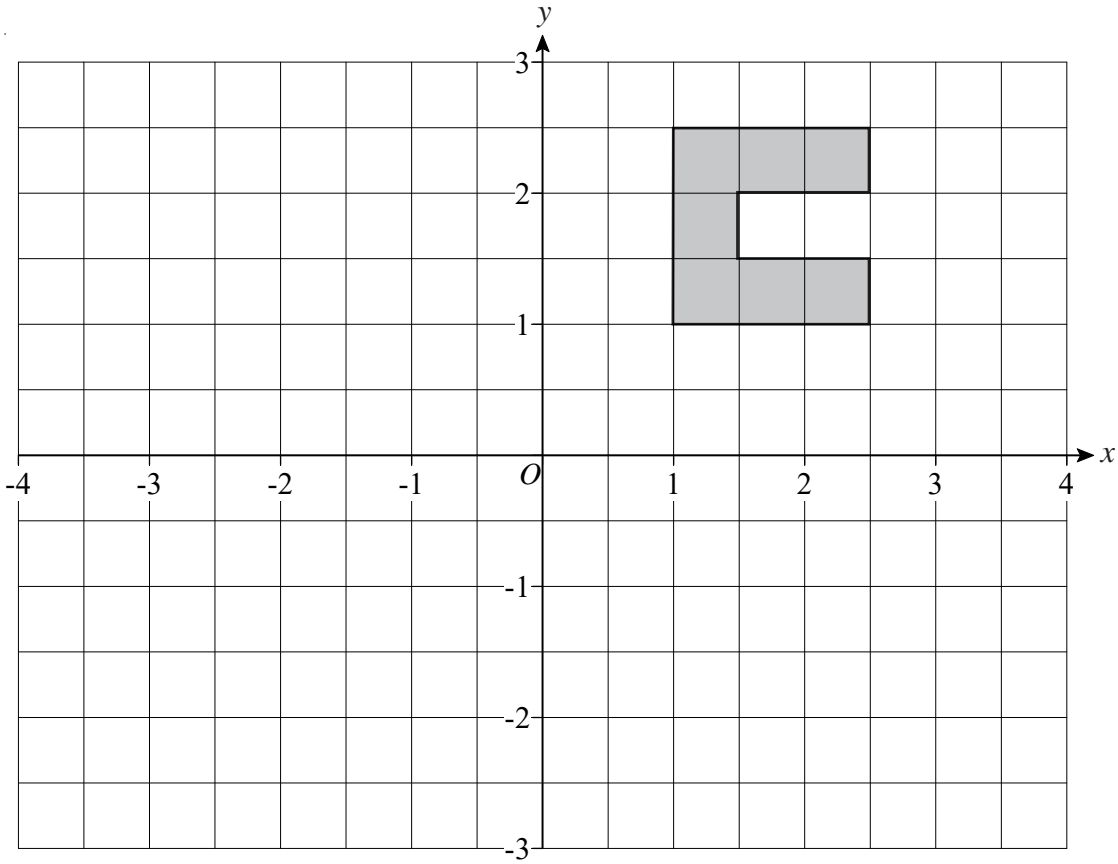

On the grid, enlarge the shape with scale factor $\frac{1}{2}$, centre Q.

b) Rotate the shape 90° clockwise, centre O.

Frustums

1)

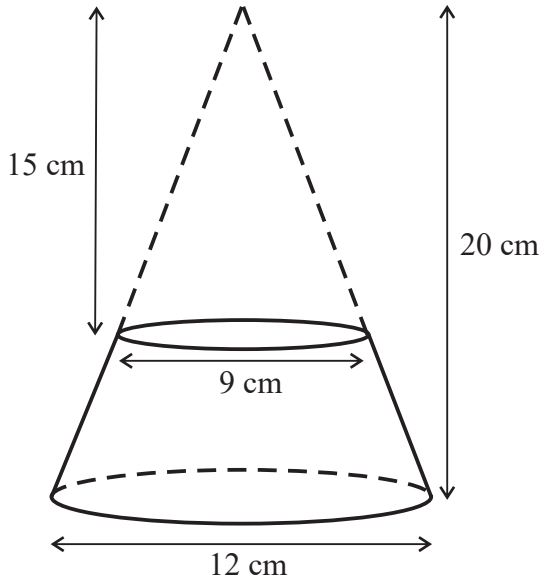

A frustum is made by removing a small cone from a similar larger cone.

Work out the volume of the frustum.

2)

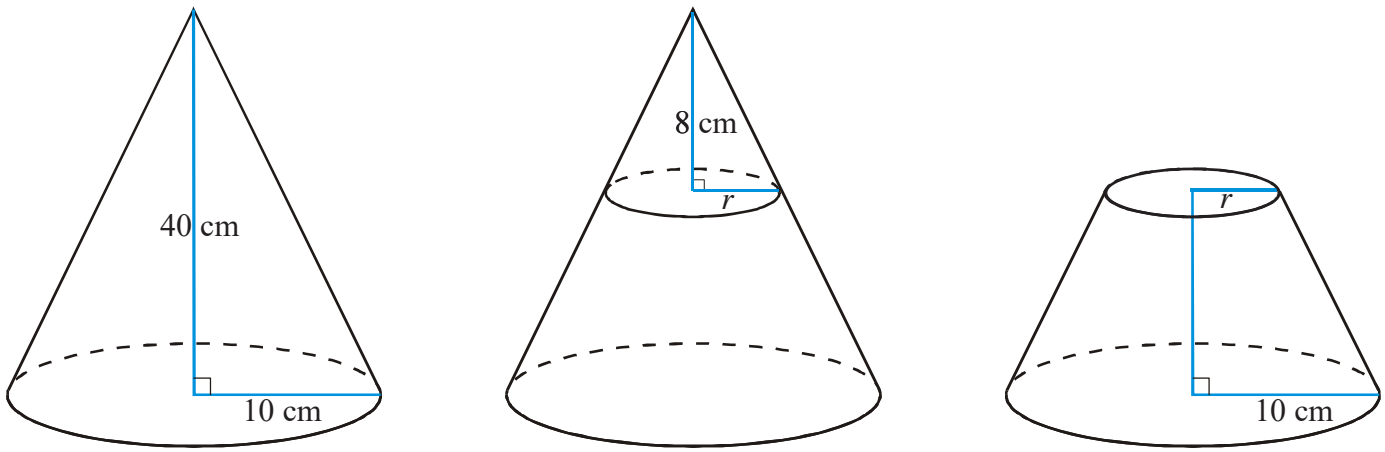

The diagram shows a cone of height 40 cm and base radius 10 cm.
A smaller cone of height 8 cm is removed to form a frustum.

a) Work out the radius r of the base of the smaller cone.

Calculate, to the nearest cm^3

b) The volume of the larger cone.

c) The volume of the smaller cone.

d) The volume of the frustum.

Exact Trigonometric Values

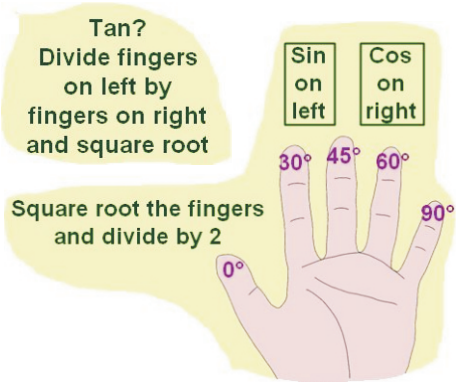

1) Write down the exact values of:

a) sin 0°

b) sin 30°

c) sin 45°

d) sin 60°

e) sin 90°

2) Write down the exact values of:

a) cos 0°

b) cos 30°

c) cos 45°

d) cos 60°

e) cos 90°

3) Write down the exact values of:

a) tan 0°

b) tan 30°

c) tan 45°

d) tan 60°

Circle Theorems

1)

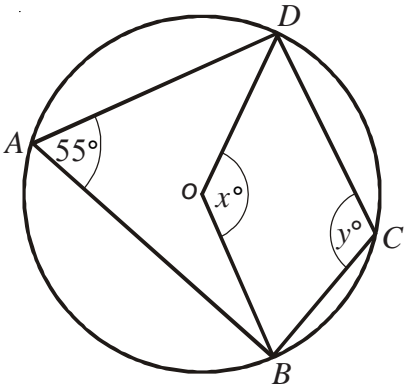

In the diagram, *A, B, C,* and *D* are points on the circumference of a circle, centre *O*.
Angle *BAD* = 55°.
Angle *BOD* = *x*°.
Angle *BCD* = *y*°.

a) (i) Work out the value of *x*.
(ii) Give a reason for your answer.

b) (i) Work out the value of *y*.
(ii) Give a reason for your answer.

2)

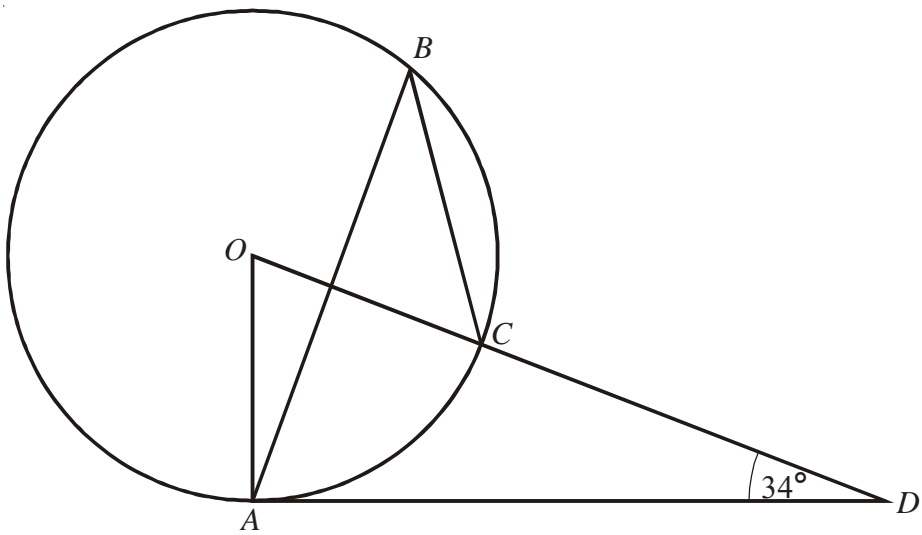

The diagram shows a circle centre *O*.
A, B and *C* are points on the circumference.
DCO is a straight line and *DA* is a tangent to the circle.
Angle *ADO* = 34°

a) Work out the size of angle *AOD*.

b) (i) Work out the size of angle *ABC*.
(ii) Give a reason for your answer.

Circle Theorems

1)

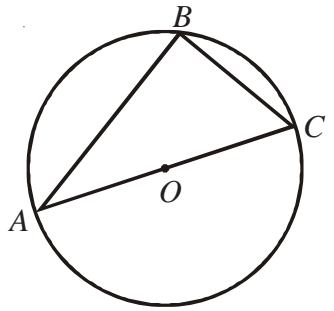

A, B and *C* are points on the circumference of a circle centre *O*.
AC is a diameter of the circle.

a) (i) Write down the size of angle *ABC*.

(ii) Give a reason for your answer.

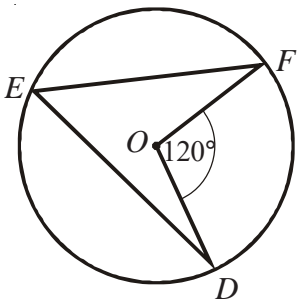

D, E and *F* are points on the circumference of a circle, centre *O*.
Angle *DOF* = 120°.

b) (i) Work out the size of angle *DEF*.

(ii) Give a reason for your answer.

2)

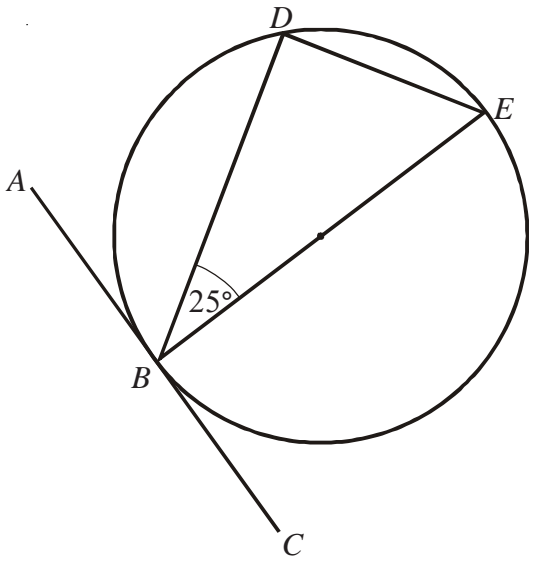

B, D and *E* are points on a circle centre *O*.
ABC is a tangent to the circle.
BE is a diameter of the circle.
Angle *DBE* = 25°.

a) Find the size of angle *ABD*.
Give a reason for your answer.

b) Find the size of angle *DEB*.
Give a reason for your answer.

Circle Theorems

1)

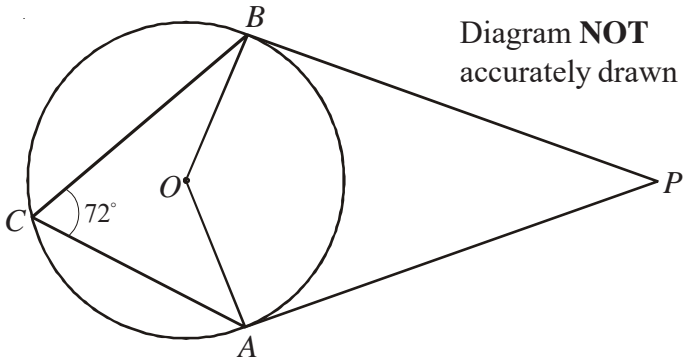

Diagram **NOT** accurately drawn

In the diagram, A, B and C are points on the circumference of a circle, centre O. PA and PB are tangents to the circle. Angle $ACB = 72^\circ$.

a) (i) Work out the size of angle AOB.

(ii) Give a reason for your answer.

b) Work out the size of angle APB.

---

2)

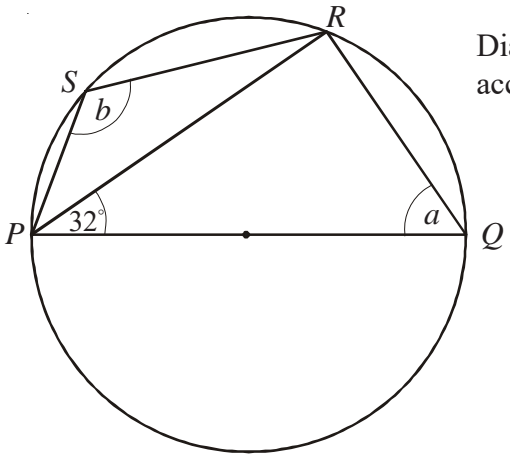

Diagram **NOT** accurately drawn

P, Q, R and S are points on the circle. PQ is a diameter of the circle. Angle $RPQ = 32^\circ$.

a) (i) Work out the size of angle PQR.

(ii) Give reasons for your answer.

b) (i) Work out the size of angle PSR.

(ii) Give a reason for your answer.

---

3)

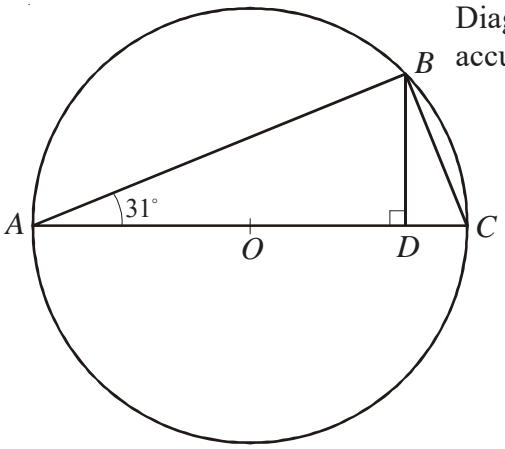

Diagram **NOT** accurately drawn

The diagram shows a circle, centre O. AC is a diameter. Angle $BAC = 31^\circ$. D is a point on AC such that angle BDA is a right angle.

a) Work out the size of angle BCA. Give reasons for your answer.

b) Calculate the size of angle DBC.

c) Calculate the size of angle BOA.

---

4)

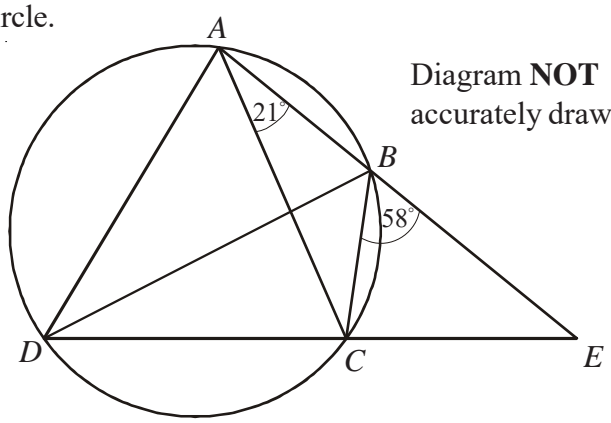

Diagram **NOT** accurately drawn

A, B, C and D are four points on the circumference of a circle. ABE and DCE are straight lines. Angle $BAC = 21^\circ$. Angle $EBC = 58^\circ$.

a) Find the size of angle ADC.

b) Find the size of angle ADB.

Angle $CAD = 69^\circ$.

c) Is BD a diameter of the circle? You must explain your answer.

Circle Theorems

1)

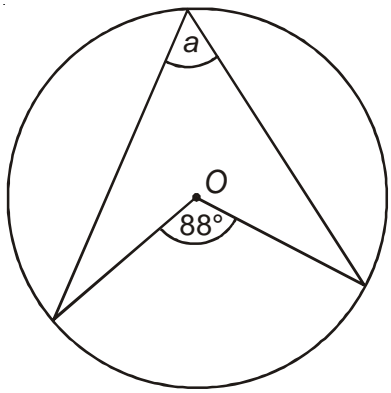

a = ____

2)

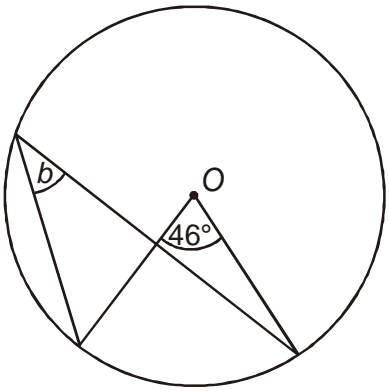

b = ____

3)

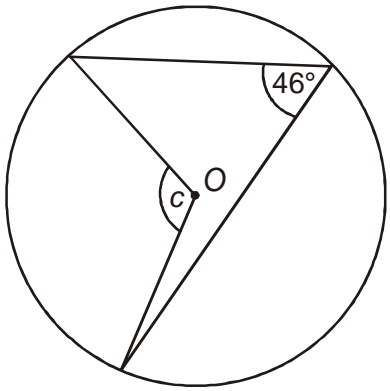

c = ____

4)

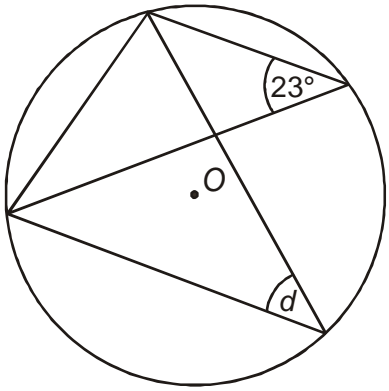

d = ____

5)

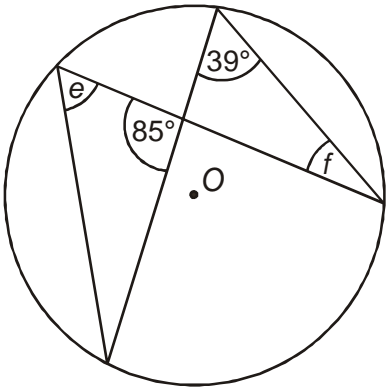

e = ____ f = ____

6)

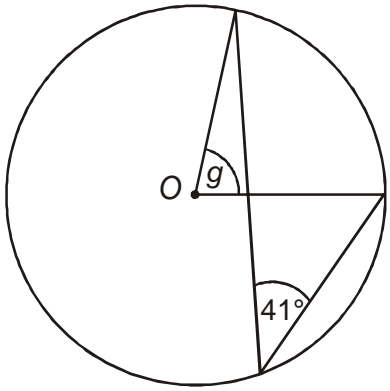

g = ____

7)

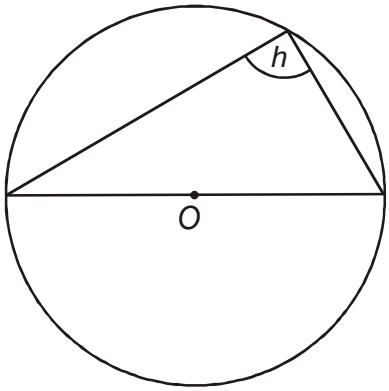

h = ____

8)

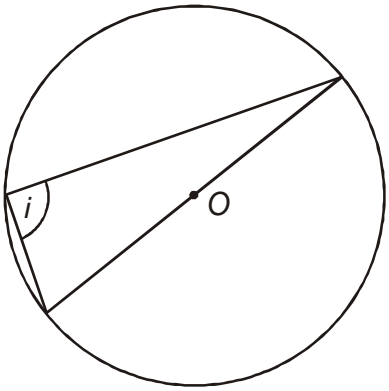

i = ____

9)

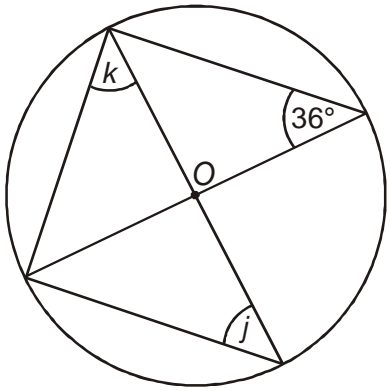

j = ____ k = ____

10)

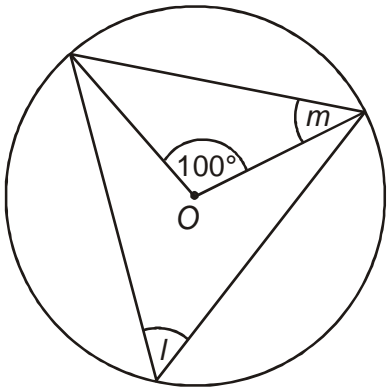

l = ____ m = ____

11)

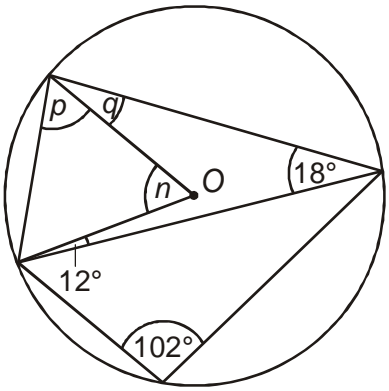

n = ____ p = ____ q = ____

Circle Theorems

1)

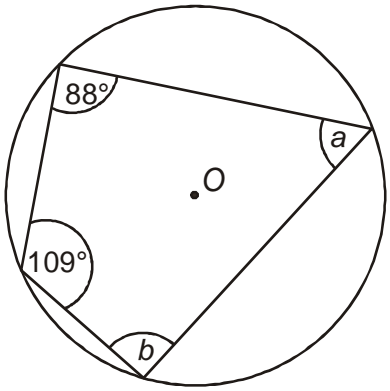

a = ____ b = ____

2)

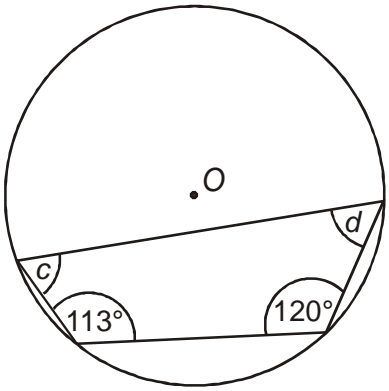

c = ____ d = ____

3)

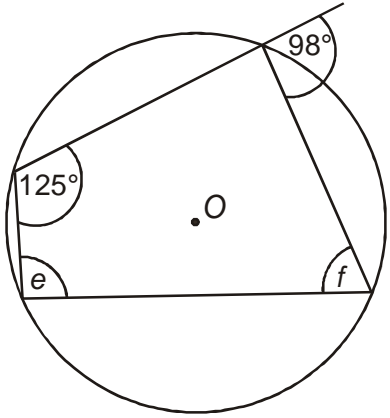

e = ____ f = ____

4)

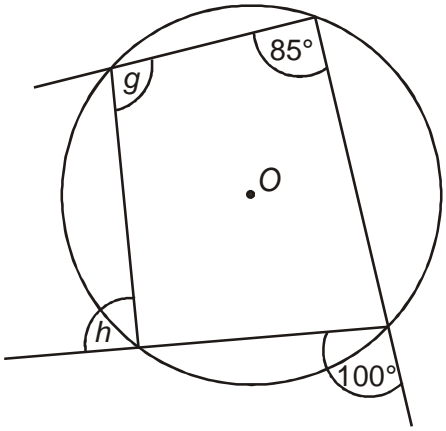

g = ____ h = ____

5)

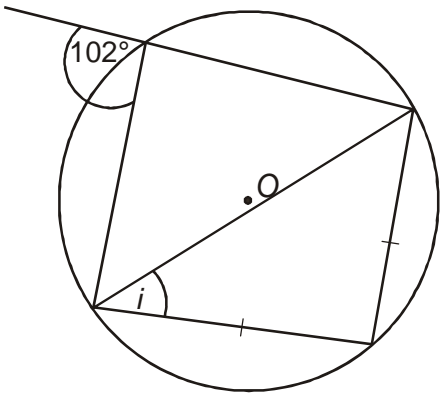

i = ____

6)

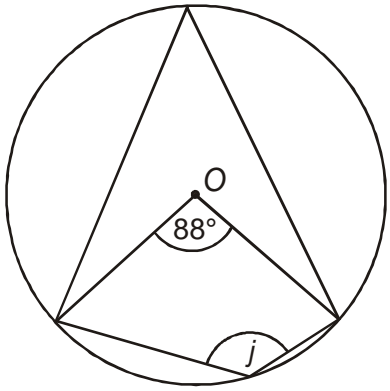

j = ____

7)

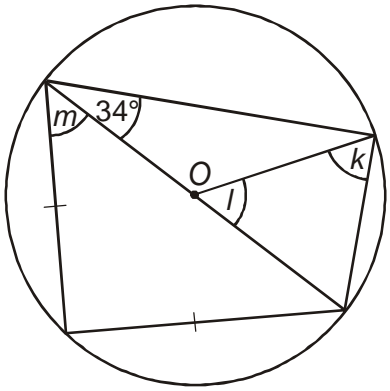

k = ____ l = ____ m = ____

8)

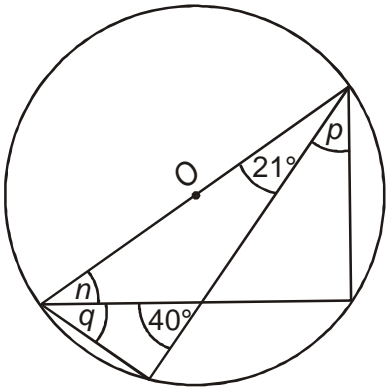

n = ____ p = ____ q = ____

9)

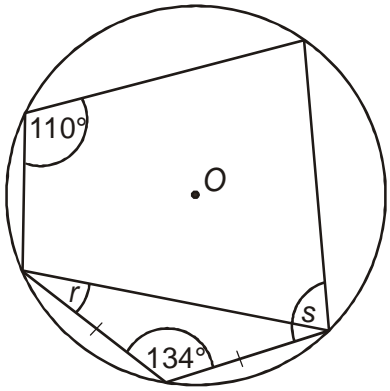

r = ____ s = ____

10)

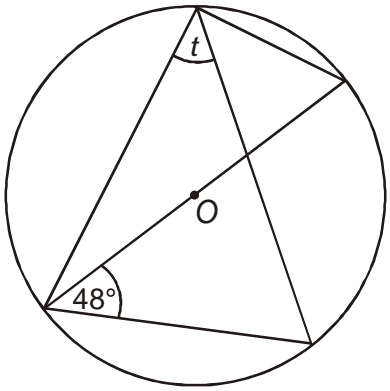

t = ____

11)

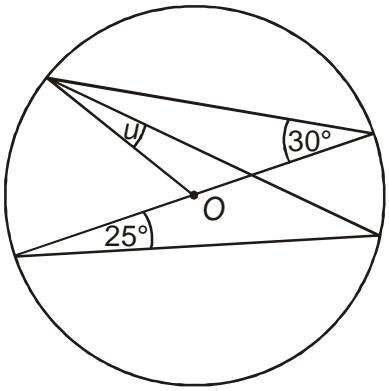

u = ____

Circle Theorems

1)

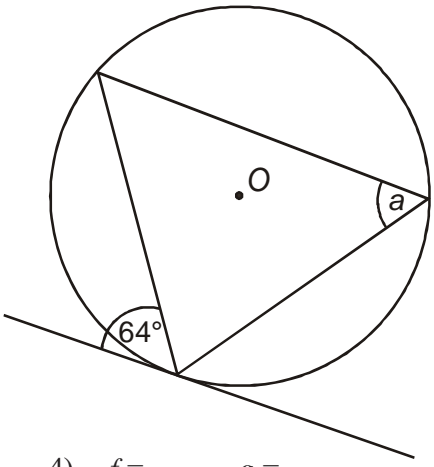

a = ____

2)

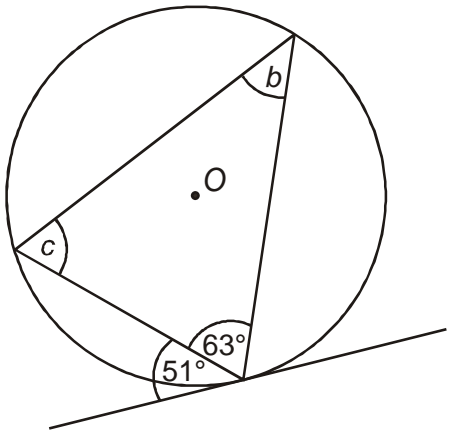

b = ____ c = ____

3)

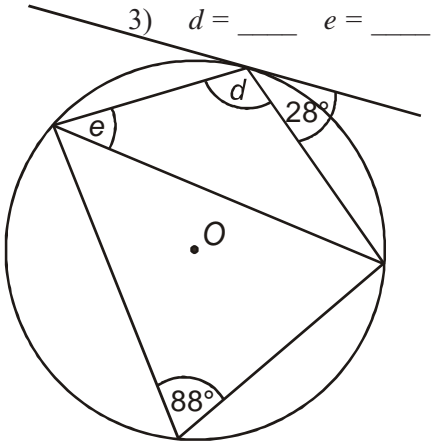

d = ____ e = ____

4)

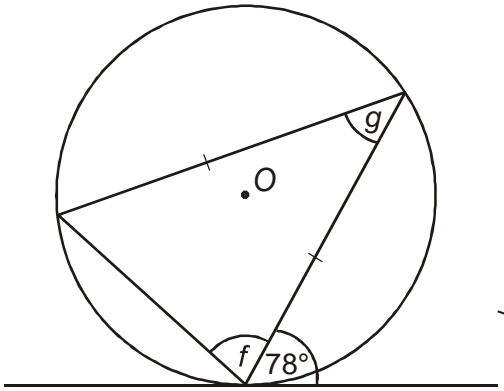

f = ____ g = ____

5)

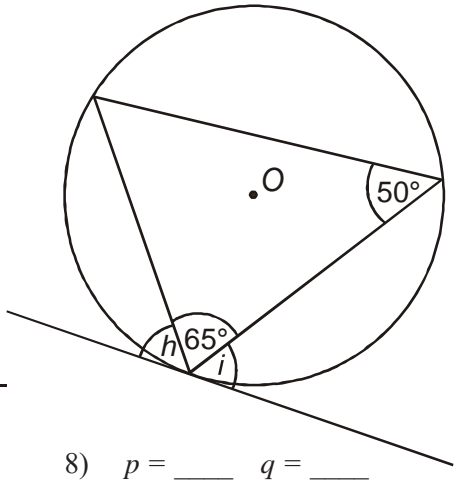

h = ____ i = ____

6)

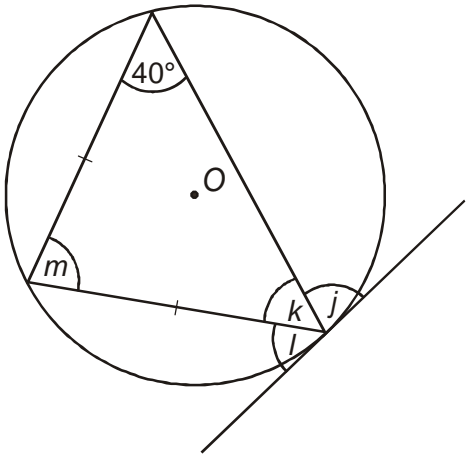

j = ____ k = ____ l = ____ m = ____

7)

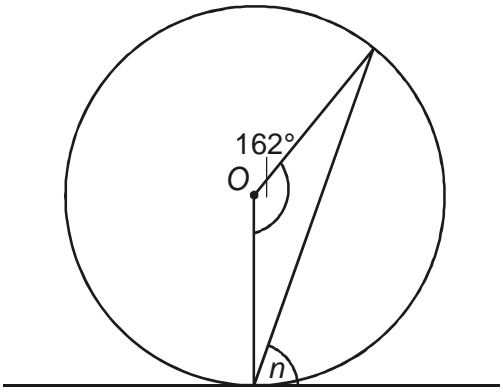

n = ____

8)

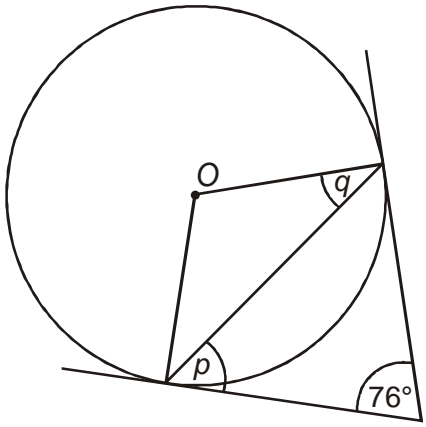

p = ____ q = ____

9)

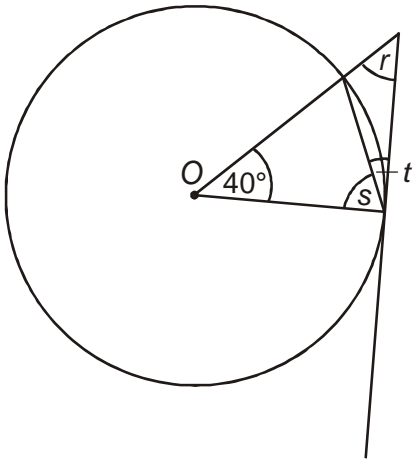

r = ____ s = ____ t = ____

10)

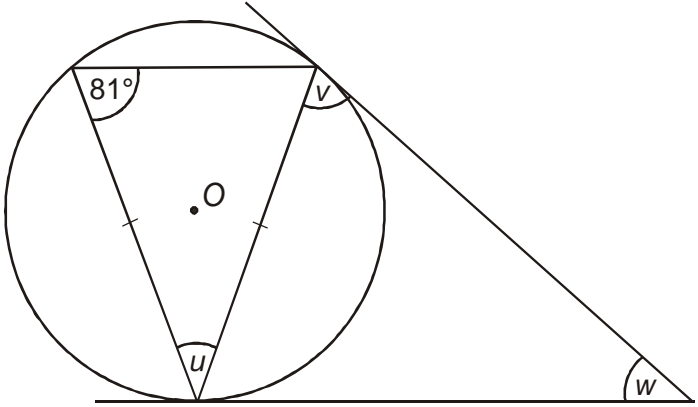

u = ____ v = ____ w = ____

Introduction to Vectors

1)

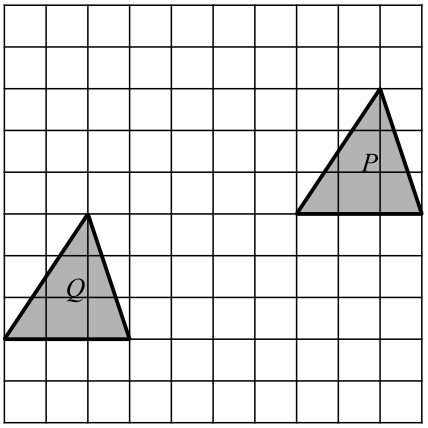

The translation of triangle P to triangle Q is described by column vector **v**.

Write down **v**.

2) Shape X is translated to shape Y using vector $\begin{bmatrix} 8 \\ -3 \end{bmatrix}$.

Circle the vector that translates shape Y to shape X.

$\begin{bmatrix} 8 \\ 3 \end{bmatrix}$	$\begin{bmatrix} -8 \\ -3 \end{bmatrix}$	$\begin{bmatrix} -3 \\ 8 \end{bmatrix}$	$\begin{bmatrix} -8 \\ 3 \end{bmatrix}$
A	B	C	D

3) Here are two column vectors: $\mathbf{f} = \begin{bmatrix} -2 \\ 5 \end{bmatrix}$ $\mathbf{g} = \begin{bmatrix} 3 \\ -1 \end{bmatrix}$

Work out

a) $2\mathbf{f}$

b) $-\mathbf{g}$

c) $\mathbf{f} + \mathbf{g}$

d) $\mathbf{f} - \mathbf{g}$

e) $2\mathbf{f} + 4\mathbf{g}$

f) $3\mathbf{g} - \mathbf{f}$

4) Here are two column vectors: $\mathbf{j} = \begin{bmatrix} 4 \\ 3 \end{bmatrix}$ $\mathbf{k} = \begin{bmatrix} 5 \\ -12 \end{bmatrix}$

a) Find the magnitude of vector **j**.

b) Find the magnitude of vector **k**.

5) O is the point (0, 0) and P is (6, 8).

Find the value of $|\overrightarrow{OP}|$.

Estimate for the Mean

1) Sindy recorded the time, in minutes, that her train was late over 100 days.
Information about these times is shown in the table.

Time (t minutes)	Frequency		
$0 < t < 6$	15		
$6 < t < 12$	23		
$12 < t < 18$	28		
$18 < t < 24$	19		
$24 < t < 30$	15		

Calculate an estimate for the mean time that her train was late.
Give your answer to 1 decimal place.

2) The table shows some information about the heights (h cm) of 100 plants.

Height (h cm)	Frequency		
$120 < h < 130$	9		
$130 < h < 140$	18		
$140 < h < 150$	27		
$150 < h < 160$	31		
$160 < h < 170$	15		

a) Find the class interval in which the median lies.

b) Work out an estimate for the mean height of the plants.

3) The table gives information about the number of books sold in a shop during each of the last 30 weeks.

Number of books (n)	Frequency		
$0 < n < 40$	2		
$40 < n < 80$	6		
$80 < n < 120$	13		
$120 < n < 160$	6		
$160 < n \leqslant 200$	3		

Calculate an estimate for the mean number of books sold each week.

Give your answer correct to 1 decimal place.

Harder Tree Diagrams

1) There are 5 red pens, 3 blue pens and 2 green pens in a box.
Jerry takes at random a pen from the box and gives the pen to his friend.
Jerry then takes at random another pen from the box.
Work out the probability that both pens are the same colour.

2) There are 3 red sweets, 2 blue sweets and 4 green sweets in a bag.
Jack takes a sweet at random.
He eats the sweet.
He then takes another sweet at random.

Work out the probability that both sweets are the same colour.

3) There are 13 buttons in a bag.
9 buttons are white.
4 buttons are black.
Carol takes a button at random from the bag, and keeps it.
She now takes another button from the bag.

Work out the probability that Carol takes a button of each colour.

Harder Tree Diagrams

1) A bag contains 7 green and 3 yellow balls.
A ball is taken from the bag at random and not replaced.
Another ball is taken from the bag at random.

a) Draw a tree diagram to show all the possibilities.
b) What is the probability that both balls are different colours?

2) A box contains 5 red counters and 3 blue counters.
A counter is taken from the box at random and not replaced.
Another counter is taken at random.

a) Draw a tree diagram to show all the possibilities.
b) What is the probability of choosing at least one blue counter?
c) What is the probability of choosing two counters of the same colour?
d) What is the probability of choosing two counters of different colours?

3) A box contains 4 red counters and 3 blue counters.
A counter is taken from the box at random and not replaced.
A second counter is taken from the box at random and not replaced.
A third counter is taken from the box.

a) Draw a tree diagram to show all the possibilities.
b) What is the probability that all three counters are the same colour?
c) What is the probability that exactly two of the counters are red?

Harder Tree Diagrams

1) Sara has two boxes.
There are 6 black and 4 white counters in box A.
There are 7 black and 3 white counters in box B.

Sara takes at random a counter from box A and puts it in box B.
She then takes at random a counter from box B and puts it in box A.

a)

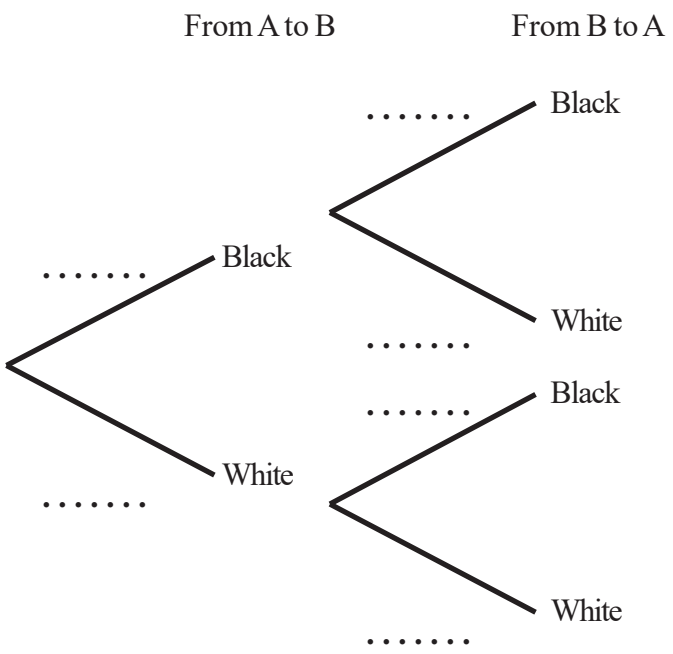

Complete the probability tree diagram.

b) Find the probability that after Sara has put the counters from box B into box A there will still be 6 black counters and 4 white counters in box A.

Probability Using Venn Diagrams

1) In a class of 30 students, all of them have brothers or sisters or both.

19 have a brother.

16 have a sister.

a)

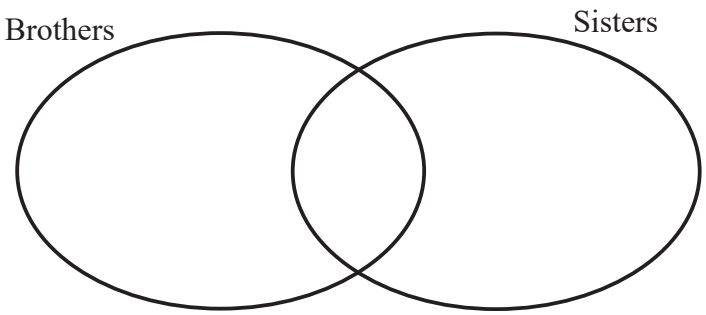

Complete the Venn diagram.

b) Find the probability that a student in the class has a brother and a sister.

c) If it is known that a student has a sister, what is the probability that they also have a brother?

2) A cafeteria serves only main courses and desserts. Some people just have a main, some have just a dessert and some have both.

One day, 65% of the customers had a main course and 90% had a dessert.

a) Show this information on a Venn diagram.

b) What is the probability that a customer had a main course and a dessert?

c) If it is known that a customer had a dessert, what is the probability that they also had a main course?

Interquartile Range

1) Find the median, quartiles and interquartile range for each data set.

a) 2 5 5 6 6 7 7 9 10 10 10 M: LQ: UQ: IQR:

b) 7 8 8 8 9 9 11 14 15 16 18 M: LQ: UQ: IQR:

c) 11 11 15 18 19 23 24 M: LQ: UQ: IQR:

d) 1.1 1.2 1.3 1.5 1.5 1.6 1.9 M: LQ: UQ: IQR:

2) Find the median, quartiles and interquartile range for each data set.

a) 3 5 1 4 5 3 3 4 3 1 5

b) 4 13 8 8 5 8 7

c) 6 7 14 17 19 16 5 20 21 20 16 6 17 8 18

d) 4.1 1.4 6.1 3.3 1.5 5.2 4.5 7.2 5.8 3.9 4.8

3) Find the median, quartiles and interquartile range for each data set.

a) 2 5 5 6 8 10

b) 13 11 9 12 13 14 9 15 10

c) 15 12 21 15 14 19 19 17

d) 2.6 1.9 2.2 2.7 2.4 2.3 2.1 1.8 2.7 2.1 2.4 2.1

4) The time, in minutes, taken by a group of students to complete a puzzle are shown.

Andy	Ella	Ty	Luke	Ollie	Chloe	Emma	Karen	Scott	Gareth
16	9	12	17	13	11	8	17	11	14

Find the interquartile range of the times.

5) The data in the table shows the tries scored by a rugby team at each game in a season.

Game	1	2	3	4	5	6	7	8
Tries	3	0	2	5	5	0	1	3

Calculate the interquartile range of the number of tries scored.

Cumulative Frequency

The heights of 80 plants were measured and can be seen in the table, below.

Height (h cm)	Frequency
$0 < h \leqslant 10$	2
$10 < h \leqslant 20$	5
$20 < h \leqslant 30$	19
$30 < h \leqslant 40$	38
$40 < h \leqslant 50$	13
$50 < h \leqslant 60$	3

a) Complete the cumulative frequency table for the plants.

Height (h cm)	Cumulative Frequency
$0 < h \leqslant 10$	2
$0 < h \leqslant 20$	
$0 < h \leqslant 30$	
$0 < h \leqslant 40$	
$0 < h \leqslant 50$	
$0 < h \leqslant 60$	

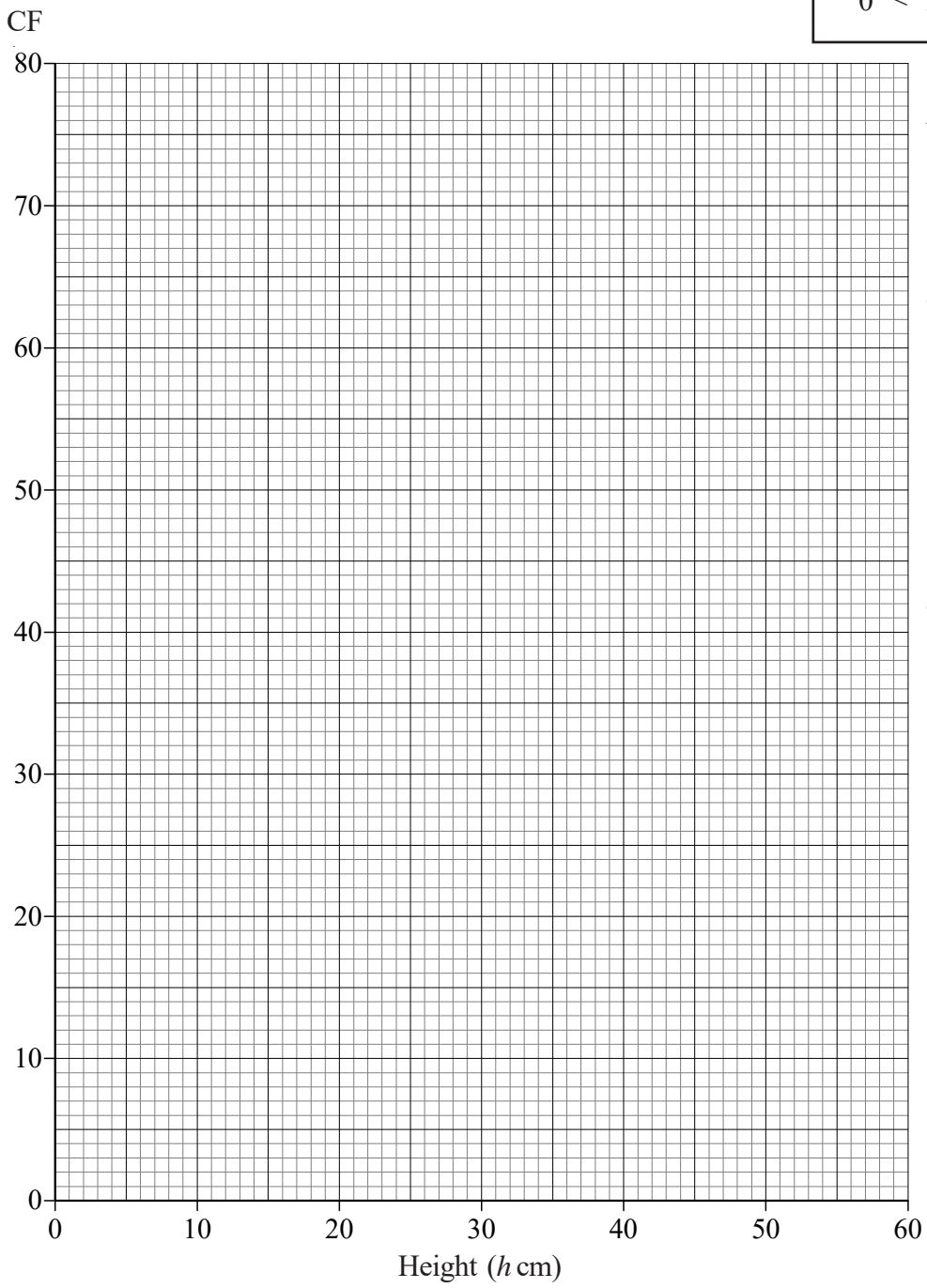

b) Draw a cumulative frequency graph for your table.

c) Use your graph to find an estimate for

(i) the median height of a plant.

(ii) the interquartile range of the heights of the plants.

d) Use your graph to estimate how many plants had a height that was greater than 45cm.

Cumulative Frequency

The table shows information about the amount spent by 100 customers in a supermarket.

Amount spent (£n)	Frequency
$0 < n \leqslant 20$	17
$20 < n \leqslant 40$	23
$40 < n \leqslant 60$	36
$60 < n \leqslant 80$	14
$80 < n \leqslant 100$	8
$100 < n \leqslant 120$	2

a) Complete the cumulative frequency table for this information.

Amount spent (£n)	Cumulative frequency
$0 < n \leqslant 20$	17
$0 < n \leqslant 40$	
$0 < n \leqslant 60$	
$0 < n \leqslant 80$	
$0 < n \leqslant 100$	
$0 < n \leqslant 120$	

b)

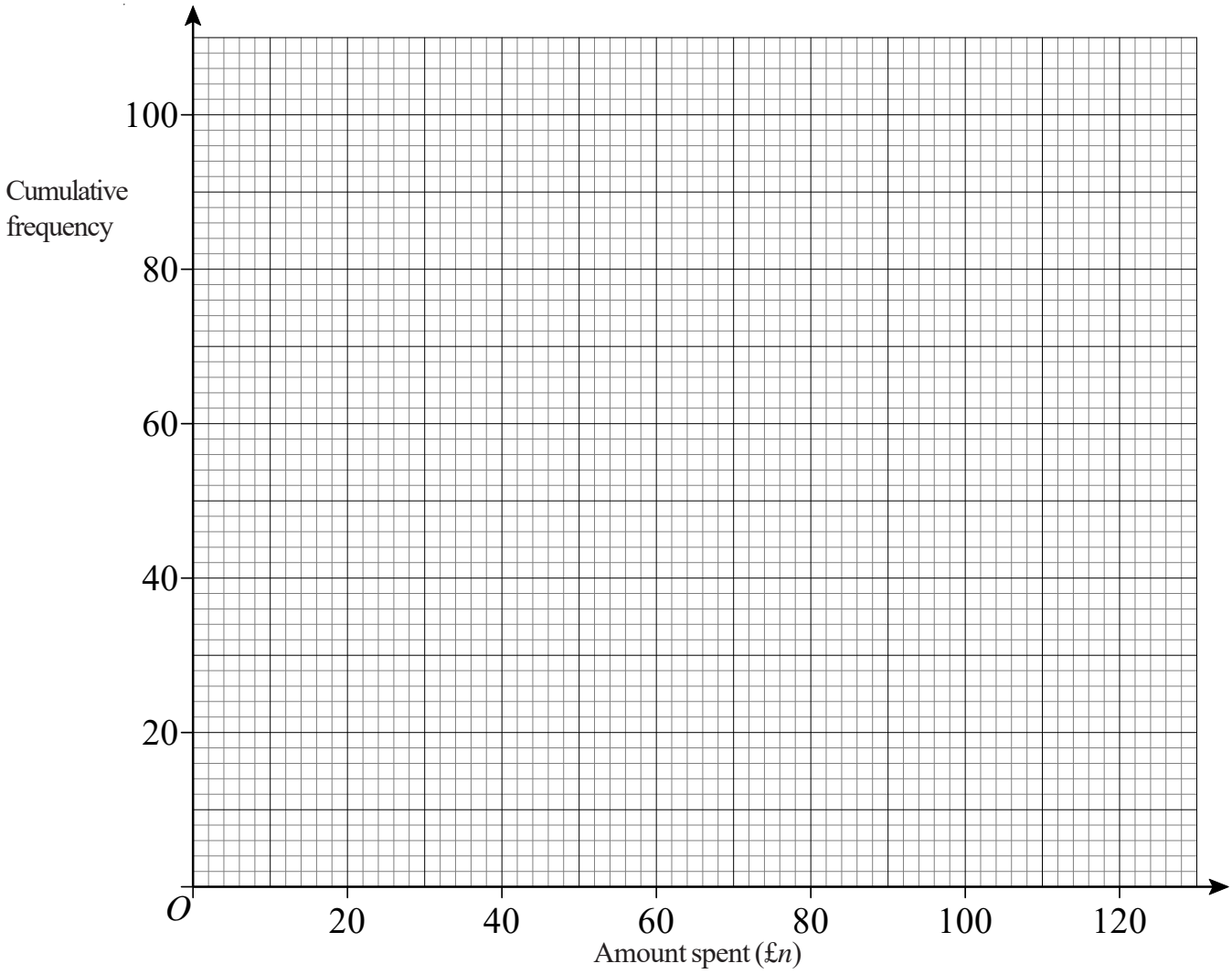

On the grid, draw a cumulative frequency graph for your table.

c) Use your graph to find an estimate for the median amount spent.

d) Use your graph to find an estimate for the interquartile range of the amount of money spent.

Cumulative Frequency

Fred did a survey about the amount of money spent by 120 men at Christmas.
The cumulative frequency table gives some information about the amounts of money spent by the 120 men.

Amount (£A) spent	Cumulative frequency
$0 < A < 100$	12
$0 < A < 150$	26
$0 < A < 200$	42
$0 < A < 250$	64
$0 < A < 300$	93
$0 < A < 350$	112
$0 < A < 400$	120

a) On the grid, draw a cumulative frequency diagram.

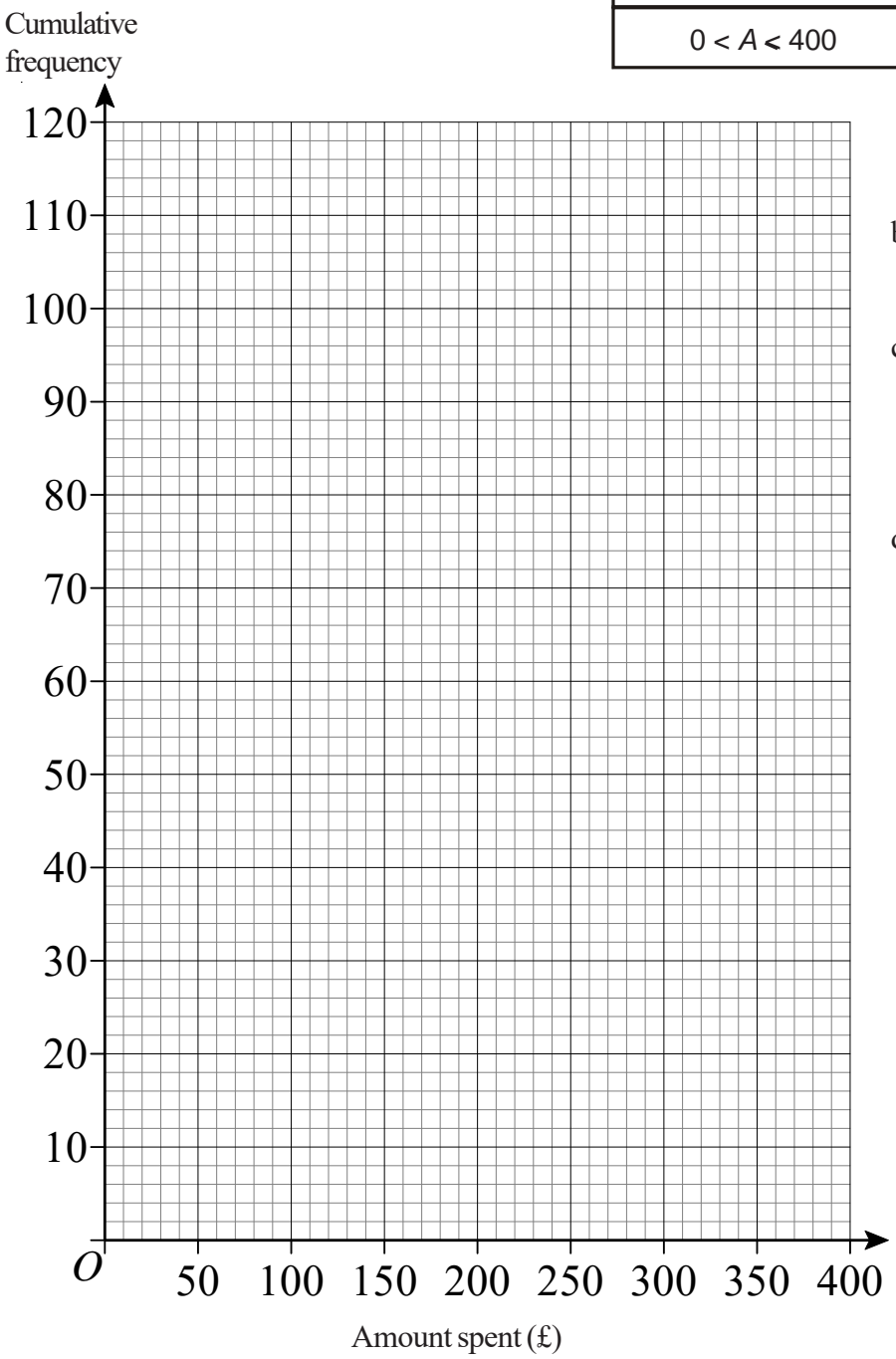

b) Use your cumulative frequency diagram to estimate the median.

c) Use your cumulative frequency diagram to estimate the interquartile range of the amount of money spent.

d) Use your cumulative frequency diagram to estimate the number of men who spent more than £330.

Cumulative Frequency

The table gives some information about the delay, in minutes, of 80 trains.

a) Complete the cumulative frequency table.

Delay (n minutes)	Frequency
$0 < n \leqslant 20$	16
$20 < n \leqslant 30$	27
$30 < n \leqslant 40$	22
$40 < n \leqslant 50$	10
$50 < n \leqslant 60$	5

Delay (n minutes)	Cumulative Frequency
$0 < n \leqslant 20$	
$0 < n \leqslant 30$	
$0 < n \leqslant 40$	
$0 < n \leqslant 50$	
$0 < n \leqslant 60$	

b)

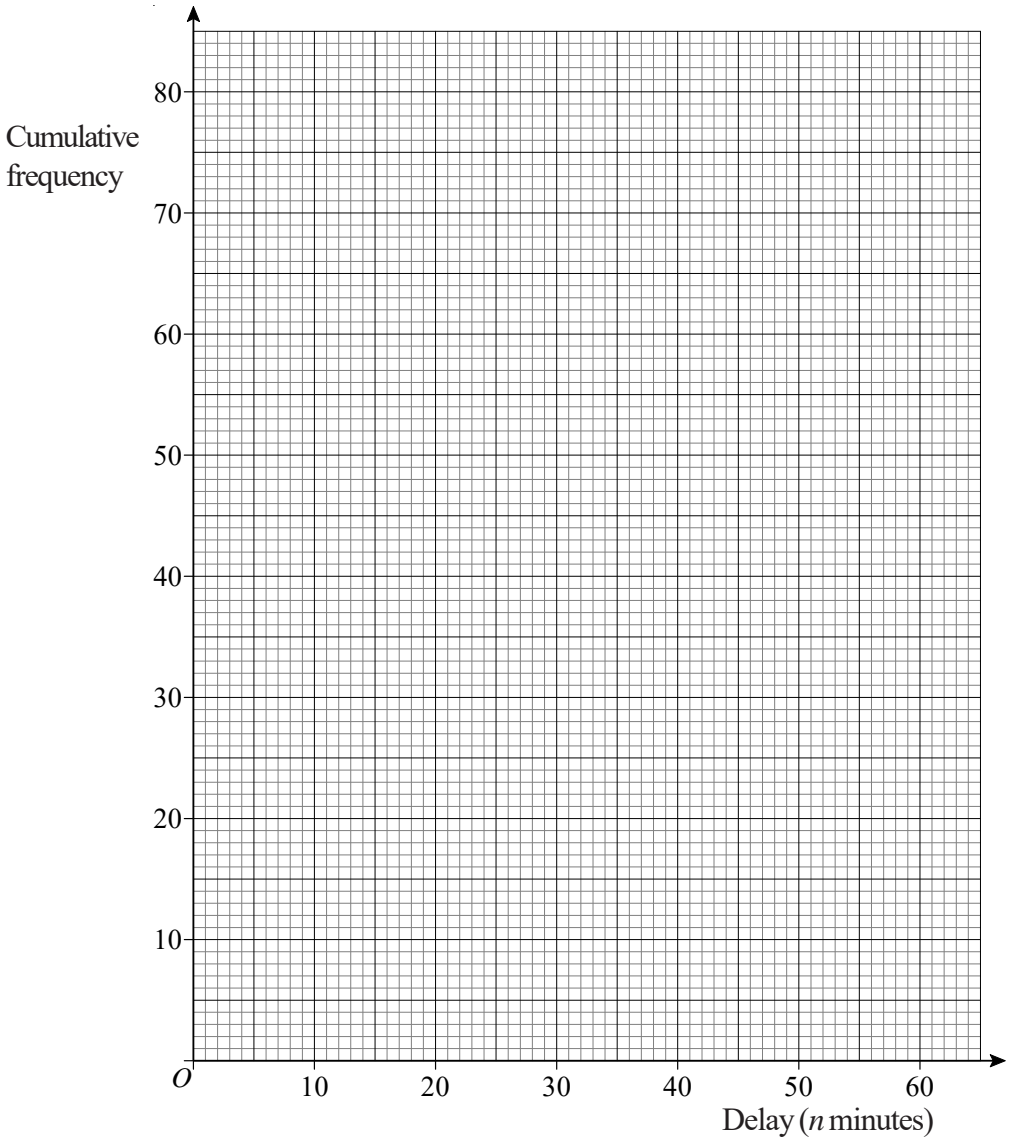

On the grid below, draw a cumulative frequency graph for your table.

c) Use your graph to find an estimate for

(i) the median delay.

(ii) the interquartile range of the delays.

(iii) the number of trains delayed for more than 53 minutes.

Cumulative Frequency

There are 100 teachers at Sam's school.
Sam found out the age of each teacher.
The table gives information about her results.

Age (A years)	Frequency
$20 < A < 30$	25
$30 < A < 40$	36
$40 < A < 50$	22
$50 < A < 60$	11
$60 < A < 70$	6

a) Complete the cumulative frequency table

Age (A years)	Cumulative Frequency
$20 < A < 30$	25
$20 < A < 40$	
$20 < A < 50$	
$20 < A < 60$	
$20 < A < 70$	

b)

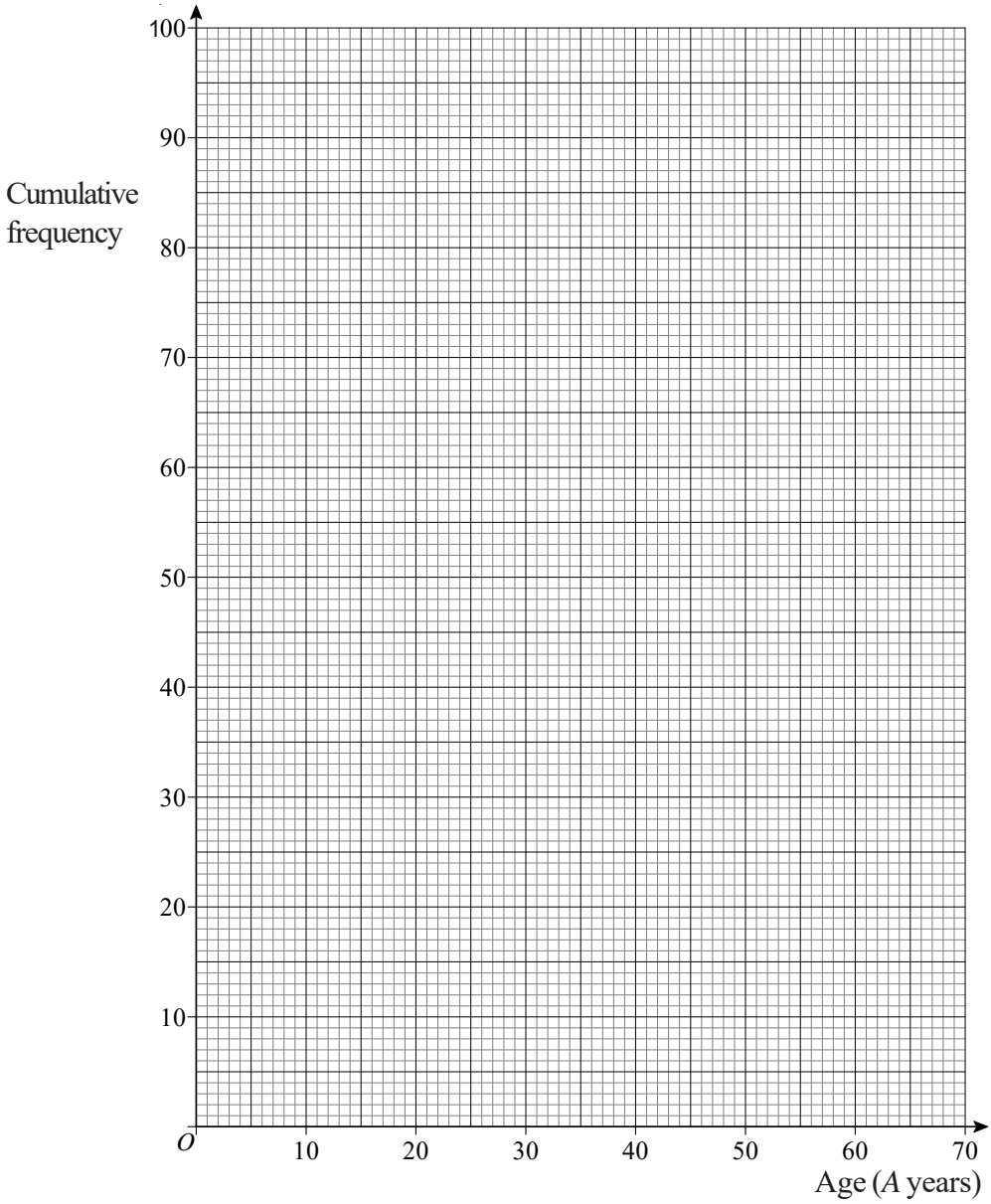

On the grid, draw a cumulative frequency graph for your table.

c) Use your graph to find an estimate for the median age.

d) Use your graph to find an estimate for the number of these teachers who are **older** than 56 years old.

Cumulative Frequency

This table shows information about the time, m minutes, it takes to show each of 120 films.

Time (m minutes)	Frequency
$70 < m \leq 80$	3
$80 < m \leq 90$	13
$90 < m \leq 100$	34
$100 < m \leq 110$	32
$110 < m \leq 120$	26
$120 < m \leq 130$	12

a) Write down the modal class interval.

b) Complete this cumulative frequency table.

Time (m minutes)	Cumulative frequency
$70 < m \leq 80$	3
$70 < m \leq 90$	
$70 < m \leq 100$	
$70 < m \leq 110$	
$70 < m \leq 120$	
$70 < m \leq 130$	

c)

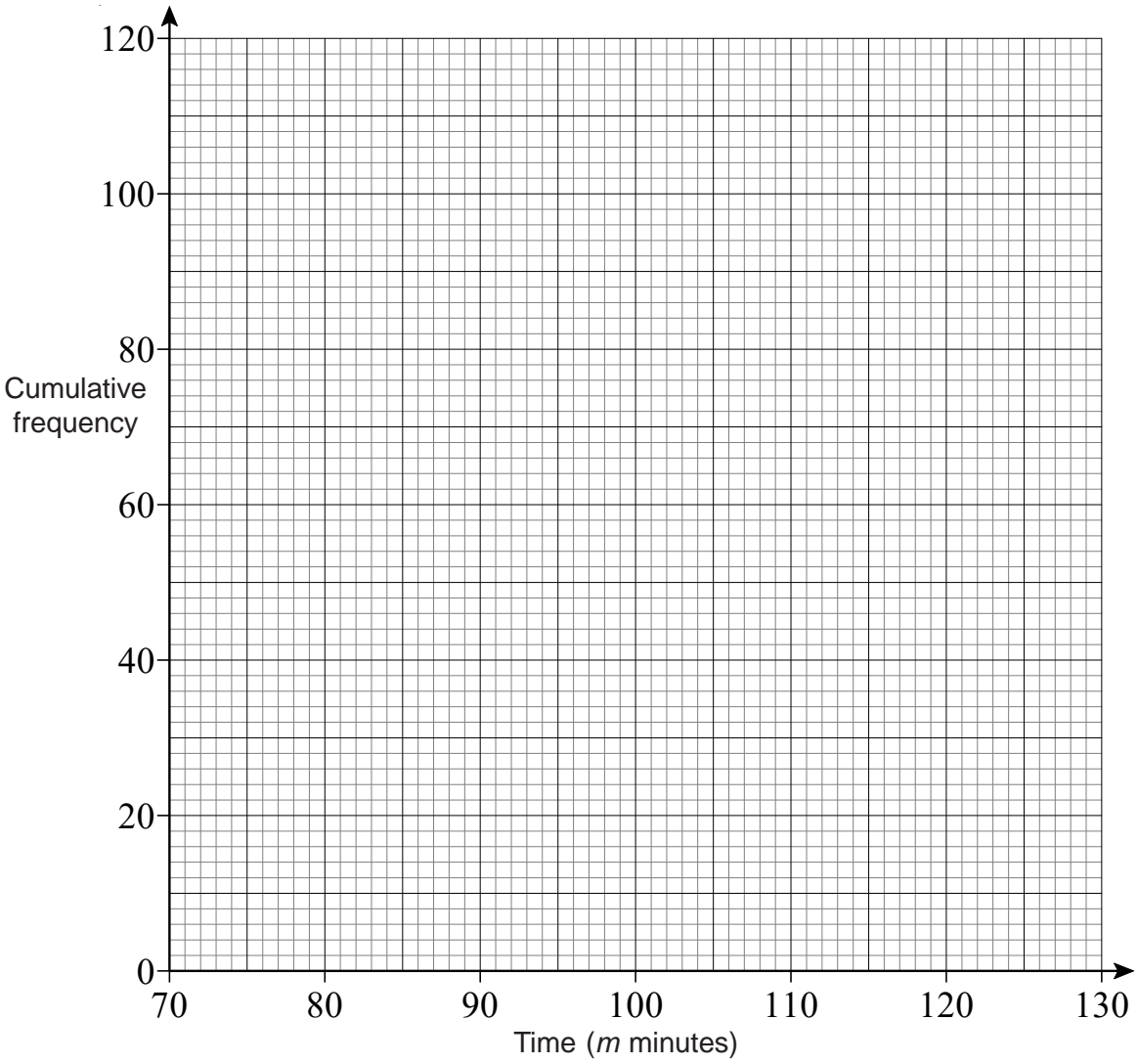

On the grid, draw a cumulative frequency graph for your cumulative frequency table.

d) Use your graph to find an estimate for the median.

e) Use your graph to find an estimate for the interquartile range of times.

f) Use your graph to find an estimate for the number of films which take longer than 115 minutes to show.

Fractional Indices

1) Simplify the following:

a) $y^4 \times y^5$

b) $x^2 \times x^6$

c) $(p^4)^5$

d) $(x^3)^2$

e) $(x^4)^{-2}$

f) $(x^{-3})^{-5}$

g) $x^7 \div x^2$

h) $\dfrac{t^5}{t^3}$

2) Work out the value of the following, leaving your answer in fraction form when necessary

a) 5^0

b) 4^{-2}

c) 5^{-3}

d) $49^{\frac{1}{2}}$

e) $8^{\frac{1}{3}}$

f) $32^{\frac{2}{5}}$

g) $16^{-\frac{1}{2}}$

h) $27^{-\frac{1}{3}}$

i) $64^{-\frac{2}{3}}$

3) $5\sqrt{5}$ can be written in the form 5^n.

Calculate the value of n.

4) $2\sqrt{8}$ can be written in the form 2^n.

Calculate the value of n.

5) $a = 2^x$, $b = 2^y$

Express in terms of a and b

(i) 2^{x+y}

(ii) 2^{2x}

(iii) 2^{x+2y}

Recurring Decimals - Proof

1) a) Convert the recurring decimal $0.\dot{3}\dot{6}$ to a fraction in its simplest form.

b) Prove that the recurring decimal $0.\dot{7}\dot{2} = \frac{8}{11}$

2) a) Change $\frac{4}{9}$ to a decimal.

b) Prove that the recurring decimal $0.\dot{5}\dot{7} = \frac{19}{33}$

3) a) Change $\frac{3}{11}$ to a decimal.

b) Prove that the recurring decimal $0.\dot{4}\dot{5} = \frac{15}{33}$

4) a) Change $\frac{1}{6}$ to a decimal.

b) Prove that the recurring decimal $0.\dot{1}3\dot{5} = \frac{5}{37}$

5) a) Convert the recurring decimal $0.\dot{2}6\dot{1}$ to a fraction in its simplest form.

b) Prove that the recurring decimal $0.2\dot{7} = \frac{5}{18}$

6) a) Convert the recurring decimal $5.\dot{2}$ to a fraction in its simplest form.

b) Prove that the recurring decimal $0.1\dot{3}\dot{6} = \frac{3}{22}$

Direct and Inverse Proportion

1) M is directly proportional to L^3.

When $L = 2$, $M = 160$

Find the value of M when $L = 3$

2) y is directly proportional to x.

When $x = 500$, $y = 10$

a) Find a formula for y in terms of x.

b) Calculate the value of y when $x = 350$

3) D is proportional to S^2.

$D = 900$ when $S = 20$

Calculate the value of D when $S = 25$

4) P is inversely proportional to V.

When $V = 8$, $P = 6$

a) Find a formula for P in terms of V.

b) Calculate the value of P when $V = 2$

5) The time, T seconds, for a hot sphere to cool is proportional to the square root of the surface area, A m^2, of the sphere.

When $A = 100$, $T = 30$.

Find the value of T when $A = 60$.
Give your answer correct to 3 significant figures.

Direct and Inverse Proportion

1) x is directly proportional to y.
When $x = 21$, then $y = 3$.

a) Express x in terms of y.

b) Find the value of x when y is equal to 10.

2) a is inversely proportional to b.
When $a = 12$, then $b = 4$.

a) Find a formula for a in terms of b.

b) Find the value of a when b is equal to 8.

c) Find the value of b when a is equal to 4.

3) The variables u and v are in inverse proportion to one another.
When $u = 3$, then $v = 8$.

Find the value of u when $v = 12$.

4) p is directly proportional to the square of q.
$p = 75$ when $q = 5$

a) Express p in terms of q.

b) Work out the value of p when $q = 7$.

c) Work out the positive value of q when $p = 27$.

5) y is directly proportional to x^2.
When $x = 3$, then $y = 36$.

a) Express y in terms of x.

z is inversely proportional to x.
When $x = 4$, $z = 2$.

b) Show that $z = c\,y^n$, where c and n are numbers and $c > 0$.
You must find the values of c and n.

Rearranging Difficult Formulae

1) Make c the subject of the formula.

$v = 2a + 3b + c$

2) Make t the subject of the formula.

$A = \pi t + 5t$

3) Make s the subject of the formula.

$R = 3s + \pi s + 2t$

4) $k = \dfrac{l}{m - l}$

a) Make l the subject of the formula.

b) Make m the subject of the formula.

5) $A = \dfrac{k(x+5)}{3}$

Make x the subject of the formula.

6) $R = \dfrac{u + v^2}{u + v}$

Make u the subject of the formula.

7) $\dfrac{3x+2}{5} = \dfrac{y}{10+y}$

Make y the subject of the formula.

8) $\sqrt{\dfrac{a-3}{5}} = 4b$

Rearrange this formula to give a in terms of b.

9) $S = 2\pi d\sqrt{h^2 + d^2}$

Rearrange this formula to make h the subject.

Solving Quadratics with the Formula

1) Solve the equation $x^2 + 4x + 1 = 0$
Give your answers correct to 3 decimal places.

2) Solve the equation $x^2 + 8x + 6 = 0$
Give your answers correct to 3 significant figures.

3) Solve the equation $x^2 - 3x - 2 = 0$
Give your answers correct to 3 significant figures.

4) Solve the equation $x^2 - 7x + 2 = 0$
Give your answers correct to 3 significant figures.

5) Solve the equation $2x^2 + 6x - 1 = 0$
Give your answers correct to 3 significant figures.

6) Solve the equation $3x^2 - 2x - 20 = 0$
Give your answers correct to 3 significant figures.

7) Solve the equation $x^2 - 14x - 161.25 = 0$

8) Solve the equation $17x^2 - 92x - 206 = 0$
Give your answers correct to 3 significant figures.

9) $x^2 + 10x = 300$
Find the positive value of x.
Give your answer correct to 3 significant figures.

10) $(x + 2)(x - 3) = 1$

a) Show that $x^2 - x - 7 = 0$

b) Solve the equation $x^2 - x - 7 = 0$

Give your answers correct to 3 significant figures.

Factorising Hard Quadratics

1) Factorise the following:

a) $2x^2 + 7x + 3$

b) $3x^2 + 5x - 2$

c) $6x^2 - 11x + 3$

d) $8x^2 + 10x + 3$

e) $6x^2 - 7x - 20$

f) $4x^2 - 4x - 15$

2) Solve the following:

a) $5x^2 + 9x - 2 = 0$

b) $6x^2 + 5x - 6 = 0$

c) $12x^2 + 25x + 7 = 0$

d) $8x^2 - 14x - 15 = 0$

e) $10x^2 - 43x - 30 = 5$

f) $4x^2 - 8x + 2 = 7$

Exponential Functions

1)

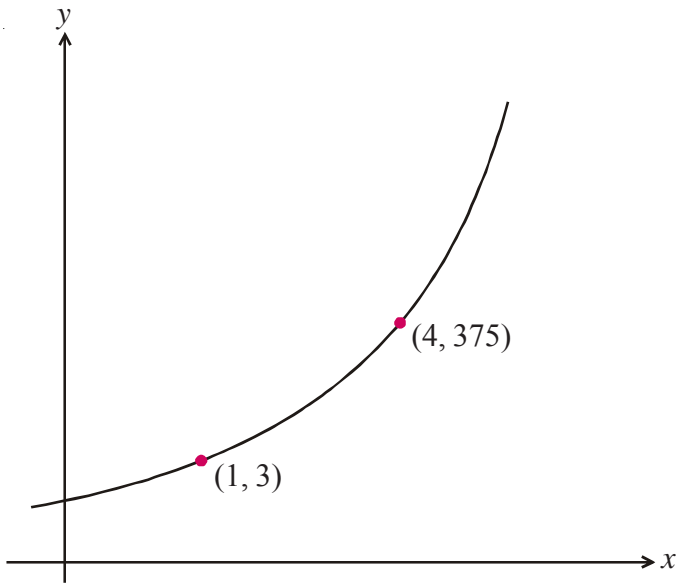

The sketch-graph shows a curve with equation $y = pq^x$.

The curve passes through the points (1, 3) and (4, 375).

Calculate the value of p and the value of q.

2)

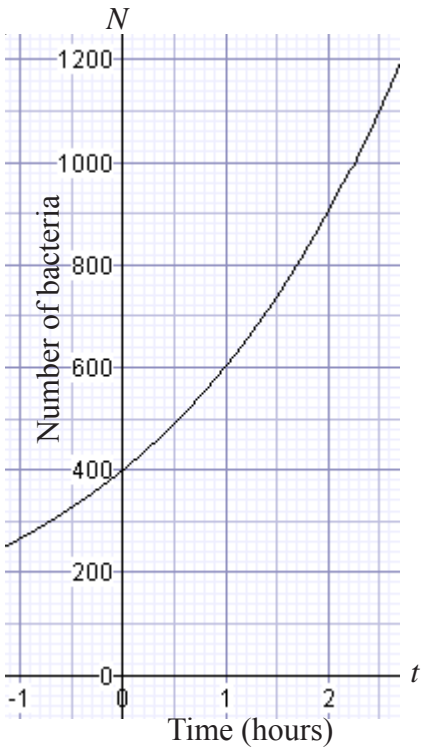

The graph shows the number of bacteria living in a petri dish.
The number N of bacteria at time t is given by the relation:

$$N = a \times b^t$$

The curve passes through the point (0, 400).

a) Use this information to show that $a = 400$.

The curve also passes through (2, 900).

b) Use this information to find the value of b.

c) Work out the number of bacteria in the dish at time $t = 3$.

Function Notation

1) Given that $f(x) = 3x - 1$, find the value of:

a) f(5) b) f(10) c) f(0)

2) Given that $f(x) = x^2 + 4$, find the value of:

a) f(1) b) f(5) c) f(–2)

3) Given that $f(x) = 2x + 7$ and $g(x) = x^2 - 1$, find the value of:

a) f(3) b) f(–1) c) g(2) d) g(7)

4) Given that $f(x) = \frac{x+5}{2}$ and $g(x) = 7 - x$, find the value of:

a) f(2) b) g(4) c) f(–3) d) g(–1)

5) $f(x) = 2x + 7$

The domain of f(x) is {–2, –1, 0, 1}.

Find the range of f(x).

6) $f(x) = 5(x + 1)$

The domain of f(x) is {1, 3, 5}.

Find the range of f(x).

7) $f(x) = x^2 - 1$ for all values of x.

Find the range of f(x).

8) $f(x) = \frac{10}{x+4}$

State the value of x that must be excluded in any domain of f.

9) $f(x) = \frac{1}{x-3}$

a) State the value of x that cannot be included in any domain of f.

b) Find the range of f.

10) $f(x) = \sqrt{4x - 1}$

Determine the domain of f.

Trigonometric Graphs

1)

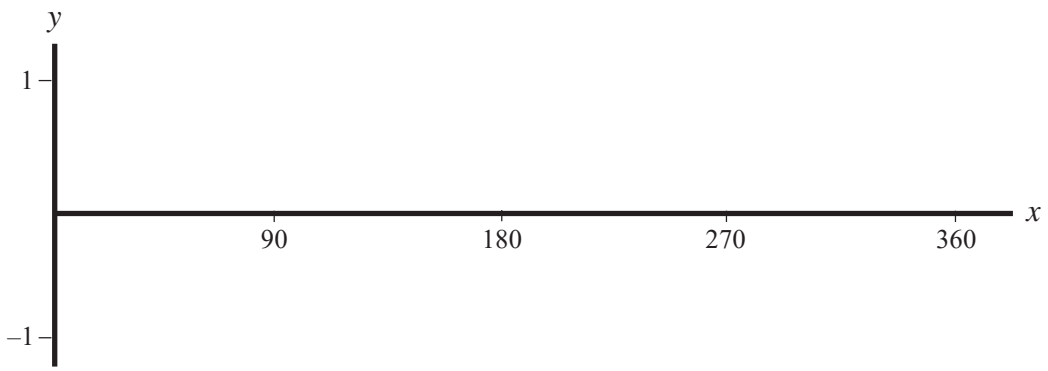

On the axes below below, draw a sketch-graph to show $y = \sin x$

Given that $\sin 30° = 0.5$, write down the value of:

(i) $\sin 150°$

(ii) $\sin 330°$

2)

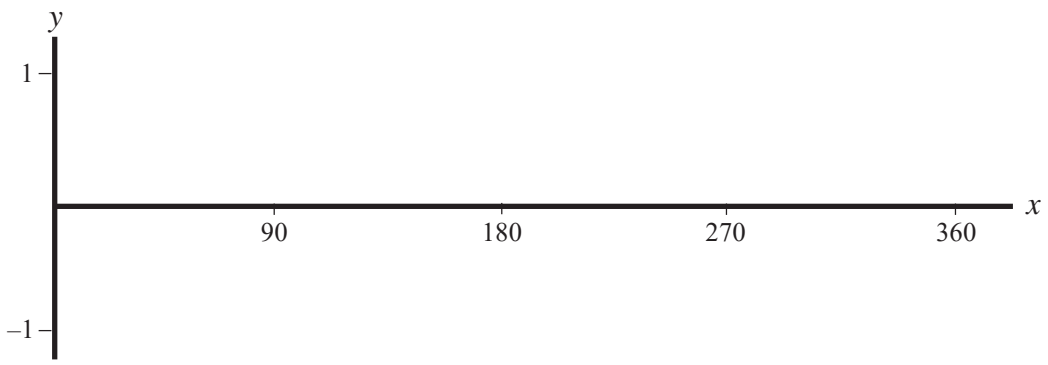

On the axes below, draw a sketch-graph to show $y = \cos x$

Given that $\cos 60° = 0.5$, write down the value of:

(i) $\cos 120°$

(ii) $\cos 240°$

Trigonometric Graphs

1)

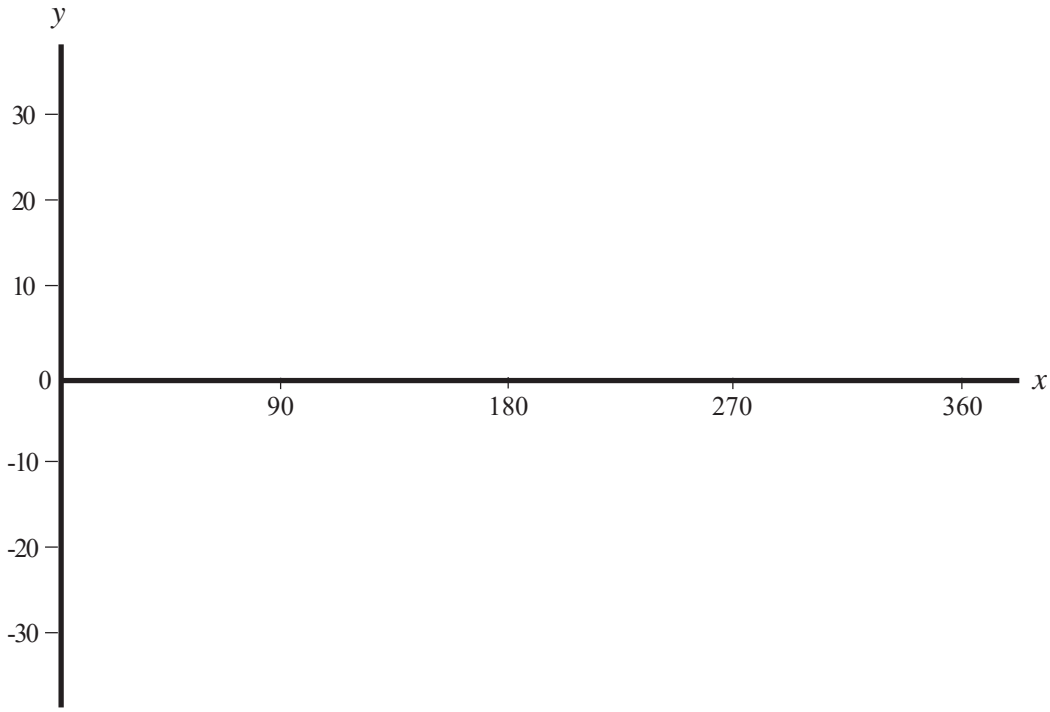

On the axes below, draw a sketch-graph to show $y = \tan x$

2)

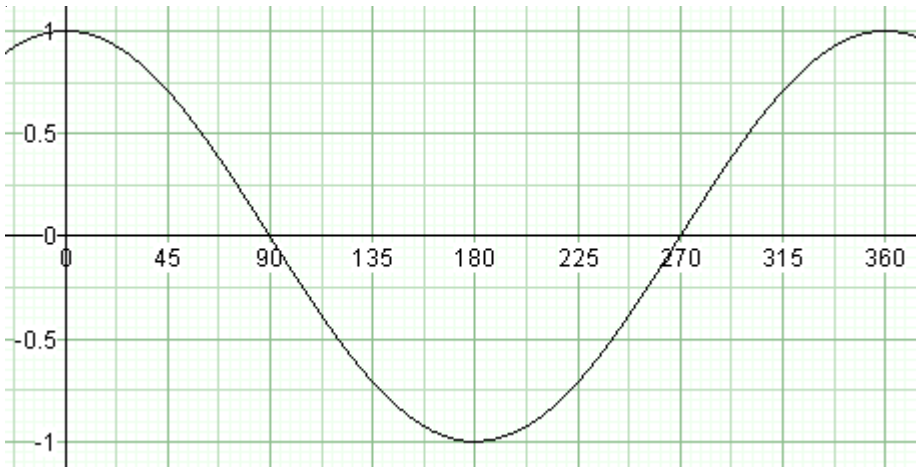

Here is the graph of the curve $y = \cos x$ for $0 \leqslant x \leqslant 360^\circ$.

a) Use the graph to solve $\cos x = 0.75$ for $0 \leqslant x \leqslant 360^\circ$

b) Use the graph to solve $\cos x = -0.75$ for $0 \leqslant x \leqslant 360^\circ$

Regions

1)

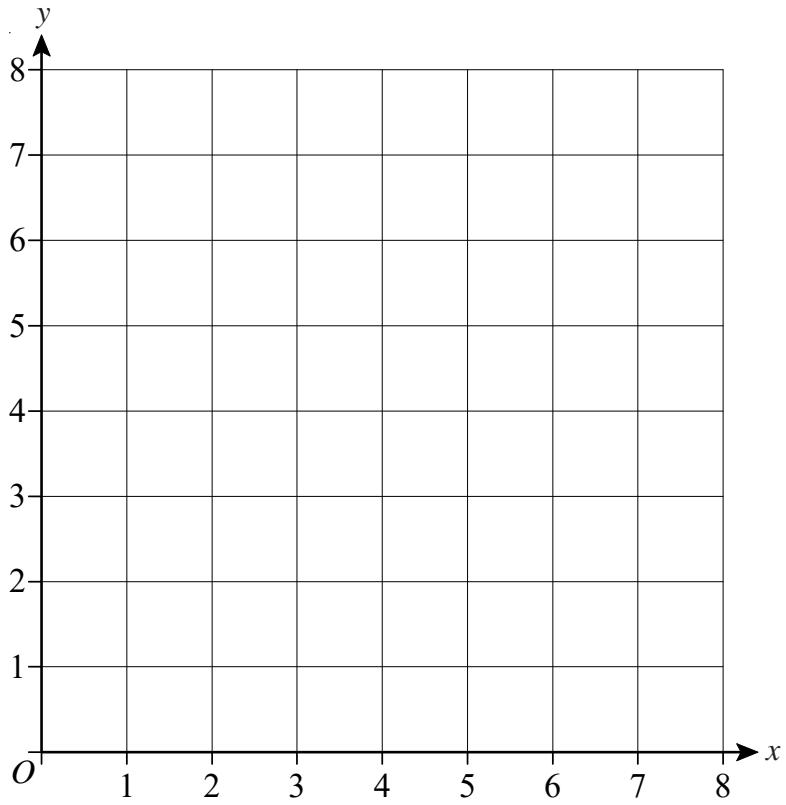

On the grid below, draw straight lines and use shading to show the region ***R*** that satisfies the inequalities $x \geqslant 1$ $y \geqslant x$ $x + y \leqslant 7$

2)

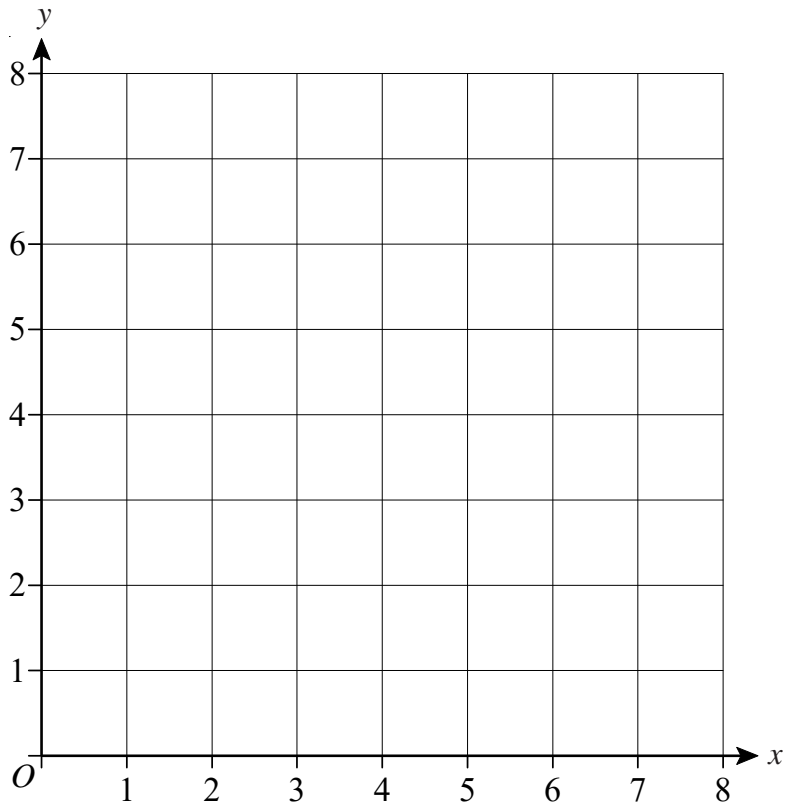

On the grid below, draw straight lines and use shading to show the region ***R*** that satisfies the inequalities $y \geqslant x + 1$ $y \leqslant 5$ $x \geqslant 1$

Differentiation - Introduction

1) Differentiate.

a) $y = 2x$ b) $y = x^3$ c) $y = 6$ d) $y = x^5$

2) For each of the following, find $\frac{dy}{dx}$.

a) $y = 7x^2$ b) $y = 2x^3$ c) $y = 0.5x^4$ d) $y = \frac{1}{4}x^8$

3) Differentiate the following with respect to x.

a) $y = 2x^9$ b) $y = -3x^5$ c) $y = 0.2x^{10}$ d) $y = -\frac{1}{2}x^{12}$

4) Find $\frac{dy}{dx}$ for each of the following.

a) $y = x^3 + x^2 - x$ b) $y = 5x^2 - 2x$ c) $y = 4x^2 + 3x - 2$

d) $y = 4x^3 + 6$ e) $y = x^4 - 3x^2$ f) $y = x^3 - 4x^5$

5) Find $\frac{dy}{dx}$ for each of the following.

a) $y = \frac{1}{2}x^4 + 3x^2$ b) $y = \frac{1}{2}x^6 + x^5 - \frac{1}{4}x^4$

c) $y = \frac{2}{3}x^3 + 5x^2 - 6x + 1$ d) $y = \frac{x^3 + 6x^2 + x}{3}$

6) Differentiate the following with respect to x.

a) $y = (x + 3)(x + 2)$ b) $y = (x - 1)(x - 4)$

c) $y = 4x^3(x^2 + 5)$ d) $y = (2x - 3)^2$

Similarity - Area and Volume

1)

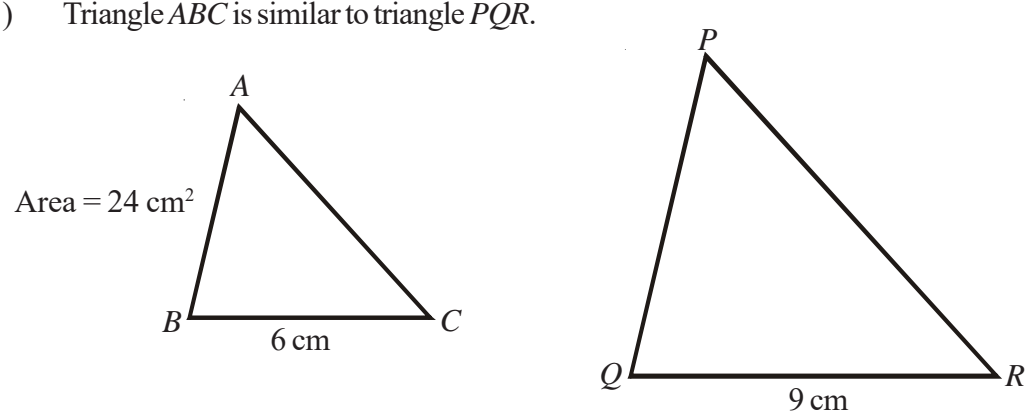

Triangle *ABC* is similar to triangle *PQR*.

The area of triangle *ABC* is 24 cm^2.

Calculate the area of triangle *PQR*.

2)

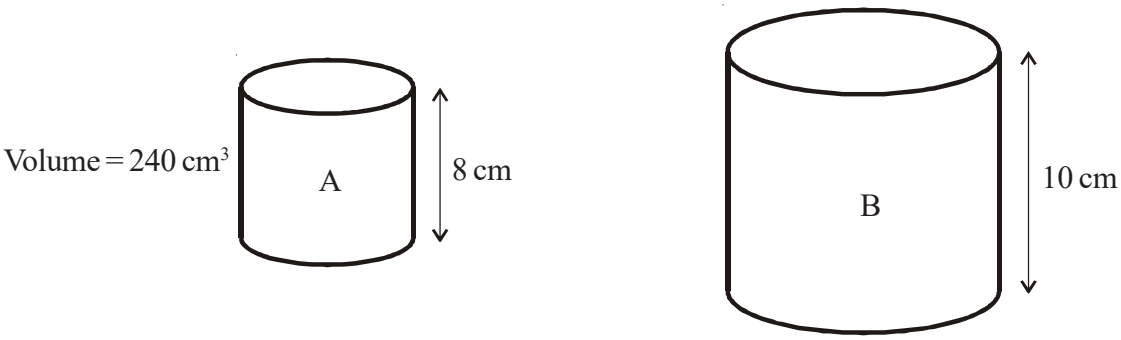

Cylinder A is mathematically similar to cylinder B.

The volume of cylinder A is 240 cm^3

Calculate the volume of cylinder B.

3) P and Q are two geometrically similar solid shapes.

The total surface area of shape P is 540 cm^2.
The total surface area of shape Q is 2160 cm^2.

The volume of shape P is 2700 cm^3.

Calculate the volume of shape Q.

The Sine Rule

1)

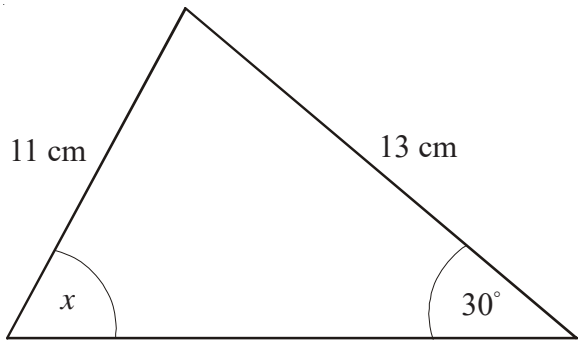

Work out the size of the angle marked x.
Give your answer correct to one decimal place.

2)

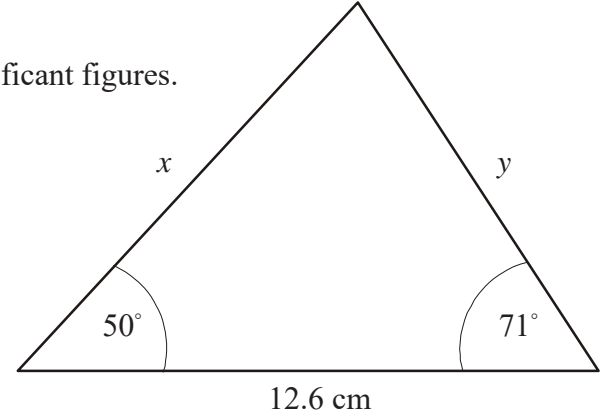

Find the missing lengths, x cm and y cm,
in this triangle.

Give your answers to 3 significant figures.

The Cosine Rule

1)

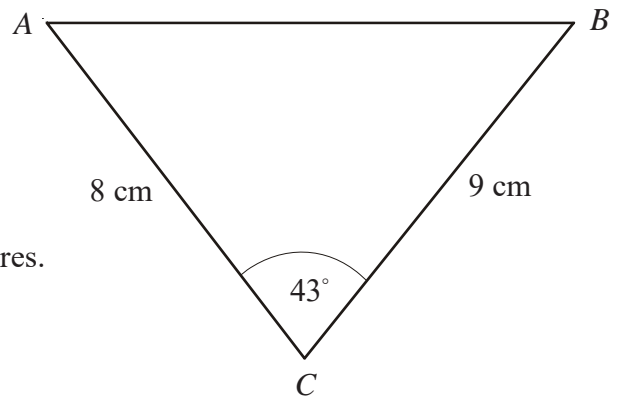

ABC is a triangle.
$AC = 8$ cm
$BC = 9$ cm
Angle $ACB = 43^\circ$

Calculate the length of AB.
Give your answer correct to 3 significant figures.

2)

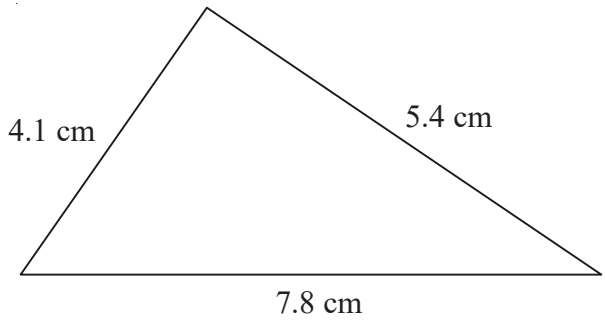

The lengths of the sides of a triangle are 4.1 cm, 5.4 cm and 7.8 cm.

Calculate the size of the largest angle of the triangle.
Give your answer correct to 1 decimal place.

3)

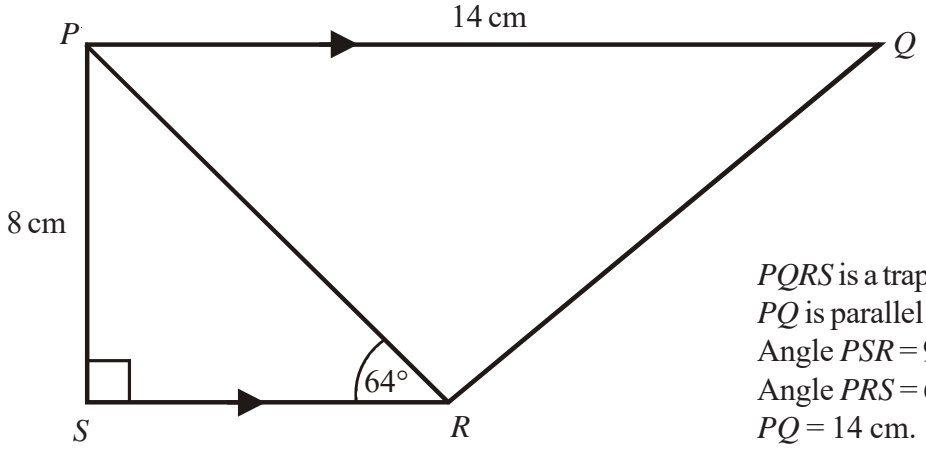

$PQRS$ is a trapezium.
PQ is parallel to SR.
Angle $PSR = 90°$
Angle $PRS = 64°$
$PQ = 14$ cm.
$PS = 8$ cm.

a) Work out the length of PR.
Give your answer correct to 3 significant figures.

b) Work out the length of QR.
Give your answer correct to 3 significant figures.

Area of a Triangle Using Sine

1)

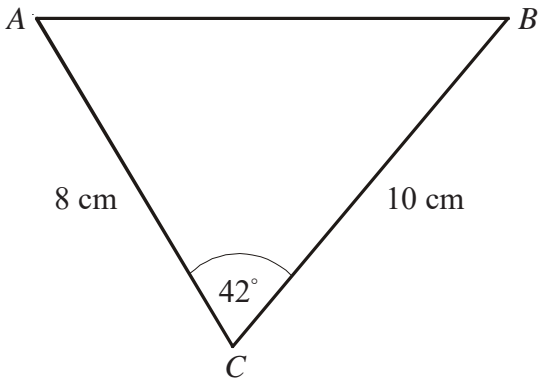

Diagram **NOT** accurately drawn.

ABC is a triangle.
AC = 8 cm.
BC = 10 cm
Angle *ACB* = 42°

Calculate the area of triangle *ABC*.
Give your answer correct to 3 significant figures.

2)

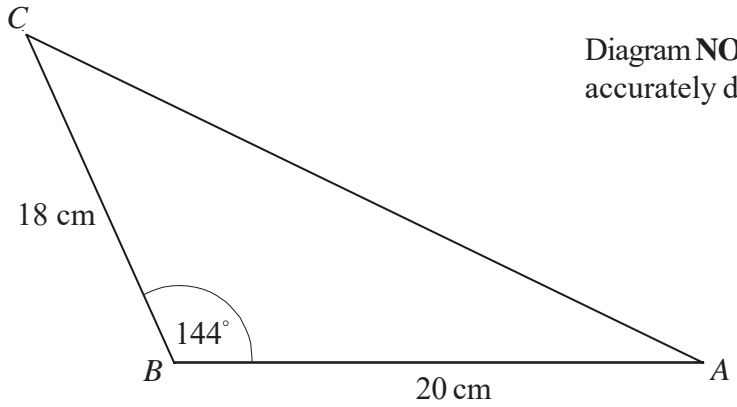

Diagram **NOT** accurately drawn.

ABC is a triangle.
AB = 20 cm.
BC = 18 cm
Angle *ABC* = 144°

Calculate the area of triangle *ABC*.
Give your answer correct to 3 significant figures.

3)

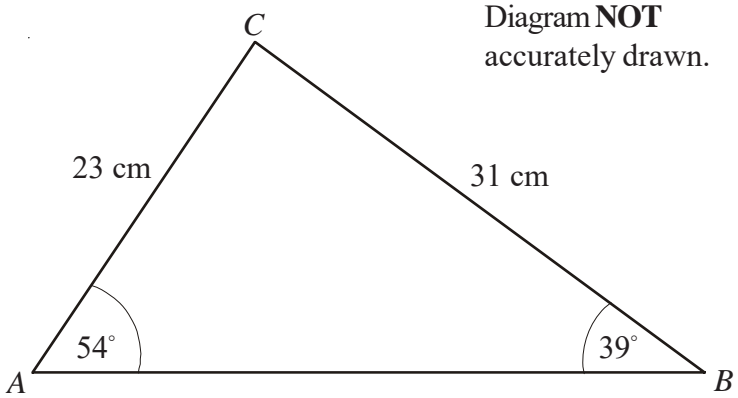

Diagram **NOT** accurately drawn.

ABC is a triangle.
AC = 23 cm.
BC = 31 cm
Angle *BAC* = 54°
Angle *ABC* = 39°

Calculate the area of triangle *ABC*.
Give your answer correct to 3 significant figures.

And and Or Probability Questions

1) Jordan designs a game for a school fair.
He has two 8-sided spinners.
The spinners are equally likely to land on each of their sides.

One spinner has 3 blue sides, 2 yellow sides and 3 white sides.
The other spinner has 2 blue sides, 2 green sides and 4 white sides.

Calculate the probability that the two spinners will land on the same colour.

2) The probability that it will snow in Paris on Christmas day is 0.06.

a) Work out the probability that it will snow in Paris on **both** Christmas day 2015 **and** Christmas day 2016.

b) Work out the probability that it will snow in Paris on **either** Christmas Day 2015 **or** Christmas Day 2016, but **not** on both.

3) A bag contains 2 black beads, 5 yellow beads and 3 red beads.
Natalie takes a bead at random from the bag, records its colour and replaces it.
She does this two more times.

Work out the probability that, of the three beads Natalie takes, exactly two are the same colour.

Histograms

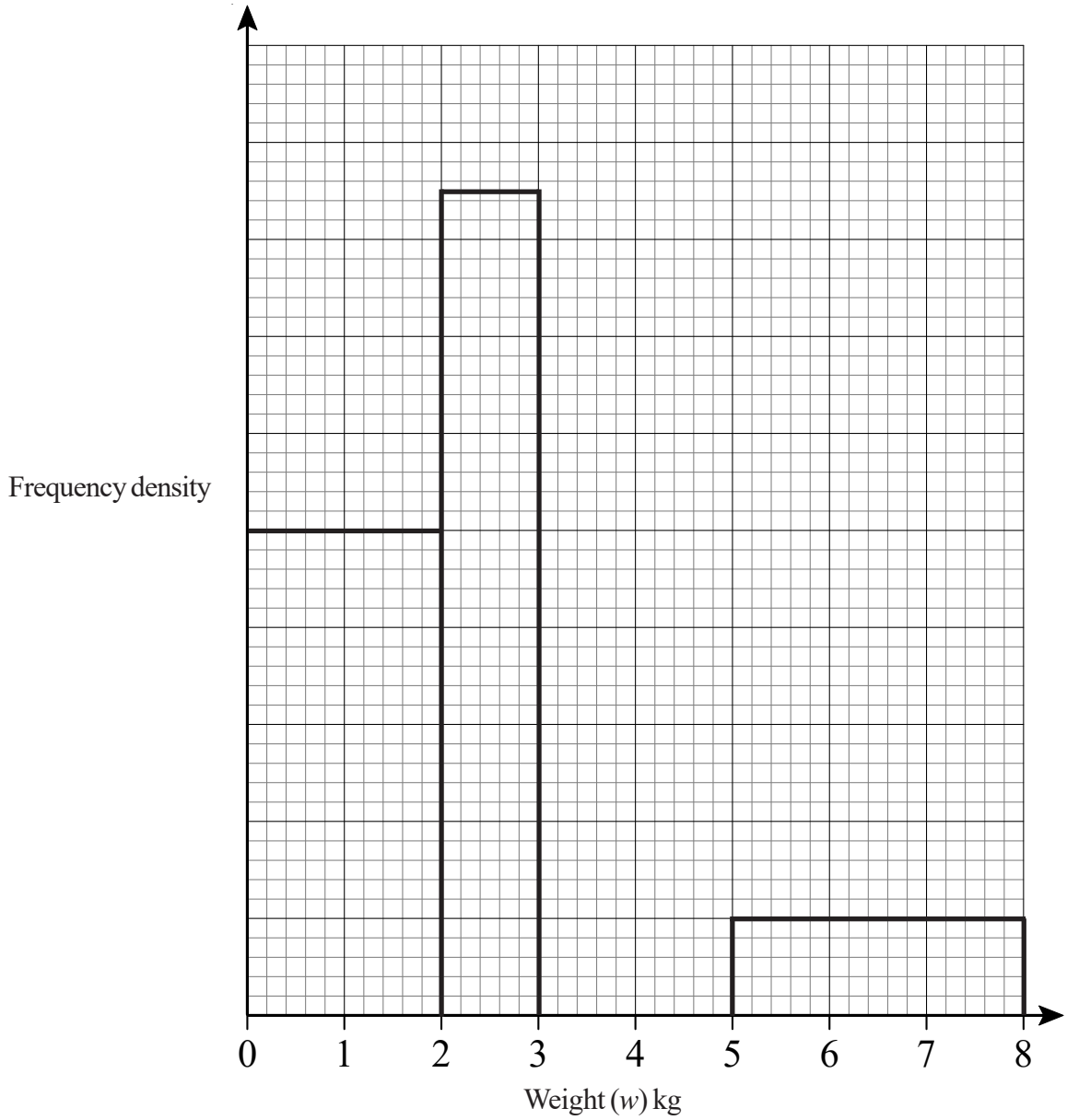

The table and histogram give some information about the weights of parcels received at a post office during one Thursday.

a) Use the histogram to complete the frequency table.

Weight (w) kg	Frequency
$0 < w \leqslant 2$	40
$2 < w \leqslant 3$	
$3 < w \leqslant 4$	24
$4 < w \leqslant 5$	18
$5 < w \leqslant 8$	

b) Use the table to complete the histogram.

Histograms

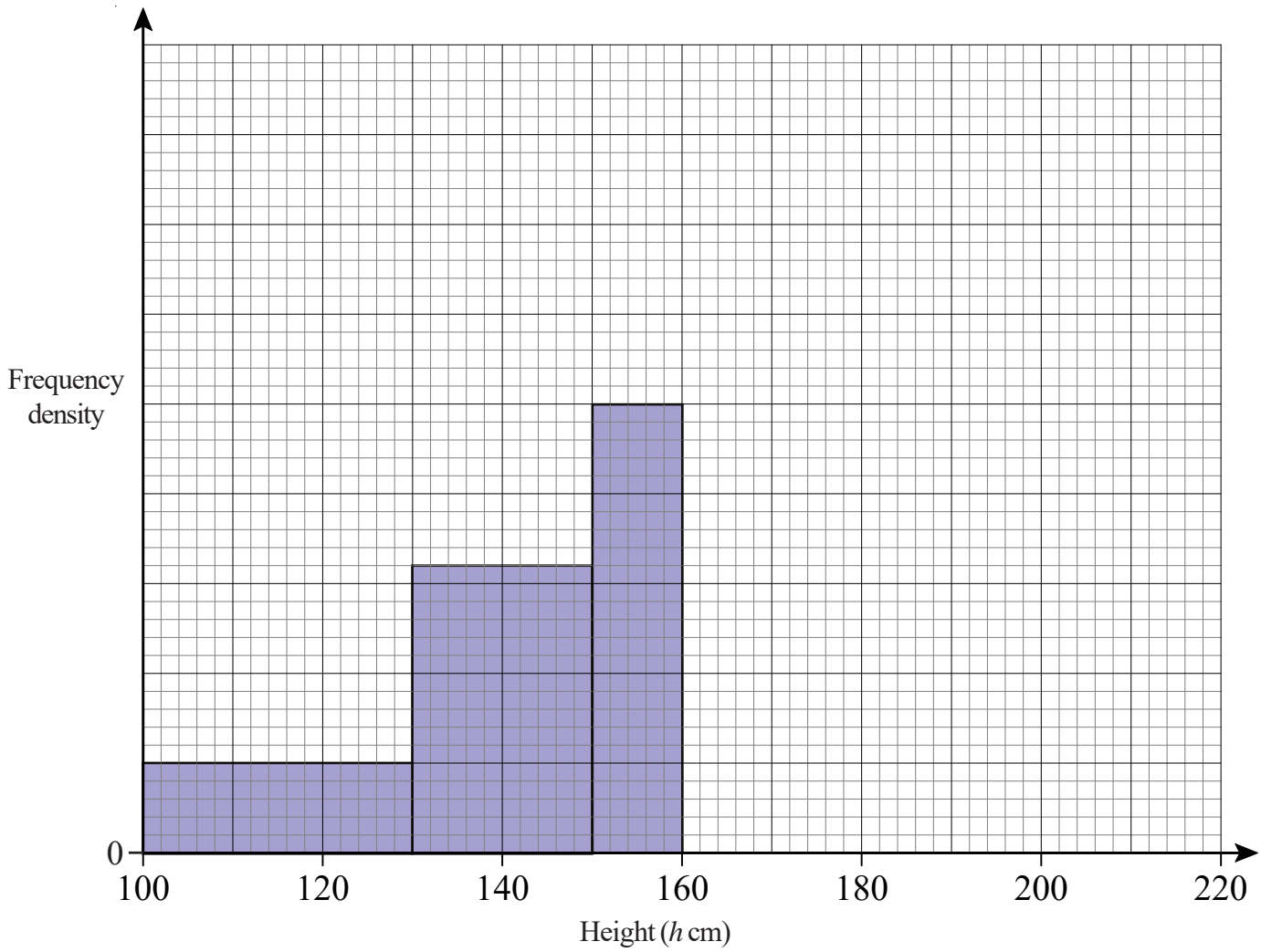

The incomplete table and histogram give some information about the heights (in cm) of some plants.

Height (h cm)	Frequency
$100 < h \leqslant 130$	30
$130 < h \leqslant 150$	
$150 < h \leqslant 160$	
$160 < h \leqslant 180$	40
$180 < h \leqslant 210$	18

a) Use the histogram to complete the table.

b) Use the table to complete the histogram.

Histograms

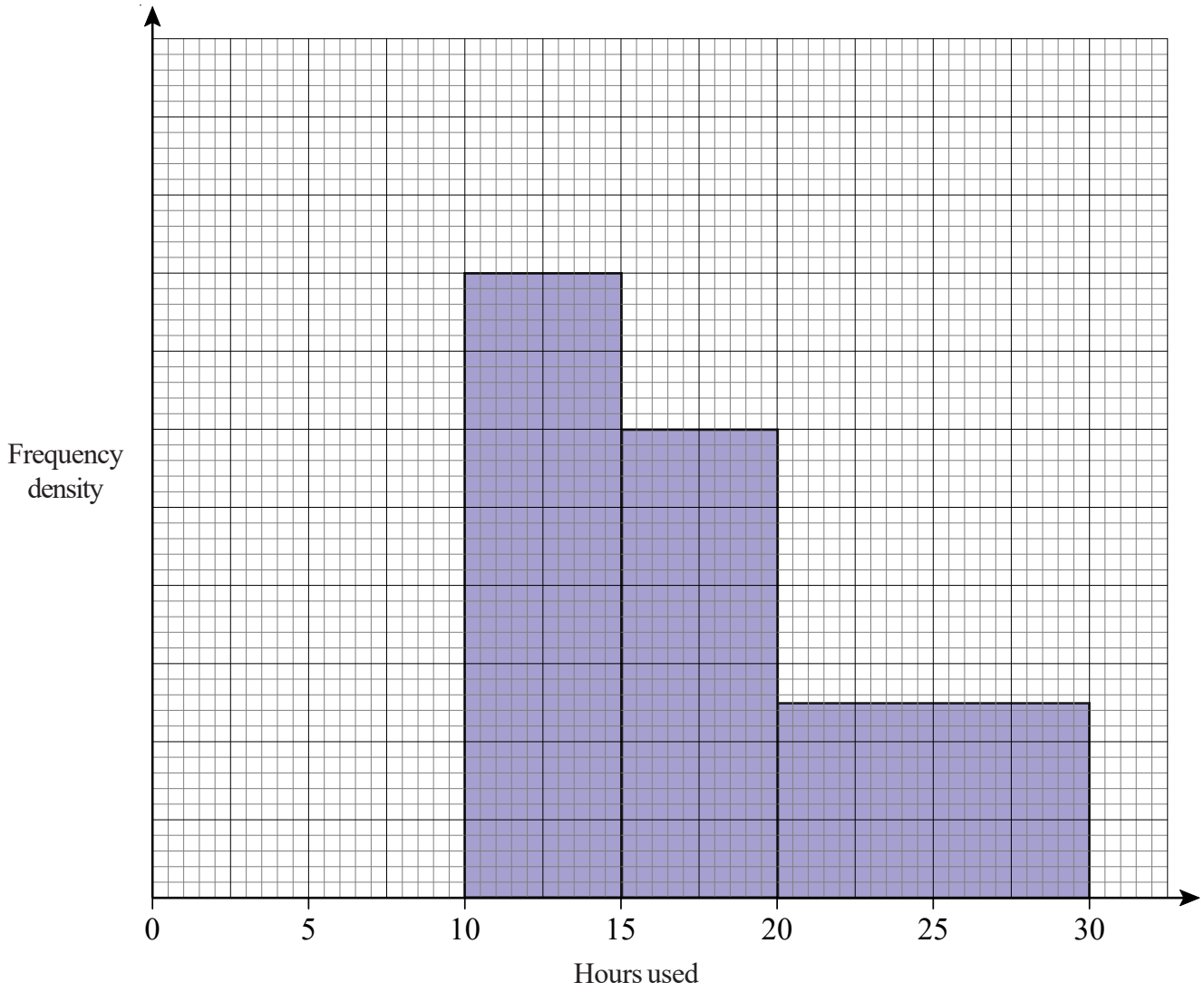

Paul asked the students in his class how many hours they used the internet for last week.

The incomplete histogram was drawn using his results.

Eight students used the internet for between 10 and 15 hours.
Six students used it for between 0 and 10 hours.

a) Use this information to complete the histogram.

No students used the internet for more than 30 hours.

b) Work out how many students Paul asked.

Histograms

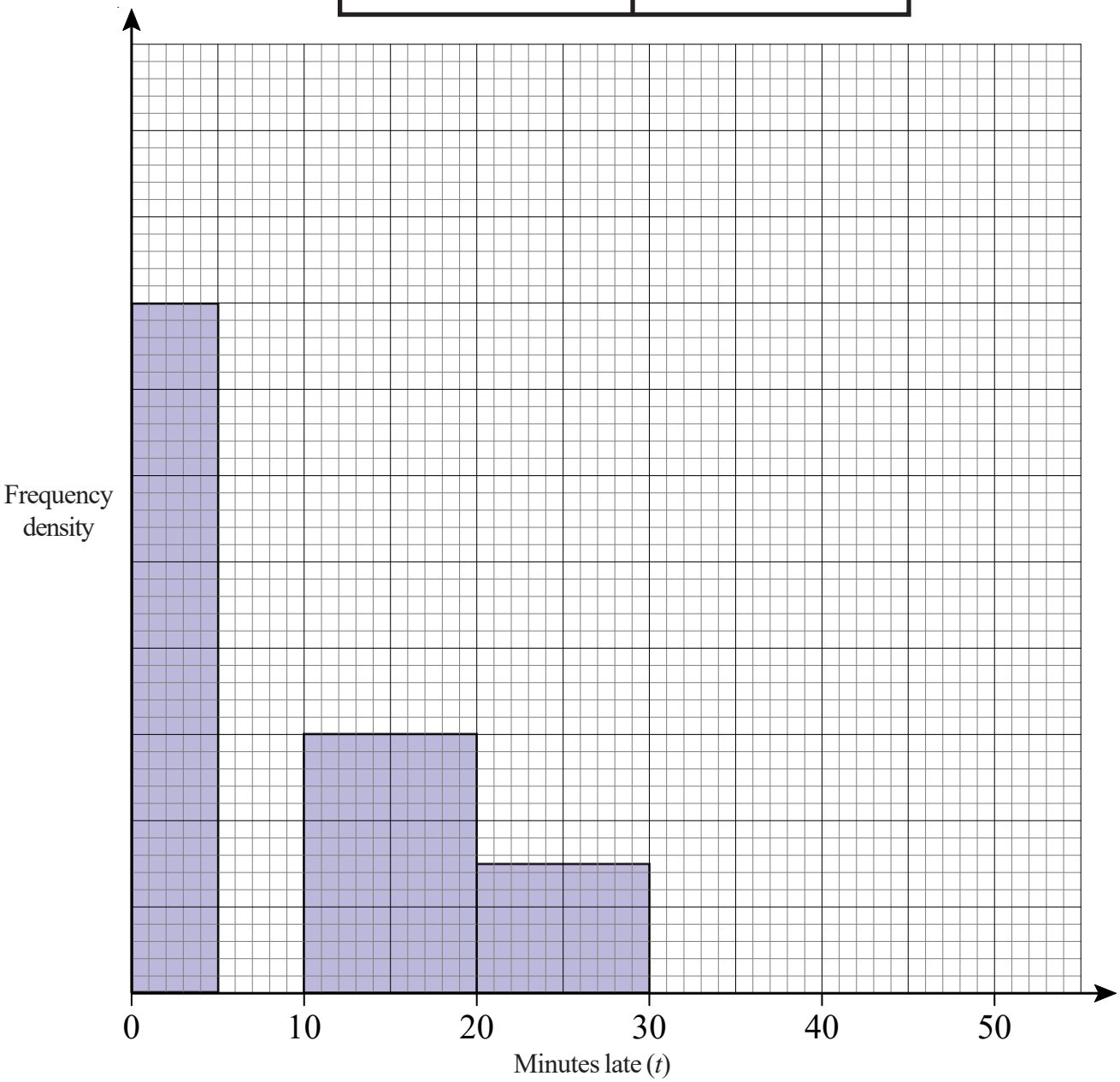

Some trains from Nottingham to Leeds were late.
The incomplete table and histogram give some information about how late the trains were.

Minutes late (t)	Frequency
$0 < t \leqslant 5$	16
$5 < t \leqslant 10$	10
$10 < t \leqslant 20$	
$20 < t \leqslant 30$	
$30 < t \leqslant 50$	8

a) Use the information in the histogram to complete the table.

b) Use the information in the table to complete the histogram.

Histograms

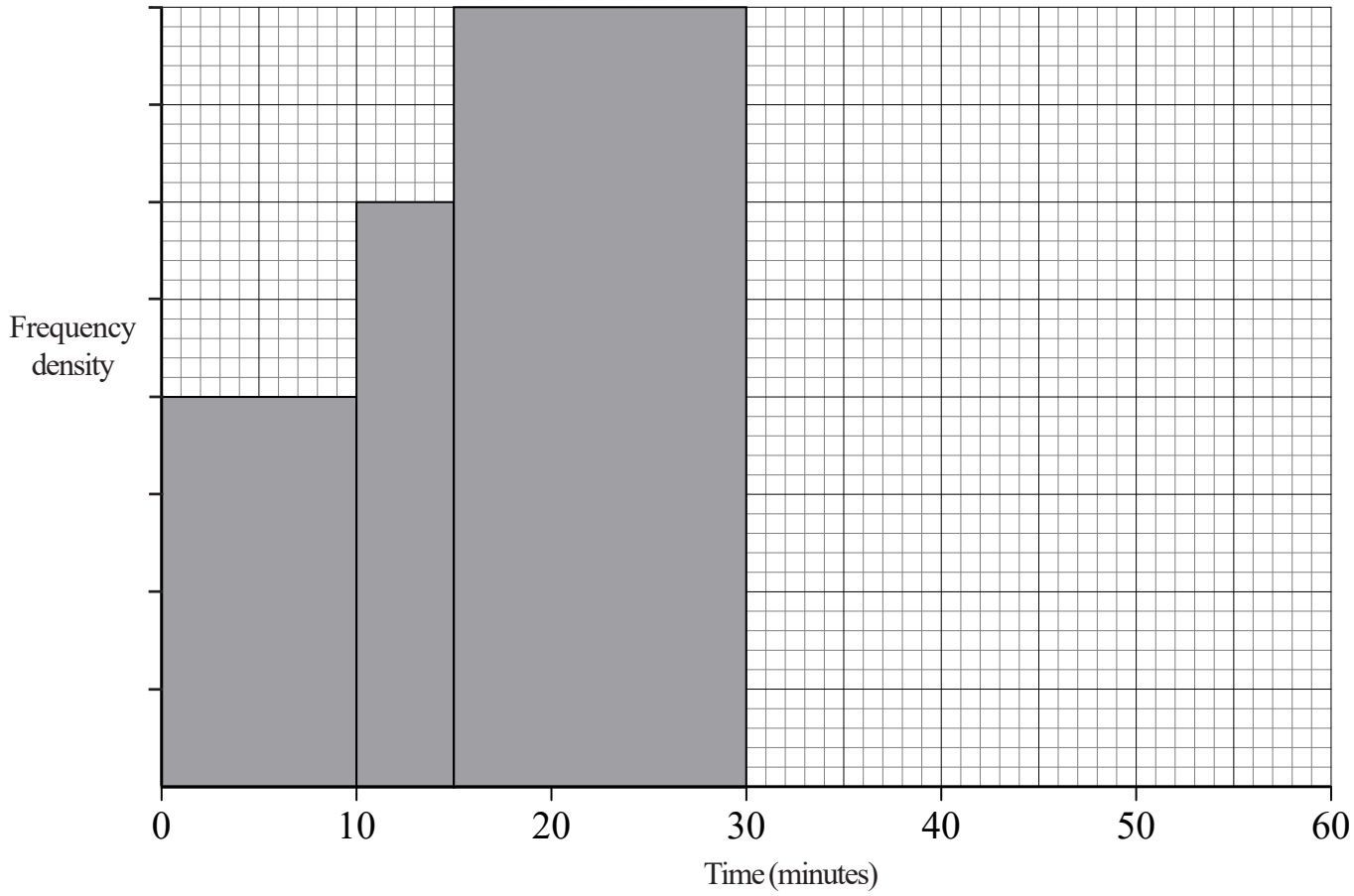

The table and histogram give information about how long, in minutes, some students took to complete a set of homework.

Time (t) in minutes	Frequency
$0 < t \leqslant 10$	20
$10 < t \leqslant 15$	
$15 < t \leqslant 30$	
$30 < t \leqslant 50$	62
$50 < t \leqslant 60$	23

a) Use the information in the histogram to complete the table.

b) Use the table to complete the histogram.

Histograms

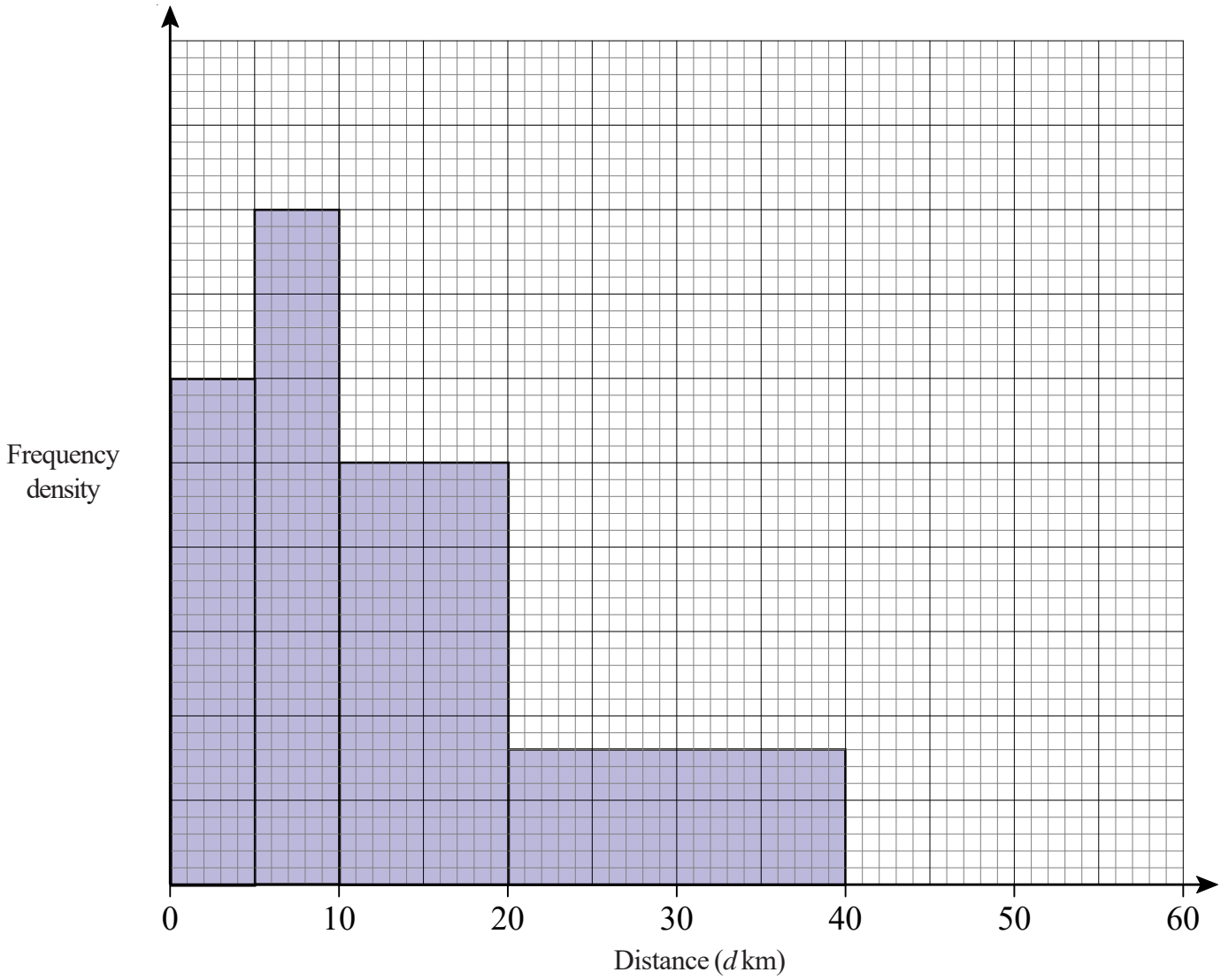

The incomplete histogram and table give some information about the distances some students travel to school.

a) Use the information in the histogram to complete the frequency table.

Distance (d km)	Frequency
$0 < d \leqslant 5$	15
$5 < d \leqslant 10$	20
$10 < d \leqslant 20$	
$20 < d \leqslant 40$	
$40 < d \leqslant 60$	10

b) Use the information in the table to complete the histogram.

Histograms

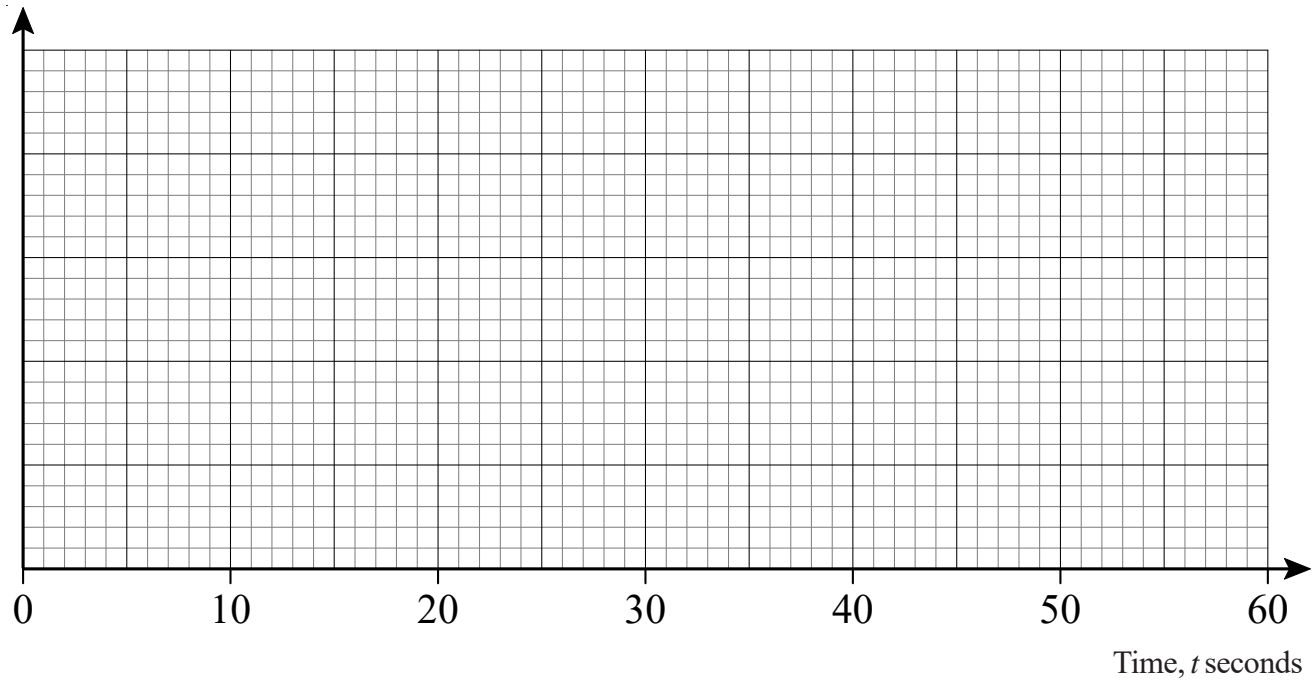

There are 100 pupils in Year 11. The time taken by each pupil to answer a question was recorded. The following grouped frequency distribution was obtained.

Time, t seconds	$0 < t \leqslant 10$	$10 < t \leqslant 20$	$20 < t \leqslant 30$	$30 < t \leqslant 40$	$40 < t \leqslant 60$
Number of pupils	6	19	25	36	14

Draw a histogram to illustrate the distribution on the graph paper below.

Time taken to answer in seconds

Histograms

1) The table gives information about the heights, in centimetres, of some 18 year old students.

Use the table to draw a histogram.

Height (h cm)	Frequency
$135 < h \leqslant 145$	12
$145 < h \leqslant 165$	46
$165 < h \leqslant 180$	45
$180 < h \leqslant 190$	25
$190 < h \leqslant 195$	4

2)

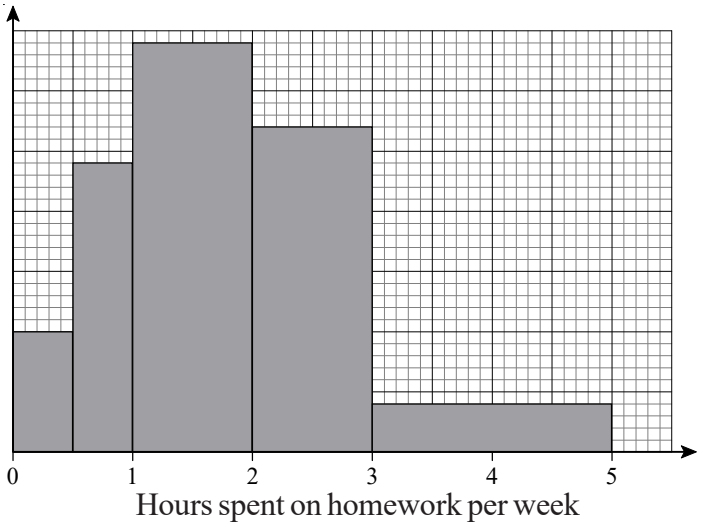

The histogram shows the amount of time, in hours, that students spend on their homework per week.

Use the histogram to complete the table.

Time (t hours)	Frequency
$0 < t \leqslant ½$	
$½ < t \leqslant 1$	
$1 < t \leqslant 2$	
$2 < t \leqslant 3$	27
$3 < t \leqslant 5$	

Upper and Lower Bounds

1)

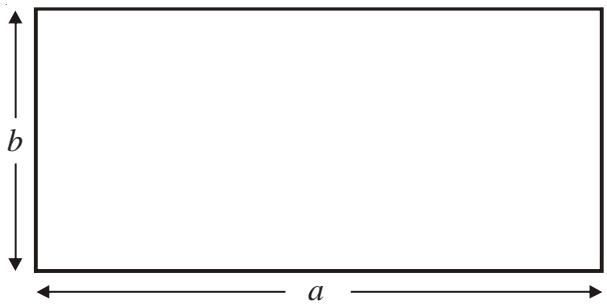

Here is a rectangle.

$a = 8.4$ cm correct to 1 decimal place.
$b = 3.6$ cm correct to 1 decimal place.

a) Calculate the upper bound of the area of the rectangle.
Write down all the figures on your calculator.

b) Find the area of this rectangle correct to an appropriate number of significant figures.

2) Terry measured the length and the width of a rectangle.

He measured the length to be 745 mm correct to the nearest 5 mm.
He measured the width to be 300 mm correct to the nearest 5 mm.

a) Calculate the lower bound for the area of this rectangle.
Give your answer correct to 3 significant figures.

b) Calculate the upper bound for the perimeter of the rectangle.

3) The voltage V of an electronic circuit is given by the formula

$$\boxed{V = IR}$$

where I is the current in amps
and R is the resistance in ohms.

Given that $V = 217$ correct to three significant figures,
$R = 12.4$ correct to three significant figures,

calculate the lower bound of I.

4) Sara drove for 237 miles, correct to the nearest mile.
She used 27.2 litres of petrol, to the nearest tenth of a litre.

$$\text{Petrol consumption} = \frac{\text{Number of miles travelled}}{\text{Number of litres of petrol used}}$$

Work out the upper bound for the petrol consumption for Sara's journey.
Give your answer correct to 2 decimal places.

Upper and Lower Bounds

1)

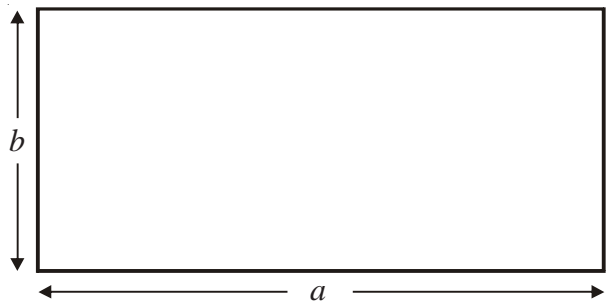

The length of the rectangle, a,
is 45 cm correct to the nearest cm.

The width of the rectangle, b,
is 26 cm correct to the nearest cm.

Calculate the upper bound for the area of the rectangle.
Write down all the figures on your calculator display.

2) A field is in the shape of a rectangle.
The width of the field is 26 metres, measured to the nearest metre.

a) Work out the upper bound of the width of the field.

The length of the field is 135 metres, measured to the nearest 5 metres.

b) Work out the upper bound for the perimeter of the field.

3) A ball is thrown vertically upwards with a speed V metres per second.

The height, H metres, to which it rises is given by

$$H = \frac{V^2}{2g}$$

where g m/s^2 is the acceleration due to gravity.

$V = 24.4$ correct to 3 significant figures.
$g = 9.8$ correct to 2 significant figures.

(i) Write down the lower bound of g.

(ii) Calculate the upper bound of H.
Give your answer correct to 3 significant figures.

4) $v = \sqrt{\frac{a}{b}}$

$a = 6.43$ correct to 2 decimal places.
$b = 5.514$ correct to 3 decimal places.

By considering bounds, work out the value of v to a suitable degree of accuracy.

You must show all your working and give a reason for your final answer.

Upper and Lower Bounds

1) $A = 11.3$ correct to 1 decimal place
$B = 300$ correct to 1 significant figure
$C = 9$ correct to the nearest integer

a) Calculate the upper bound for $A + B$.

b) Calculate the lower bound for $B \div C$.

c) Calculate the least possible value of AC.

d) Calculate the greatest possible value of $\dfrac{A+B}{B+C}$

2) An estimate of the acceleration due to gravity can be found using the formula:

$$g = \frac{2L}{T^2 \sin x}$$

Using
$T = 1.2$ correct to 1 decimal place
$L = 4.50$ correct to 2 decimal places
$x = 40$ correct to the nearest integer

a) Calculate the lower bound for the value of g.
Give your answer correct to 3 decimal places.

b) Calculate the upper bound for the value of g.
Give your answer correct to 3 decimal places.

3)

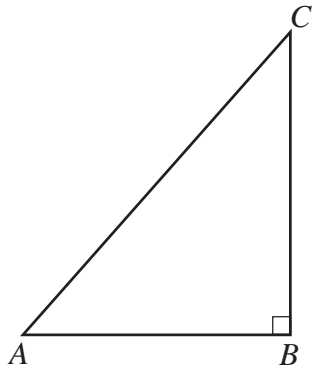

Diagram **NOT** accurately drawn

The diagram shows a triangle ABC.

$AB = 73$mm correct to 2 significant figures.
$BC = 80$mm correct to 1 significant figure.

a) Write the upper and lower bounds of both AB and BC.

AB_{upper} = ... BC_{upper} = ...
AB_{lower} = ... BC_{lower} = ...

b) Calculate the upper bound for the area of the triangle ABC.

.....mm^2

Angle $CAB = x°$

c) Calculate the lower bound for the value of $\tan x°$.

Surds

1) Simplify the following:

a) $\sqrt{7} \times \sqrt{7}$

b) $\sqrt{3} \times \sqrt{3}$

c) $\sqrt{20}$

d) $\sqrt{24}$

e) $\sqrt{72}$

f) $\sqrt{200}$

g) $\sqrt{\frac{2}{25}}$

2) Simplify the following:

a) $\sqrt{2} \times \sqrt{18}$

b) $\sqrt{8} \times \sqrt{32}$

c) $\sqrt{99} \times \sqrt{22}$

d) $\sqrt{45} \times \sqrt{20}$

e) $\sqrt{18} \times \sqrt{128}$

f) $\sqrt{28} \times \sqrt{175}$

3) Expand and simplify where possible:

a) $\sqrt{3}\left(3-\sqrt{3}\right)$

b) $\sqrt{2}\left(6+2\sqrt{2}\right)$

c) $\sqrt{7}\left(2+3\sqrt{7}\right)$

d) $\sqrt{2}\left(\sqrt{32}-\sqrt{8}\right)$

4) Expand and simplify where possible:

a) $\left(1+\sqrt{2}\right)\left(1-\sqrt{2}\right)$

b) $\left(3+\sqrt{5}\right)\left(2-\sqrt{5}\right)$

c) $\left(\sqrt{3}+2\right)\left(\sqrt{3}+4\right)$

d) $\left(\sqrt{5}-3\right)\left(\sqrt{5}+1\right)$

e) $\left(2+\sqrt{7}\right)\left(2-\sqrt{7}\right)$

f) $\left(\sqrt{6}-3\right)^2$

5) Work out the following, giving your answer in its simplest form:

a) $\frac{(5+\sqrt{3})(5-\sqrt{3})}{\sqrt{22}}$

b) $\frac{(4-\sqrt{5})(4+\sqrt{5})}{\sqrt{11}}$

c) $\frac{(3-\sqrt{2})(3+\sqrt{2})}{\sqrt{14}}$

d) $\frac{\left(\sqrt{3}+1\right)^2}{\sqrt{3}}$

e) $\frac{\left(\sqrt{5}+3\right)^2}{\sqrt{20}}$

f) $\frac{\left(5-\sqrt{5}\right)\left(2+2\sqrt{5}\right)}{\sqrt{20}}$

Surds

1) $\sqrt{5} = 5^k$

a) Write down the value of k.

b) Expand and simplify $(2+\sqrt{5})(1+\sqrt{5})$

Give your answer in the form $a + b\sqrt{c}$

where a, b and c are integers.

2)

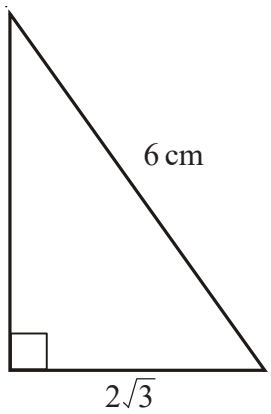

The diagram shows a right-angled triangle with lengths of sides as indicated.

The area of the triangle is A cm^2

Show that $A = k\sqrt{2}$ giving the value of k.

3) Given that

$$\frac{8-\sqrt{18}}{\sqrt{2}} = a + b\sqrt{2}$$, where a and b are integers,

find the value of a and the value of b.

4) Work out $(2+\sqrt{3})(2-\sqrt{3})$

Give your answer in its simplest form.

Surds

1) Rationalise the denominator, simplifying where possible:

a) $\frac{3}{\sqrt{2}}$

b) $\frac{2}{\sqrt{2}}$

c) $\frac{3\sqrt{2}}{\sqrt{7}}$

d) $\frac{\sqrt{5}}{\sqrt{10}}$

e) $\frac{1}{4\sqrt{8}}$

f) $\frac{\sqrt{15}}{\sqrt{3}}$

g) $\frac{1}{\sqrt{27}}$

2) Rationalise the denominator of $\frac{1}{\sqrt{3}}$

3) Rationalise the denominator of $\frac{1}{8\sqrt{8}}$ giving the answer in the form $\frac{\sqrt{2}}{p}$

Perpendicular Lines

1)

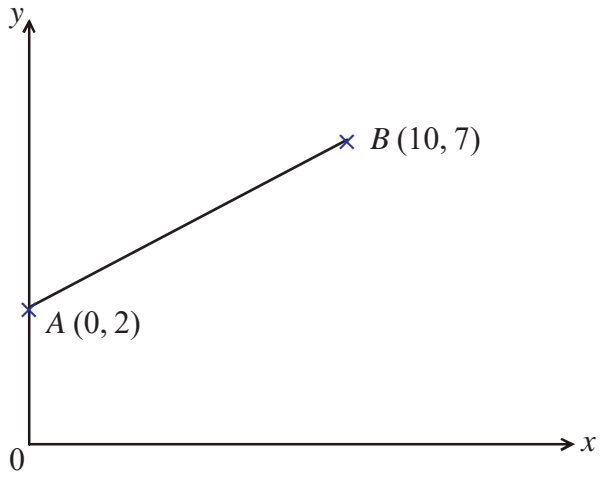

A is the point (0, 2)
B is the point (10, 7)

a) Write down the equation of the straight line which passes through points *A* and *B*.

b) Find the equation of the line perpendicular to *AB* passing through *B*.

2) A straight line has equation $y = 2x - 5$
The point *P* lies on the straight line.
The *y* coordinate of *P* is -6

a) Find the *x* coordinate of *P*.

A straight line ***L*** is parallel to $y = 2x - 5$ and passes through the point (3, 2).

b) Find the equation of line ***L***.

c) Find the equation of the line that is perpendicular to line ***L*** and passes through point (3, 2).

3)

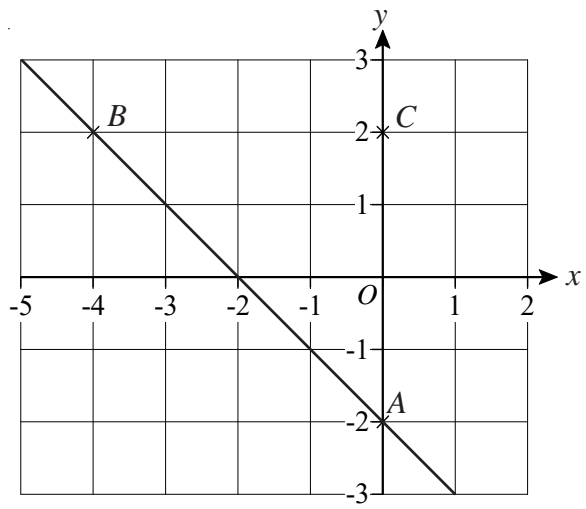

In the diagram *A* is the point (0, -2)
B is the point (-4, 2)
C is the point (0, 2)

a) Find the equation of the line that passes through *C* and is parallel to *AB*.

b) Find the equation of the line that passes through *C* and is perpendicular to *AB*.

Completing the Square

1) Show that if $y = x^2 + 8x - 3$
then $y \geq -19$ for all values of x.

2) Show that if $y = x^2 - 10x + 30$
then $y \geq 5$ for all values of x.

3) The expression $x^2 + 4x + 10$ can be written in the form
$(x + p)^2 + q$ for all values of x.
Find the values of p and q.

4) Given that $x^2 - 6x + 17 = (x - p)^2 + q$ for all values of x,
find the value of p and the value of q.

5) For all values of x,

$$x^2 + 6x = (x + p)^2 + q$$

a) Find the values of p and q.

b) Find the minimum value of $x^2 + 6x$.

6) For all values of x,

$$x^2 - 8x - 5 = (x - p)^2 + q$$

a) Find the value of p and the value of q.

b)

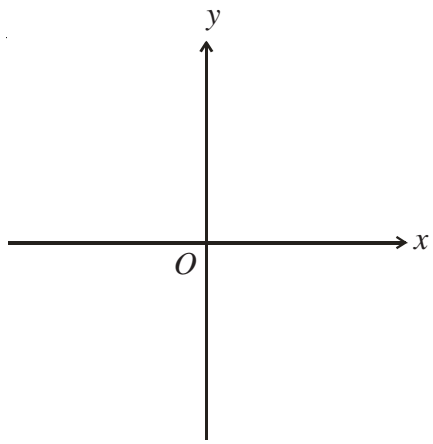

On the axes, sketch the graph of $y = x^2 - 8x - 5$.

c) Find the coordinates of the minimum point on the graph of $y = x^2 - 8x - 5$.

7) The expression $10x - x^2$ can be written in the form $p - (x - q)^2$ for all values of x.

a) Find the values of p and q.

b) The expression $10x - x^2$ has a maximum value.

(i) Find the maximum value of $10x - x^2$.

(ii) State the value of x for which this maximum value occurs.

Forming and Solving Quadratic Equations

1)

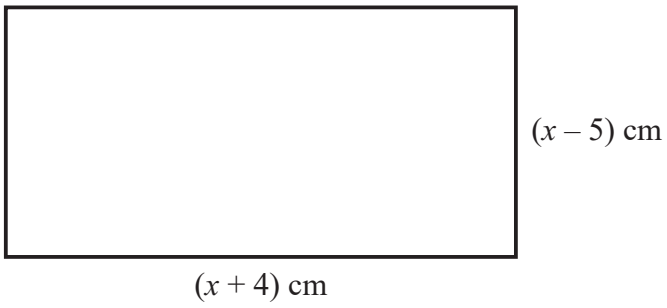

The area of the rectangle below is 90 cm^2.

Set up and solve a quadratic equation to work out the value of x.

2)

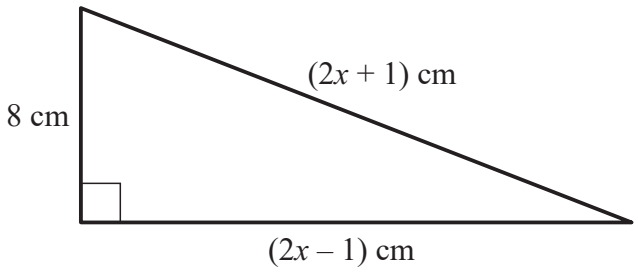

Work out the value of x.

You must show your working.

Algebraic Fractions

1) Simplify fully

a) $\dfrac{9x^2}{21x^3}$

b) $\dfrac{10xy^3}{5y^2}$

c) $\dfrac{18a^3b^2}{2ab^2}$

d) $\dfrac{4x^2+12x}{10x}$

e) $\dfrac{2a^2b-14a^2b^3}{6a^3b^3}$

f) $\dfrac{5x^2y+5xy^2}{10x^2y^2}$

2) Simplify fully

a) $\dfrac{x^2+x}{x^2+6x+5}$

b) $\dfrac{x^2-6x+8}{2x^2-8x}$

c) $\dfrac{x^2+7x+10}{x^2+5x}$

3) a) Factorise $4x^2-12x+9$

b) Simplify $\dfrac{6x^2-7x-3}{4x^2-12x+9}$

Algebraic Fractions

1) Write as single fractions in their simplest form

a) $\frac{3}{x}+\frac{3}{2x}$

b) $\frac{5}{3x}-\frac{3}{4x}$

c) $\frac{x+2}{5}+\frac{x-1}{2}$

d) $\frac{3}{x+2}-\frac{5}{2x+1}$

2) a) Factorise $2x^2+7x+6$

b) Write as a single fraction in its simplest form $\frac{3}{x+2}+\frac{4x}{2x^2+7x+6}$

3) Solve

a) $\frac{1}{x}+\frac{1}{3x}=2$

b) $\frac{1}{x-2}+\frac{3}{x+6}=\frac{1}{2}$

c) $\frac{1}{x-5}+\frac{6}{x}=2$

d) $\frac{7}{x+2}+\frac{1}{x-1}=4$

e) $\frac{3}{x+2}+\frac{1}{x-2}=\frac{7}{x^2-4}$

f) $\frac{x}{2x-1}+\frac{2}{x+2}=1$

Simultaneous Equations with a Quadratic

1) Solve these simultaneous equations.

$y = x$

$y = x^2 - 6$

2) Solve these simultaneous equations.

$y = x^2 - 4$

$y = 3x$

3) Solve these simultaneous equations.

$y = x^2 - x - 13$

$y = x + 2$

4) Solve these simultaneous equations.

$y = x^2 - 35$

$x - y = 5$

5) Solve these simultaneous equations.

$x^2 + y^2 = 26$

$y + 6 = x$

6) Sarah said that the line $y = 7$ cuts the curve $x^2 + y^2 = 25$ at two points.

a) By eliminating y show that Sarah is **not** correct.

b) By eliminating y, find the solutions to the simultaneous equations

$x^2 + y^2 = 25$

$y = 3x - 9$

Finding the *n*th Term of a Quadratic

1) Find a formula for the *n*th term of this quadratic sequence:

3, 8, 15, 24, . . .

2) Find a formula for the *n*th term of this quadratic sequence:

3, 5, 9, 15, . . .

3) Find a formula for the *n*th term of this quadratic sequence:

3, 7, 13, 21, . . .

4) Find a formula for the *n*th term of this quadratic sequence:

1, 4, 11, 22, . . .

5) Find a formula for the *n*th term of this quadratic sequence:

2, 7, 18, 35, . . .

Inverse Functions

1) Find $f^{-1}(x)$ if $f(x) = \frac{x}{4} + 3$

2) a) Find $f^{-1}(x)$ where $f(x) = 2x - 3$

b) Find $f^{-1}(19)$

3) a) Find $f^{-1}(x)$ where $f(x) = x^3 - 1$

b) Find $f^{-1}(26)$

4) Find $f^{-1}(x)$ where $f(x) = \frac{4x - 1}{x}$

5) Find $f^{-1}(x)$ where $f(x) = \frac{2x}{x + 5}$

Composite Functions

1) For all values of x,

$f(x) = x^2 - 2$, $g(x) = x + 6$

a) Find f(5)

b) Find f(-1)

c) Find g(3)

d) Find g(-5)

2) For all values of x,

$f(x) = x^2 - 2$, $g(x) = x + 6$

a) Find fg(3)

b) Find gf(3)

c) Find gf(0)

3) For all values of x,

$f(x) = x^2 + 3x$, $g(x) = x + 5$

a) Find $fg(x)$

b) Find $gf(x)$

4) For all values of x,

$f(x) = x + 5$, $g(x) = x^2 - 2$

Solve $fg(x) = gf(x)$

Differentiation - Graphs

1) Find the gradient of the curve $y = 3x^2 - 5x + 4$ at the point $P(3, 16)$.

2) Find the gradient of the curve $y = x^4 - 3x^2$ at the point $Q(-1, -2)$.

3) Find the gradient of the curve $y = x^2 - 3x + 1$ at the point where $x = 4$.

4) Find the gradient of the curve $y = x^3 - x^2$ at the point where $x = -2$.

5) Find the gradient of the curve $y = -2x(x - 4)$ at the point where $x = -1$.

6) Find the coordinates of the point on the curve $y = x^2 + 7x + 3$ where the gradient is 17.

7) Find the x-coordinates of the two points on the curve $y = x^3 - 3x^2 - 9x + 4$ where the gradient is 0.

8) Find the x-coordinates of the two points on the curve $y = \frac{1}{3}x^3 + x^2 - 8x$ where the gradient is 0.

9) A curve has equation $y = 2x^2 - 6x + 1$

Find the coordinates of the turning point of this curve.

10) A curve has equation $y = 11 + 8x - 2x^2$

Find the turning point of the curve and determine whether this point is a minimum or a maximum.

11) A curve has equation $y = x^3 - 3x^2 + 5$

Find the stationary points of the curve and determine whether each point is a minimum or a maximum.

12) A curve has equation $y = x^3 - 6x^2 - 15x + 10$

Find the stationary points of the curve and determine whether each point is a minimum or a maximum.

Differentiation - Applications

1) A ball is thrown up in the air and its height, h metres, above the ground at time t seconds is given by

$h = 8 + 3t - 6t^2$

a) Work out $\frac{dh}{dt}$

b) Work out the greatest height above the ground reached by the ball.

2) A rectangle has one side x cm and has perimeter 48 cm.

a) Show that the area of the rectangle, A cm^2, can be written as $A = 24x - x^2$

b) Find the maximum value of A and give the dimensions of the rectangle for which this maximum occurs.

3) A water tank is filled by the rain. Its water is used to irrigate a field of vegetables. The volume of water in the tank is analysed for the duration of a week ($0 \le t \le 7$) and is modelled by the equation

$V = 20 + 8t - t^2$
where V is the volume in litres and t is the time in days (Monday to Sunday).

a) Find the maximum volume of water held in the tank during the week.

b) On which day of the week did the tank hold this maximum?

4) A ball is dropped from the top of a tower.

The height of the ball (h metres) above the ground at t seconds is given by

$h = 108 - 3t^2$

a) What is the height of the tower?

b) How long will it take for the ball to hit the ground?

c) Find the velocity of the ball when it hits the ground.

Pythagoras in 3D

1)

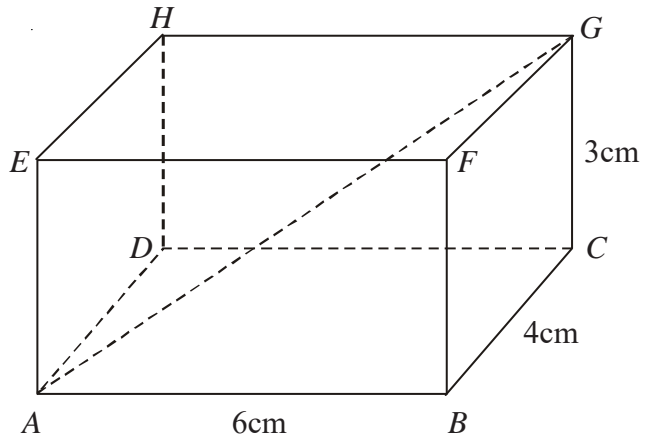

The diagram shows a box in the shape of a cuboid.
$AB = 6$cm, $BC = 4$cm, $CG = 3$cm

A string runs diagonally across the box from A to G.

Calculate the length of the string AG.
Give your answer correct to 3 significant figures.

2)

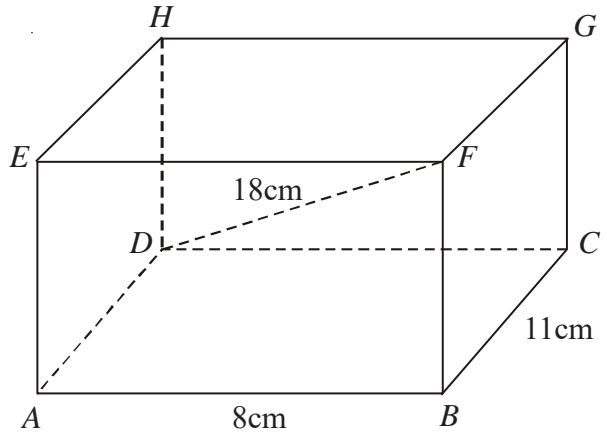

The diagram shows a box in the shape of a cuboid.
$AB = 8$cm, $BC = 11$cm

A string runs diagonally across the box from D to F and is 18cm long.

Calculate the length AE.
Give your answer correct to 3 significant figures.

3)

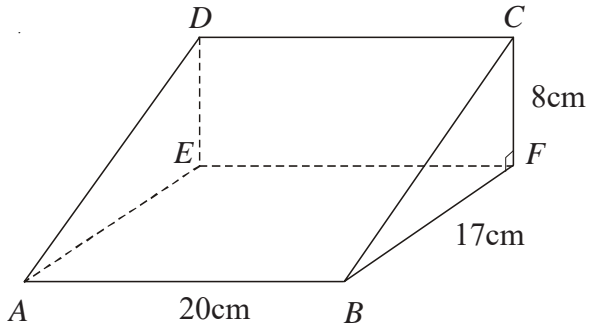

The diagram shows a wedge in the shape of a prism.
Angle BFC is a right angle.

String runs diagonally across the wedge from A to C.

Calculate the length AC
Give your answer correct to 3 significant figures.

Trigonometry in 3D

1)

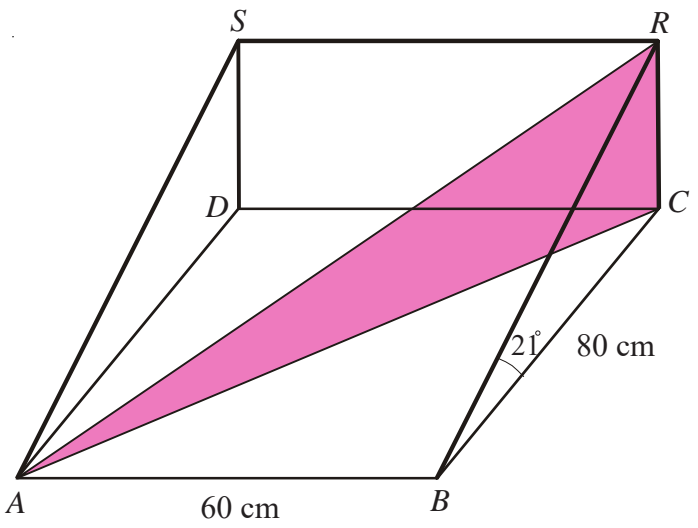

The diagram shows a wedge.
The base of the wedge is a horizontal rectangle measuring 80 cm by 60 cm.
The sloping face *ABRS* makes an angle of 21° to the horizontal.

Calculate the angle that *AR* makes with the horizontal plane *ABCD*.
Give your answer correct to 1 decimal place.

2)

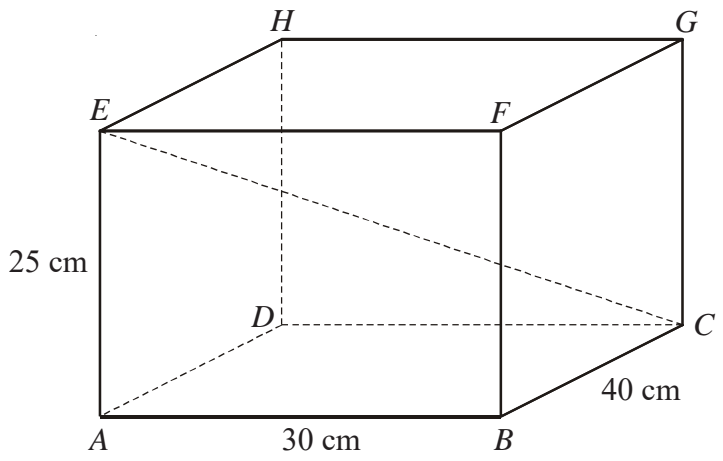

The diagram shows a box in the shape of a cuboid.
A string runs diagonally across the box from *C* to *E*.

a) Work out the length of the string *CE*.
Give your answer correct to 1 decimal place.

b) Work out the angle between the string *CE* and the horizontal plane *ABCD*.
Give your answer correct to 1 decimal place.

Vectors

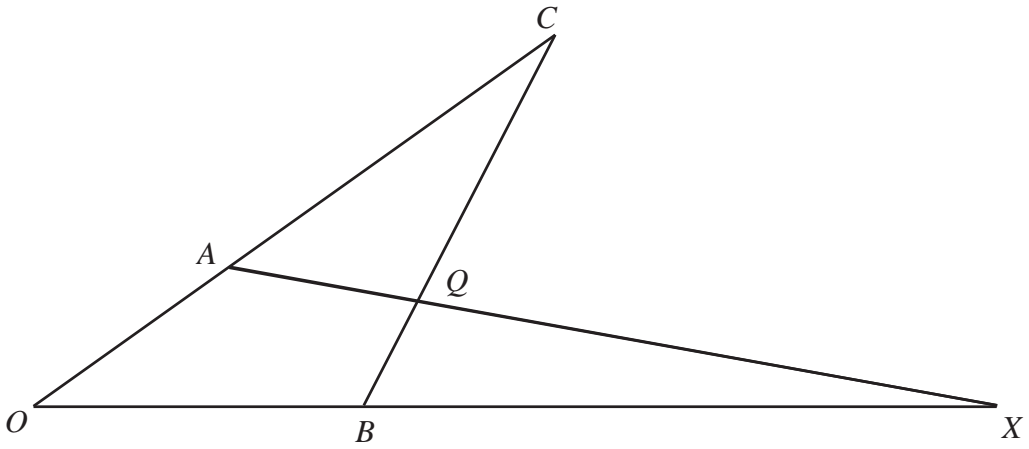

In the diagram,

$\overrightarrow{OA} = 4\mathbf{a}$ and $\overrightarrow{OB} = 4\mathbf{b}$

OAC, OBX and BQC are all straight lines.

$AC = 2OA$ and $BQ : QC = 1 : 3$

a) Find, in terms of **a** and **b**, the vectors which represent

(i) $\overrightarrow{BC}$

(ii) $\overrightarrow{AQ}$

Given that $\overrightarrow{BX} = 8\mathbf{b}$

b) Show that AQX is a straight line.

Vectors

1)

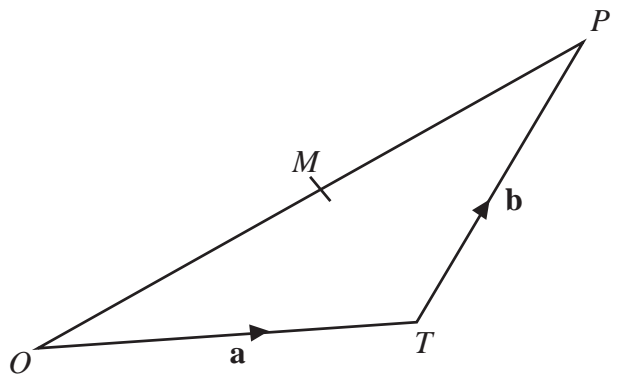

OPT is a triangle.
M is the midpoint of *OP*.

$\overrightarrow{OT} = \mathbf{a}$

$\overrightarrow{TP} = \mathbf{b}$

a) Express $\overrightarrow{OM}$ in terms of **a** and **b**.

b) Express $\overrightarrow{TM}$ in terms of **a** and **b**.
Give your answer in its simplest form.

2)

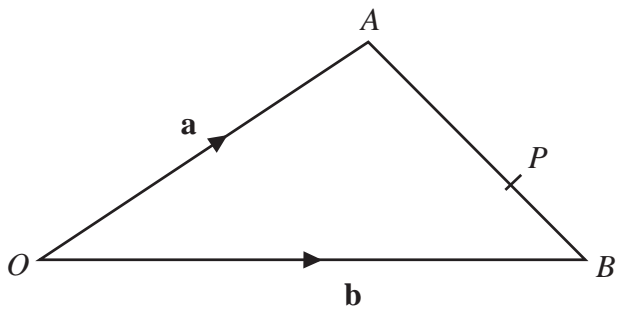

OAB is a triangle.

$\overrightarrow{OA} = \mathbf{a}$, $\overrightarrow{OB} = \mathbf{b}$

a) Find the vector $\overrightarrow{AB}$ in terms of **a** and **b**.

P is the point on *AB* so that $AP : PB = 2 : 1$

b) Find the vector $\overrightarrow{OP}$ in terms of **a** and **b**.
Give your answer in its simplest form.

Vectors

1)

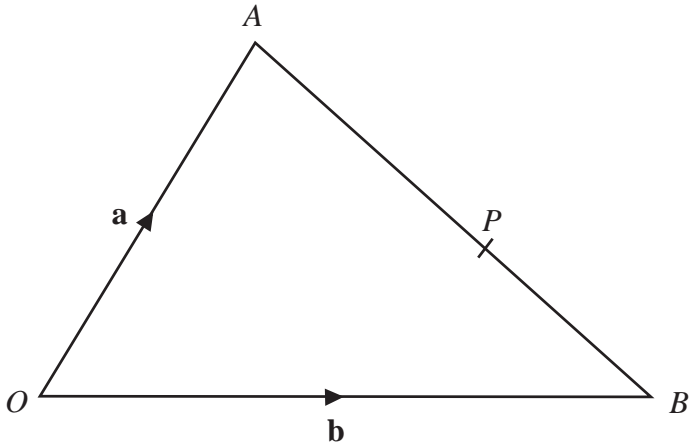

OAB is a triangle.

$\overrightarrow{OA} = \mathbf{a}$, $\overrightarrow{OB} = \mathbf{b}$

a) Find the vector AB in terms of **a** and **b**.

P is the point on AB so that $AP : PB = 3 : 2$

b) Show that $\overrightarrow{OP} = \frac{1}{5}(2\mathbf{a} + 3\mathbf{b})$

2)

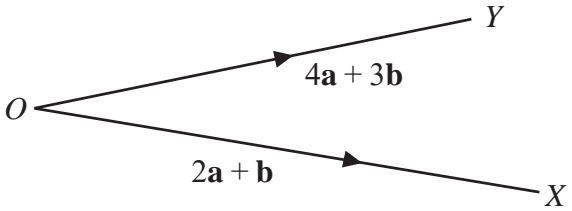

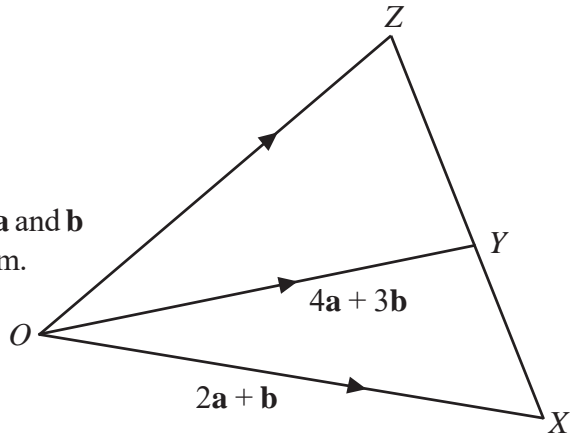

$OX = 2\mathbf{a} + \mathbf{b}$

$OY = 4\mathbf{a} + 3\mathbf{b}$

a) Express the vector XY in terms of **a** and **b**
Give your answer in its simplest form.

XYZ is a straight line.
$XY : YZ = 2 : 3$

b) Express the vector OZ in terms of **a** and **b**
Give your answer in its simplest form.

Vectors

1)

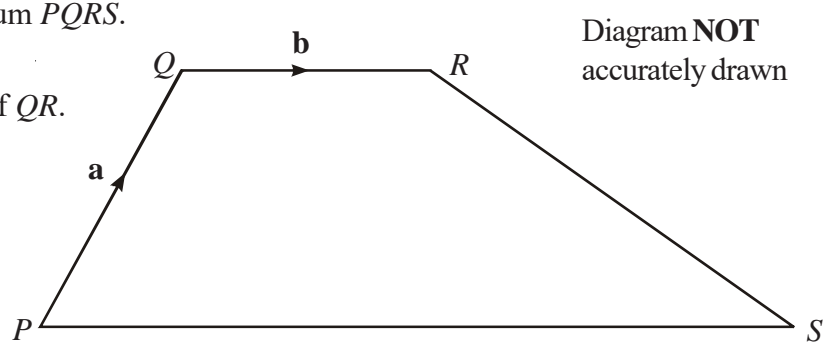

Diagram **NOT** accurately drawn

The diagram shows a trapezium $PQRS$.
$\overrightarrow{PQ} = \mathbf{a}$ and $\overrightarrow{QR} = \mathbf{b}$.
PS is three times the length of QR.

Find, in terms of **a** and **b**, expressions for

a) $\overrightarrow{QP}$ b) $\overrightarrow{PR}$ c) $\overrightarrow{PS}$ d) $\overrightarrow{QS}$

---

2)

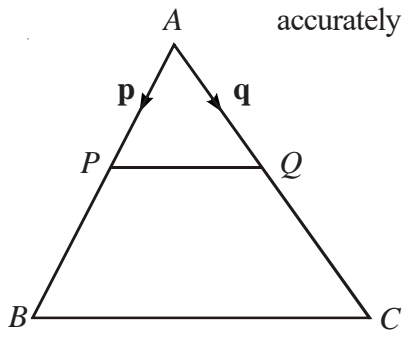

Diagram **NOT** accurately drawn

In triangle ABC, P and Q are the midpoints of AB and AC.

$\overrightarrow{AP} = \mathbf{p}$ and $\overrightarrow{AQ} = \mathbf{q}$.

a) Find, in terms of **p** and **q**, expressions for

(i) $\overrightarrow{PQ}$ (ii) $\overrightarrow{AB}$ (iii) $\overrightarrow{AC}$ (iv) $\overrightarrow{BC}$

b) Use your results from (a) to prove that PQ is parallel to BC.

---

3)

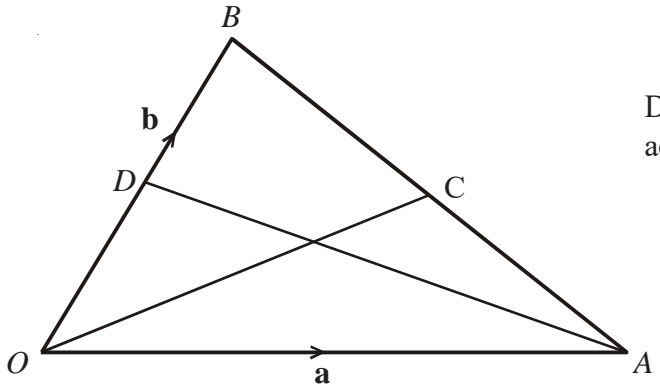

Diagram **NOT** accurately drawn

OAB is a triangle.
D is the midpoint of OB.
C is the midpoint of AB.
$\overrightarrow{OA} = \mathbf{a}$ and $\overrightarrow{OB} = \mathbf{b}$

(i) Find $\overrightarrow{OC}$ in terms of **a** and **b**.

(ii) Show that DC is parallel to OA.

Vectors

1)

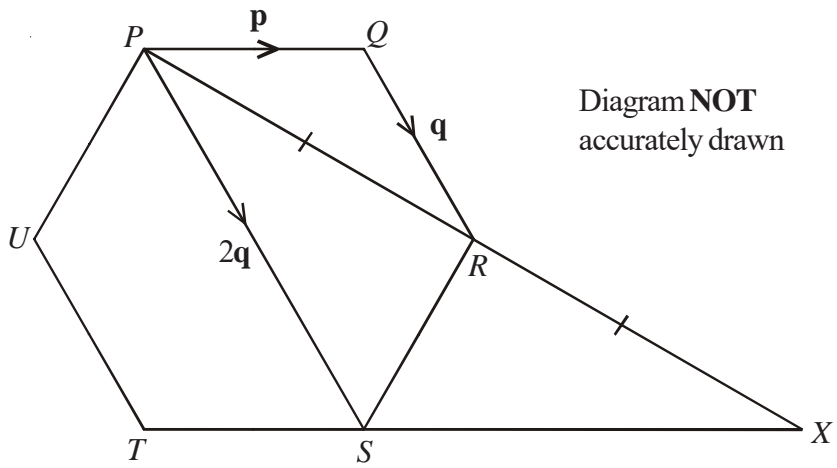

Diagram **NOT** accurately drawn

PQRSTU is a regular hexagon.

$\overrightarrow{PQ} = \mathbf{p}$ $\overrightarrow{QR} = \mathbf{q}$ $\overrightarrow{PS} = 2\mathbf{q}$

a) Find the vector *PR* in terms of **p** and **q**.

$\overrightarrow{PR} = \overrightarrow{RX}$

b) Prove that *PQ* is parallel to *SX*

---

2)

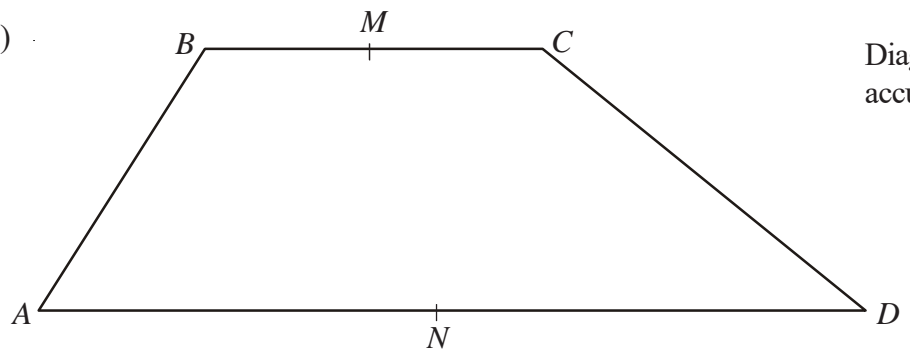

Diagram **NOT** accurately drawn

ABCD is a trapezium with *BC* parallel to *AD*.

$\overrightarrow{AB} = 3\mathbf{b}$ $\overrightarrow{BC} = 3\mathbf{a}$ $\overrightarrow{AD} = 9\mathbf{a}$

M is the midpoint of *BC* and *N* is the midpoint of *AD*.

a) Find the vector *MN* in terms of **a** and **b**.

X is the midpoint of *MN* and *Y* is the midpoint of *CD*.

b) Prove that *XY* is parallel to *AD*.